Adda247 GET IT ON Google Play

Question Paper Preview

Notations :

1.Options shown in green color and with ✔ icon are correct.

2.Options shown in red color and with ✖ icon are incorrect.

Question Paper Name:	PGT GEOGRAPHY FEMALE 3rd July 2018
Subject Name:	PGT GEOGRAPHY FEMALE
Creation Date:	2018-07-03 18:34:50
Duration:	180
Total Marks:	300
Display Marks:	Yes
Share Answer Key With Delivery Engine:	Yes
Actual Answer Key:	Yes
Calculator:	None
Magnifying Glass Required?:	No
Ruler Required?:	No
Eraser Required?:	No
Scratch Pad Required?:	No
Rough Sketch/Notepad Required?:	No
Protractor Required?:	No

Mental Ability

Group Number :	1
Group Id :	16794342
Group Maximum Duration :	0
Group Minimum Duration :	0
Revisit allowed for view? :	No
Revisit allowed for edit? :	No
Break time:	0
Group Marks:	20

Mental Ability

Section Id :	167943101
Section Number :	1
Section type :	Online
Mandatory or Optional:	Mandatory
Number of Questions:	20
Number of Questions to be attempted:	20
Section Marks:	20
Display Number Panel:	Yes
Group All Questions:	No

Sub-Section Number:	1

Test Prime

ALL EXAMS, ONE SUBSCRIPTION

70,000+ Mock Tests

Personalised Report Card

Unlimited Re-Attempt

600+ Exam Covered

Previous Year Papers

500% Refund

IBPS

NABARD

INDIAN RAILWAYS

ATTEMPT FREE MOCK NOW

Adda247 GET IT ON Google Play

Sub-Section Id: 167943278
Question Shuffling Allowed : Yes

Question Number : 1 Question Id : 1679435092 Question Type : MCQ Option Shuffling : Yes Display Question Number : Yes Single Line Question Option : No Option Orientation : Vertical
Correct : 1 Wrong : 0.25

Praveen says, "Madhan's sister is my father's only daughter". Which of the following is true about the relationship between Praveen and Madhan?

Options :

✗ They are cousins.

✗ Praveen is Madhan's nephew.

✓ They are real brothers.

✗ Praveen is Madhan's uncle.

Question Number : 2 Question Id : 1679435093 Question Type : MCQ Option Shuffling : Yes Display Question Number : Yes Single Line Question Option : No Option Orientation : Vertical
Correct : 1 Wrong : 0.25

Nandhini walks 20 m north, then she turns right and walks 30 m, then she turns right and walks 35 m, then she turns left and walks 15 m and then she again turns left and walks 15 m. In which direction is she walking now and how many metres away is she from her original position?

Options :

✗ East; 35 metres

✓ East; 45 metres

✗ West; 40 metres

✗ West; 45 metres

Question Number : 3 Question Id : 1679435094 Question Type : MCQ Option Shuffling : Yes Display Question Number : Yes Single Line Question Option : No Option Orientation : Vertical
Correct : 1 Wrong : 0.25

You are given two statements and four conclusions. Read them carefully and choose the option that applies.

Statements:
Some teachers are students.
All students are boys.

Conclusions:
I. All teachers are boys.
II. Some boys are teachers.
III. Some boys are students.
IV. All students are teachers.

Adda247 GET IT ON Google Play

Options :

✗ Only conclusion I follows.

✓ Only conclusion II and III follow.

✗ Only conclusion IV follows.

✗ All conclusions follow.

Question Number : 4 Question Id : 1679435095 Question Type : MCQ Option Shuffling : Yes Display Question Number : Yes Single Line Question Option : No Option Orientation : Vertical

Correct : 1 Wrong : 0.25

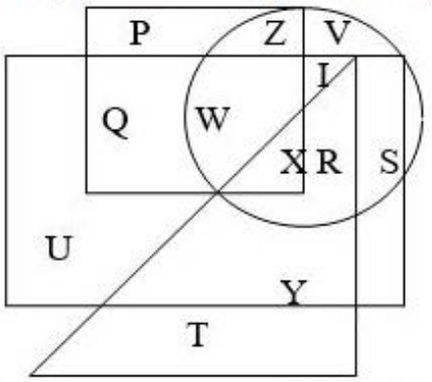

Study the following Venn diagram carefully and answer the question given below.

The square represents tennis players.
The rectangle represents actors.
The triangle represents rich persons.
The circle represents males.

Letter I represents:

Options :

✗ Male tennis players

✓ Male actors

✗ Male rich persons

✗ Tennis players who are also actors

Question Number : 5 Question Id : 1679435096 Question Type : MCQ Option Shuffling : Yes Display Question Number : Yes Single Line Question Option : No Option Orientation : Vertical

Correct : 1 Wrong : 0.25

Select the option that is related to the third term in the same way as the second term is related to the first term.

Blacksmith : Anvil : : Carpenter : _____

Options :

✖ Knife

✔ Saw

✖ Spade

✖ Needle

Question Number : 6 Question Id : 1679435097 Question Type : MCQ Option Shuffling : Yes Display Question Number : Yes Single Line Question Option : No Option Orientation : Vertical

Correct : 1 Wrong : 0.25

Read the following table and choose the alternative that can best replace the sign'?'.

11	8	361
15	6	441
12	?	484

Options :

✖ 9

✔ 10

✖ 12

✖ 13

Question Number : 7 Question Id : 1679435098 Question Type : MCQ Option Shuffling : Yes Display Question Number : Yes Single Line Question Option : No Option Orientation : Vertical

Correct : 1 Wrong : 0.25

Find the missing number in the below series.

1, 3, 7, 15, 31, 63, 127, 255, _____

Options :

✖ 501

✖ 505

✖ 510

✔ 511

Adda247 GET IT ON Google Play

Question Number : 8 Question Id : 1679435099 Question Type : MCQ Option Shuffling : Yes Display Question Number : Yes Single Line Question Option : No Option Orientation : Vertical

Correct : 1 Wrong : 0.25

In a certain code language, if BROWN is written as DTQYP, then what will be the code of YELLOW in that same language?

Options :

✖ ZHNNQY

✖ ZGNNQY

✔ AGNNQY

✖ AGMNQY

Question Number : 9 Question Id : 1679435100 Question Type : MCQ Option Shuffling : Yes Display Question Number : Yes Single Line Question Option : No Option Orientation : Vertical

Correct : 1 Wrong : 0.25

If in the English alphabet series, 'A' is written for 'A' and 'B'; 'B' is written for 'C' and 'D'; 'C' is written for 'E' and 'F'; 'D' is written for 'G' and 'H' and so on; then what will be the 5th letter from the right end of the new structure?

Options :

✔ I

✖ L

✖ K

✖ M

Adda247

Question Number : 10 Question Id : 1679435101 Question Type : MCQ Option Shuffling : Yes Display Question Number : Yes Single Line Question Option : No Option Orientation : Vertical

Correct : 1 Wrong : 0.25

Read the situation below carefully and decide the best possible logical course of action.

Your cousin desires to take your dictionary, which was gifted to you by your late grandfather. You would:

Options :

✖ give it to him without a hitch.

✖ give it to him but bicker about it.

✖ refuse him blankly.

✔ tell him about the sentimental value of the dictionary to you.

Adda247 GET IT ON Google Play

Question Number : 11 Question Id : 1679435102 Question Type : MCQ Option Shuffling : Yes Display Question Number : Yes Single Line Question Option : No Option Orientation : Vertical

Correct : 1 Wrong : 0.25

Mukesh ranked 16th from the top and 25th from the bottom among those who have passed in the annual examination in a class. If 5 students failed in the annual examination, what was the total number of students in that class?

Options :

✖ 41

✔ 45

✖ 46

✖ 50

Question Number : 12 Question Id : 1679435103 Question Type : MCQ Option Shuffling : Yes Display Question Number : Yes Single Line Question Option : No Option Orientation : Vertical

Correct : 1 Wrong : 0.25

Three years ago, the average age of Neena's family of 4 members was 15 years. A baby having been born, the average age of the family is the same today. Find the present age of the baby.

Options :

✖ 2 years

✖ 2.5 years

✔ 3 years

✖ 4 years

Adda247

Question Number : 13 Question Id : 1679435104 Question Type : MCQ Option Shuffling : Yes Display Question Number : Yes Single Line Question Option : No Option Orientation : Vertical

Correct : 1 Wrong : 0.25

Select the option that has the number of pairs sharing the same relationship as that exists between the number of pairs given below.

$\frac{4}{15} : \frac{5}{24} :$ _____ : _____

Options :

✖ $\frac{6}{36} : \frac{5}{24}$

✔ $\frac{8}{63} : \frac{9}{80}$

✖ $\frac{7}{49} : \frac{8}{63}$

Adda247 GET IT ON Google Play

✖ $\frac{9}{81} : \frac{10}{100}$

Question Number : 14 Question Id : 1679435105 Question Type : MCQ Option Shuffling : Yes Display Question Number : Yes Single Line Question Option : No Option Orientation : Vertical

Correct : 1 Wrong : 0.25

You are given a statement and two courses of actions. Choose the correct comment about the courses of actions from the given options below.

Statement:
The sale of 'X' branded TV has gone down considerably, causing great concern to the company.

Courses of Action:
I. The company should make a proper study of rival brands in the market.
II. The price of the product should be reduced and the quality must be improved.

Options :

✔ Only course of action I logically follows.

✖ Only course of action II logically follows.

✖ Either course of action I or action II logically follows.

✖ Neither course of action I nor action II follows.

Question Number : 15 Question Id : 1679435106 Question Type : MCQ Option Shuffling : Yes Display Question Number : Yes Single Line Question Option : No Option Orientation : Vertical

Correct : 1 Wrong : 0.25

In the question given below, there are two statements labelled as Assertion and Reason. Read them carefully and select the best option.

Assertion (A):
Many youngsters in our country are accepting jobs abroad.

Reason(R):
Persons with high technical skills have no scope in our country.

Options :

✔ A is true but R is false.

✖ A is false but R is true.

✖ Both A and R are true and R is the correct explanation of A.

✖ Both A and R are true and R is not the correct explanation of A.

Adda247 GET IT ON Google Play

Question Number : 16 Question Id : 1679435107 Question Type : MCQ Option Shuffling : Yes Display Question Number : Yes Single Line Question Option : No Option Orientation : Vertical

Correct : 1 Wrong : 0.25

Four years ago, the combined age of Harini and her mother was 44 years. Now, the ratio of their ages is 1 : 3. What is the present age of Harini's mother?

Options :

✖ 36 years

✖ 37 years

✔ 39 years

✖ 40 years

Question Number : 17 Question Id : 1679435108 Question Type : MCQ Option Shuffling : Yes Display Question Number : Yes Single Line Question Option : No Option Orientation : Vertical

Correct : 1 Wrong : 0.25

Read the following information carefully and answer the question given below.

L, M, N, O, P and Q are seated in a circle facing the centre. O is between Q and M. L is second to the left of O and second to the right of P.

Who among the following is facing O?

Options :

✖ L

✖ P

✖ M

✔ N

Adda247

Question Number : 18 Question Id : 1679435109 Question Type : MCQ Option Shuffling : Yes Display Question Number : Yes Single Line Question Option : No Option Orientation : Vertical

Correct : 1 Wrong : 0.25

One evening just before sunset, Kalai and Neela were talking to each other face to face. If Neela's shadow was exactly to her right side, which direction was Kalai facing?

Options :

✖ East

✖ West

✔ South

Adda247 GET IT ON Google Play

✖ North

Question Number : 19 Question Id : 1679435110 Question Type : MCQ Option Shuffling : Yes Display Question Number : Yes Single Line Question Option : No Option Orientation : Vertical

Correct : 1 Wrong : 0.25

Study the following table and choose the alternative that can best replace the sign '?'.

B3	E4	I7
L10	V5	A15
P9	Y11	?

Options :

✖ I20

✖ I21

✔ J20

✖ J21

Question Number : 20 Question Id : 1679435111 Question Type : MCQ Option Shuffling : Yes Display Question Number : Yes Single Line Question Option : No Option Orientation : Vertical

Correct : 1 Wrong : 0.25

Choose the option that shares the same relationship with the third term as shared by the second with the first term.

evtg : hsqj : : cxve : _____

Options :

✖ futg

✔ fush

✖ fsuh

✖ fhus

Adda247

General Awareness

Group Number :	2
Group Id :	16794343
Group Maximum Duration :	0
Group Minimum Duration :	0
Revisit allowed for view? :	No
Revisit allowed for edit? :	No
Break time:	0
Group Marks:	20

Adda247 GET IT ON Google Play

General Awareness

Section Id :	167943102
Section Number :	1
Section type :	Online
Mandatory or Optional:	Mandatory
Number of Questions:	20
Number of Questions to be attempted:	20
Section Marks:	20
Display Number Panel:	Yes
Group All Questions:	No

Sub-Section Number:	1
Sub-Section Id:	167943279
Question Shuffling Allowed :	Yes

Question Number : 21 Question Id : 1679435112 Question Type : MCQ Option Shuffling : Yes Display Question Number : Yes Single Line Question Option : No Option Orientation : Vertical

Correct : 1 Wrong : 0.25

Mahatma Gandhi started the Salt March on 12 March 1930 from:

Options :

✖ Champaran

✔ Sabarmati

✖ Sevagram

✖ Santiniketan

Adda247

Question Number : 22 Question Id : 1679435113 Question Type : MCQ Option Shuffling : Yes Display Question Number : Yes Single Line Question Option : No Option Orientation : Vertical

Correct : 1 Wrong : 0.25

Where did the infamous Jallianwala Bagh massacre take place in 1919?

Options :

✖ Ambala

✖ Pathankot

✔ Amritsar

✖ Lahore

Question Number : 23 Question Id : 1679435114 Question Type : MCQ Option Shuffling : Yes Display Question Number : Yes Single Line Question Option : No Option Orientation : Vertical

Adda247 GET IT ON Google Play

Correct : 1 Wrong : 0.25

The Buddhist Council that led to the final division of Buddhism into two parts, Hinayana and Mahayana, was held at which of the following site?

Options :

✖ Rajagriha

✔ Kashmir

✖ Vaishali

✖ Pataliputra

Question Number : 24 Question Id : 1679435115 Question Type : MCQ Option Shuffling : Yes Display Question Number : Yes Single Line Question Option : No Option Orientation : Vertical

Correct : 1 Wrong : 0.25

In which state is the Jaduguda uranium mine located?

Options :

✔ Jharkhand

✖ Bihar

✖ Madhya Pradesh

✖ Chhattisgarh

Question Number : 25 Question Id : 1679435116 Question Type : MCQ Option Shuffling : Yes Display Question Number : Yes Single Line Question Option : No Option Orientation : Vertical

Correct : 1 Wrong : 0.25

On which river is the Yeldari Dam built?

Options :

✔ Purna

✖ Bhima

✖ Maval

✖ Mula

Question Number : 26 Question Id : 1679435117 Question Type : MCQ Option Shuffling : Yes Display Question Number : Yes Single Line Question Option : No Option Orientation : Vertical

Correct : 1 Wrong : 0.25

An ordinance promulgated under Article 213 can be withdrawn by:

Options :

Adda247 GET IT ON Google Play

✖ the Chief Minister

✔ the Governor

✖ the Prime Minister

✖ the Attorney-General

Question Number : 27 Question Id : 1679435118 Question Type : MCQ Option Shuffling : Yes Display Question Number : Yes Single Line Question Option : No Option Orientation : Vertical

Correct : 1 Wrong : 0.25

_____ presides over a joint sitting of both Houses of Parliament.

Options :

✔ The Speaker of the Lok Sabha

✖ The Chairman of the Rajya Sabha

✖ The President of India

✖ The Prime Minister of India

Question Number : 28 Question Id : 1679435119 Question Type : MCQ Option Shuffling : Yes Display Question Number : Yes Single Line Question Option : No Option Orientation : Vertical

Correct : 1 Wrong : 0.25

Some members of the Legislative Council of a State are nominated by:

Options :

✔ the Governor

✖ the Chief Minister

✖ the Vice-President

✖ the Prime Minister

Question Number : 29 Question Id : 1679435120 Question Type : MCQ Option Shuffling : Yes Display Question Number : Yes Single Line Question Option : No Option Orientation : Vertical

Correct : 1 Wrong : 0.25

Which among the following hubs are at the core of NITI Aayog's creation?

(I) Team India Hub
(II) Knowledge and Innovation Hub
(III) Culture Hub

Adda247 GET IT ON Google Play

Options :

✖ Only I

✖ II and III

✖ I and III

✔ I and II

Question Number : 30 Question Id : 1679435121 Question Type : MCQ Option Shuffling : Yes Display Question Number : Yes Single Line Question Option : No Option Orientation : Vertical

Correct : 1 Wrong : 0.25

Where was the Central Office of the RBI located when it was initially established?

Options :

✖ Mumbai

✖ Delhi

✔ Kolkata

✖ Chennai

Question Number : 31 Question Id : 1679435122 Question Type : MCQ Option Shuffling : Yes Display Question Number : Yes Single Line Question Option : No Option Orientation : Vertical

Correct : 1 Wrong : 0.25

With which of the following instruments is the musician Tulsidas Borkar associated?

Options :

✖ Tabla

✖ Shehnai

✖ Flute

✔ Harmonium

Question Number : 32 Question Id : 1679435123 Question Type : MCQ Option Shuffling : Yes Display Question Number : Yes Single Line Question Option : No Option Orientation : Vertical

Correct : 1 Wrong : 0.25

The renowned classical singer Uday Bhawalkar is an exponent of which form of Hindustani classical music?

Options :

✖ Tarana

Adda247 GET IT ON Google Play

✔ Dhrupad

✖ Thumri

✖ Ghazal

Question Number : 33 Question Id : 1679435124 Question Type : MCQ Option Shuffling : Yes Display Question Number : Yes Single Line Question Option : No Option Orientation : Vertical

Correct : 1 Wrong : 0.25

To which state does the folk dancer Gulabi Sapera belong?

Options :

✔ Rajasthan

✖ Chhattisgarh

✖ Jharkhand

✖ Odisha

Question Number : 34 Question Id : 1679435125 Question Type : MCQ Option Shuffling : Yes Display Question Number : Yes Single Line Question Option : No Option Orientation : Vertical

Correct : 1 Wrong : 0.25

The 2018 Commonwealth Games was hosted by _____.

Options :

✖ India

✔ Australia

✖ Pakistan

✖ United Kingdom

Question Number : 35 Question Id : 1679435126 Question Type : MCQ Option Shuffling : Yes Display Question Number : Yes Single Line Question Option : No Option Orientation : Vertical

Correct : 1 Wrong : 0.25

Who among the following is the only Indian to win an individual gold medal in Olympics?

Options :

✖ Leander Peas

✖ Saina Nehwal

Adda247 GET IT ON Google Play

✔ Abhinav Bindra

✖ Sushil Kumar

Question Number : 36 Question Id : 1679435127 Question Type : MCQ Option Shuffling : Yes Display Question Number : Yes Single Line Question Option : No Option Orientation : Vertical

Correct : 1 Wrong : 0.25

The loudness of sound depends on:

Options :

✔ Amplitude

✖ Frequency

✖ Time period

✖ Altitude

Question Number : 37 Question Id : 1679435128 Question Type : MCQ Option Shuffling : Yes Display Question Number : Yes Single Line Question Option : No Option Orientation : Vertical

Correct : 1 Wrong : 0.25

Who among the following is the Managing Director of the IMF?

Options :

✖ Mark Wilson

✖ James Anding

✔ Christine Lagarde

✖ Trevor Bull

Question Number : 38 Question Id : 1679435129 Question Type : MCQ Option Shuffling : Yes Display Question Number : Yes Single Line Question Option : No Option Orientation : Vertical

Correct : 1 Wrong : 0.25

World's smallest land fern named Malvi's adder's-tongue fern has been discovered in:

Options :

✔ Gujarat

✖ Madhya Pradesh

✖ Jharkhand

✖ Goa

Question Number : 39 Question Id : 1679435130 Question Type : MCQ Option Shuffling : Yes Display Question Number : Yes Single Line Question Option : No Option Orientation : Vertical

Correct : 1 Wrong : 0.25

What was the rank occupied by China in the list of top military spenders in the world in 2017?

Options :

✖ 3

✖ 7

✔ 2

✖ 9

Question Number : 40 Question Id : 1679435131 Question Type : MCQ Option Shuffling : Yes Display Question Number : Yes Single Line Question Option : No Option Orientation : Vertical

Correct : 1 Wrong : 0.25

Indu Malhotra recently became the _____ woman Judge to be elevated directly from the Bar.

Options :

✖ fifth

✔ first

✖ seventh

✖ ninth

Arithmetic Ability

Group Number :	3
Group Id :	16794344
Group Maximum Duration :	0
Group Minimum Duration :	0
Revisit allowed for view? :	No
Revisit allowed for edit? :	No
Break time:	0
Group Marks:	20

Arithmetic Ability

Section Id :	167943103
Section Number :	1
Section type :	Online

Mandatory or Optional:	Mandatory
Number of Questions:	17
Number of Questions to be attempted:	17
Section Marks:	20
Display Number Panel:	Yes
Group All Questions:	No

Sub-Section Number:	1
Sub-Section Id:	167943280
Question Shuffling Allowed :	Yes

Question Number : 41 Question Id : 1679435132 Question Type : MCQ Option Shuffling : Yes Display Question Number : Yes Single Line Question Option : No Option Orientation : Vertical

Correct : 1 Wrong : 0.25

When a number is divided successively by 4, 5 and 6, the remainders are 2, 3 and 5, respectively, and the last quotient is 7. If the same number is divided by 53, the remainder will be:

Options :

✖ 3

✖ 2

✖ 1

✔ 0

Question Number : 42 Question Id : 1679435133 Question Type : MCQ Option Shuffling : Yes Display Question Number : Yes Single Line Question Option : No Option Orientation : Vertical

Correct : 1 Wrong : 0.25

The value of $\left(\frac{3}{11} \times 2.\overline{4} \times 0.\overline{6}\right) \times \left(\frac{0.1\overline{6}}{0.8\overline{3}}\right) \div \frac{0.\overline{09} \times 0.\overline{7}}{0.\overline{3} \times 0.25} \times 9$ is:

Options :

✖ $\frac{11}{60}$

✔ $\frac{11}{135}$

✖ $\frac{16}{165}$

✖ $\frac{16}{55}$

Question Number : 43 Question Id : 1679435134 Question Type : MCQ Option Shuffling : Yes Display Question Number : Yes Single Line Question Option : No Option Orientation : Vertical

Adda247 GET IT ON Google Play

Correct : 1 Wrong : 0.25

If $\frac{8\sqrt{5}}{\sqrt{10}-\sqrt{2}} - \frac{5\sqrt{2}}{\sqrt{10}-\sqrt{5}} - \frac{3\sqrt{10}}{\sqrt{2}-\sqrt{5}} + \frac{1}{2-\sqrt{2}} = a + b\sqrt{2}$, then the value of $(15a - 2b)$ is:

Options :

✔ -6

✖ -3

✖ 3

✖ 6

Question Number : 44 Question Id : 1679435135 Question Type : MCQ Option Shuffling : Yes Display Question Number : Yes Single Line Question Option : No Option Orientation : Vertical

Correct : 1 Wrong : 0.25

The value of $\frac{1\frac{1}{2} \text{ of } 2\frac{1}{4} \div 1\frac{1}{8} \times 2\frac{2}{5}}{\frac{3}{5}+\frac{2}{3}} \div \frac{\frac{2}{3} \div \frac{3}{4} \text{ of } \frac{5}{6}}{\frac{2}{3} \div \frac{3}{4} \times \frac{5}{6}}$ lies between:

Options :

✖ 1 and 2

✖ 2 and 3

✔ 3 and 4

✖ 4 and 5

Question Number : 45 Question Id : 1679435136 Question Type : MCQ Option Shuffling : Yes Display Question Number : Yes Single Line Question Option : No Option Orientation : Vertical

Correct : 1 Wrong : 0.25

A group of boys and girls took a test. If $\frac{2}{3}$ of the number of girls and $\frac{3}{5}$ of the number of boys passed the test and if an equal number of boys and girls passed the test, then what fraction of the total number of boys and girls passed the test?

Options :

✖ $\frac{5}{8}$

✔ $\frac{12}{19}$

✖ $\frac{7}{8}$

$\frac{14}{19}$

Question Number : 46 Question Id : 1679435137 Question Type : MCQ Option Shuffling : Yes Display Question Number : Yes Single Line Question Option : No Option Orientation : Vertical

Correct : 1 Wrong : 0.25

Three years earlier, the ratio of the ages of Sudha and Karan was 7 : 1. Three years hence, the ratio of the ages of Sudha and Karan will be 4 : 1. What will the ratio of the ages of Sudha and Karan 7 years from now?

Options :

7 : 2

9 : 2

13 : 4

15 : 4

Question Number : 47 Question Id : 1679435138 Question Type : MCQ Option Shuffling : Yes Display Question Number : Yes Single Line Question Option : No Option Orientation : Vertical

Correct : 1 Wrong : 0.25

In an examination, A obtained 50% more marks than B, B got $16\frac{2}{3}$% less marks than C and C obtained $33\frac{1}{3}$% more marks than D. If A received 160 marks out of a total marks of 400, then what percentage of marks was obtained by D in the examination?

Options :

24

25

30

32

Question Number : 48 Question Id : 1679435139 Question Type : MCQ Option Shuffling : Yes Display Question Number : Yes Single Line Question Option : No Option Orientation : Vertical

Correct : 1 Wrong : 0.25

Neeraj sells an article after allowing a discount of 20% on its marked price. If he sells it after offering another discount of the same value, the selling price of the article becomes ₹ 540. What will be the selling price of the article if a single discount of 30% is given on its marked price?

Options :

₹ 560

₹ 580

Adda247 GET IT ON Google Play

✖ ₹ 600

✔ ₹ 630

Question Number : 49 Question Id : 1679435140 Question Type : MCQ Option Shuffling : Yes Display Question Number : Yes Single Line Question Option : No Option Orientation : Vertical

Correct : 1 Wrong : 0.25

Surekha borrows a sum of ₹ 48,000 at 15% per annum, interest being compounded annually. She repays a certain amount at the end of 1 year and repays the balance amount of ₹ 36,570 at the end of the second year to clear the loan and interest. What amount did she pay at the end of the first year?

Options :

✖ ₹ 11,430

✔ ₹ 23,400

✖ ₹ 24,600

✖ ₹ 24,860

Question Number : 50 Question Id : 1679435141 Question Type : MCQ Option Shuffling : Yes Display Question Number : Yes Single Line Question Option : No Option Orientation : Vertical

Correct : 1 Wrong : 0.25

If the LCM and HCF of the numbers 72, 120 and y are 3960 and 24 respectively, then the sum of the digits of the least value of y will be:

Options :

✖ 11

✔ 12

✖ 13

✖ 18

Question Number : 51 Question Id : 1679435142 Question Type : MCQ Option Shuffling : Yes Display Question Number : Yes Single Line Question Option : No Option Orientation : Vertical

Correct : 1 Wrong : 0.25

The sum of certain 3-digit numbers is 270 and their HCF is 18. What is the LCM of all those numbers?

Options :

✖ 792

✖ 468

Adda247 GET IT ON Google Play

✖ 504

✔ 1008

Question Number : 52 Question Id : 1679435143 Question Type : MCQ Option Shuffling : Yes Display Question Number : Yes Single Line Question Option : No Option Orientation : Vertical

Correct : 1 Wrong : 0.25

A sphere has a radius of $250\sqrt{3}$ cm. A large cube is fitted within it. Now, a large sphere is fitted within the cube. What is the ratio of the volume of the smaller sphere to that of the original sphere?

Options :

✖ $1 : 2\sqrt{3}$

✔ $1 : 3\sqrt{3}$

✖ $1 : 3$

✖ $1 : 2$

Question Number : 53 Question Id : 1679435144 Question Type : MCQ Option Shuffling : Yes Display Question Number : Yes Single Line Question Option : No Option Orientation : Vertical

Correct : 1 Wrong : 0.25

The time taken by a person to row a certain distance downstream is $\frac{2}{3}$ of the time taken to row the same distance upstream. If the product of the speeds of the person and the current is numerically equal to 20 (when considered in km/h), then the difference between the speed of the person and that of the current (in km/h) is:

Options :

✖ $10\frac{1}{3}$

✔ 8

✖ $5\frac{1}{2}$

✖ 4

Question Number : 54 Question Id : 1679435145 Question Type : MCQ Option Shuffling : Yes Display Question Number : Yes Single Line Question Option : No Option Orientation : Vertical

Correct : 1 Wrong : 0.25

A, B and C are three pipes attached to a tank. A can fill the tank in 10 minutes and B in 20 minutes, whereas C is a waste pipe that can empty a fully filled tank in $12\frac{1}{2}$ minutes. Pipes A and C are turned on at 9 a.m. but at 9:30 a.m. Pipe A is turned off and Pipe B is turned on. At what time will the tank be emptied?

Options :

Adda247 GET IT ON Google Play

✖ 9:40 a.m.

✖ 9:45 a.m.

✔ 9:50 a.m.

✖ 10:00 a.m.

Sub-Section Number:	2
Sub-Section Id:	167943281
Question Shuffling Allowed :	Yes

Question Id : 1679435146 Question Type : COMPREHENSION Sub Question Shuffling Allowed : Yes Group Comprehension Questions : No

Question Numbers : (55 to 56)

Question Label : Comprehension

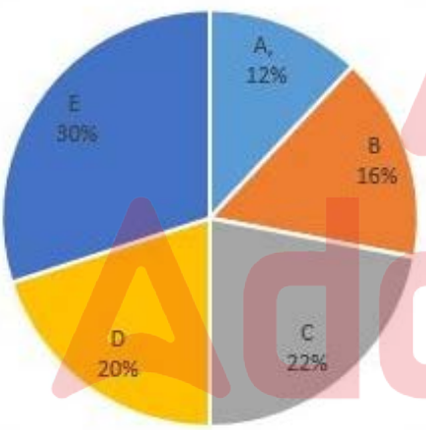

Study the following pie chart and table and answer the questions that follow.

Percentage breakup of students in different schools

Total number of students = 7650

The following table shows the ratio of boys to girls in different schools.

School	Boys : Girls
A	9 : 8
B	11 : 13
C	6 : 5
D	8 : 7
E	3 : 2

Sub questions

Adda247 GET IT ON Google Play

Question Number : 55 Question Id : 1679435147 Question Type : MCQ Option Shuffling : Yes Display Question Number : Yes Single Line Question Option : No Option Orientation : Vertical

Correct : 1 Wrong : 0.25

The total number of girls in schools A, B and C is what per cent of the total number of students in the five schools (correct to one decimal place)?

Options :

✗ 22.4%

✗ 26.6%

✓ 24.3%

✗ 24.8%

Question Number : 56 Question Id : 1679435148 Question Type : MCQ Option Shuffling : Yes Display Question Number : Yes Single Line Question Option : No Option Orientation : Vertical

Correct : 1 Wrong : 0.25

The total number of boys in school E is equal to the total number of girls in schools:

Options :

✗ A and D

✓ B and D

✗ B and C

✗ C and D

Adda247

Sub-Section Number:	3
Sub-Section Id:	167943282
Question Shuffling Allowed :	Yes

Question Id : 1679435149 Question Type : COMPREHENSION Sub Question Shuffling Allowed : Yes Group Comprehension Questions : No

Question Numbers : (57 to 58)

Question Label : Comprehension

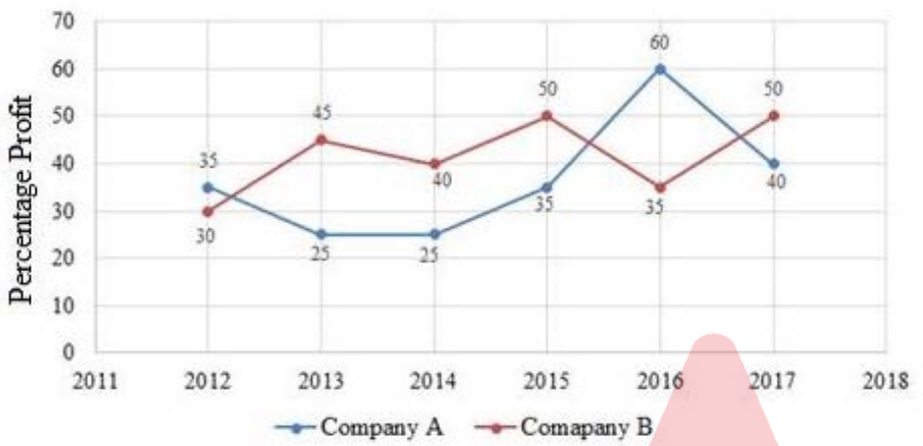

Study the following graph and answer the questions that follow:

Percentage profit earned by companies A and B over the years

$$\text{Percentage profit} = \frac{\text{Income} - \text{Expenditure}}{\text{Expenditure}} \times 100$$

Sub questions

Question Number : 57 Question Id : 1679435150 Question Type : MCQ Option Shuffling : Yes Display Question Number : Yes Single Line Question Option : No Option Orientation : Vertical

Correct : 1 Wrong : 0.25

The ratio of expenditures of companies A and B in 2015 was 4 : 5. What was the ratio of their incomes in that year?

Options :

✖ 7 : 10

✖ 56 : 75

✖ 27 : 40

✔ 18 : 25

Question Number : 58 Question Id : 1679435151 Question Type : MCQ Option Shuffling : Yes Display Question Number : Yes Single Line Question Option : No Option Orientation : Vertical

Correct : 1 Wrong : 0.25

If the expenditures of companies A and B in 2014 were equal and the total income of A and B was ₹ 318 crores, then what was the total expenditure (in ₹ crores) of the two companies in that year?

Options :

✔ 240

248

250

258

Sub-Section Number: 4
Sub-Section Id: 167943283
Question Shuffling Allowed : Yes

Question Id : 1679435152 Question Type : COMPREHENSION Sub Question Shuffling Allowed : Yes Group Comprehension Questions : No

Question Numbers : (59 to 60)

Question Label : Comprehension

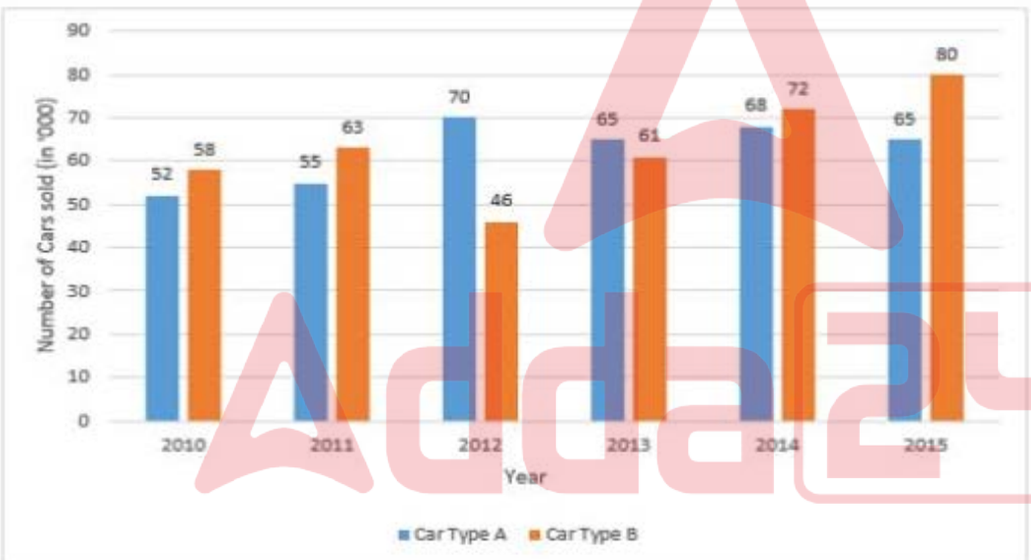

Study the following bar graph and answer the question that follows:

Number of two types of cars sold by a company over the years

Sub questions

Question Number : 59 Question Id : 1679435153 Question Type : MCQ Option Shuffling : Yes Display Question Number : Yes Single Line Question Option : No Option Orientation : Vertical

Correct : 1 Wrong : 0.25

In how many years will the sale of B type of cars be more than the average number of A type of cars per year sold by the company in the given years?

Options :

2 years

3 years

Adda247 GET IT ON Google Play

✖ 4 years

✖ 1 year

Question Number : 60 Question Id : 1679435154 Question Type : MCQ Option Shuffling : Yes Display Question Number : Yes Single Line Question Option : No Option Orientation : Vertical

Correct : 1 Wrong : 0.25

The total number of A type of cars sold by the company in 2010, 2012 and 2014 is what per cent less than the total number of B type of cars sold in 2011, 2013 and 2015 (correct to one decimal place)?

Options :

✖ 5.8%

✖ 8.4%

✖ 7.2%

✔ 6.9%

General English

Group Number :	4
Group Id :	16794345
Group Maximum Duration :	0
Group Minimum Duration :	0
Revisit allowed for view? :	No
Revisit allowed for edit? :	No
Break time:	0
Group Marks:	20

General English

Section Id :	167943104
Section Number :	1
Section type :	Online
Mandatory or Optional:	Mandatory
Number of Questions:	16
Number of Questions to be attempted:	16
Section Marks:	20
Display Number Panel:	Yes
Group All Questions:	No

Sub-Section Number:	1

Adda247 GET IT ON Google Play

Sub-Section Id: 167943284
Question Shuffling Allowed : Yes

Question Number : 61 Question Id : 1679435155 Question Type : MCQ Option Shuffling : Yes Display Question Number : Yes Single Line Question Option : No Option Orientation : Vertical
Correct : 1 Wrong : 0.25

Choose the correct synonym of:

apology

Options :

✔ regret

✖ answer

✖ kindness

✖ denial

Question Number : 62 Question Id : 1679435156 Question Type : MCQ Option Shuffling : Yes Display Question Number : Yes Single Line Question Option : No Option Orientation : Vertical
Correct : 1 Wrong : 0.25

Choose the correct antonym of:

spiritual

Options :

✖ human

✖ heavenly

✔ material

✖ temporary

Question Number : 63 Question Id : 1679435157 Question Type : MCQ Option Shuffling : Yes Display Question Number : Yes Single Line Question Option : No Option Orientation : Vertical
Correct : 1 Wrong : 0.25

Choose the correct antonym of the underlined word to fill in the blank.

We expected to buy the plot at a good <u>discount</u> but it turned out to be available at a _____ as it was a corner plot.

Options :

✖ surplus

✖ growth

Adda247 GET IT ON Google Play

✖ deficit

✔ premium

Question Number : 64 Question Id : 1679435158 Question Type : MCQ Option Shuffling : Yes Display Question Number : Yes Single Line Question Option : No Option Orientation : Vertical

Correct : 1 Wrong : 0.25

Fill in the blank with the correct word:

The Manager was busy in an urgent meeting with _____ M.P. from Odisha who wanted to discuss a new project in his state.

Options :

✖ a

✖ someone

✔ an

✖ any

Question Number : 65 Question Id : 1679435159 Question Type : MCQ Option Shuffling : Yes Display Question Number : Yes Single Line Question Option : No Option Orientation : Vertical

Correct : 1 Wrong : 0.25

Fill in the blank with the appropriate word:

We _____ to cancel the meeting as it is raining hard for the last 3 hours.

Options :

✖ having

✖ has

✔ have

✖ going

Question Number : 66 Question Id : 1679435160 Question Type : MCQ Option Shuffling : Yes Display Question Number : Yes Single Line Question Option : No Option Orientation : Vertical

Correct : 1 Wrong : 0.25

Fill in the blank with the appropriate word(s):

The participants gave _____ beautiful performance that it was difficult to decide whose performance was the best.

Options :

✔ such a

Adda247 GET IT ON Google Play

✖ so

✖ such

✖ too

Question Number : 67 Question Id : 1679435161 Question Type : MCQ Option Shuffling : Yes Display Question Number : Yes Single Line Question Option : No Option Orientation : Vertical

Correct : 1 Wrong : 0.25

In the following sentence four words or phrases have been underlined. One of them is incorrect. Choose the INCORRECT word or phrase from the given options.

When you talk on the telephone, the quality of your voice and your ability to express yourself clear and concise are very important.

Options :

✖ on the telephone

✖ quality of

✖ to express yourself

✔ clear and concise

Question Number : 68 Question Id : 1679435162 Question Type : MCQ Option Shuffling : Yes Display Question Number : Yes Single Line Question Option : No Option Orientation : Vertical

Correct : 1 Wrong : 0.25

In the following sentences four words or phrases have been underlined. One of them is incorrect. Choose the INCORRECT word or phrase from the given options.

Behaviour problems among school children are on the increasing. It has therefore become mandatory for every school to keep a school counsellor to counsel students going through stress.

Options :

✔ on the increasing

✖ become mandatory

✖ to keep

✖ going through stress

Question Number : 69 Question Id : 1679435163 Question Type : MCQ Option Shuffling : Yes Display Question Number : Yes Single Line Question Option : No Option Orientation : Vertical

Correct : 1 Wrong : 0.25

Adda247 GET IT ON Google Play

Choose the passive voice form of the given sentence.

My employers treated me with great respect as I was hard working and efficient.

Options :

✗ I was being treated with great respect by my employers as I was hard working and efficient.

✗ My employers were treating me well as I was hard working and efficient.

✓ I was treated with great respect by my employers as I was hard working and efficient.

✗ My employers said they treated me with great respect as I was hard working and efficient.

Question Number : 70 Question Id : 1679435164 Question Type : MCQ Option Shuffling : Yes Display Question Number : Yes Single Line Question Option : No Option Orientation : Vertical

Correct : 1 Wrong : 0.25

Choose the most appropriate indirect speech for the following sentence:

Savita said to her son, "Be careful not to use your mobile while you are driving. It can be very dangerous".

Options :

✓ Savita advised her son to be careful not to use his mobile while he was driving as it could be very dangerous.

✗ Savita was advising her son to be careful not to use his mobile while he was driving as it could be very dangerous.

✗ Her son was advised by Savita to be careful not to use his mobile while he was driving as it could be very dangerous.

✗ Savita has advised her son to be careful not to use his mobile while he is driving as it can be very dangerous.

Adda247

Question Number : 71 Question Id : 1679435165 Question Type : MCQ Option Shuffling : Yes Display Question Number : Yes Single Line Question Option : No Option Orientation : Vertical

Correct : 1 Wrong : 0.25

Choose the best option to combine the given sentences:

It rained heavily yesterday. The weather is still very hot and unpleasant.

Options :

✗ It rained heavily yesterday even though the weather is hot and pleasant.

✗ In case it rained heavily yesterday the weather is very hot and unpleasant.

✓ Although it rained heavily yesterday, the weather is very hot and unpleasant.

✗ Since it rained heavily yesterday the weather is very hot and unpleasant.

Adda247 GET IT ON Google Play

Question Number : 72 Question Id : 1679435166 Question Type : MCQ Option Shuffling : Yes Display Question Number : Yes Single Line Question Option : No Option Orientation : Vertical

Correct : 1 Wrong : 0.25

Choose the sentence that is correctly punctuated:

Options :

✔ The airhostess said to Ratna, "Please switch off your mobile immediately. We are about to take off."

✖ The airhostess said to Ratna please switch off your mobile immediately. We are about to take off.

✖ The airhostess said to Ratna "Please switch off your mobile immediately. We are about to take off."

✖ The airhostess said to Ratna "please switch off your mobile immediately we are about to take off."

Question Number : 73 Question Id : 1679435167 Question Type : MCQ Option Shuffling : Yes Display Question Number : Yes Single Line Question Option : No Option Orientation : Vertical

Correct : 1 Wrong : 0.25

Choose the word that is correctly spelt:

Options :

✖ bankwet

✖ architechture

✖ accidetaly

✔ correspondence

Adda247

Question Number : 74 Question Id : 1679435168 Question Type : MCQ Option Shuffling : Yes Display Question Number : Yes Single Line Question Option : No Option Orientation : Vertical

Correct : 1 Wrong : 0.25

Fill in the blank with the appropriate words:

The _____ in my life came when I earned a scholarship for higher education and worked very hard to get a degree in Management.

Options :

✖ bed of roses

✖ makeover

✔ turning point

✖ pull through

Adda247 GET IT ON Google Play

Question Number : 75 Question Id : 1679435169 Question Type : MCQ Option Shuffling : Yes Display Question Number : Yes Single Line Question Option : No Option Orientation : Vertical

Correct : 1 Wrong : 0.25

Fill in the blank with the appropriate words:

The oratorical skills she displayed in her _____ impressed the audience.

Options :

✔ maiden speech

✖ crocodile's tears

✖ leap in the dark

✖ left handed compliment

Sub-Section Number:	2
Sub-Section Id:	167943285
Question Shuffling Allowed :	Yes

Question Id : 1679435170 Question Type : COMPREHENSION Sub Question Shuffling Allowed : Yes Group Comprehension Questions : No

Question Numbers : (76 to 80)

Question Label : Comprehension

Adda247

Adda247 GET IT ON Google Play

On the basis of your reading of the following passage answer the questions given:

The education that has prevailed in the past is insufficient, incomplete and superficial. It only creates people who can earn their livelihood but it does not give any insight into living itself. It is not only incomplete, it is harmful too — because it is based on competition. Any type of competition is violent deep down and creates people who are unloving. Their whole effort is to be achievers — of name, fame and all kinds of ambitions. That destroys their joys; that destroys their friendliness. Education up to now has been goal-oriented: learning is not important; what is important is the examination that will come a year later. It makes the future more important than the present.

There should not be any kind of examination as part of education, but every-day, every-hour observation by the teachers. Nobody fails, nobody passes. So, examinations will not have any place. That will change the whole perspective from the future to the present.

I divide education into five dimensions. The first is informative, like history, geography, etc. which can be dealt with by television and computer together. The second part should be sciences. They can be imparted by television and computer too.

And the third will be what is missing in present-day education, the art of living. People have taken it for granted that they know what love is. They don't know. . . and by the time they know, it is too late. Every child should be helped to transform his anger, hatred and jealousy into love. The fourth dimension should be of art and creativity: painting, music, craftsmanship, pottery — anything that is creative. And the fifth dimension should be the art of dying. In this fifth dimension will be all the meditations, so that you can know there is no death, so that you can become aware of an eternal life inside you.

Sub questions

Question Number : 76 Question Id : 1679435171 Question Type : MCQ Option Shuffling : Yes Display Question Number : Yes Single Line Question Option : No Option Orientation : Vertical

Correct : 1 Wrong : 0.25

What is the problem with education today?

Options :

✗ It lays a lot of stress on learning.

✗ Students compete to do better and achieve their goals.

✓ It has surface value but is not complete.

People learn skills to earn their living.

Question Number : 77 Question Id : 1679435172 Question Type : MCQ Option Shuffling : Yes Display Question Number : Yes Single Line Question Option : No Option Orientation : Vertical

Correct : 1 Wrong : 0.25

The impact of too much competition is that students learn to be:

Options :

joyful

✔ violent

friendly

creative

Question Number : 78 Question Id : 1679435173 Question Type : MCQ Option Shuffling : Yes Display Question Number : Yes Single Line Question Option : No Option Orientation : Vertical

Correct : 1 Wrong : 0.25

'**That** will change the whole perspective from the future to the present.' What does **that** refer to?

Options :

✔ Doing away with exams

Everyone passing

No one failing

Thinking about the present

Question Number : 79 Question Id : 1679435174 Question Type : MCQ Option Shuffling : Yes Display Question Number : Yes Single Line Question Option : No Option Orientation : Vertical

Correct : 1 Wrong : 0.25

'And the fifth dimension should be the art of dying.' This implies that students should be taught _____.

Options :

how to do meditation and die

about the suffering caused by death

Adda247 GET IT ON Google Play

✔ about life being everlasting

✖ how to live a long life

Question Number : 80 Question Id : 1679435175 Question Type : MCQ Option Shuffling : Yes Display Question Number : Yes Single Line Question Option : No Option Orientation : Vertical

Correct : 1 Wrong : 0.25

What message does the writer convey through this article?

Options :

✖ Education must give students a lot of information and increase their well-being.

✖ Students must learn to become great scientists and historians.

✔ Education must create true understanding of life and death.

✖ Students must have a sense of pride in learning many things.

General Hindi

Group Number :	5
Group Id :	16794346
Group Maximum Duration :	0
Group Minimum Duration :	0
Revisit allowed for view? :	No
Revisit allowed for edit? :	No
Break time:	0
Group Marks:	20

General Hindi

Section Id :	167943105
Section Number :	1
Section type :	Online
Mandatory or Optional:	Mandatory
Number of Questions:	16
Number of Questions to be attempted:	16
Section Marks:	20
Display Number Panel:	Yes
Group All Questions:	No

Adda247 GET IT ON Google Play

Sub-Section Number: 1
Sub-Section Id: 167943286
Question Shuffling Allowed : Yes

Question Id : 1679435176 Question Type : COMPREHENSION Sub Question Shuffling Allowed : Yes Group Comprehension Questions : No

Question Numbers : (81 to 85)

Question Label : Comprehension

निम्नलिखित गद्यांश को पढ़कर पूछे गए प्रश्नों के उत्तर लिखिए।

राजनीति ने भ्रष्टाचार का पूरा-पूरा साथ दिया है। आज राजनेताओं की पूरी पीढ़ी ही भ्रष्ट है। सत्ता पाने के बाद हमारे नेताओं को यह आशंका सताती रहती है कि पता नहीं फिर उन्हें यह सत्ता-सुख नसीब हो या न हो ,इसलिए ये अधिक-से-अधिक धन एकत्रित कर लेना चाहती हैं। भारत सरकार ने भ्रष्टाचार के उन्मूलन के लिए' आचार-संहिता 'तैयार की। काम-काज योजना का ऐलान हुआ है। मगर परिणाम कुछ भी नहीं, क्योंकि सुधार घर से आरंभ होता है। आज हमारे देश के कर्णधार नेता लंबे-लंबे भाषण झाड़ते हैं ,बड़ी-बड़ी घोषणाएँ करते हैं ,परंतु इसका कोई असर नहीं होता। भ्रष्टाचार को रोकने के लिए जहाँ हमारे नेताओं को" पर उपदेश कुशल बहुतेरे "की नीति को त्यागना पड़ेगा ,वहाँ नागरिकों को भी आत्म-संयम से काम लेना होगा। आज नैतिकता को बढ़ावा देने की आवश्यकता है। सरकार का कर्तव्य है कि वह निष्पक्ष व्यक्तियों की जाँच समिति बनाए ,जो सबसे पहले बड़े लोगों पर आरोपों की जाँच करें। भ्रष्टाचार की जड़ें हमारे जीवन के प्रत्येक क्षेत्र में फैल चुकी हैं। इस रोग के निदान के लिए आवश्यक है कि समाज को आर्थिक विषमता के जाल से निकला जाए।

Sub questions

Question Number : 81 Question Id : 1679435177 Question Type : MCQ Option Shuffling : Yes Display Question Number : Yes Single Line Question Option : No Option Orientation : Vertical

Correct : 1 Wrong : 0.25

भ्रष्टाचार को बढ़ावा दिया है:

Options :

✗ समाज ने

✓ राजनीति ने

✖ शिक्षा ने

✖ विदेशों ने

Question Number : 82 Question Id : 1679435178 Question Type : MCQ Option Shuffling : Yes Display Question Number : Yes Single Line Question Option : No Option Orientation : Vertical

Correct : 1 Wrong : 0.25

'उन्मूलन' शब्द का अर्थ है:

Options :

✖ मूल भाव

✔ जड़ से उखाड़ना

✖ ऊँचे मूल्य

✖ रोकना

Question Number : 83 Question Id : 1679435179 Question Type : MCQ Option Shuffling : Yes Display Question Number : Yes Single Line Question Option : No Option Orientation : Vertical

Correct : 1 Wrong : 0.25

सरकार ने तैयार की है:

Options :

✔ आचार संहिता

✖ सदाचार समिति

✖ आचरण पद्धति

✖ वैचारिक शुद्धि

Question Number : 84 Question Id : 1679435180 Question Type : MCQ Option Shuffling : Yes Display Question Number : Yes Single Line Question Option : No Option Orientation : Vertical

Correct : 1 Wrong : 0.25

भाषण झाड़ते हैं, ... घोषणाएँ करते हैं, ... वाक्य में है:

Options :

✖ करुणा

Adda247 GET IT ON Google Play

✔ आक्रोश

✖ भर्तस्ना

✖ विलाप

Question Number : 85 Question Id : 1679435181 Question Type : MCQ Option Shuffling : Yes Display Question Number : Yes Single Line Question Option : No Option Orientation : Vertical

Correct : 1 Wrong : 0.25

भ्रष्टाचार फैल चूका है:

Options :

✖ राजनीति में

✖ अफसरशाही में

✖ ठेकेदारी में

✔ प्रत्येक क्षेत्र में

Sub-Section Number:	2
Sub-Section Id:	167943287
Question Shuffling Allowed :	Yes

Question Number : 86 Question Id : 1679435182 Question Type : MCQ Option Shuffling : Yes Display Question Number : Yes Single Line Question Option : No Option Orientation : Vertical

Correct : 1 Wrong : 0.25

निम्नलिखित में से तत्सम शब्द छाँटिए:

Options :

✖ हाथ

✖ गात

✔ वर्षा

✖ प्यास

Question Number : 87 Question Id : 1679435183 Question Type : MCQ Option Shuffling : Yes Display Question Number : Yes Single Line Question Option : No Option Orientation : Vertical

Correct : 1 Wrong : 0.25

निम्नलिखित शब्दों में से तद्भव शब्द चुनिए:

Options :

✖ नग्न

✖ पत्र

✔ अँगूठा

✖ मित्र

Question Number : 88 Question Id : 1679435184 Question Type : MCQ Option Shuffling : Yes Display Question Number : Yes Single Line Question Option : No Option Orientation : Vertical

Correct : 1 Wrong : 0.25

'कनकलता 'शब्द में कौन सा समास है?

Options :

✖ अव्ययीभाव

✔ कर्मधारय

✖ द्विगु

✖ बहुब्रीहि

Question Number : 89 Question Id : 1679435185 Question Type : MCQ Option Shuffling : Yes Display Question Number : Yes Single Line Question Option : No Option Orientation : Vertical

Correct : 1 Wrong : 0.25

'अच्छिन्त' शब्द में संधि है:

Options :

✔ संजन संधि

✖ विसर्ग संधि

✖ यण् संधि

✖ वृद्धि संधि

Note: For this question, discrepancy is found in question/answer. So,this question is ignored for all candidates.

Question Number : 90 Question Id : 1679435186 Question Type : MCQ Option Shuffling : Yes Display Question Number : Yes Single Line Question Option : No Option Orientation : Vertical

Correct : 1 Wrong : 0.25

'साधु' शब्द का बहुवचन (अविभक्तिक) बनेगा:

Options :

✔ साधु

✖ साधू

✖ साधुओं

✖ साधुओ

Question Number : 91 Question Id : 1679435187 Question Type : MCQ Option Shuffling : Yes Display Question Number : Yes Single Line Question Option : No Option Orientation : Vertical

Correct : 1 Wrong : 0.25

सदा बहुवचन में प्रयुक्त होने वाला शब्द है:

Options :

✖ राजा

✖ दादा

✔ होश

✖ घर

Question Number : 92 Question Id : 1679435188 Question Type : MCQ Option Shuffling : Yes Display Question Number : Yes Single Line Question Option : No Option Orientation : Vertical

Correct : 1 Wrong : 0.25

निम्नलिखित में से कौन सा शब्द भाववाचक संज्ञा है?

Options :

✖ इतिहास

✖ संसार

✔ वात्सल्य

✖ मानव

Question Number : 93 Question Id : 1679435189 Question Type : MCQ Option Shuffling : Yes Display Question Number : Yes Single Line Question Option : No Option Orientation : Vertical

Correct : 1 Wrong : 0.25

'पुत्री' शब्द का पर्यायवाची नहीं है:

Options :

✖ तनया

✖ आत्मजा

✔ बलिका

✖ सुता

Question Number : 94 Question Id : 1679435190 Question Type : MCQ Option Shuffling : Yes Display Question Number : Yes Single Line Question Option : No Option Orientation : Vertical

Correct : 1 Wrong : 0.25

'डपटना' शब्द का विलोम होता है:

Options :

✖ प्यार

✔ पुचकारना

✖ झगड़ना

✖ फटकारना

Question Number : 95 Question Id : 1679435191 Question Type : MCQ Option Shuffling : Yes Display Question Number : Yes Single Line Question Option : No Option Orientation : Vertical

Correct : 1 Wrong : 0.25

'वह स्त्री जिसे पति छोड़ दे' कहलाती है:

Options :

✖ परित्याग

✔ परित्यक्ता

✖ परिग्रह

✖ विग्रह

Question Number : 96 Question Id : 1679435192 Question Type : MCQ Option Shuffling : Yes Display Question Number : Yes Single Line Question Option : No Option Orientation : Vertical

Correct : 1 Wrong : 0.25

कौन सा शब्द पुल्लिंग है?

Options :

✖ उपलब्धि

✖ सूचना

✖ सेना

✔ दोष

Question Number : 97 Question Id : 1679435193 Question Type : MCQ Option Shuffling : Yes Display Question Number : Yes Single Line Question Option : No Option Orientation : Vertical

Correct : 1 Wrong : 0.25

निम्नलिखित में से कौन सा वाक्य शुद्ध है?

Options :

✔ कृपया आप ही बताएँ।

✖ मुझसे यह काम संभव नही हो सकता।

✖ मैने सूई कैंची और पुस्तकें मोल लिए है।

✖ उसके चाचा को लड़की हुई है।

Question Number : 98 Question Id : 1679435194 Question Type : MCQ Option Shuffling : Yes Display Question Number : Yes Single Line Question Option : No Option Orientation : Vertical

Correct : 1 Wrong : 0.25

सकर्मक क्रिया वाला वाक्य है:

Options :

✔ मैं पढ़ूँगा।

✖ वह सो रही है।

✖ वह नहीं चढ़ेगा।

✖ तू क्यों शर्माता है।

Adda247 GET IT ON Google Play

Question Number : 99 Question Id : 1679435195 Question Type : MCQ Option Shuffling : Yes Display Question Number : Yes Single Line Question Option : No Option Orientation : Vertical

Correct : 1 Wrong : 0.25

'प्रतिष्ठा नष्ट होने' पर मुहावरा है:

Options :

✔ नाक कटना

✖ नाक रगड़ना

✖ नाक पर मक्खी न बैठने देना

✖ नाक में दम करना

Question Number : 100 Question Id : 1679435196 Question Type : MCQ Option Shuffling : Yes Display Question Number : Yes Single Line Question Option : No Option Orientation : Vertical

Correct : 1 Wrong : 0.25

'डींग हाँकना' के लिए लोकोक्ति है:

Options :

✔ अधजल गगरी छलकत जाए

✖ आँख का अंधा नाम नयनसुख

✖ आगे नाथ न पीछे पगहा

✖ अंधों में काना राजा

Adda247

Subject Related

Group Number :	6
Group Id :	16794347
Group Maximum Duration :	0
Group Minimum Duration :	0
Revisit allowed for view? :	No
Revisit allowed for edit? :	No
Break time:	0
Group Marks:	20

Subject Related

Section Id :	167943106
Section Number :	1
Section type :	Online

Adda247 GET IT ON Google Play

Mandatory or Optional:	Mandatory
Number of Questions:	20
Number of Questions to be attempted:	20
Section Marks:	20
Display Number Panel:	Yes
Group All Questions:	No

Sub-Section Number:	1
Sub-Section Id:	167943288
Question Shuffling Allowed :	Yes

Question Number : 101 Question Id : 1679435197 Question Type : MCQ Option Shuffling : Yes Display Question Number : Yes Single Line Question Option : No Option Orientation : Vertical

Correct : 1 Wrong : 0.25

The term "Geography" was given by:

Options :

✗ Richard Hartshorne

✗ Carl Ritter

✓ Eratosthenes

✗ Galileo

Question Number : 102 Question Id : 1679435198 Question Type : MCQ Option Shuffling : Yes Display Question Number : Yes Single Line Question Option : No Option Orientation : Vertical

Correct : 1 Wrong : 0.25

The revolution period of planet Saturn around the Sun, in Earth years, is:

Options :

✓ 29.46

✗ 30.06

✗ 28.20

✗ 84

Question Number : 103 Question Id : 1679435199 Question Type : MCQ Option Shuffling : Yes Display Question Number : Yes Single Line Question Option : No Option Orientation : Vertical

Correct : 1 Wrong : 0.25

What are 'Magnetic Storms'?

Options :

✓ Disturbances in magnetic fields of celestial bodies

Adda247 GET IT ON Google Play

✖ Change of North and South poles

✖ Storms generated in the oceans due to high magnetic currents

✖ Increase in the strength of magnetic poles

Question Number : 104 Question Id : 1679435200 Question Type : MCQ Option Shuffling : Yes Display Question Number : Yes Single Line Question Option : No Option Orientation : Vertical

Correct : 1 Wrong : 0.25

Where are wind eroded landscapes called as 'Serir' and 'Reg' in the world?

Options :

✔ Sahara

✖ Mongolia

✖ Thar

✖ California

Question Number : 105 Question Id : 1679435201 Question Type : MCQ Option Shuffling : Yes Display Question Number : Yes Single Line Question Option : No Option Orientation : Vertical

Correct : 1 Wrong : 0.25

Drumlins and Eskers are the land forms produced by:

Options :

✖ Winds

✖ Sea Waves

✖ Rivers

✔ Glaciers

Question Number : 106 Question Id : 1679435202 Question Type : MCQ Option Shuffling : Yes Display Question Number : Yes Single Line Question Option : No Option Orientation : Vertical

Correct : 1 Wrong : 0.25

Sierra Nevada mountain of USA is an example of:

Options :

✖ Residual mountain

✔ Block mountains

Adda247 GET IT ON Google Play

✖ Fold mountain

✖ Fault mountain

Question Number : 107 Question Id : 1679435203 Question Type : MCQ Option Shuffling : Yes Display Question Number : Yes Single Line Question Option : No Option Orientation : Vertical

Correct : 1 Wrong : 0.25

Which one of the following is NOT a major continental plate of the world?

Options :

✖ Antarctica and surrounding oceanic plates

✖ North American plate

✖ South American plate

✔ Arabian plate

Question Number : 108 Question Id : 1679435204 Question Type : MCQ Option Shuffling : Yes Display Question Number : Yes Single Line Question Option : No Option Orientation : Vertical

Correct : 1 Wrong : 0.25

Pole fleeing force relates to:

Options :

✖ Revolution of Earth

✔ Rotation of Earth

✖ Gravitation

✖ Tides

Question Number : 109 Question Id : 1679435205 Question Type : MCQ Option Shuffling : Yes Display Question Number : Yes Single Line Question Option : No Option Orientation : Vertical

Correct : 1 Wrong : 0.25

Identify the correct pairing of classification of mode of formation and of sedimentary rocks.

Options :

✔ Mechanically formed - Sandstone, Conglomerate

✖ Organically formed - Chert, Halite

✖ Chemically formed - Geyserite, Coal

Adda247 GET IT ON Google Play

✖ Physically formed- Granite, Gnessoid

Question Number : 110 Question Id : 1679435206 Question Type : MCQ Option Shuffling : Yes Display Question Number : Yes Single Line Question Option : No Option Orientation : Vertical

Correct : 1 Wrong : 0.25

In which year did R. J. Chorley give classification of mass movement on various basis?

Options :

✖ 1885

✔ 1985

✖ 1925

✖ 1865

Question Number : 111 Question Id : 1679435207 Question Type : MCQ Option Shuffling : Yes Display Question Number : Yes Single Line Question Option : No Option Orientation : Vertical

Correct : 1 Wrong : 0.25

Which of the following is/are the basis of W. M. Davis' theory?

Options :

✖ Structure

✖ Stage

✖ Process

✔ Structure, Process, Stage

Adda247

Question Number : 112 Question Id : 1679435208 Question Type : MCQ Option Shuffling : Yes Display Question Number : Yes Single Line Question Option : No Option Orientation : Vertical

Correct : 1 Wrong : 0.25

While going from planes to mountains, the temperature will decrease at the rate of:

Options :

✖ 1C for 185 m

✔ 1C for 165 m

✖ 1C for 205 m

✖ 1C for 200 m

Adda247 GET IT ON Google Play

Question Number : 113 Question Id : 1679435209 Question Type : MCQ Option Shuffling : Yes Display Question Number : Yes Single Line Question Option : No Option Orientation : Vertical

Correct : 1 Wrong : 0.25

During the revolution around the Sun, Earth is farthest from Sun on 4th July which is known as:

Options :

✔ Aphelion

✖ Perihelion

✖ Inhelion

✖ Closehelion

Question Number : 114 Question Id : 1679435210 Question Type : MCQ Option Shuffling : Yes Display Question Number : Yes Single Line Question Option : No Option Orientation : Vertical

Correct : 1 Wrong : 0.25

Which of the following is incorrect about the length of the day in hours and minutes on winter solstices?

Options :

✖ 0 Degree Latitude - Length of the day 12 hrs 0 mins

✖ 20 Degree Latitude - Length of the day 10 hrs 48 mins

✔ 40 Degree Latitude - Length of the day 6 hrs 10 mins

✖ 60 Degree Latitude - Length of the day 5 hrs 33 mins

Adda247

Question Number : 115 Question Id : 1679435211 Question Type : MCQ Option Shuffling : Yes Display Question Number : Yes Single Line Question Option : No Option Orientation : Vertical

Correct : 1 Wrong : 0.25

Heat budget of Earth is:

Options :

✖ Amount of heat received is greater than the heat lost by the earth

✖ Amount of heat received is less than that of heat lost by the earth

✔ Amount of heat received is equal to the heat received by the earth

✖ Amount of heat is neither received nor lost

Question Number : 116 Question Id : 1679435212 Question Type : MCQ Option Shuffling : Yes Display Question Number : Yes Single Line Question Option : No Option Orientation : Vertical

Correct : 1 Wrong : 0.25

Iso therms are imaginary lines joining the places of equal:

Options :

✖ Atmospheric pressure

✖ Rainfall

✖ Sunlight

✔ Temperatures

Question Number : 117 Question Id : 1679435213 Question Type : MCQ Option Shuffling : Yes Display Question Number : Yes Single Line Question Option : No Option Orientation : Vertical

Correct : 1 Wrong : 0.25

Select the option that represents the correct matching of columns A and B.

S. no	A	B
1.	1) Annual range	a) Percentage of visible light reflected by an object
2.	2) Albedo	b) Incoming solar radiation
3.	3) Isohel	c) Difference between mean temp. Of warmest and coldest month
4.	4) Insolation	d) Imaginary lines on map joining the places of equal duration of sunshine

Options :

✖ 1 - a, 2 - b, 3 - c, 4 - d

✖ 1 - b, 2 - c, 3 - d, 4 - a

✖ 1 - c, 2 - d, 3 - a, 4 - b

✔ 1 - c, 2 - a, 3 - d, 4 - b

Question Number : 118 Question Id : 1679435214 Question Type : MCQ Option Shuffling : Yes Display Question Number : Yes Single Line Question Option : No Option Orientation : Vertical

Correct : 1 Wrong : 0.25

Adda247 GET IT ON Google Play

Does the tilt in the axis of rotation of the Earth affect the amount of radiation at earth's surface?

Options :

✗ NO

✓ YES

✗ It may or may not affect

✗ There is no relation between the axis of rotation of Earth and amount of radiation on Earth surface

Question Number : 119 Question Id : 1679435215 Question Type : MCQ Option Shuffling : Yes Display Question Number : Yes Single Line Question Option : No Option Orientation : Vertical

Correct : 1 Wrong : 0.25

The rotation of the Earth about its axis affects the direction of wind. This force is called:

Options :

✗ Frictional force

✓ Coriolis Force

✗ Gradient force

✗ Mechanical force

Question Number : 120 Question Id : 1679435216 Question Type : MCQ Option Shuffling : Yes Display Question Number : Yes Single Line Question Option : No Option Orientation : Vertical

Correct : 1 Wrong : 0.25

Expanded form of ITCZ is:

Options :

✗ Intra Temperate Convergence Zone

✗ Inter Temperate Convergence Zone

✓ Inter Tropical Convergence Zone

✗ Intra Tropical Convergence Zone

Subject Related

Group Number :	7
Group Id :	16794348
Group Maximum Duration :	0
Group Minimum Duration :	0

Adda247 GET IT ON Google Play

Revisit allowed for view? :	No
Revisit allowed for edit? :	No
Break time:	0
Group Marks:	20

Subject Related

Section Id :	167943107
Section Number :	1
Section type :	Online
Mandatory or Optional:	Mandatory
Number of Questions:	20
Number of Questions to be attempted:	20
Section Marks:	20
Display Number Panel:	Yes
Group All Questions:	No

Sub-Section Number:	1
Sub-Section Id:	167943289
Question Shuffling Allowed :	Yes

Question Number : 121 Question Id : 1679435217 Question Type : MCQ Option Shuffling : Yes Display Question Number : Yes Single Line Question Option : No Option Orientation : Vertical

Correct : 1 Wrong : 0.25

The below table shows some information, where each row depicting certain information is numbered. Read the information carefully and find out which row/rows indicate(s) the correct information.

Pressure system	Pressure condition at center	Pattern of wind direction	
		Northern hemisphere	Southern hemisphere
1. Cyclone	Low	Anti Clockwise	Clockwise
2. Cyclone	High	Clockwise	Anti clockwise
3. Anti cyclone	High	Clockwise	Anti clockwise
4. Anti cyclone	Low	Anti clockwise	Clockwise

Options :

✖ 1 and 2

✖ 2 and 3

✖ 3 and 4

✔ 1 and 3

Adda247 GET IT ON Google Play

Question Number : 122 Question Id : 1679435218 Question Type : MCQ Option Shuffling : Yes Display Question Number : Yes Single Line Question Option : No Option Orientation : Vertical

Correct : 1 Wrong : 0.25

Make the correct pairing of capital letters and the type of climate given by Köppen's Scheme of classification of climate.

Group	Type of climate
1) A	Highland
2) B	Cold climate
3) C	Dry climate
4) D	Tropical
5) E	Warm temperate
6) H	Cold Ice and Forest

Options :

✗ A-1, B-2, C-3, D-4, E-5, H-6

✗ A-2, B-3, C-4, D-5, E-6, H-1

✗ A-3, B-4, C-5, D-6, E-1, H-2

✓ A-4, B-3, C-5, D-6, E-2, H-1

Question Number : 123 Question Id : 1679435219 Question Type : MCQ Option Shuffling : Yes Display Question Number : Yes Single Line Question Option : No Option Orientation : Vertical

Correct : 1 Wrong : 0.25

Which of the following is not the factor affecting temperature distribution of ocean water?

Options :

✗ Latitude

✗ Unequal distribution of land and water

✗ Prevailing winds

✓ Slope of land towards ocean

Question Number : 124 Question Id : 1679435220 Question Type : MCQ Option Shuffling : Yes Display Question Number : Yes Single Line Question Option : No Option Orientation : Vertical

Correct : 1 Wrong : 0.25

Depth of continental shelf varies from

Options :

✗ 20 m to 600 m

✓ 30 m to 600 m

Adda247 GET IT ON Google Play

✖ 40 m to 600 m

✖ 50 m to 600 m

Question Number : 125 Question Id : 1679435221 Question Type : MCQ Option Shuffling : Yes Display Question Number : Yes Single Line Question Option : No Option Orientation : Vertical

Correct : 1 Wrong : 0.25

Salinity is expressed as amount of salt in grams dissolved in sea water per:

Options :

✖ 10 gm

✖ 100 gm

✔ 1000 gm

✖ 10000 gm

Question Number : 126 Question Id : 1679435222 Question Type : MCQ Option Shuffling : Yes Display Question Number : Yes Single Line Question Option : No Option Orientation : Vertical

Correct : 1 Wrong : 0.25

What is a wavelength?

Options :

✖ Actual distance travelled by waves

✖ Total distance travelled by waves

✔ Horizontal distance between two Successive crests

✖ It is one half of the wave height

Question Number : 127 Question Id : 1679435223 Question Type : MCQ Option Shuffling : Yes Display Question Number : Yes Single Line Question Option : No Option Orientation : Vertical

Correct : 1 Wrong : 0.25

Which of the following are two types of tides based on the position of Sun, Moon and Earth?

1) Diurnal Tide
2) Spring Tide
3) Mixed Tide
4) Neap Tide

Options :

✖ 1 and 4

Adda247 GET IT ON Google Play

✖ 2 and 1

✖ 3 and 1

✔ 2 and 4

Question Number : 128 Question Id : 1679435224 Question Type : MCQ Option Shuffling : Yes Display Question Number : Yes Single Line Question Option : No Option Orientation : Vertical

Correct : 1 Wrong : 0.25

Total Assemblage of plant and animal species interacting within specific conditions are called:

Options :

✖ Forests

✖ Genomes

✔ Biomes

✖ Domes

Question Number : 129 Question Id : 1679435225 Question Type : MCQ Option Shuffling : Yes Display Question Number : Yes Single Line Question Option : No Option Orientation : Vertical

Correct : 1 Wrong : 0.25

Krewas in India are the deposits of _____ period/era.

Options :

✖ Cenozoic

✖ Cretaceous

✔ Pleistocene

✖ Mesozoic

Question Number : 130 Question Id : 1679435226 Question Type : MCQ Option Shuffling : Yes Display Question Number : Yes Single Line Question Option : No Option Orientation : Vertical

Correct : 1 Wrong : 0.25

Ancient crystalline and highly metamorphosed genesis of archaeon system is not found in which of the following groups of states?

Options :

✖ Tamil Nadu, Karnataka, Andhra Pradesh

✖ Chhattisgarh, Madhya Pradesh, Jharkhand

Adda247 GET IT ON Google Play

✔ Uttar Pradesh, Punjab, Jammu And Kashmir

✖ West Bengal, Odisha, Rajasthan

Question Number : 131 Question Id : 1679435227 Question Type : MCQ Option Shuffling : Yes Display Question Number : Yes Single Line Question Option : No Option Orientation : Vertical

Correct : 1 Wrong : 0.25

As we proceed from south to north from plains to Himalayas we find:

Options :

✖ Fault mountain ranges

✔ Fold mountain ranges

✖ Block Mountain ranges

✖ Residual mountain ranges

Question Number : 132 Question Id : 1679435228 Question Type : MCQ Option Shuffling : Yes Display Question Number : Yes Single Line Question Option : No Option Orientation : Vertical

Correct : 1 Wrong : 0.25

Which of the following is not a mountain pass in Himalayas?

Options :

✖ Aghil Pass

✖ Dihang Pass

✖ Khardungla Pass

✔ Palghat Pass

Question Number : 133 Question Id : 1679435229 Question Type : MCQ Option Shuffling : Yes Display Question Number : Yes Single Line Question Option : No Option Orientation : Vertical

Correct : 1 Wrong : 0.25

Rechna doab lies between:

Options :

✖ Ganga and Yamuna

✔ Ravi and Chenab

✖ Jhelum and Chenab

Adda247 GET IT ON Google Play

✖ Jhelum, Indus and Chenab

Question Number : 134 Question Id : 1679435230 Question Type : MCQ Option Shuffling : Yes Display Question Number : Yes Single Line Question Option : No Option Orientation : Vertical

Correct : 1 Wrong : 0.25

Highest peak of Satpura range is:

Options :

✖ Amarkantak

✖ Astambadongar

✔ Dhupgarh

✖ Mahdev Hill

Question Number : 135 Question Id : 1679435231 Question Type : MCQ Option Shuffling : Yes Display Question Number : Yes Single Line Question Option : No Option Orientation : Vertical

Correct : 1 Wrong : 0.25

In North eastern Himalayas the average altitude of snow line is:

Options :

✖ 4000 m above sea level

✔ 4400 m above sea level

✖ 4800 m above sea level

✖ 4900 m above sea level

Adda247

Question Number : 136 Question Id : 1679435232 Question Type : MCQ Option Shuffling : Yes Display Question Number : Yes Single Line Question Option : No Option Orientation : Vertical

Correct : 1 Wrong : 0.25

The source of river Tapi is:

Options :

✖ Trimbak Plateau

✖ Dandakranya

✔ Multai

✖ Talkaveri

Adda247 GET IT ON Google Play

Question Number : 137 Question Id : 1679435233 Question Type : MCQ Option Shuffling : Yes Display Question Number : Yes Single Line Question Option : No Option Orientation : Vertical

Correct : 1 Wrong : 0.25

Although the general slope of peninsular plateau is towards East, but still some rivers flow towards West. Which are those?

Options :

✗ Mahanadi and Krishna

✗ Brahmaputra and Ganga

✗ Cauvery

✓ Narmada and Tapi

Question Number : 138 Question Id : 1679435234 Question Type : MCQ Option Shuffling : Yes Display Question Number : Yes Single Line Question Option : No Option Orientation : Vertical

Correct : 1 Wrong : 0.25

Peninsular rivers of India are the examples of:

Options :

✗ Obsequent drainage

✗ Subsequent drainage

✗ Resequent drainage

✓ Consequent drainage

Question Number : 139 Question Id : 1679435235 Question Type : MCQ Option Shuffling : Yes Display Question Number : Yes Single Line Question Option : No Option Orientation : Vertical

Correct : 1 Wrong : 0.25

As per C. S. Ramage (1971) monsoon region roughly extends from:

Options :

✗ 40 degree N to 30 degree S latitude and 30 degree W to 173 degree E longitude

✗ 35 degree N to 25 degree S latitude and 40 degree W to 130 degree E longitude

✓ 35 degree N to 25 degree S latitude and 35 degree W to 173 degree E longitude

✗ 30 degree N to 40 degree S latitude and 40 degree W to 140 degree E longitude

Question Number : 140 Question Id : 1679435236 Question Type : MCQ Option Shuffling : Yes Display Question Number : Yes Single Line Question Option : No Option Orientation : Vertical

Correct : 1 Wrong : 0.25

Trewartha classification of Indian climate is based on:

Options :

✖ Rainfall and temperature

✔ Temperature and precipitation

✖ Humidity and rainfalls

✖ Temperature and vegetation

Subject Related

Group Number :	8
Group Id :	16794349
Group Maximum Duration :	0
Group Minimum Duration :	0
Revisit allowed for view? :	No
Revisit allowed for edit? :	No
Break time:	0
Group Marks:	20

Subject Related

Section Id :	167943108
Section Number :	1
Section type :	Online
Mandatory or Optional:	Mandatory
Number of Questions:	20
Number of Questions to be attempted:	20
Section Marks:	20
Display Number Panel:	Yes
Group All Questions:	No

Sub-Section Number:	1
Sub-Section Id:	167943290
Question Shuffling Allowed :	Yes

Question Number : 141 Question Id : 1679435237 Question Type : MCQ Option Shuffling : Yes Display Question Number : Yes Single Line Question Option : No Option Orientation : Vertical

Correct : 1 Wrong : 0.25

During the Southwest monsoon period, after raining for a few days, if rainfall fails to occur for one or more weeks, the phenomena is known as:

Options :

✖ Failure of monsoon

Adda247 GET IT ON Google Play

✖ Weak monsoons

✖ Uncertain monsoon

✔ Break in monsoon

Question Number : 142 Question Id : 1679435238 Question Type : MCQ Option Shuffling : Yes Display Question Number : Yes Single Line Question Option : No Option Orientation : Vertical

Correct : 1 Wrong : 0.25

The retreating Southwest monsoon season is marked by clear skies and rise in temperature. Owing to the conditions of high temperature and humidity, weather becomes oppressive. This phenomenon is commonly known as:

Options :

✖ September heat

✔ October heat

✖ November heat

✖ December heat

Question Number : 143 Question Id : 1679435239 Question Type : MCQ Option Shuffling : Yes Display Question Number : Yes Single Line Question Option : No Option Orientation : Vertical

Correct : 1 Wrong : 0.25

Which of the following is the cause of rainfall on the costal areas of Tamil Nadu in the beginning?

Options :

✖ South West monsoons

✔ North Eastern monsoons

✖ Temperate cyclones

✖ Local air circulations

Question Number : 144 Question Id : 1679435240 Question Type : MCQ Option Shuffling : Yes Display Question Number : Yes Single Line Question Option : No Option Orientation : Vertical

Correct : 1 Wrong : 0.25

Mango showers are:

Options :

✔ Pre monsoon showers

✖ Post monsoon showers

Adda247 GET IT ON Google Play

✖ Mid monsoon showers

✖ Showers due to retreating monsoons

Question Number : 145 Question Id : 1679435241 Question Type : MCQ Option Shuffling : Yes Display Question Number : Yes Single Line Question Option : No Option Orientation : Vertical

Correct : 1 Wrong : 0.25

Variability of rainfall is computed with the help of which formula?

Options :

✔ $CV = \frac{\text{Standard Deviation}}{\text{Mean}} \times 100$

✖ $CV = \frac{Mean \times 100}{\text{Standard Deviation}}$

✖ $CV = \frac{Mean}{\text{Standard Deviation}}$

✖ $CV = \frac{\text{Standard Deviation}}{\text{Mean}}$

Question Number : 146 Question Id : 1679435242 Question Type : MCQ Option Shuffling : Yes Display Question Number : Yes Single Line Question Option : No Option Orientation : Vertical

Correct : 1 Wrong : 0.25

Thornthwaite subdivided each humidity zone into sub-humid zones. What does the zone "Bd" identify?

Options :

✖ Wet with rainfall deficient in all seasons.

✔ Humid with deficient in all seasons.

✖ Sub humid with rainfall deficient in summers

✖ Semi Arid with rainfall deficient in summers

Question Number : 147 Question Id : 1679435243 Question Type : MCQ Option Shuffling : Yes Display Question Number : Yes Single Line Question Option : No Option Orientation : Vertical

Correct : 1 Wrong : 0.25

'Peaty' soils in Alappuzha district of Kerala is called:

Options :

✖ Tarai

✔ Kari

Adda247 GET IT ON Google Play

✖ Regur

✖ Rill

Question Number : 148 Question Id : 1679435244 Question Type : MCQ Option Shuffling : Yes Display Question Number : Yes Single Line Question Option : No Option Orientation : Vertical

Correct : 1 Wrong : 0.25

As per 2005 Govt. of India publication, the total percentage of forest area in India to the total geographical area of India is:

Options :

✖ 22.30%

✔ 22.50%

✖ 22.70%

✖ 22.90%

Question Number : 149 Question Id : 1679435245 Question Type : MCQ Option Shuffling : Yes Display Question Number : Yes Single Line Question Option : No Option Orientation : Vertical

Correct : 1 Wrong : 0.25

As per 2005 report on state-wise distribution of forests, Mizoram has the largest area under forests. Out of the following states, which is having smallest area under forest?

Options :

✔ Haryana

✖ Punjab

✖ Rajasthan

✖ Uttar Pradesh

Question Number : 150 Question Id : 1679435246 Question Type : MCQ Option Shuffling : Yes Display Question Number : Yes Single Line Question Option : No Option Orientation : Vertical

Correct : 1 Wrong : 0.25

When did National bio-diversity act come into existence?

Options :

✖ 2002

✔ 2003

✖ 2004

✖ 2005

Question Number : 151 Question Id : 1679435247 Question Type : MCQ Option Shuffling : Yes Display Question Number : Yes Single Line Question Option : No Option Orientation : Vertical

Correct : 1 Wrong : 0.25

What is the estimated area of Indian coral reef?

Options :

✖ 2483.87 sq.km

✔ 2383.87 sq.km

✖ 2283.87 sq.km

✖ 2183.87 sq.km

Question Number : 152 Question Id : 1679435248 Question Type : MCQ Option Shuffling : Yes Display Question Number : Yes Single Line Question Option : No Option Orientation : Vertical

Correct : 1 Wrong : 0.25

When was the 'Project Tiger' launched?

Options :

✖ 1972

✔ 1973

✖ 1974

✖ 1975

Question Number : 153 Question Id : 1679435249 Question Type : MCQ Option Shuffling : Yes Display Question Number : Yes Single Line Question Option : No Option Orientation : Vertical

Correct : 1 Wrong : 0.25

How many plant species found and recorded in India?

Options :

✖ 42,000

✖ 43,000

✖ 44,000

✔ 45,000

Adda247 GET IT ON Google Play

Question Number : 154 Question Id : 1679435250 Question Type : MCQ Option Shuffling : Yes Display Question Number : Yes Single Line Question Option : No Option Orientation : Vertical

Correct : 1 Wrong : 0.25

In India, what percent of land mass is susceptible to seismic hazard?

Options :

✗ 49 percent

✓ 59 percent

✗ 69 percent

✗ 79 percent

Question Number : 155 Question Id : 1679435251 Question Type : MCQ Option Shuffling : Yes Display Question Number : Yes Single Line Question Option : No Option Orientation : Vertical

Correct : 1 Wrong : 0.25

What percent of India's total area is prone to drought?

Options :

✗ 38 percent

✗ 48 percent

✗ 58 percent

✓ 68 percent

Adda247

Question Number : 156 Question Id : 1679435252 Question Type : MCQ Option Shuffling : Yes Display Question Number : Yes Single Line Question Option : No Option Orientation : Vertical

Correct : 1 Wrong : 0.25

Which one of the following concepts is associated with Carl Ritter?

Options :

✓ Possibilism

✗ Environmentalism

✗ Probabilism

✗ Determinism

Question Number : 157 Question Id : 1679435253 Question Type : MCQ Option Shuffling : Yes Display Question Number : Yes Single Line Question Option : No Option Orientation : Vertical

Correct : 1 Wrong : 0.25

Adda247 GET IT ON Google Play

"Human geography is the synthetic study of relationship between human societies and Earth's surface." Who said this?

Options :

✖ Vidal-de-la-Blache

✔ Ratzel

✖ Miss Semple

✖ Brunhas

Question Number : 158 Question Id : 1679435254 Question Type : MCQ Option Shuffling : Yes Display Question Number : Yes Single Line Question Option : No Option Orientation : Vertical

Correct : 1 Wrong : 0.25

Which of the following is supporter of determinism?

Options :

✔ Immanuel Kant

✖ Griffith Taylor

✖ Al-Masaudi

✖ Huntington

Question Number : 159 Question Id : 1679435255 Question Type : MCQ Option Shuffling : Yes Display Question Number : Yes Single Line Question Option : No Option Orientation : Vertical

Correct : 1 Wrong : 0.25

Match the list 1 and list 2 and mark the correct answer.

List 1	List 2
1. Hippocrates	a) Greek
2. Huntington	b) German
3. Kant	c) Arab
4. Ibn Khaldun	d) American

Options :

✖ 1 - d, 2 - a, 3 - b, 4 - c

✖ 1 - c, 2 - b, 3 - a, 4 - d

✖ 1 - b, 2 - c, 3 - d, 4 - a

✔ 1 - a, 2 - d, 3 - b, 4 - c

Adda247 GET IT ON Google Play

Question Number : 160 Question Id : 1679435256 Question Type : MCQ Option Shuffling : Yes Display Question Number : Yes Single Line Question Option : No Option Orientation : Vertical

Correct : 1 Wrong : 0.25

Match the following and select the correct option.

Names of scholars	Approach advocated after 2nd world war
1. Berry and Bunge	a) Humanistic approach
2. Walpert and Ohlson	b) Welfare approach
3. Harvey and Smith	c) Behavioral approach
4. Tuan and Buttimer	d) Positivism

Options :

✔ 1 - d, 2 - c, 3 - b, 4 - a

✖ 1 - c, 2 - d, 3 - a, 4 - b

✖ 1 - b, 2 - d, 3 - a, 4 - c

✖ 1 - a, 2 - b, 3 - c, 4 - d

Subject Related

Group Number :	9
Group Id :	16794350
Group Maximum Duration :	0
Group Minimum Duration :	0
Revisit allowed for view? :	No
Revisit allowed for edit? :	No
Break time:	0
Group Marks:	20

Subject Related

Section Id :	167943109
Section Number :	1
Section type :	Online
Mandatory or Optional:	Mandatory
Number of Questions:	20
Number of Questions to be attempted:	20
Section Marks:	20
Display Number Panel:	Yes
Group All Questions:	No

Sub-Section Number: 1

Adda247 GET IT ON Google Play

Sub-Section Id: 167943291
Question Shuffling Allowed : Yes

Question Number : 161 Question Id : 1679435257 Question Type : MCQ Option Shuffling : Yes Display Question Number : Yes Single Line Question Option : No Option Orientation : Vertical
Correct : 1 Wrong : 0.25

Which of the following is correct formula to calculate crude birthrate?

Options :

✖ $\frac{\text{Total population in the middle of the year}}{\text{No.of live children born in a year}} \times 1000$

✔ $\frac{\text{No.of live children born in a year}}{\text{Total population in the middle of the year}} \times 1000$

✖ $\frac{\text{No.of live children born in a year}}{\text{Total population in the middle of the year}} \times 100$

✖ $\frac{\text{Total population in the middle of the year}}{\text{No.of live children born in a year}} \times 100$

Question Number : 162 Question Id : 1679435258 Question Type : MCQ Option Shuffling : Yes Display Question Number : Yes Single Line Question Option : No Option Orientation : Vertical
Correct : 1 Wrong : 0.25

Which of the following states has the highest density of population as per 2011 census?

Options :

✖ Kerala

✖ West Bengal

✖ Uttar Pradesh

✔ Bihar

Question Number : 163 Question Id : 1679435259 Question Type : MCQ Option Shuffling : Yes Display Question Number : Yes Single Line Question Option : No Option Orientation : Vertical
Correct : 1 Wrong : 0.25

As per 2011 census, what is the sex ratio of India?

Options :

✖ 941 females per 1000 males

✖ 942 females per 1000 males

✔ 943 females per 1000 males

Adda247 GET IT ON Google Play

✖ 944 females per 1000 males

Question Number : 164 Question Id : 1679435260 Question Type : MCQ Option Shuffling : Yes Display Question Number : Yes Single Line Question Option : No Option Orientation : Vertical

Correct : 1 Wrong : 0.25

Identify the state having lowest sex ratio as per 2011 census:

Options :

✖ Punjab

✔ Haryana

✖ Rajasthan

✖ Uttar Pradesh

Question Number : 165 Question Id : 1679435261 Question Type : MCQ Option Shuffling : Yes Display Question Number : Yes Single Line Question Option : No Option Orientation : Vertical

Correct : 1 Wrong : 0.25

What percent of world population lives in Africa?

Options :

✖ 12

✖ 14

✔ 16

✖ 18

Adda247

Question Number : 166 Question Id : 1679435262 Question Type : MCQ Option Shuffling : Yes Display Question Number : Yes Single Line Question Option : No Option Orientation : Vertical

Correct : 1 Wrong : 0.25

As per 2015 world population prospects, what percent forms the male population of the world?

Options :

✖ 50.1 percent

✖ 50.2 percent

✖ 50.3 percent

✔ 50.4 percent

Adda247 GET IT ON Google Play

Question Number : 167 Question Id : 1679435263 Question Type : MCQ Option Shuffling : Yes Display Question Number : Yes Single Line Question Option : No Option Orientation : Vertical

Correct : 1 Wrong : 0.25

In Europe what percent of population is aged 60 years or above:

Options :

✖ 14 percent

✔ 24 percent

✖ 34 percent

✖ 44 percent

Question Number : 168 Question Id : 1679435264 Question Type : MCQ Option Shuffling : Yes Display Question Number : Yes Single Line Question Option : No Option Orientation : Vertical

Correct : 1 Wrong : 0.25

What is the growth of population in India form 2001 to 2011 in percent?

Options :

✖ 17.49 percent

✖ 17.59 percent

✔ 17.69 percent

✖ 17.79 percent

Adda247

Question Number : 169 Question Id : 1679435265 Question Type : MCQ Option Shuffling : Yes Display Question Number : Yes Single Line Question Option : No Option Orientation : Vertical

Correct : 1 Wrong : 0.25

Name the state that experienced negative growth rate in population from 2001 to 2011.

Options :

✖ Assam

✔ Nagaland

✖ Mizoram

✖ Tripura

Question Number : 170 Question Id : 1679435266 Question Type : MCQ Option Shuffling : Yes Display Question Number : Yes Single Line Question Option : No Option Orientation : Vertical

Correct : 1 Wrong : 0.25

Name the state which have the highest growth rate in India:

Options :

✔ Meghalaya

✖ Uttar Pradesh

✖ Bihar

✖ Tamil Nadu

Question Number : 171 Question Id : 1679435267 Question Type : MCQ Option Shuffling : Yes Display Question Number : Yes Single Line Question Option : No Option Orientation : Vertical

Correct : 1 Wrong : 0.25

What is the density of population, per square kilometre, of India, as per 2011 census?

Options :

✖ 381

✔ 382

✖ 383

✖ 384

Question Number : 172 Question Id : 1679435268 Question Type : MCQ Option Shuffling : Yes Display Question Number : Yes Single Line Question Option : No Option Orientation : Vertical

Correct : 1 Wrong : 0.25

Which of the following union territories has the lowest density of population?

Options :

✖ Chandigarh

✔ Dadra and Nagar Haveli

✖ Lakshadweep

✖ Puducherry

Question Number : 173 Question Id : 1679435269 Question Type : MCQ Option Shuffling : Yes Display Question Number : Yes Single Line Question Option : No Option Orientation : Vertical

Correct : 1 Wrong : 0.25

Which of the following countries has the highest life expectancy in the world?

Options :

Adda247 GET IT ON Google Play

✔ China

✖ India

✖ Australia

✖ Sweden

Question Number : 174 Question Id : 1679435270 Question Type : MCQ Option Shuffling : Yes Display Question Number : Yes Single Line Question Option : No Option Orientation : Vertical

Correct : 1 Wrong : 0.25

What is the world's life expectancy for human beings, in years, as per 2015 world population prospects?

Options :

✔ 68.7

✖ 64.7

✖ 66.7

✖ 62.7

Question Number : 175 Question Id : 1679435271 Question Type : MCQ Option Shuffling : Yes Display Question Number : Yes Single Line Question Option : No Option Orientation : Vertical

Correct : 1 Wrong : 0.25

Human activities that generate income are known as:

Options :

✖ Political activities

✖ Physical activities

✔ Economic activities

✖ Biological activities

Question Number : 176 Question Id : 1679435272 Question Type : MCQ Option Shuffling : Yes Display Question Number : Yes Single Line Question Option : No Option Orientation : Vertical

Correct : 1 Wrong : 0.25

Which of the below is the characteristic of 'transhumance'?

Options :

✔ They migrate from plains to mountains and mountains to plains

Adda247 GET IT ON Google Play

- They migrate from forest to desert and desert to forest
- They migrate from villages to the cities
- They lead settled life

Question Number : 177 Question Id : 1679435273 Question Type : MCQ Option Shuffling : Yes Display Question Number : Yes Single Line Question Option : No Option Orientation : Vertical

Correct : 1 Wrong : 0.25

Shifting agriculture is named as 'Milpa' in which of the following countries:

Options :

- India
- Malaysia
- USA
- ✔ Mexico

Question Number : 178 Question Id : 1679435274 Question Type : MCQ Option Shuffling : Yes Display Question Number : Yes Single Line Question Option : No Option Orientation : Vertical

Correct : 1 Wrong : 0.25

What do you mean by "Viticulture"?

Options :

- Cultivation of oranges
- Cultivation of kiwi fruit
- ✔ Cultivation of grapes
- Cultivation of pears

Question Number : 179 Question Id : 1679435275 Question Type : MCQ Option Shuffling : Yes Display Question Number : Yes Single Line Question Option : No Option Orientation : Vertical

Correct : 1 Wrong : 0.25

"Mediterranean" region is famous for:

Options :

- Rubber cultivation
- Jute cultivation

Adda247 GET IT ON Google Play

✖ Tea plantation

✔ Citrus fruit cultivation

Question Number : 180 Question Id : 1679435276 Question Type : MCQ Option Shuffling : Yes Display Question Number : Yes Single Line Question Option : No Option Orientation : Vertical

Correct : 1 Wrong : 0.25

In which of the following countries is extensive cultivation practiced?

Options :

✔ Australia

✖ Britain

✖ India

✖ Japan

Subject Related

Group Number :	10
Group Id :	16794351
Group Maximum Duration :	0
Group Minimum Duration :	0
Revisit allowed for view? :	No
Revisit allowed for edit? :	No
Break time:	0
Group Marks:	20

Adda247

Subject Related

Section Id :	167943110
Section Number :	1
Section type :	Online
Mandatory or Optional:	Mandatory
Number of Questions:	20
Number of Questions to be attempted:	20
Section Marks:	20
Display Number Panel:	Yes
Group All Questions:	No

Sub-Section Number:	1
Sub-Section Id:	167943292
Question Shuffling Allowed :	Yes

Adda247 GET IT ON Google Play

Question Number : 181 Question Id : 1679435277 Question Type : MCQ Option Shuffling : Yes Display Question Number : Yes Single Line Question Option : No Option Orientation : Vertical

Correct : 1 Wrong : 0.25

Which of following are the characteristics of commercial farming?

1. Farmer grows crops for market
2. Farming areas are well connected with market
3. Farming operations are done mainly by hands
4. Farming is confined to small areas

Options :

✗ 1 and 3

✗ 3 and 4

✓ 1 and 2

✗ 1 and 4

Question Number : 182 Question Id : 1679435278 Question Type : MCQ Option Shuffling : Yes Display Question Number : Yes Single Line Question Option : No Option Orientation : Vertical

Correct : 1 Wrong : 0.25

Truck Farming is specialized farming of:

Options :

✓ Vegetables

✗ Trucks

✗ Tea

✗ Wheat

Adda247

Question Number : 183 Question Id : 1679435279 Question Type : MCQ Option Shuffling : Yes Display Question Number : Yes Single Line Question Option : No Option Orientation : Vertical

Correct : 1 Wrong : 0.25

Out of the following, which is the characteristic of “mixed farming”?

Options :

✓ Combination of cropping and animal rearing

✗ Two crops are grown in same field

✗ When farmer grows crops and is also employed in tertiary sector

✗ Farmer uses traditional techniques of farming

Adda247 GET IT ON Google Play

Question Number : 184 Question Id : 1679435280 Question Type : MCQ Option Shuffling : Yes Display Question Number : Yes Single Line Question Option : No Option Orientation : Vertical

Correct : 1 Wrong : 0.25

'Norfolk rotation' is a type of:

Options :

✔ Crop rotation

✖ Mining

✖ Position of the Earth while rotating

✖ Combination of agriculture and industry

Question Number : 185 Question Id : 1679435281 Question Type : MCQ Option Shuffling : Yes Display Question Number : Yes Single Line Question Option : No Option Orientation : Vertical

Correct : 1 Wrong : 0.25

On the basis of "ownership of land", agriculture is classified as of _____ type(s).

Options :

✖ one

✖ two

✔ three

✖ four

Adda247

Question Number : 186 Question Id : 1679435282 Question Type : MCQ Option Shuffling : Yes Display Question Number : Yes Single Line Question Option : No Option Orientation : Vertical

Correct : 1 Wrong : 0.25

'Sovkhoz' are:

Options :

✖ Individual owned farms

✔ State owned farms

✖ State and private owned farms

✖ Leased farms

Question Number : 187 Question Id : 1679435283 Question Type : MCQ Option Shuffling : Yes Display Question Number : Yes Single Line Question Option : No Option Orientation : Vertical

Correct : 1 Wrong : 0.25

Adda247 GET IT ON Google Play

In which part of the world is the Hard Red Spring Wheat grown?

Options :

✔ Canada and North America

✖ India and China

✖ Australia and New Zealand

✖ Japan and Malaysia

Question Number : 188 Question Id : 1679435284 Question Type : MCQ Option Shuffling : Yes Display Question Number : Yes Single Line Question Option : No Option Orientation : Vertical

Correct : 1 Wrong : 0.25

Growing of maize requires summer temperature in which of the following ranges?

Options :

✖ 15 degree Celsius and 25 degree Celsius

✖ 16 degree Celsius and 27 degree Celsius

✔ 18 degree Celsius and 27 degree Celsius

✖ 20 degree Celsius and 25 degree Celsius

Question Number : 189 Question Id : 1679435285 Question Type : MCQ Option Shuffling : Yes Display Question Number : Yes Single Line Question Option : No Option Orientation : Vertical

Correct : 1 Wrong : 0.25

Which of the following crop is used for making "Beer and Whisky"?

Options :

✖ Corn

✖ Wheat

✖ Rice

✔ Barley

Question Number : 190 Question Id : 1679435286 Question Type : MCQ Option Shuffling : Yes Display Question Number : Yes Single Line Question Option : No Option Orientation : Vertical

Correct : 1 Wrong : 0.25

Out of the following, which are the types of classification of rice?

Options :

Adda247 GET IT ON Google Play

✖ Malayan and Srilankan

✖ Mexican and Ukranian

✔ Japonica and Indica

✖ Germaniam and Norwegian

Question Number : 191 Question Id : 1679435287 Question Type : MCQ Option Shuffling : Yes Display Question Number : Yes Single Line Question Option : No Option Orientation : Vertical

Correct : 1 Wrong : 0.25

In USA owners of farms live away from the farms and such farmers are known as:

Options :

✖ Briefcase farmers

✔ Suitcase farmers

✖ Trunk farmers

✖ Airbag farmers

Question Number : 192 Question Id : 1679435288 Question Type : MCQ Option Shuffling : Yes Display Question Number : Yes Single Line Question Option : No Option Orientation : Vertical

Correct : 1 Wrong : 0.25

Which plant has stimulating substance called "Theine"?

Options :

✖ Coffee

✔ Tea

✖ Coca

✖ Vine

Question Number : 193 Question Id : 1679435289 Question Type : MCQ Option Shuffling : Yes Display Question Number : Yes Single Line Question Option : No Option Orientation : Vertical

Correct : 1 Wrong : 0.25

Best suitable range of rainfall for cultivation of millets is:

Options :

✖ 40 cm to 62 cm

Adda247 GET IT ON Google Play

✔ 50 cm to 72 cm

✖ 60 cm to 82 cm

✖ 70 cm to 92 cm

Question Number : 194 Question Id : 1679435290 Question Type : MCQ Option Shuffling : Yes Display Question Number : Yes Single Line Question Option : No Option Orientation : Vertical

Correct : 1 Wrong : 0.25

For the growth of the sugarcane crop, the ideal temperature range is:

Options :

✔ 21 degree to 27 degree

✖ 15 degree to 20 degree

✖ 31 degree to 37 degree

✖ 16 degree to 21 degree

Question Number : 195 Question Id : 1679435291 Question Type : MCQ Option Shuffling : Yes Display Question Number : Yes Single Line Question Option : No Option Orientation : Vertical

Correct : 1 Wrong : 0.25

"Arabica and Rousta" are varieties of:

Options :

✖ Sugarcane

✖ Rubber

✔ Coffee

✖ Tea

Question Number : 196 Question Id : 1679435292 Question Type : MCQ Option Shuffling : Yes Display Question Number : Yes Single Line Question Option : No Option Orientation : Vertical

Correct : 1 Wrong : 0.25

"Molasses" is/are:

Options :

✖ Sticky liquid rubber

✖ Organisms living in fresh water

Adda247 GET IT ON Google Play

✔ Dark brown syrupy liquid obtained from sugarcane

✖ White sticky gum obtained from trees

Question Number : 197 Question Id : 1679435293 Question Type : MCQ Option Shuffling : Yes Display Question Number : Yes Single Line Question Option : No Option Orientation : Vertical

Correct : 1 Wrong : 0.25

Which of the following crops is "Zaid" a crop?

Options :

✖ Rice

✖ Jute

✖ Maize

✔ Vegetables

Question Number : 198 Question Id : 1679435294 Question Type : MCQ Option Shuffling : Yes Display Question Number : Yes Single Line Question Option : No Option Orientation : Vertical

Correct : 1 Wrong : 0.25

Pan America highway connects:

Options :

✔ Prudhoe (Alaska) to the top of Argentina in South Africa

✖ Beaver - San Carlos de - Boliver

✖ Fair Banks - San Antiono Oeste

✖ Cordova - Azul

Question Number : 199 Question Id : 1679435295 Question Type : MCQ Option Shuffling : Yes Display Question Number : Yes Single Line Question Option : No Option Orientation : Vertical

Correct : 1 Wrong : 0.25

Distance between two parallel rails on a track is known as:

Options :

✔ Gauge

✖ Rails

✖ Width

Adda247 GET IT ON Google Play

✖ Span

Question Number : 200 Question Id : 1679435296 Question Type : MCQ Option Shuffling : Yes Display Question Number : Yes Single Line Question Option : No Option Orientation : Vertical

Correct : 1 Wrong : 0.25

Trans Siberian Railway Connects:

Options :

✖ Irkutsk - Leningrad

✖ Moscow - Omsk

✔ Vladivostok - St. Petersburg

✖ Kiev - Moscow

Subject Related

Group Number :	11
Group Id :	16794352
Group Maximum Duration :	0
Group Minimum Duration :	0
Revisit allowed for view? :	No
Revisit allowed for edit? :	No
Break time:	0
Group Marks:	20

Subject Related

Section Id :	167943111
Section Number :	1
Section type :	Online
Mandatory or Optional:	Mandatory
Number of Questions:	20
Number of Questions to be attempted:	20
Section Marks:	20
Display Number Panel:	Yes
Group All Questions:	No

Sub-Section Number:	1
Sub-Section Id:	167943293
Question Shuffling Allowed :	Yes

Question Number : 201 Question Id : 1679435297 Question Type : MCQ Option Shuffling : Yes Display Question Number : Yes Single Line Question Option : No Option Orientation : Vertical

Correct : 1 Wrong : 0.25

The road built by Sher Shah Suri is known as:

Options :

✗ Highway

✓ Grand Trunk Road

✗ Express Way

✗ Cart Road

Question Number : 202 Question Id : 1679435298 Question Type : MCQ Option Shuffling : Yes Display Question Number : Yes Single Line Question Option : No Option Orientation : Vertical

Correct : 1 Wrong : 0.25

Total length of national highways in India is:

Options :

✗ 95214 km

✓ 96214 km

✗ 97214 km

✗ 98214 km

Question Number : 203 Question Id : 1679435299 Question Type : MCQ Option Shuffling : Yes Display Question Number : Yes Single Line Question Option : No Option Orientation : Vertical

Correct : 1 Wrong : 0.25

In which of the following cities is HMT Unit located?

Options :

✓ Pinjore

✗ Parwanoo

✗ Panipat

✗ Panchkula

Question Number : 204 Question Id : 1679435300 Question Type : MCQ Option Shuffling : Yes Display Question Number : Yes Single Line Question Option : No Option Orientation : Vertical

Correct : 1 Wrong : 0.25

Surface mining is also known as:

Options :

Adda247 GET IT ON Google Play

✖ Closed Cast Mining

✔ Open Cast Mining

✖ Layered Cast Mining

✖ Stratified Cast Mining

Question Number : 205 Question Id : 1679435301 Question Type : MCQ Option Shuffling : Yes Display Question Number : Yes Single Line Question Option : No Option Orientation : Vertical

Correct : 1 Wrong : 0.25

The underground mining method is called as:

Options :

✖ Propelled Shaft Mining

✖ Drill Mining Method

✔ Shaft Method

✖ Tunnel Mining Method

Question Number : 206 Question Id : 1679435302 Question Type : MCQ Option Shuffling : Yes Display Question Number : Yes Single Line Question Option : No Option Orientation : Vertical

Correct : 1 Wrong : 0.25

The East West Corridor connects:

Options :

✖ Guwahati with Gurgaon

✖ Kolkata with Rajkot

✔ Silchar with Porbandar

✖ Kohima with New Delhi

Question Number : 207 Question Id : 1679435303 Question Type : MCQ Option Shuffling : Yes Display Question Number : Yes Single Line Question Option : No Option Orientation : Vertical

Correct : 1 Wrong : 0.25

Select the option that shows the correct names of cities connected by Golden Quadrilateral.

Options :

✔ Delhi - Mumbai - Chennai - Kolkata

Adda247 GET IT ON Google Play

✖ Srinagar - Jaipur - Bangalore - Varanasi

✖ Chandigarh - Ahmedabad - Vijaywada - Kharagpur

✖ Agra - Vadodra - Madurai - Purnia

Question Number : 208 Question Id : 1679435304 Question Type : MCQ Option Shuffling : Yes Display Question Number : Yes Single Line Question Option : No Option Orientation : Vertical

Correct : 1 Wrong : 0.25

On the basis of temperature of sea water, fishries are divided into:

1. Cold water fishries
2. Warm water fishries
3. Equatorial fishries
4. Tropical and sub tropical fishries

Options :

✖ 1 and 2

✖ 2 and 3

✖ 3 and 4

✔ 1 and 4

Question Number : 209 Question Id : 1679435305 Question Type : MCQ Option Shuffling : Yes Display Question Number : Yes Single Line Question Option : No Option Orientation : Vertical

Correct : 1 Wrong : 0.25

Which of the following countries does not constitute Northeast pacific fishing production?

Options :

✖ Russia

✖ South Korea

✖ Japan

✔ Peru

Question Number : 210 Question Id : 1679435306 Question Type : MCQ Option Shuffling : Yes Display Question Number : Yes Single Line Question Option : No Option Orientation : Vertical

Correct : 1 Wrong : 0.25

Demersal fishes live in/at:

Options :

Adda247 GET IT ON Google Play

✖ Surface of shallow sea

✔ Bottom of shallow sea

✖ Sea caves

✖ Sea trenches

Question Number : 211 Question Id : 1679435307 Question Type : MCQ Option Shuffling : Yes Display Question Number : Yes Single Line Question Option : No Option Orientation : Vertical

Correct : 1 Wrong : 0.25

In fresh water fishing, fishing is done in:

Options :

✔ Lakes

✖ Seas

✖ Oceans

✖ Gulfs

Question Number : 212 Question Id : 1679435308 Question Type : MCQ Option Shuffling : Yes Display Question Number : Yes Single Line Question Option : No Option Orientation : Vertical

Correct : 1 Wrong : 0.25

Norway, Denmark, Spain, UK form which of the following fishing regions:

Options :

✖ North-West Atlantic fishing region

✔ North-East Atlantic fishing region

✖ North-West European fishing region

✖ North-East European fishing region

Question Number : 213 Question Id : 1679435309 Question Type : MCQ Option Shuffling : Yes Display Question Number : Yes Single Line Question Option : No Option Orientation : Vertical

Correct : 1 Wrong : 0.25

Depending upon the mode of occurrence and the nature of ore, mining can be categorised as which of following types:

1. Surface mining
2. Underground mining
3. Shallow mining
4. Deep mining

Options :

✔ 1 and 2

✖ 2 and 3

✖ 3 and 4

✖ 4 and 1

Question Number : 214 Question Id : 1679435310 Question Type : MCQ Option Shuffling : Yes Display Question Number : Yes Single Line Question Option : No Option Orientation : Vertical

Correct : 1 Wrong : 0.25

Select the option that shows correct matching of items from List 1 and 2.

List 1	List 2
1. Rourkela	a)West Bengal
2. Bhilai	b) Andhra Pradesh
3. Durgapur	c)Chhattisgarh
4. Vishakhapatnam	d)Odisha

Options :

✖ 1 - b, 2 - c, 3 - d, 4 - a

✖ 1 - c, 2 - d, 3 - a, 4 - b

✖ 1 - d, 2 - a, 3 - b, 4 - c

✔ 1 - d, 2 - c, 3 - a, 4 - b

Question Number : 215 Question Id : 1679435311 Question Type : MCQ Option Shuffling : Yes Display Question Number : Yes Single Line Question Option : No Option Orientation : Vertical

Correct : 1 Wrong : 0.25

Select the option that shows correct matching of items from List 1 and 2.

List 1	List 2
1. IFFCO	a) Durgapur
2. NFL	b) Kalol
3. Hindustan Fertilizer	c) Talchar
4. Fertilizer corporation of India	d) Nangal

Options :

✖ 1 - c, 2 - d, 3 - a, 4 - b

✖ 1 - b, 2 - c, 3 - d, 4 - a

✔ 1 - b, 2 - d, 3 - a, 4 - c

✖ 1 - a, 2 - b, 3 - c, 4 - d

Question Number : 216 Question Id : 1679435312 Question Type : MCQ Option Shuffling : Yes Display Question Number : Yes Single Line Question Option : No Option Orientation : Vertical

Correct : 1 Wrong : 0.25

Kemmangundi mines are located in:

Options :

✖ Andhra Pradesh

✖ Tamil Nadu

✖ Telangana

✔ Karnataka

Question Number : 217 Question Id : 1679435313 Question Type : MCQ Option Shuffling : Yes Display Question Number : Yes Single Line Question Option : No Option Orientation : Vertical

Correct : 1 Wrong : 0.25

In Odisha, which of the following is famous for nickel mining?

Options :

✖ Bhubaneswar

✔ Cuttack

✖ Balidila

✖ Ratnagiri

Question Number : 218 Question Id : 1679435314 Question Type : MCQ Option Shuffling : Yes Display Question Number : Yes Single Line Question Option : No Option Orientation : Vertical

Correct : 1 Wrong : 0.25

"Kirkland lake" area of Canada is famous for the mining of:

Options :

✖ Diamonds

✔ Gold

✖ Crude oil

✖ Coal

Question Number : 219 Question Id : 1679435315 Question Type : MCQ Option Shuffling : Yes Display Question Number : Yes Single Line Question Option : No Option Orientation : Vertical

Correct : 1 Wrong : 0.25

"Geevthan Mine", famous for Bauxite mainly, is located in which of the following countries?

Options :

✖ Malaysia

✖ New Zealand

✔ Australia

✖ South Africa

Question Number : 220 Question Id : 1679435316 Question Type : MCQ Option Shuffling : Yes Display Question Number : Yes Single Line Question Option : No Option Orientation : Vertical

Correct : 1 Wrong : 0.25

Petroleum was first discovered in USA in the year:

Options :

✔ 1864

✖ 1865

✖ 1866

✖ 1867

Note: For this question, discrepancy is found in question/answer. So,this question is ignored for all candidates.

Subject Related

Group Number :	12
Group Id :	16794353
Group Maximum Duration :	0
Group Minimum Duration :	0
Revisit allowed for view? :	No
Revisit allowed for edit? :	No
Break time:	0
Group Marks:	20

Subject Related

Section Id :	167943112
Section Number :	1

Section type :	Online
Mandatory or Optional:	Mandatory
Number of Questions:	20
Number of Questions to be attempted:	20
Section Marks:	20
Display Number Panel:	Yes
Group All Questions:	No

Sub-Section Number:	1
Sub-Section Id:	167943294
Question Shuffling Allowed :	Yes

Question Number : 221 Question Id : 1679435317 Question Type : MCQ Option Shuffling : Yes Display Question Number : Yes Single Line Question Option : No Option Orientation : Vertical

Correct : 1 Wrong : 0.25

British cotton textile industry is mainly concentrated in:

Options :

✖ Birmingham

✖ London

✔ Lancashire

✖ Liver pool

Question Number : 222 Question Id : 1679435318 Question Type : MCQ Option Shuffling : Yes Display Question Number : Yes Single Line Question Option : No Option Orientation : Vertical

Correct : 1 Wrong : 0.25

Which of the following is known as "Manchester of Tamil Nadu"?

Options :

✖ Madurai

✖ Salem

✖ Chennai

✔ Coimbatore

Question Number : 223 Question Id : 1679435319 Question Type : MCQ Option Shuffling : Yes Display Question Number : Yes Single Line Question Option : No Option Orientation : Vertical

Correct : 1 Wrong : 0.25

Mumbai is called as India's:

Options :

Adda247 GET IT ON Google Play

✖ Amphipolis

✖ Callipolis

✔ Cottonopolis

✖ Claudiopolis

Question Number : 224 Question Id : 1679435320 Question Type : MCQ Option Shuffling : Yes Display Question Number : Yes Single Line Question Option : No Option Orientation : Vertical

Correct : 1 Wrong : 0.25

Diesel Locomotive Works, a production unit owned by Indian Railways, is located at:

Options :

✖ Kapurthala

✖ Perambura

✔ Varanasi

✖ Jamshedpur

Question Number : 225 Question Id : 1679435321 Question Type : MCQ Option Shuffling : Yes Display Question Number : Yes Single Line Question Option : No Option Orientation : Vertical

Correct : 1 Wrong : 0.25

Which of the following places have the centres of "Hindustan motors" located in?

Options :

✖ Jamshedpur - Vishakhapatnam

✖ Mysore - Bangalore

✔ Kolkata - Chennai

✖ Gurgaon- Surajpur

Question Number : 226 Question Id : 1679435322 Question Type : MCQ Option Shuffling : Yes Display Question Number : Yes Single Line Question Option : No Option Orientation : Vertical

Correct : 1 Wrong : 0.25

What is the width of rails of narrow gauge?

Options :

✖ 0.752 metre

✔ 0.762 v

✖ 0.772 metre

✖ 0.742 metre

Question Number : 227 Question Id : 1679435323 Question Type : MCQ Option Shuffling : Yes Display Question Number : Yes Single Line Question Option : No Option Orientation : Vertical

Correct : 1 Wrong : 0.25

"Konkan Railway" passes through which region of the following?

Options :

✔ Western Ghats

✖ Eastern Ghats

✖ Aravalis

✖ Satpuras

Question Number : 228 Question Id : 1679435324 Question Type : MCQ Option Shuffling : Yes Display Question Number : Yes Single Line Question Option : No Option Orientation : Vertical

Correct : 1 Wrong : 0.25

National Waterway No.2 stretches between:

Options :

✔ Sadiya - Dhubri

✖ Allahabad - Haldia

✖ Kottapuram - Kollam

✖ Farakka - Patna

Question Number : 229 Question Id : 1679435325 Question Type : MCQ Option Shuffling : Yes Display Question Number : Yes Single Line Question Option : No Option Orientation : Vertical

Correct : 1 Wrong : 0.25

Mississippi waterway is an important waterway of:

Options :

✖ Argentina

✔ USA

Adda247 GET IT ON Google Play

✖ Brazil

✖ Mexico

Question Number : 230 Question Id : 1679435326 Question Type : MCQ Option Shuffling : Yes Display Question Number : Yes Single Line Question Option : No Option Orientation : Vertical

Correct : 1 Wrong : 0.25

Where is "Nahva sheva" port located?

Options :

✖ Near Goa

✔ Near Mumbai

✖ Near Chennai

✖ Near Mangalore

Question Number : 231 Question Id : 1679435327 Question Type : MCQ Option Shuffling : Yes Display Question Number : Yes Single Line Question Option : No Option Orientation : Vertical

Correct : 1 Wrong : 0.25

Which of the following Indian sea ports has the deepest harbor in the country?

Options :

✖ Tuticorin

✖ Kochi

✖ Haldia

✔ Paradeep

Adda247

Question Number : 232 Question Id : 1679435328 Question Type : MCQ Option Shuffling : Yes Display Question Number : Yes Single Line Question Option : No Option Orientation : Vertical

Correct : 1 Wrong : 0.25

World's highest road is located in India and runs at the height of:

Options :

✖ 5402 metre above sea level

✖ 5502 metre above sea level

✔ 5602 metre above sea level

✖ 5702 metre above sea level

Question Number : 233 Question Id : 1679435329 Question Type : MCQ Option Shuffling : Yes Display Question Number : Yes Single Line Question Option : No Option Orientation : Vertical

Correct : 1 Wrong : 0.25

Which of the following highways connects the cities of Varanasi and Kanyakumari?

Options :

✖ NH-5

✖ NH-11

✔ NH-7

✖ NH-9

Question Number : 234 Question Id : 1679435330 Question Type : MCQ Option Shuffling : Yes Display Question Number : Yes Single Line Question Option : No Option Orientation : Vertical

Correct : 1 Wrong : 0.25

The density of roads in Punjab is:

Options :

✔ Above 100 km

✖ 75 to 100 km

✖ 80 to 100 km

✖ 90 to 100 km

Question Number : 235 Question Id : 1679435331 Question Type : MCQ Option Shuffling : Yes Display Question Number : Yes Single Line Question Option : No Option Orientation : Vertical

Correct : 1 Wrong : 0.25

Indian railway network is _____ in the world.

Options :

✖ largest

✔ second largest

✖ third largest

✖ fourth largest

Adda247 GET IT ON Google Play

Question Number : 236 Question Id : 1679435332 Question Type : MCQ Option Shuffling : Yes Display Question Number : Yes Single Line Question Option : No Option Orientation : Vertical

Correct : 1 Wrong : 0.25

Indian railway network is divided into:

Options :

✖ 13 zones

✖ 14 zones

✖ 15 zones

✔ 16 zones

Question Number : 237 Question Id : 1679435333 Question Type : MCQ Option Shuffling : Yes Display Question Number : Yes Single Line Question Option : No Option Orientation : Vertical

Correct : 1 Wrong : 0.25

Where the headquarters of Indian Central Railway is located?

Options :

✖ New Delhi

✔ Mumbai

✖ Bhopal

✖ Nagpur

Adda247

Question Number : 238 Question Id : 1679435334 Question Type : MCQ Option Shuffling : Yes Display Question Number : Yes Single Line Question Option : No Option Orientation : Vertical

Correct : 1 Wrong : 0.25

Border Road Organization in India was established in the year:

Options :

✔ 1960

✖ 1961

✖ 1962

✖ 1963

Question Number : 239 Question Id : 1679435335 Question Type : MCQ Option Shuffling : Yes Display Question Number : Yes Single Line Question Option : No Option Orientation : Vertical

Correct : 1 Wrong : 0.25

Highways are known by different names in different countries. Match the name of country with the corresponding name used there for "highway" from below lists.

List1	List 2
1. Autobahns	a)Italy
2.Autostrade	b) France
3.Motorways	c) Britain
5. Autoroutes	d)Germany

Options :

✗ 1 - d, 2 - a, 3 - b, 4 - c

✓ 1 - d, 2 - a, 3 - c, 4 - b

✗ 1 - a, 2 - b, 3 - c, 4 - d

✗ 1 - b, 2 - c, 3 - d, 4 - a

Question Number : 240 Question Id : 1679435336 Question Type : MCQ Option Shuffling : Yes Display Question Number : Yes Single Line Question Option : No Option Orientation : Vertical

Correct : 1 Wrong : 0.25

Trans Canada Highway connects which two cities of Pacific coast and Atlantic coast?

Options :

✓ Vancouver - St Johns city

✗ Qubec - White horse

✗ Manitoba - Ottawa

✗ Regina - Goosebay

Subject Related

Group Number :	13
Group Id :	16794354
Group Maximum Duration :	0
Group Minimum Duration :	0
Revisit allowed for view? :	No
Revisit allowed for edit? :	No
Break time:	0
Group Marks:	20

Subject Related

Section Id : 167943113

Adda247 GET IT ON Google Play

Section Number :	1
Section type :	Online
Mandatory or Optional:	Mandatory
Number of Questions:	20
Number of Questions to be attempted:	20
Section Marks:	20
Display Number Panel:	Yes
Group All Questions:	No

Sub-Section Number:	1
Sub-Section Id:	167943295
Question Shuffling Allowed :	Yes

Question Number : 241 Question Id : 1679435337 Question Type : MCQ Option Shuffling : Yes Display Question Number : Yes Single Line Question Option : No Option Orientation : Vertical

Correct : 1 Wrong : 0.25

Trans- Continental Stuart highway connects:

Options :

✖ Port Holland in West and Brisbane in East

✔ Port Darwin in North and Port Augsta in south

✖ Perth in West and Sydney in East

✖ Port Weipa in North and Portland in South

Question Number : 242 Question Id : 1679435338 Question Type : MCQ Option Shuffling : Yes Display Question Number : Yes Single Line Question Option : No Option Orientation : Vertical

Correct : 1 Wrong : 0.25

The longest pipeline of the world for oil transportation COMECON runs for:

Options :

✖ 5200 km

✔ 4800 km

✖ 4200 km

✖ 5800 km

Question Number : 243 Question Id : 1679435339 Question Type : MCQ Option Shuffling : Yes Display Question Number : Yes Single Line Question Option : No Option Orientation : Vertical

Correct : 1 Wrong : 0.25

'All India Radio' is now called as:

Options :

Adda247 GET IT ON Google Play

✖ Jagvani

✔ Akashwani

✖ Yuvavani

✖ Lokvani

Question Number : 244 Question Id : 1679435340 Question Type : MCQ Option Shuffling : Yes Display Question Number : Yes Single Line Question Option : No Option Orientation : Vertical

Correct : 1 Wrong : 0.25

A satellite launched by India for interactive educational purposes is known as:

Options :

✖ Research station

✔ EDUSAT

✖ Inspire

✖ Innovation

Question Number : 245 Question Id : 1679435341 Question Type : MCQ Option Shuffling : Yes Display Question Number : Yes Single Line Question Option : No Option Orientation : Vertical

Correct : 1 Wrong : 0.25

What is the expanded form of LAN?

Options :

✖ Least area network

✖ Load applied network

✔ Local area network

✖ Layered access network

Question Number : 246 Question Id : 1679435342 Question Type : MCQ Option Shuffling : Yes Display Question Number : Yes Single Line Question Option : No Option Orientation : Vertical

Correct : 1 Wrong : 0.25

What is expanded form of 'http'?

Options :

✖ High text transfer platform

Adda247 GET IT ON Google Play

✔ Hypertext transfer protocol

✖ Hypertext transfer platform

✖ High text transfer protocol

Question Number : 247 Question Id : 1679435343 Question Type : MCQ Option Shuffling : Yes Display Question Number : Yes Single Line Question Option : No Option Orientation : Vertical

Correct : 1 Wrong : 0.25

Name the agency that provides portal to the Govt. Of India.

Options :

✖ State govt.

✖ Bharat Sanchar Nigam Limited

✔ National Informatics Centre

✖ Mahanagar Sanchar Limited

Question Number : 248 Question Id : 1679435344 Question Type : MCQ Option Shuffling : Yes Display Question Number : Yes Single Line Question Option : No Option Orientation : Vertical

Correct : 1 Wrong : 0.25

Which of the following countries is not a member of SAFTA?

Options :

✔ Myanmar

✖ India

✖ Bangladesh

✖ Srilanka

Question Number : 249 Question Id : 1679435345 Question Type : MCQ Option Shuffling : Yes Display Question Number : Yes Single Line Question Option : No Option Orientation : Vertical

Correct : 1 Wrong : 0.25

Where are the headquaters of European Union located?

Options :

✖ France

✖ Sweden

✔ Belgium

✖ Denmark

Question Number : 250 Question Id : 1679435346 Question Type : MCQ Option Shuffling : Yes Display Question Number : Yes Single Line Question Option : No Option Orientation : Vertical

Correct : 1 Wrong : 0.25

Which of the following is a type of settlement?

Options :

✖ Circular

✖ Starlike

✔ Dispersed

✖ Linear

Question Number : 251 Question Id : 1679435347 Question Type : MCQ Option Shuffling : Yes Display Question Number : Yes Single Line Question Option : No Option Orientation : Vertical

Correct : 1 Wrong : 0.25

City of 'Jerusalem' is developed as:

Options :

✖ Commercial town

✔ Cultural town

✖ Industrial town

✖ Defence town

Question Number : 252 Question Id : 1679435348 Question Type : MCQ Option Shuffling : Yes Display Question Number : Yes Single Line Question Option : No Option Orientation : Vertical

Correct : 1 Wrong : 0.25

Which of the following is not a cultural town?

Options :

✖ Tirupati

✖ Varanasi

✖ Jagannathpuri

✔ Ahmedabad

Question Number : 253 Question Id : 1679435349 Question Type : MCQ Option Shuffling : Yes Display Question Number : Yes Single Line Question Option : No Option Orientation : Vertical

Correct : 1 Wrong : 0.25

Which of the following is not an administrative town?

Options :

✖ Washington DC

✖ New Castle

✖ Tokyo

✔ Oxford

Question Number : 254 Question Id : 1679435350 Question Type : MCQ Option Shuffling : Yes Display Question Number : Yes Single Line Question Option : No Option Orientation : Vertical

Correct : 1 Wrong : 0.25

Census department of India, on the basis of population, has classified cities in:

Options :

✖ 3 categories

✖ 4 categories

✖ 5 categories

✔ 6 categories

Question Number : 255 Question Id : 1679435351 Question Type : MCQ Option Shuffling : Yes Display Question Number : Yes Single Line Question Option : No Option Orientation : Vertical

Correct : 1 Wrong : 0.25

In which year Panama canal was opened?

Options :

✖ 1960

✔ 1914

✖ 1912

✖ 1910

Adda247 GET IT ON Google Play

Question Number : 256 Question Id : 1679435352 Question Type : MCQ Option Shuffling : Yes Display Question Number : Yes Single Line Question Option : No Option Orientation : Vertical

Correct : 1 Wrong : 0.25

What is the name of the national airline of Australia?

Options :

✖ Lufthansa

✖ Australian airways

✔ Qantas

✖ KLM

Question Number : 257 Question Id : 1679435353 Question Type : MCQ Option Shuffling : Yes Display Question Number : Yes Single Line Question Option : No Option Orientation : Vertical

Correct : 1 Wrong : 0.25

Which one of the following is the most urbanised country?

Options :

✖ Uruguay

✖ Israel

✖ Belgium

✔ Singapore

Adda247

Question Number : 258 Question Id : 1679435354 Question Type : MCQ Option Shuffling : Yes Display Question Number : Yes Single Line Question Option : No Option Orientation : Vertical

Correct : 1 Wrong : 0.25

According to U.N., the population of a mega city is more than:

Options :

✖ 6 Million

✖ 7.5 Million

✖ 9 Million

✔ 10 Million

Question Number : 259 Question Id : 1679435355 Question Type : MCQ Option Shuffling : Yes Display Question Number : Yes Single Line Question Option : No Option Orientation : Vertical

Correct : 1 Wrong : 0.25

Which of the following cities is not an ancient city?

Adda247 GET IT ON Google Play

Options :

✖ Ujjain

✖ Patna

✔ Hyderabad

✖ Kannauj

Question Number : 260 Question Id : 1679435356 Question Type : MCQ Option Shuffling : Yes Display Question Number : Yes Single Line Question Option : No Option Orientation : Vertical

Correct : 1 Wrong : 0.25

As per population size tier III city the population should be between:

Options :

✖ 10000-19999

✔ 20000-49999

✖ 5000-9999

✖ 50000-99999

Subject Related

Group Number :	14
Group Id :	16794355
Group Maximum Duration :	0
Group Minimum Duration :	0
Revisit allowed for view? :	No
Revisit allowed for edit? :	No
Break time:	0
Group Marks:	20

Subject Related

Section Id :	167943114
Section Number :	1
Section type :	Online
Mandatory or Optional:	Mandatory
Number of Questions:	20
Number of Questions to be attempted:	20
Section Marks:	20
Display Number Panel:	Yes
Group All Questions:	No

Adda247 GET IT ON Google Play

Sub-Section Number: 1
Sub-Section Id: 167943296
Question Shuffling Allowed : Yes

Question Number : 261 Question Id : 1679435357 Question Type : MCQ Option Shuffling : Yes Display Question Number : Yes Single Line Question Option : No Option Orientation : Vertical
Correct : 1 Wrong : 0.25

Which of the following is a metropolitan city of Kerala?

Options :

✗ Kozhikode

✗ Thrissur

✓ Kochi

✗ Kollam

Question Number : 262 Question Id : 1679435358 Question Type : MCQ Option Shuffling : Yes Display Question Number : Yes Single Line Question Option : No Option Orientation : Vertical
Correct : 1 Wrong : 0.25

Name the unit in which sound is measured.

Options :

✗ Short waves

✓ Decibels

✗ Decimal

✗ Millibar

Adda247

Question Number : 263 Question Id : 1679435359 Question Type : MCQ Option Shuffling : Yes Display Question Number : Yes Single Line Question Option : No Option Orientation : Vertical
Correct : 1 Wrong : 0.25

The amount of information on map depends upon which of the following?

Options :

✓ Scale and conventional signs

✗ Design and outline of map

✗ Colour and method of printing of map

✗ Publisher and its company

Adda247 GET IT ON Google Play

Question Number : 264 Question Id : 1679435360 Question Type : MCQ Option Shuffling : Yes Display Question Number : Yes Single Line Question Option : No Option Orientation : Vertical

Correct : 1 Wrong : 0.25

Which of the following map is drawn to realise revenue and tax by the government?

Options :

✖ Topographical maps

✔ Cadestral maps

✖ Atlas maps

✖ Wall maps

Question Number : 265 Question Id : 1679435361 Question Type : MCQ Option Shuffling : Yes Display Question Number : Yes Single Line Question Option : No Option Orientation : Vertical

Correct : 1 Wrong : 0.25

Map depicting the surface forms is termed as:

Options :

✖ Astronomical map

✔ Orographic map

✖ Chorographical map

✖ Geological map

Adda247

Question Number : 266 Question Id : 1679435362 Question Type : MCQ Option Shuffling : Yes Display Question Number : Yes Single Line Question Option : No Option Orientation : Vertical

Correct : 1 Wrong : 0.25

'Proportion that a distance between two points on a map bear to the distance between the corresponding points on actual ground' is called:

Options :

✖ Small scale

✖ Large scale

✔ Scale

✖ Representative fraction

Question Number : 267 Question Id : 1679435363 Question Type : MCQ Option Shuffling : Yes Display Question Number : Yes Single Line Question Option : No Option Orientation : Vertical

Adda247 GET IT ON Google Play

Correct : 1 Wrong : 0.25

'Pantograph' is used for:

Options :

✔ Reduction and enlargement of maps scale

✖ Alignment of the maps

✖ Colouring of maps

✖ Reading of maps

Question Number : 268 Question Id : 1679435364 Question Type : MCQ Option Shuffling : Yes Display Question Number : Yes Single Line Question Option : No Option Orientation : Vertical

Correct : 1 Wrong : 0.25

Which of the below is the correct expanded form of 'NGDI'?

Options :

✖ Natural geopositioning data information

✔ National geospatial data infrastructure

✖ National Geographical Data Information

✖ National Geospatial Data Information

Question Number : 269 Question Id : 1679435365 Question Type : MCQ Option Shuffling : Yes Display Question Number : Yes Single Line Question Option : No Option Orientation : Vertical

Correct : 1 Wrong : 0.25

How many satellites are used in GPS?

Options :

✖ 30

✖ 28

✖ 26

✔ 24

Question Number : 270 Question Id : 1679435366 Question Type : MCQ Option Shuffling : Yes Display Question Number : Yes Single Line Question Option : No Option Orientation : Vertical

Correct : 1 Wrong : 0.25

Which of the following is conical projection?

Options :

Adda247 GET IT ON Google Play

✖ Heart shones conical projection

✔ Bonne's conical projection

✖ Mercator's conical projection

✖ Peschal's conical projection

Question Number : 271 Question Id : 1679435367 Question Type : MCQ Option Shuffling : Yes Display Question Number : Yes Single Line Question Option : No Option Orientation : Vertical

Correct : 1 Wrong : 0.25

Polar zenithal equal area projection is designed by:

Options :

✔ J.H Lambart

✖ J.H Mackinder

✖ J.H Nauman

✖ J.H Hover

Question Number : 272 Question Id : 1679435368 Question Type : MCQ Option Shuffling : Yes Display Question Number : Yes Single Line Question Option : No Option Orientation : Vertical

Correct : 1 Wrong : 0.25

Karl B. Mollweide is a ___ cartographer.

Options :

✖ French

✔ German

✖ Spanish

✖ Dutch

Question Number : 273 Question Id : 1679435369 Question Type : MCQ Option Shuffling : Yes Display Question Number : Yes Single Line Question Option : No Option Orientation : Vertical

Correct : 1 Wrong : 0.25

"Cartogram" is:

Options :

✔ Representation of statistical data on map

Adda247 GET IT ON Google Play

✖ Representation of physical features on map

✖ Representation of cultural features on map

✖ Representation of weather elements on map

Question Number : 274 Question Id : 1679435370 Question Type : MCQ Option Shuffling : Yes Display Question Number : Yes Single Line Question Option : No Option Orientation : Vertical

Correct : 1 Wrong : 0.25

The actual distance between two latitudes on the ground is approximately:

Options :

✔ 111 km

✖ 200 km

✖ 311 km

✖ 400 km

Question Number : 275 Question Id : 1679435371 Question Type : MCQ Option Shuffling : Yes Display Question Number : Yes Single Line Question Option : No Option Orientation : Vertical

Correct : 1 Wrong : 0.25

The Earth is divided into ____ time zones.

Options :

✖ 12

✖ 16

✖ 20

✔ 24

Question Number : 276 Question Id : 1679435372 Question Type : MCQ Option Shuffling : Yes Display Question Number : Yes Single Line Question Option : No Option Orientation : Vertical

Correct : 1 Wrong : 0.25

What is the shape of "Geoid"?

Options :

✖ Absolute circle

✔ Absolute spheroid

Adda247 GET IT ON Google Play

✖ Egg-shaped

✖ Square-shaped

Question Number : 277 Question Id : 1679435373 Question Type : MCQ Option Shuffling : Yes Display Question Number : Yes Single Line Question Option : No Option Orientation : Vertical

Correct : 1 Wrong : 0.25

Which of the following not a component of prismatic compass?

Options :

✖ Graduated ring

✖ Prism

✖ Focusing stud

✔ Cross staff

Question Number : 278 Question Id : 1679435374 Question Type : MCQ Option Shuffling : Yes Display Question Number : Yes Single Line Question Option : No Option Orientation : Vertical

Correct : 1 Wrong : 0.25

In acidic magma the percentage of silica is:

Options :

✔ High

✖ Moderate

✖ Low

✖ Negligible

Question Number : 279 Question Id : 1679435375 Question Type : MCQ Option Shuffling : Yes Display Question Number : Yes Single Line Question Option : No Option Orientation : Vertical

Correct : 1 Wrong : 0.25

Expand 'CAZRI'.

Options :

✖ Climatic Arid Zonal Research Institute

✖ Central arid zone referral institute

✔ Central Arid Zone Research Institute

Adda247

Adda247 GET IT ON Google Play

✖ Climatic arid zone referral institute

Question Number : 280 Question Id : 1679435376 Question Type : MCQ Option Shuffling : Yes Display Question Number : Yes Single Line Question Option : No Option Orientation : Vertical

Correct : 1 Wrong : 0.25

Expand 'COHMAP'.

Options :

✖ Cooperative highland mountain project

✔ Cooperative holocene mapping project

✖ Cooperative hydrological mountain project

✖ Cooperative hydrological mapping project

Subject Related

Group Number :	15
Group Id :	16794356
Group Maximum Duration :	0
Group Minimum Duration :	180
Revisit allowed for view? :	No
Revisit allowed for edit? :	No
Break time:	0
Group Marks:	20

Subject Related

Section Id :	167943115
Section Number :	1
Section type :	Online
Mandatory or Optional:	Mandatory
Number of Questions:	20
Number of Questions to be attempted:	20
Section Marks:	20
Display Number Panel:	Yes
Group All Questions:	No

Sub-Section Number:	1
Sub-Section Id:	167943297
Question Shuffling Allowed :	Yes

Question Number : 281 Question Id : 1679435377 Question Type : MCQ Option Shuffling : Yes Display Question Number : Yes Single Line Question Option : No Option Orientation : Vertical

Correct : 1 Wrong : 0.25

What is a frequent situation that adolescents face with parents nowadays?

Options :

✖ competition for resources at home

✔ violating each other's expectation

✖ prioritising parents over friends

✖ managing the finances at home

Question Number : 282 Question Id : 1679435378 Question Type : MCQ Option Shuffling : Yes Display Question Number : Yes Single Line Question Option : No Option Orientation : Vertical

Correct : 1 Wrong : 0.25

Which of the following schemes was launched as a Centrally Sponsored Scheme on 15th August 1995, with a view towards enhancing enrolment, retention and attendance and simultaneously improving nutritional levels among children?

Options :

✔ Mid Day Meal Scheme

✖ The State Resource Centre(s)

✖ Jan Shikshan Sansthans

✖ Sarva Shiksha Abhiyan

Question Number : 283 Question Id : 1679435379 Question Type : MCQ Option Shuffling : Yes Display Question Number : Yes Single Line Question Option : No Option Orientation : Vertical

Correct : 1 Wrong : 0.25

Which of these is NOT a level in affective domain?

Options :

✔ Articulates

✖ Organises

✖ Values

✖ Responds

Question Number : 284 Question Id : 1679435380 Question Type : MCQ Option Shuffling : Yes Display Question Number : Yes Single Line Question Option : No Option Orientation : Vertical

Correct : 1 Wrong : 0.25

Adda247 GET IT ON Google Play

Identify the learner from the given description:
Varun enjoys reading and benefits from written notes. He learns more from the words on the page and he can excel in traditional examinations.

Options :

✗ Visual / Non-verbal Learning style

✓ Visual / Verbal Learning style

✗ Tactile Learning style

✗ Auditory Learning style

Question Number : 285 Question Id : 1679435381 Question Type : MCQ Option Shuffling : Yes Display Question Number : Yes Single Line Question Option : No Option Orientation : Vertical

Correct : 1 Wrong : 0.25

Which term is best used to describe the natural ability to lean a language without considering the intelligence, motivation and interest?

Options :

✓ Language aptitude

✗ Language attitude

✗ Language exactitude

✗ Language attribute

Adda247

Question Number : 286 Question Id : 1679435382 Question Type : MCQ Option Shuffling : Yes Display Question Number : Yes Single Line Question Option : No Option Orientation : Vertical

Correct : 1 Wrong : 0.25

Which skill is being identified as the skill to develop in students to interpret or analyse while teaching history to the students?

Options :

✗ Ability to participate constructively as a member or leader in group discussions

✓ Recognition of the need to change as a normal process through which existence is improved

✗ Respect for accomplishments of man throughout history in solving problems

✗ Respect for the democracy of decision making

Question Number : 287 Question Id : 1679435383 Question Type : MCQ Option Shuffling : Yes Display Question Number : Yes Single Line Question Option : No Option Orientation : Vertical

Adda247 GET IT ON Google Play

Correct : 1 Wrong : 0.25

A concept concerned with the relative equality in terms of numbers and proportions of women, men, girls and boys is known as:

Options :

✖ Gender equality

✖ Gender equity

✔ Gender parity

✖ Gender sensitivity

Question Number : 288 Question Id : 1679435384 Question Type : MCQ Option Shuffling : Yes Display Question Number : Yes Single Line Question Option : No Option Orientation : Vertical

Correct : 1 Wrong : 0.25

Which subject would be part of both social science and sciences?

Options :

✔ Management commerce

✖ Anthropology

✖ Biology

✖ Law

Note: For this question, discrepancy is found in question/answer. So,this question is ignored for all candidates.

Question Number : 289 Question Id : 1679435385 Question Type : MCQ Option Shuffling : Yes Display Question Number : Yes Single Line Question Option : No Option Orientation : Vertical

Correct : 1 Wrong : 0.25

In a particular Mathematics class, a student can perform oral and written calculations with speed and ease. Which stage of cognitive domain is the student exhibiting?

Options :

✖ Knowledge

✖ Understanding

✖ Application

✔ Skill

Question Number : 290 Question Id : 1679435386 Question Type : MCQ Option Shuffling : Yes Display Question Number : Yes Single Line Question Option : No Option Orientation : Vertical

Correct : 1 Wrong : 0.25

Adda247 GET IT ON Google Play

A teacher wants to make the students of class IX understand the impacts of demonetization on the common people. Which of these would be the best practice to impart of doing that?

Options :

✔ Constructing a questionnaire and conducting a survey

✖ Instructing students to read newspapers daily, and make a project on it with clippings of newspaper articles

✖ Instructing students to have a group discussion

✖ Instructing students to write an essay on it

Question Number : 291 Question Id : 1679435387 Question Type : MCQ Option Shuffling : Yes Display Question Number : Yes Single Line Question Option : No Option Orientation : Vertical

Correct : 1 Wrong : 0.25

Which of these examples does NOT integrate art, dance, music, craft with other subjects?

Options :

✖ Students manipulate a wallpaper design to practice common geometric motions such as rotation and reflection.

✖ Students learn a social science lesson by creating new portraits that reveal clues to the lives of their subjects through clothing, expressions, and background.

✖ Seventh graders combine science, dance, language and arts, as they compare the anatomy of a frog and a human being.

✔ Seventh graders watch an audio visual cross legged and cross armed to learn about good behaviors of an adolescent, at a community hall.

Adda247

Question Number : 292 Question Id : 1679435388 Question Type : MCQ Option Shuffling : Yes Display Question Number : Yes Single Line Question Option : No Option Orientation : Vertical

Correct : 1 Wrong : 0.25

Which of these is NOT a major aspect of playwriting?

Options :

✖ Theme

✖ Genre

✖ Plot

✔ Cliché

Question Number : 293 Question Id : 1679435389 Question Type : MCQ Option Shuffling : Yes Display Question Number : Yes Single Line Question Option : No Option Orientation : Vertical

Correct : 1 Wrong : 0.25

Which of these is NOT a blog tool?

Options :

Adda247 GET IT ON Google Play

✖ Edublog

✖ Blogger

✖ Live journal

✔ Post date

Question Number : 294 Question Id : 1679435390 Question Type : MCQ Option Shuffling : Yes Display Question Number : Yes Single Line Question Option : No Option Orientation : Vertical

Correct : 1 Wrong : 0.25

Which of these is NOT an internet protocol?

Options :

✖ IP

✖ FTP

✖ HTTP

✔ DCP

Question Number : 295 Question Id : 1679435391 Question Type : MCQ Option Shuffling : Yes Display Question Number : Yes Single Line Question Option : No Option Orientation : Vertical

Correct : 1 Wrong : 0.25

Which of the following options gives the correct order of the components of motivation?

Options :

✔ Need leads to a drive, drive with incentive leads to consummatory activity.

✖ Drive leads to need, drive with incentive leads to consummatory activity.

✖ Need leads to a drive, drive without incentive leads to consummatory activity.

✖ Drive leads to need, drive without incentive leads to consummatory activity.

Question Number : 296 Question Id : 1679435392 Question Type : MCQ Option Shuffling : Yes Display Question Number : Yes Single Line Question Option : No Option Orientation : Vertical

Correct : 1 Wrong : 0.25

Which assessment method is useful for guidance and counseling students?

Options :

✖ Art work of students

Adda247 GET IT ON Google Play

✖ Simulations

✖ Research papers

✔ Psychological assessment

Question Number : 297 Question Id : 1679435393 Question Type : MCQ Option Shuffling : Yes Display Question Number : Yes Single Line Question Option : No Option Orientation : Vertical

Correct : 1 Wrong : 0.25

Which of these is NOT a key characteristic of assessment for learning?

Options :

✔ Learning objectives are minimally shared with students

✖ Students involved in their own assessment

✖ Teacher provides constructive feedback

✖ Teacher makes her expectations clear to her learners

Question Number : 298 Question Id : 1679435394 Question Type : MCQ Option Shuffling : Yes Display Question Number : Yes Single Line Question Option : No Option Orientation : Vertical

Correct : 1 Wrong : 0.25

Which of these tools is NOT a teacher evaluating tool?

Options :

✖ Students' performance

✖ Classroom observation

✔ Students' assessment

✖ Work Appraisals by management

Question Number : 299 Question Id : 1679435395 Question Type : MCQ Option Shuffling : Yes Display Question Number : Yes Single Line Question Option : No Option Orientation : Vertical

Correct : 1 Wrong : 0.25

Which of these is the most vital factor for accomplishing the inclusive education goals?

Options :

✖ Better community

✖ Good activities

Adda247 GET IT ON Google Play

✖ Good management

✔ Better attitudes and positive mindset of teachers

Question Number : 300 Question Id : 1679435396 Question Type : MCQ Option Shuffling : Yes Display Question Number : Yes Single Line Question Option : No Option Orientation : Vertical

Correct : 1 Wrong : 0.25

Which of these is NOT a complex task for a teacher teaching in an inclusive education system?

Options :

✖ Identifying the instructional strategy to be used for all children

✖ Developing the curriculum with an aim towards specific outcomes

✖ Understanding the specific learning needs of all students

✔ Accomodating the thought/idea that differently-abled children (children with special needs) can be made a part of a normal classroom

Adda247