Adda247 GET IT ON Google Play

Section : **Unit I General English**

Q.1 Select the most appropriate option to fill in the blank.
The Management issued orders asking the members to desist _____ throwing garbage without segregation.

Ans
✗ 1. by
✗ 2. for
✗ 3. in
✓ 4. from

Question ID
Option 1 ID
Option 2 ID
Option 3 ID
Option 4 ID
Status
Chosen Option

Q.2 Select the most appropriate option to fill in the blank complete the idiom.
To have all the information _____.

Ans
✗ 1. on the tips of your toes
✓ 2. at your fingertips
✗ 3. off the top of your head
✗ 4. under one's hand

Question ID
Option 1 ID
Option 2 ID
Option 3 ID
Option 4 ID
Status
Chosen Option

Adda247

Adda247 GET IT ON Google Play

Q.3 **Select the most appropriate synonym of the underlined word.**
The primary <u>impetus</u> for Wilbur and Orville Wright came from their father who encouraged them to discuss every doubt openly.

Ans
✗ 1. Incumbrance
✓ 2. Incentive
✗ 3. Interruption
✗ 4. Impediment

Que
Opt
Opt
Opt
Opt
Choser

Q.4 **Select the most appropriate option that can substitute the underlined segment in the given sentence. If there is no need to substitute it, select 'No improvement'.**

It is <u>an</u> unique achievement to have launched Chandrayaan- 3 successfully.

Ans
✗ 1. No improvement
✗ 2. the
✓ 3. a
✗ 4. no word

Que
Opt
Opt
Opt
Opt
Choser

Q.5 **Select the most appropriate option that can substitute the underlined segment in the given sentence. If there is no need to substitute it, select 'No improvement'.**

They are preparing <u>the</u> Biryani for dinner tonight.

Ans
✗ 1. a
✗ 2. an
✗ 3. No improvement
✓ 4. no word

Que
Opt
Opt
Opt
Opt
Choser

Adda247 GET IT ON Google Play

Q.6 **Select the most appropriate ANTONYM of the underlined word.**
It was pleasure to watch the jaunty dance at the carnival.

Ans
✗ 1. Fast
✓ 2. Sedate
✗ 3. Smart
✗ 4. Clever

Question ID
Option 1 ID
Option 2 ID
Option 3 ID
Option 4 ID
Status
Chosen Option

Q.7 **Select the most appropriate option to fill in the blank.**

For a _____ picture on your smart TV you should turn the sharpness down until you don't see any outlines.

Ans
✗ 1. clear
✗ 2. clearest
✓ 3. clearer
✗ 4. cleared

Question ID
Option 1 ID
Option 2 ID
Option 3 ID
Option 4 ID
Status
Chosen Option

Q.8 **Select the most appropriate option to fill in the blank complete the idiom.**
To separate the wheat from _____.

Ans
✗ 1. the grain
✗ 2. the weed
✓ 3. the chaff
✗ 4. the corn

Question ID
Option 1 ID
Option 2 ID
Option 3 ID
Option 4 ID
Status
Chosen Option

Adda247

Adda247 GET IT ON Google Play

Q.9 Sentences of a paragraph are given below in jumbled order. Arrange the sentences in the correct order to form a meaningful and coherent paragraph.

A. Consequently, India was a milk-deficit nation dependent on imports, and the annual production growth was negative for several years.
B. The annual compound growth rate in milk production during the first decade after Independence was 1.64% which declined to 1.15% during the 1960s.
C. Today, India is the largest producer of milk in the world, contributing 23% of global milk production.
D. However, during the 1950s and 1960s, the situation was radically different.

Ans
✗ 1. ADBC
✗ 2. DACB
✓ 3. CBDA
✗ 4. CDAB

Question I
Option 1 I
Option 2 I
Option 3 I
Option 4 I
Statu
Chosen Optio

Q.10 Sentences of a paragraph are given below in jumbled order. Arrange the sentences in the correct order to form a meaningful and coherent paragraph.

A. But can she reach the top of the highest mountain in the world?
B. It's the mountains calling to her.
C. In the hilly town of Echali, Tine hears a whisper.
D. As she grows up, Tine dreams of getting closer to her beloved mountains.

Ans
✗ 1. CDAB
✓ 2. CBDA
✗ 3. DACB
✗ 4. ADBC

Question I
Option 1 I
Option 2 I
Option 3 I
Option 4 I
Statu
Chosen Optio

Adda247 GET IT ON Google Play

Comprehension:

Read the following passage and answer the questions that follow.

Living as we do with mass-produced food, markets and restaurants in every town, and giant supermarket complexes that are often just down the road, it takes some imagination to think of finding food every day in the natural environment. Yet that is just what humans (Homo sapiens) have done for most of their time on Earth — from their appearance about 200,000 years ago until about 11,000 years ago when they began to develop agriculture. Before Homo sapiens evolved, our hominine ancestors foraged for millions of years.

Foraging means relying on food provided by nature through the gathering of plants and small animals, birds and insects; scavenging animals killed by other predators; and hunting. The word foraging can be used interchangeably with 'hunting and gathering.'

Humans are not the only creatures who forage; many animals do too. What is different about human foraging? Answers may vary, but the common idea would be that humans, by means of our ability to communicate verbally, accumulated knowledge, passed it on to younger generations and worked together cooperatively. These skills enabled humans to gradually refine their foraging methods, further distinguishing us from some of our competitors in the animal kingdom.

In fact, one could say that foraging made us human. As fruit trees in the rain forest became less abundant in the cooling, drying climate, the hominines who survived had to find other food sources. As they did, many traits evolved: walking on two feet (bipedalism), loss of most hair, smaller intestines, larger brains and better communication. These are essentially the hallmarks of being human.

SubQuestion No : 11

Q.11 Which of the following does the writer NOT mention as a trait of being human?

Ans

✗ 1. Having larger brains

✓ 2. Engaging in social activities

✗ 3. Communicating with fellow beings

✗ 4. Walking erect on both feet

Adda247

Quest
Optio
Optio
Optio
Optio
Chosen

Adda247 GET IT ON Google Play

Comprehension:

Read the following passage and answer the questions that follow.

Living as we do with mass-produced food, markets and restaurants in every town, and giant supermarket complexes that are often just down the road, it takes some imagination to think of finding food every day in the natural environment. Yet that is just what humans (Homo sapiens) have done for most of their time on Earth — from their appearance about 200,000 years ago until about 11,000 years ago when they began to develop agriculture. Before Homo sapiens evolved, our hominine ancestors foraged for millions of years.

Foraging means relying on food provided by nature through the gathering of plants and small animals, birds and insects; scavenging animals killed by other predators; and hunting. The word foraging can be used interchangeably with 'hunting and gathering.'

Humans are not the only creatures who forage; many animals do too. What is different about human foraging? Answers may vary, but the common idea would be that humans, by means of our ability to communicate verbally, accumulated knowledge, passed it on to younger generations and worked together cooperatively. These skills enabled humans to gradually refine their foraging methods, further distinguishing us from some of our competitors in the animal kingdom.

In fact, one could say that foraging made us human. As fruit trees in the rain forest became less abundant in the cooling, drying climate, the hominines who survived had to find other food sources. As they did, many traits evolved: walking on two feet (bipedalism), loss of most hair, smaller intestines, larger brains and better communication. These are essentially the hallmarks of being human.

SubQuestion No : 12

Q.12 Select the most appropriate ANTONYM of the word 'abundant'.

Ans

✗ 1. Luxuriant

✗ 2. Lush

✓ 3. Scarce

✗ 4. Wasteful

Question ID :
Option 1 ID :
Option 2 ID :
Option 3 ID :
Option 4 ID :
Status :
Chosen Option :

Adda247 GET IT ON Google Play

Comprehension:

Read the following passage and answer the questions that follow.

Living as we do with mass-produced food, markets and restaurants in every town, and giant supermarket complexes that are often just down the road, it takes some imagination to think of finding food every day in the natural environment. Yet that is just what humans (Homo sapiens) have done for most of their time on Earth — from their appearance about 200,000 years ago until about 11,000 years ago when they began to develop agriculture. Before Homo sapiens evolved, our hominine ancestors foraged for millions of years.

Foraging means relying on food provided by nature through the gathering of plants and small animals, birds and insects; scavenging animals killed by other predators; and hunting. The word foraging can be used interchangeably with 'hunting and gathering.'

Humans are not the only creatures who forage; many animals do too. What is different about human foraging? Answers may vary, but the common idea would be that humans, by means of our ability to communicate verbally, accumulated knowledge, passed it on to younger generations and worked together cooperatively. These skills enabled humans to gradually refine their foraging methods, further distinguishing us from some of our competitors in the animal kingdom.

In fact, one could say that foraging made us human. As fruit trees in the rain forest became less abundant in the cooling, drying climate, the hominines who survived had to find other food sources. As they did, many traits evolved: walking on two feet (bipedalism), loss of most hair, smaller intestines, larger brains and better communication. These are essentially the hallmarks of being human.

SubQuestion No : 13

Q.13 The word that can best replace 'complexes' in the context is:

Ans

✗ 1. obsessions

✗ 2. fixations

✓ 3. facilities

✗ 4. preoccupations

Question I
Option 1 I
Option 2 I
Option 3 I
Option 4 I
Statu
Chosen Optio

Adda247 GET IT ON Google Play

Comprehension:

Read the following passage and answer the questions that follow.

Living as we do with mass-produced food, markets and restaurants in every town, and giant supermarket complexes that are often just down the road, it takes some imagination to think of finding food every day in the natural environment. Yet that is just what humans (Homo sapiens) have done for most of their time on Earth — from their appearance about 200,000 years ago until about 11,000 years ago when they began to develop agriculture. Before Homo sapiens evolved, our hominine ancestors foraged for millions of years.

Foraging means relying on food provided by nature through the gathering of plants and small animals, birds and insects; scavenging animals killed by other predators; and hunting. The word foraging can be used interchangeably with 'hunting and gathering.'

Humans are not the only creatures who forage; many animals do too. What is different about human foraging? Answers may vary, but the common idea would be that humans, by means of our ability to communicate verbally, accumulated knowledge, passed it on to younger generations and worked together cooperatively. These skills enabled humans to gradually refine their foraging methods, further distinguishing us from some of our competitors in the animal kingdom.

In fact, one could say that foraging made us human. As fruit trees in the rain forest became less abundant in the cooling, drying climate, the hominines who survived had to find other food sources. As they did, many traits evolved: walking on two feet (bipedalism), loss of most hair, smaller intestines, larger brains and better communication. These are essentially the hallmarks of being human.

SubQuestion No : 14

Q.14 Which of the following statements is endorsed by the passage?

Ans

✗ 1. Scavenging animals hunted for their own food like other predators.

✗ 2. The contribution of foraging to the development of the human race is uncertain.

✗ 3. Animals could rarely distinguish between edible and non-edible foods.

✓ 4. Human foraging was different because they could use their power of thinking and pass on knowledge.

Question ID :
Option 1 ID :
Option 2 ID :
Option 3 ID :
Option 4 ID :
Status :
Chosen Option :

Adda247 GET IT ON Google Play

Comprehension:

Read the following passage and answer the questions that follow.

Living as we do with mass-produced food, markets and restaurants in every town, and giant supermarket complexes that are often just down the road, it takes some imagination to think of finding food every day in the natural environment. Yet that is just what humans (Homo sapiens) have done for most of their time on Earth — from their appearance about 200,000 years ago until about 11,000 years ago when they began to develop agriculture. Before Homo sapiens evolved, our hominine ancestors foraged for millions of years.

Foraging means relying on food provided by nature through the gathering of plants and small animals, birds and insects; scavenging animals killed by other predators; and hunting. The word foraging can be used interchangeably with 'hunting and gathering.'

Humans are not the only creatures who forage; many animals do too. What is different about human foraging? Answers may vary, but the common idea would be that humans, by means of our ability to communicate verbally, accumulated knowledge, passed it on to younger generations and worked together cooperatively. These skills enabled humans to gradually refine their foraging methods, further distinguishing us from some of our competitors in the animal kingdom.

In fact, one could say that foraging made us human. As fruit trees in the rain forest became less abundant in the cooling, drying climate, the hominines who survived had to find other food sources. As they did, many traits evolved: walking on two feet (bipedalism), loss of most hair, smaller intestines, larger brains and better communication. These are essentially the hallmarks of being human.

SubQuestion No : 15

Q.15 The most appropriate title for this passage is:

Ans

✗ 1. Animal kingdom and food habits

✓ 2. Humans and Foraging

✗ 3. Why humans forage in forests

✗ 4. How eating habits evolved

Question ID :
Option 1 ID :
Option 2 ID :
Option 3 ID :
Option 4 ID :
Status :
Chosen Option :

Section : **Unit II Reasoning**

Adda247 GET IT ON Google Play

Q.1

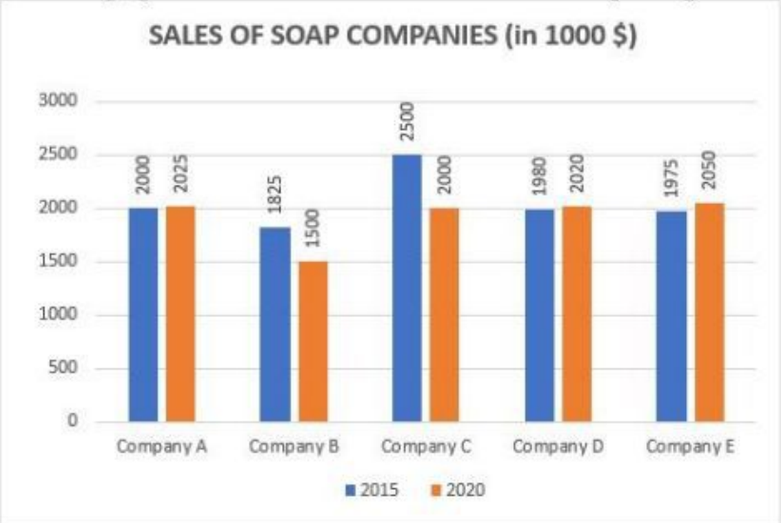

Study the given bar-graph and answer the question that follows.

The bar-graph shows the sales of five different soap companies in the years 2015 and 2020.

Which company is at the most percentage loss from 2015 to 2020?

Ans
✗ 1. D
✓ 2. C
✗ 3. A
✗ 4. B

Question ID :
Option 1 ID :
Option 2 ID :
Option 3 ID :
Option 4 ID :
Status :
Chosen Option :

Q.2 **In a certain code language, 'FOCUS' is written as 'TKWEG' and 'CALM' is written as 'WYNM'. How will 'GREAT' be written in the same language?**

Ans
✗ 1. SHYXE
✓ 2. SHUYF
✗ 3. SYHVF
✗ 4. SJVYE

Question ID :
Option 1 ID :
Option 2 ID :
Option 3 ID :
Option 4 ID :
Status :

Adda247 GET IT ON Google Play

Q.3

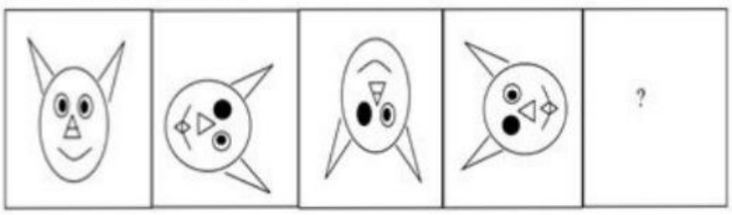

Select the figure from among the given options that can replace the question mark (?) in the following series.

Ans

✗ 1.

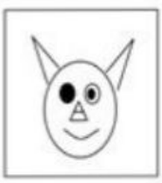

✗ 2.

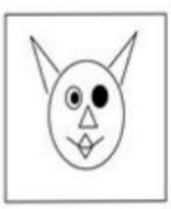

✗ 3.

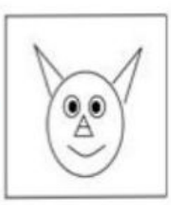

✓ 4.

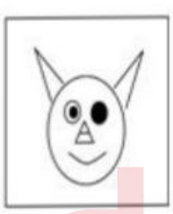

Question I
Option 1 I
Option 2 I
Option 3 I
Option 4 I
Statu
Chosen Optic

Q.4 **Select the number from among the given options that can replace the question mark (?) in the following series.**

3, 17, 73, 297, ? , 4777

Ans

✓ 1. 1193

✗ 2. 1183

✗ 3. 1089

✗ 4. 1219

Question I
Option 1 I
Option 2 I
Option 3 I
Option 4 I
Statu
Chosen Optic

Adda247 GET IT ON Google Play

Q.5 **Eight friends A, B, C, D, E, F, G and H are sitting around a circular table, facing the centre.**

A is sitting 2nd to the left to the C, who is 4th to the right to G.
Both C and G are not the neighbours of both A and F.
H is sitting at second right of B, who is neighbour of G.

If E is sitting third left of F, then who is sitting 5th to the left to H?

Ans
✗ 1. F
✗ 2. B
✗ 3. D
✓ 4. C

Question
Option 1
Option 2
Option 3
Option 4
Stat
Chosen Opti

Q.6 **Select the letter-cluster from among the given option that can replace the question mark (?) in the following series.**

JQMN, NMQJ, ?, VEYB, ZACX

Ans
✗ 1. RISH
✗ 2. SHFU
✓ 3. RIUF
✗ 4. VIFU

Question
Option 1
Option 2
Option 3
Option 4
Stat
Chosen Opti

Q.7 **Eva is ranked 3rd from the top, while Vicky is ranked 7th from the bottom. If there are 12 people between both of them, then what is the position of Eva from the bottom?**

Ans
✗ 1. 21st
✓ 2. 20th
✗ 3. 22nd
✗ 4. 19th

Question
Option 1
Option 2
Option 3
Option 4

Adda247 GET IT ON Google Play

Q.8 **Select the letter-cluster from among the given option that can replace the question mark (?) in the following series.**

LOT, NRX, KNS, OSY, ?

Ans
✔ 1. JMR
✘ 2. JNP
✘ 3. XFR
✘ 4. PMR

Question ID :
Option 1 ID :
Option 2 ID :
Option 3 ID :
Option 4 ID :
Status :
Chosen Option :

Q.9 **The equations in the statements represent the heights of the given letters. According to these equations, find who is the shortest amongst all.**

Statements:

I) $P > Q > R < L$

II) $L = N > P \leq K$

Ans
✘ 1. K
✘ 2. Q
✘ 3. N
✔ 4. R

Question ID :
Option 1 ID :
Option 2 ID :
Option 3 ID :
Option 4 ID :
Status :
Chosen Option :

Q.10 सात पेशेवर, सप्ताह के विभिन्न दिनों में (सोमवार से रविवार तक) एक कार्यालय जाते हैं। डॉक्टर, भूविज्ञानी से एक दिन पहले कार्यालय आता है। वास्तुकार, सोमवार से एक दिन पहले कार्यालय आता है। बैंकर, डॉक्टर से 3 दिन पहले और वास्तुकार के अगले दिन कार्यालय आता है। कोच, भूविज्ञानी के ठीक बाद कार्यालय आता है। इंजीनियर, मंगलवार को कार्यालय आता है। यदि फाइनेंसर, डॉक्टर से एक दिन पहले कार्यालय आता है, तो भूविज्ञानी किस दिन कार्यालय आता है?

Ans
✔ 1. शुक्रवार
✘ 2. बुधवार
✘ 3. गुरुवार
✘ 4. रविवार

Question ID :
Option 1 ID :
Option 2 ID :
Option 3 ID :

Adda247 GET IT ON Google Play

Q.11 In a certain code language,
A $ B means 'A is the daughter of B'.
A ∓ B means 'A is husband of B'.
A ∅ B means 'A is the wife of B'.
A ∃ B means 'A is the son of B'.
If D $ T ∅ M ∃ N ∓ K, then how is K related to D?

Ans
✗ 1. Mother's mother
✓ 2. Father's mother
✗ 3. Mother's father
✗ 4. Father's father

Quest
Optio
Optio
Optio
Optio
S
Chosen C

Q.12 **Three statements are given, followed by three conclusions numbered I, II and III. Assuming the statements to be true, even if they seem to be at variance with commonly known facts, decide which of the conclusions logically follow(s) from the statements.**
Statements:
1. All caps are buttons.
2. Some buttons are doors.
3. Some caps are bottles.
Conclusions:
I. Some bottles are doors.
II. No bottles are doors.
III. All buttons being bottles is a possibility.

Ans
✗ 1. Both conclusions II and III follow
✗ 2. Only conclusion III follows
✗ 3. Conclusion III follows and either conclusion I or II follows
✓ 4. Either conclusion I or II follows

Quest
Optio
Optio
Optio
Optio
S
Chosen C

Q.13 **If the second, fourth, sixth, ninth, tenth, and twelfth letter (from left) in the given series is used to make a meaningful word, then select the option that indicates the ANTONYM of the word so formed.**

(L) J L K Y P S F D E A C I (R)

Ans
✗ 1. New
✗ 2. Errorless
✗ 3. Simultaneously
✓ 4. Effortful

Quest
Optio
Optio
Optio
Optio

Adda247 GET IT ON Google Play

Q.14 **Two men A and B are talking to each other face to face, early in the morning. If B's shadow is exactly upon A's body, then in which direction is A facing?**

Ans
✗ 1. North
✓ 2. East
✗ 3. West
✗ 4. South

Question I
Option 1 I
Option 2 I
Option 3 I
Option 4 I
Statu
Chosen Optic

Q.15 **Three statements are given, followed by four conclusions numbered I, II III and IV. Assuming the statements to be true, even if they seem to be at variance with commonly known facts, decide which of the conclusions logically follow(s) from the statements.**
Statements:
1. All racquets are chairs.
2. No chairs are tables.
3. Some tables are doors.
Conclusions:
I. Some racquets can be doors.
II. All doors can be tables.
III. All chairs can be doors.
IV. No chairs being doors is a possibility.

Ans
✗ 1. Both conclusions I and II follow
✗ 2. Both conclusions II and III follow
✗ 3. Both conclusions I and III follow
✓ 4. All conclusions follow

Question I
Option 1 I
Option 2 I
Option 3 I
Option 4 I
Statu
Chosen Optic

Section : **Unit III Quantitative Aptitude**

Q.1 Find the mean proportion between 49, 81.

Ans
✗ 1. 60
✗ 2. 65
✗ 3. 62
✓ 4. 63

Question I
Option 1 I
Option 2 I
Option 3 I
Option 4 I
Statu
Chosen Optic

Adda247

Adda247 GET IT ON Google Play

Q.2 Two trains are traveling towards each other on parallel tracks. Train A is traveling at a speed of 80 km/h, while train B is traveling at a speed of 60 km/h. They are initially 300 kilometres apart. If they start at the same time, how long will it take for them to meet?

Ans
✔ 1. 2.14 hours
✘ 2. 1.28 hours
✘ 3. 1.14 hours
✘ 4. 2.28 hours

Question ID
Option 1 ID
Option 2 ID
Option 3 ID
Option 4 ID
Status
Chosen Option

Q.3 A group of workers can complete a project in 30 days if they work 6 hours a day. However, due to some constraints, the number of workers available is reduced by 25%, and they can only work 4 hours a day. How many additional days will it take for the reduced workforce to complete the project?

Ans
✘ 1. 60 days
✘ 2. 15 days
✘ 3. 45 days
✔ 4. 30 days

Question ID
Option 1 ID
Option 2 ID
Option 3 ID
Option 4 ID
Status
Chosen Option

Q.4 The batting average for 50 innings of a cricket player is 60 runs. His highest score exceeds his lowest score by 118 runs. If these two innings are excluded, the average of the remaining 48 innings is 60. Find the highest score.

Ans
✘ 1. 118 runs
✔ 2. 119 runs
✘ 3. 115 runs
✘ 4. 122 runs

Question ID
Option 1 ID
Option 2 ID
Option 3 ID
Option 4 ID
Status
Chosen Option

Adda247

Adda247 GET IT ON Google Play

Q.5 If a driver increased her speed from 40 km/h to 50 km/h, she takes one hour less than the usual time to cover a certain distance. What is the distance covered by the driver?

Ans
✔ 1. 200 km
✘ 2. 180 km
✘ 3. 120 km
✘ 4. 100 km

Question ID
Option 1 ID
Option 2 ID
Option 3 ID
Option 4 ID
Status
Chosen Option

Q.6 A group of 6 workers can complete a project in 12 days. However, due to unforeseen circumstances, 2 workers had to leave after 3 days. How many additional days will it take for the remaining workers to complete the project?

Ans
✘ 1. 6 days
✘ 2. 5.5 days
✔ 3. 4.5 days
✘ 4. 5 days

Question ID
Option 1 ID
Option 2 ID
Option 3 ID
Option 4 ID
Status
Chosen Option

Q.7 The salaries of A, B, and C are in the ratio 4 : 5 : 6. After one year, based on their work, A's and C's salaries are increased by 5% and 15%, respectively, and B's salary is decreased by 10%. Find the new ratio of their salaries.

Ans
✘ 1. 3 : 2 : 1
✘ 2. 12 : 8 : 14
✔ 3. 14 : 15 : 23
✘ 4. 1 : 2 : 3

Question ID
Option 1 ID
Option 2 ID
Option 3 ID
Option 4 ID
Status
Chosen Option

Adda247

Adda247 GET IT ON Google Play

Q.8 A shop keeper sells a wardrobe for ₹12,000 making a profit of 20%. What is the cost price of the wardrobe?

Ans
✗ 1. ₹14,000
✗ 2. ₹8,000
✓ 3. ₹10,000
✗ 4. ₹9,000

Question
Option 1
Option 2
Option 3
Option 4
Stat
Chosen Opti

Q.9 A bag contains 600 coins of ₹1 denomination and 1200 coins of ₹2 denomination. If 10% of ₹1 coins and 15% of ₹2 coins are removed, the percentage of money removed from the bag is:

Ans
✗ 1. 12%
✗ 2. 13%
✓ 3. 14%
✗ 4. 10%

Question
Option 1
Option 2
Option 3
Option 4
Stat
Chosen Opti

Q.10 Two numbers are chosen from 1 to 20. Find the probability that they are consecutive.

Ans
✓ 1. 0.1
✗ 2. 0.2
✗ 3. 0.3
✗ 4. 0.4

Question
Option 1
Option 2
Option 3
Option 4
Stat
Chosen Opti

Adda247

Adda247 GET IT ON Google Play

Q.11 Find the simple interest rate per annum if a person invested ₹5,000 for two years and received ₹5,600 at the end of two years.

Ans
✗ 1. 8%
✓ 2. 6%
✗ 3. 18%
✗ 4. 12%

Question
Option 1
Option 2
Option 3
Option 4
Sta
Chosen Opt

Q.12 The temperature in a city increased from 25 degrees Celsius to 32 degrees Celsius during the summer season. Calculate the percentage change in temperature during this period.

Ans
✗ 1. 22% increase
✓ 2. 28% increase
✗ 3. 25% increase
✗ 4. 16% increase

Question
Option 1
Option 2
Option 3
Option 4
Sta
Chosen Opt

Q.13 The average of five number is 12 and the average of three of those number is 14. Find the average of the rest of the two numbers.

Ans
✗ 1. 18
✗ 2. 10
✗ 3. 13
✓ 4. 9

Question
Option 1
Option 2
Option 3
Option 4
Sta
Chosen Opt

Adda247

Adda247 GET IT ON Google Play

Q.14 What is the probability that a randomly chosen two-digit positive integer is a multiple of 5?

Ans
✔ 1. 0.1
✘ 2. 0.25
✘ 3. 0.52
✘ 4. 0.5

Question
Option 1
Option 2
Option 3
Option 4
Stat
Chosen Opti

Q.15 A shopkeeper bought a batch of shirts for ₹2,000. He sold 60% of the shirts at a 20% profit, and the remaining 40% of the shirts at a 10% loss. Find the overall profit or loss percentage on the entire batch of shirts.

Ans
✘ 1. 16% loss
✔ 2. 8% loss
✘ 3. 8% profit
✘ 4. 16% profit

Question
Option 1
Option 2
Option 3
Option 4
Stat
Chosen Opti

Section : **Unit IV General Knowledge**

Q.1 _____ **won the most medals (total) at the 3rd edition of Khelo India Winter Games.**

Ans
✘ 1. Himachal Pradesh
✔ 2. Jammu and Kashmir
✘ 3. Maharashtra
✘ 4. Uttarakhand

Question
Option 1
Option 2
Option 3
Option 4
Stat
Chosen Opti

Adda247 GET IT ON Google Play

Q.2 **What is the approximate amount allocated by the Government of India for its flagship rural housing scheme 'Pradhan Mantri Awaas Yojana (Gramin)' for the financial year 2023-24?**

Ans
- ✗ 1. ₹79,500 crore
- ✗ 2. ₹60,000 crore
- ✗ 3. ₹79,000 crore
- ✓ 4. ₹54,500 crore

Question
Option 1
Option 2
Option 3
Option 4
Stat
Chosen Opti

Q.3 **In which year was Bandhan-Konnagar started as an NGO, following which it provided micro-finance services in West Bengal?**

Ans
- ✗ 1. 2003
- ✗ 2. 2002
- ✗ 3. 2000
- ✓ 4. 2001

Question
Option 1
Option 2
Option 3
Option 4
Stat
Chosen Opti

Q.4 **Which of the following is Asia's oldest and the world's third oldest football tournament?**

Ans
- ✗ 1. Santosh Trophy
- ✗ 2. Federation Cup
- ✗ 3. Super Cup
- ✓ 4. Durand Cup

Question
Option 1
Option 2
Option 3
Option 4
Stat
Chosen Opti

Adda247

Adda247 GET IT ON Google Play

Q.5 Kyriakos Mitsotakis was elected as Prime Minister for a second term, in June 2023, of which of the following countries?

Ans
✗ 1. Italy
✗ 2. Belarus
✓ 3. Greece
✗ 4. Lithuania

Question ID
Option 1 ID
Option 2 ID
Option 3 ID
Option 4 ID
Status
Chosen Option

Q.6 Where was the 5th International Conference on Disaster Resilient Infrastructure (ICDRI) 2023 held in April 2023?

Ans
✗ 1. Mumbai
✓ 2. New Delhi
✗ 3. Chennai
✗ 4. Bengaluru

Question ID
Option 1 ID
Option 2 ID
Option 3 ID
Option 4 ID
Status
Chosen Option

Q.7 In which of the following states was the Siyom bridge inaugurated in January 2023?

Ans
✗ 1. Assam
✗ 2. Tripura
✓ 3. Arunachal Pradesh
✗ 4. Manipur

Question ID
Option 1 ID
Option 2 ID
Option 3 ID
Option 4 ID
Status
Chosen Option

Q.8 In the year _____, G7 (Group of Seven) countries agreed to adopt new Digital Trade Principles to guide the group's approach to digital trade.

Ans
✗ 1. 2022
✗ 2. 2019
✗ 3. 2020
✓ 4. 2021

Question ID
Option 1 ID
Option 2 ID
Option 3 ID
Option 4 ID

Adda247 GET IT ON Google Play

Q.9 Which of the following statements about Godavari river is INCORRECT?

Ans
✗ 1. The Godavari is joined by a number of tributaries, such as the Purna, the Wardha, the Pranhita, the Manjra, the Wainganga and the Penganga.

✗ 2. It rises in the Sahyadri, at an altitude of 3,500 feet above mean sea level near Trimbakeshwar in the Nasik district of Maharashtra.

✗ 3. The Godavari in the Southern Peninsula has the second largest river basin in India.

✓ 4. At Harishchandragad, the river divides into two branches, Gautami and Vasistha.

Question ID :
Option 1 ID :
Option 2 ID :
Option 3 ID :
Option 4 ID :
Status :
Chosen Option :

Q.10 Which of the following organisations jointly developed a performance-based navigation system for helicopters, for which India conducted Asia's first demonstration in May 2023?

Ans
✗ 1. Indian Space Research Organisation (ISRO) and The Indian Air Force

✓ 2. Indian Space Research Organisation (ISRO) and the Airports Authority of India

✗ 3. The Raman Research Institute and the Airports Authority of India

✗ 4. Indian Space Research Organisation (ISRO) and The Raman Research Institute

Question ID :
Option 1 ID :
Option 2 ID :
Option 3 ID :
Option 4 ID :
Status :
Chosen Option :

Adda247

Q.11 What is the (approximate) amount of financial assistance approved by International Monetary Fund for Sri Lanka in March 2023 to help the country overcome its economic crisis?

Ans
✓ 1. US$3 billion

✗ 2. US$2 billion

✗ 3. US$2.5 billion

✗ 4. US$3.5 billion

Question ID :
Option 1 ID :
Option 2 ID :
Option 3 ID :
Option 4 ID :
Status :
Chosen Option :

Adda247 GET IT ON Google Play

Q.12 Which of the following countries can now use the Indian rupee to settle its trade with India in addition to other currencies, as per an announcement made by the Ministry of External Affairs – Government of India on 1 April 2023?

Ans
✗ 1. Thailand
✗ 2. Indonesia
✗ 3. Vietnam
✓ 4. Malaysia

Question ID
Option 1 ID
Option 2 ID
Option 3 ID
Option 4 ID
Status
Chosen Option

Q.13 Which of the following countries accorded equivalence to central counterparties authorised by the Reserve Bank of India (RBI), in June 2023?

Ans
✗ 1. The US
✗ 2. Australia
✓ 3. The UK
✗ 4. Germany

Question ID
Option 1 ID
Option 2 ID
Option 3 ID
Option 4 ID
Status
Chosen Option

Q.14 In May 2023, the Reserve Bank of India (RBI) warned banks against the practice of _____, that is done by banks to prevent the previous loan from being considered a bad debt in the banks' records.

Ans
✗ 1. revolving of loans
✗ 2. balancing of loans
✗ 3. honeycombing of Loans
✓ 4. evergreening of loans

Question ID
Option 1 ID
Option 2 ID
Option 3 ID
Option 4 ID
Status
Chosen Option

Adda247

Adda247 GET IT ON Google Play

15 निम्नलिखित में से कौन-सी, 'स्थायी पवन' हैं?

A) व्यापारिक पवन

B) पश्चिमी पवन

C) पूर्वी पवन

D) मानसूनी पवन

ns

✔ 1. केवल A, B और C

✘ 2. केवल A और B

✘ 3. केवल B, C और D

✘ 4. केवल C और D

Adda247