Adda247 GET IT ON Google Play

Junior Engineer Civil Mechanical and Electrical Examination 2024 Paper I

Roll Number	
Candidate Name	
Venue Name	
Exam Date	06/06/2024
Exam Time	5:00 PM - 7:00 PM
Subject	Junior Engineer 2024 Civil Paper I

Section : **General Intelligence and Reasoning**

Q.1 Select the word-pair that best represents a similar relationship to the one expressed in the pair of words given below.
(The words must be considered as meaningful English words and must not be related to each other based on the number of letters/number of consonants/vowels in the word.)

Pressure : Pascal

Ans
✔ 1. Work : Joule
✘ 2. Momentum : Newton
✘ 3. Force : Watt
✘ 4. Electric Current : Kelvin

Question ID : **630680565341**
Option 1 ID : **6306802210339**
Option 2 ID : **6306802210340**
Option 3 ID : **6306802210338**
Option 4 ID : **6306802210341**
Status : **Answered**
Chosen Option : **3**

Q.2 Select the correct option that indicates the arrangement of the following words in a logical and meaningful order (in terms of food chain).

1. Grass
2. Grasshopper
3. Frog
4. Snake
5. Eagle

Ans
✔ 1. 1, 2, 3, 4, 5
✘ 2. 2, 3, 4, 5, 1
✘ 3. 3, 4, 5, 2, 1
✘ 4. 2, 4, 3, 1, 5

Question ID : **630680395048**
Option 1 ID : **6306801540460**
Option 2 ID : **6306801540461**
Option 3 ID : **6306801540462**
Option 4 ID : **6306801540463**
Status : **Answered**
Chosen Option : **1**

Test Prime

ALL EXAMS, ONE SUBSCRIPTION

70,000+ Mock Tests

Personalised Report Card

Unlimited Re-Attempt

600+ Exam Covered

Previous Year Papers

500% Refund

IBPS

NABARD

INDIAN RAILWAYS

ATTEMPT FREE MOCK NOW

Q.3 CEG is related to KMO in a certain way based on the English alphabetical order. In the same way, GIK is related to OQS. To which of the following is MOQ related, following the same logic?

Ans
1. LNP
2. BDF
3. UWY
4. IKM

Question ID : **630680375831**
Option 1 ID : **6306801464397**
Option 2 ID : **6306801464395**
Option 3 ID : **6306801464398**
Option 4 ID : **6306801464396**
Status : **Answered**
Chosen Option : **3**

Q.4 In a certain code language, 'he is right' is coded as 'ab yo km' and 'right now here' is coded as 'km gh bd'. How is 'right' coded in the given language?

Ans
1. gh
2. yo
3. ab
4. km

Question ID : **630680377685**
Option 1 ID : **6306801471802**
Option 2 ID : **6306801471800**
Option 3 ID : **6306801471799**
Option 4 ID : **6306801471801**
Status : **Answered**
Chosen Option : **4**

Q.5

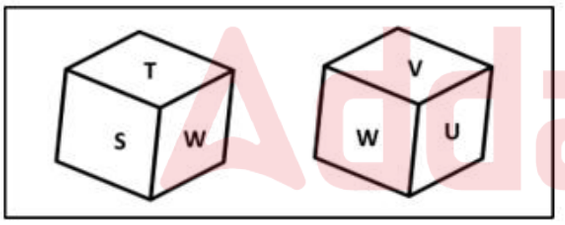

A dice has its faces marked by letters R, S, T, U, V and W. Two positions of the same dice are shown below. Which face is opposite to face R?

Ans
1. V
2. T
3. W
4. S

Question ID : **630680524641**
Option 1 ID : **6306802050666**
Option 2 ID : **6306802050663**
Option 3 ID : **6306802050665**
Option 4 ID : **6306802050664**
Status : **Answered**
Chosen Option : **3**

Adda247 GET IT ON Google Play

Q.6 **Select the set in which the numbers are related in the same way as are the numbers of the following sets.**
(NOTE: Operations should be performed on the whole numbers, without breaking down the numbers into its constituent digits. E.g., 13 – Operations on 13 such as adding/subtracting/multiplying etc. to 13 can be performed. Breaking down 13 into 1 and 3 and then performing mathematical operations on 1 and 3 is not allowed.)
(6, 18, 123)
(17, 9, 168)

Ans
✗ 1. (18, 5, 100)
✓ 2. (14, 8, 127)
✗ 3. (21, 7, 147)
✗ 4. (20, 6, 94)

Question ID : **630680378065**
Option 1 ID : **6306801473321**
Option 2 ID : **6306801473320**
Option 3 ID : **6306801473319**
Option 4 ID : **6306801473322**
Status : **Answered**
Chosen Option : **3**

Q.7 **In a certain code language, 'FISH' is coded as '7913' and 'SALE' is coded as '8641'. What is the code for 'S' in the given language?**

Ans
✗ 1. 3
✗ 2. 8
✗ 3. 4
✓ 4. 1

Question ID : **630680376550**
Option 1 ID : **6306801467268**
Option 2 ID : **6306801467270**
Option 3 ID : **6306801467269**
Option 4 ID : **6306801467267**
Status : **Answered**
Chosen Option : **4**

Q.8 **What should come in place of the question mark (?) in the given series based on the English alphabetical order?**
LFC, IDZ, FBW, CZT, ZXQ, ?

Ans
✗ 1. UWM
✓ 2. WVN
✗ 3. XZR
✗ 4. XYP

Question ID : **630680379362**
Option 1 ID : **6306801478494**
Option 2 ID : **6306801478491**
Option 3 ID : **6306801478493**
Option 4 ID : **6306801478492**
Status : **Answered**
Chosen Option : **2**

Adda247 GET IT ON Google Play

Q.9 **Seven friends S, Q, K, P, E, C and N have different ages. S is older than N but younger than E. K is older than P. Q is younger than E. C is younger than K. N is older than P. C is older than P. K is younger than Q. Which among them is the oldest?**

Ans
✔ 1. E
✘ 2. K
✘ 3. Q
✘ 4. N

Question ID : **630680519093**
Option 1 ID : **6306802028834**
Option 2 ID : **6306802028832**
Option 3 ID : **6306802028833**
Option 4 ID : **6306802028835**
Status : **Answered**
Chosen Option : **1**

Q.10 What will come in place of the question mark (?) in the following equation if '+' and '–' are interchanged and '×' and '÷' are interchanged?

$42 \times 6 + 5 \div 8 - 34 = ?$

Ans
✘ 1. 4
✘ 2. 5
✘ 3. 3
✔ 4. 1

Question ID : **630680376972**
Option 1 ID : **6306801468953**
Option 2 ID : **6306801468952**
Option 3 ID : **6306801468951**
Option 4 ID : **6306801468954**
Status : **Answered**
Chosen Option : **4**

Q.11 **If'+' means 'subtraction', '–' means 'division', '÷' means 'multiplication' and'×' means 'addition', then what will come in place of the question mark (?) in the following equation?**
30 − 5 × 2960 + 74 ÷ 4 = ?

Ans
✘ 1. 2671
✔ 2. 2670
✘ 3. 2673
✘ 4. 2674

Question ID : **630680549694**
Option 1 ID : **6306802149208**
Option 2 ID : **6306802149209**
Option 3 ID : **6306802149210**
Option 4 ID : **6306802149211**
Status : **Answered**
Chosen Option : **2**

Q.12

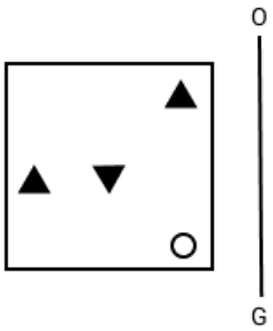

Select the correct mirror image of the given figure when the mirror is placed at OG as shown below.

Ans

✗ 1.
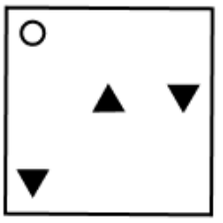

✗ 2.
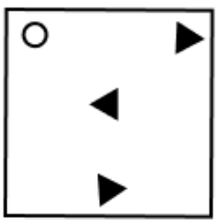

✓ 3.
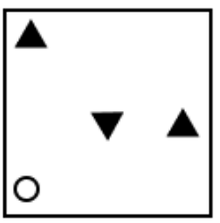

✗ 4.
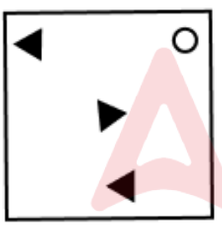

Question ID : **630680462561**
Option 1 ID : **6306801806447**
Option 2 ID : **6306801806448**
Option 3 ID : **6306801806449**
Option 4 ID : **6306801806450**
Status : **Answered**
Chosen Option : **3**

Q.13

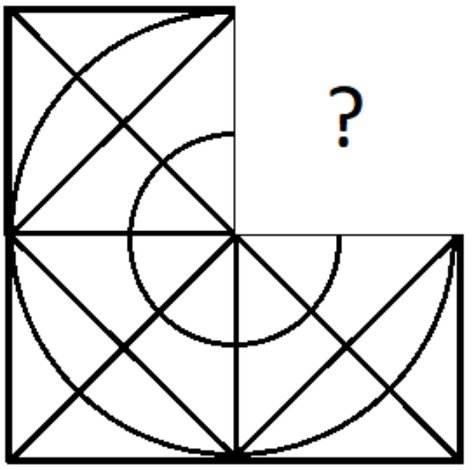

Select the option figure that will replace the question mark (?) in the figure given below to complete the pattern.

Ans

✔ 1.
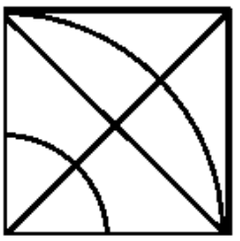

✘ 2.
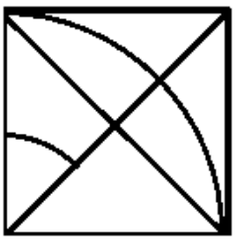

✘ 3.
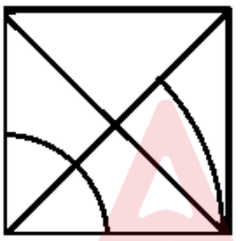

✘ 4.
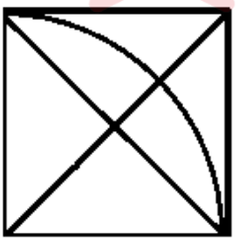

Question ID : **630680525512**
Option 1 ID : **6306802054133**
Option 2 ID : **6306802054135**
Option 3 ID : **6306802054132**
Option 4 ID : **6306802054134**
Status : **Answered**
Chosen Option : **1**

Adda247 GET IT ON Google Play

Q.14 **What should come in place of the question mark (?) in the given series based on the English alphabetical order?**
FZP, DYU, BXZ, ZWE, ?

Ans
✗ 1. YOU
✗ 2. ZUM
✓ 3. XVJ
✗ 4. YWN

Question ID : **630680386937**
Option 1 ID : **6306801508461**
Option 2 ID : **6306801508459**
Option 3 ID : **6306801508460**
Option 4 ID : **6306801508458**
Status : **Answered**
Chosen Option : **3**

Q.15 **PTOS is related to NRMQ in a certain way based on the English alphabetical order. In the same way, JNIM is related to HLGK. To which of the following is QUPT related, following the same logic?**

Ans
✗ 1. SORN
✗ 2. SONR
✓ 3. OSNR
✗ 4. OSRN

Question ID : **630680376570**
Option 1 ID : **6306801467347**
Option 2 ID : **6306801467348**
Option 3 ID : **6306801467349**
Option 4 ID : **6306801467350**
Status : **Answered**
Chosen Option : **3**

Q.16

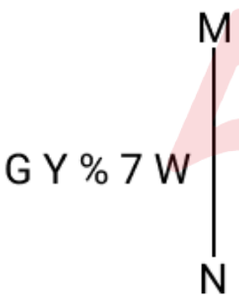

Select the correct mirror image of the given figure when the mirror is placed at MN as shown below.

Ans
✗ 1. 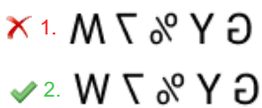
✓ 2. 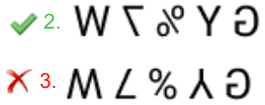
✗ 3. 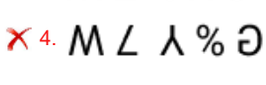
✗ 4.

Question ID : **630680456653**
Option 1 ID : **6306801783575**
Option 2 ID : **6306801783576**
Option 3 ID : **6306801783577**
Option 4 ID : **6306801783578**
Status : **Answered**
Chosen Option : **2**

Adda247 GET IT ON Google Play

Q.17 **What should come in place of the question mark (?) in the given series based on the English alphabetical order**
PRT, LNP, HJL, DFH, ?

Ans
✔ 1. ZBD
✘ 2. YBD
✘ 3. ZAD
✘ 4. YAD

Question ID : **630680376903**
Option 1 ID : **6306801468676**
Option 2 ID : **6306801468678**
Option 3 ID : **6306801468675**
Option 4 ID : **6306801468677**
Status : **Answered**
Chosen Option : **1**

Q.18 **Select the set in which the numbers are related in the same way as are the numbers of the following sets.**
(NOTE: Operations should be performed on the whole numbers, without breaking down the numbers into its constituent digits. E.g. 13 – Operations on 13 such as adding/subtracting/multiplying etc. to 13 can be performed. Breaking down 13 into 1 and 3 and then performing mathematical operations on 1 and 3 is not allowed.)
(16, 9, 14)
(33, 11, 44)

Ans
✘ 1. (22, 6, 30)
✔ 2. (18, 7, 22)
✘ 3. (17, 4, 22)
✘ 4. (41, 23, 25)

Question ID : **630680376815**
Option 1 ID : **6306801468324**
Option 2 ID : **6306801468323**
Option 3 ID : **6306801468326**
Option 4 ID : **6306801468325**
Status : **Answered**
Chosen Option : **2**

Q.19 **What will come in place of the question mark (?) in the following equation if '+' and '–' are interchanged and '×' and '÷' are interchanged?**
55 × 5 – 3 ÷ 6 + 12 = ?

Ans
✘ 1. 21
✘ 2. 15
✔ 3. 17
✘ 4. 13

Question ID : **630680376797**
Option 1 ID : **6306801468254**
Option 2 ID : **6306801468252**
Option 3 ID : **6306801468253**
Option 4 ID : **6306801468251**
Status : **Answered**
Chosen Option : **3**

Adda247 GET IT ON Google Play

Q.20 **Dilip starts from point A and drives 6 km towards the North. He then takes a right turn and drives 2 km. He then takes a left turn and drives 3 km. He then takes a left turn and drives 7 km. He takes a final left turn and drives 9 km to reach point B. How far (shortest distance) and towards which direction should he drive in order to reach Point A again? (All turns are 90 degrees turns only unless specified)**

Ans
✔ 1. 5 km East
✘ 2. 3 km East
✘ 3. 5 km West
✘ 4. 6 km West

Question ID : **630680376854**
Option 1 ID : **6306801468481**
Option 2 ID : **6306801468479**
Option 3 ID : **6306801468482**
Option 4 ID : **6306801468480**
Status : **Answered**
Chosen Option : **1**

Q.21 **The position(s) of how many letters will remain unchanged if each of the letters in the word PLANKED is arranged in the English alphabetical order?**

Ans
✘ 1. Three
✔ 2. Zero
✘ 3. Two
✘ 4. One

Question ID : **630680396642**
Option 1 ID : **6306801546660**
Option 2 ID : **6306801546661**
Option 3 ID : **6306801546662**
Option 4 ID : **6306801546663**
Status : **Answered**
Chosen Option : **2**

Q.22 **P, Q, R, S, T, U and V are sitting around a circular table facing the centre (not necessarily in the same order). P is sitting to the immediate left of V. R is sitting to the immediate right of T. U is sitting to the immediate left of P and immediate right of S. Q is sitting to the immediate left of S. T is sitting to the immediate right of V. Who is sitting to the immediate left of Q?**

Ans
✘ 1. P
✔ 2. R
✘ 3. V
✘ 4. U

Question ID : **630680377011**
Option 1 ID : **6306801469108**
Option 2 ID : **6306801469109**
Option 3 ID : **6306801469110**
Option 4 ID : **6306801469107**
Status : **Answered**
Chosen Option : **2**

Adda247 GET IT ON Google Play

Q.23 Select the option in which the numbers share the same relationship as that shared by the given number triads.
9-5-1
14-10-6
(NOTE: Operations should be performed on the whole number, without breaking down the numbers into its constituent digits. E.g. 13- Operations on 13 such as adding/subtracting/multiplying etc. to 13 can be performed. Breaking down 13 into 1 and 3 and then performing mathematical operations on 1 and 3 is NOT allowed.)

Ans
✗ 1. 21-16-14
✗ 2. 25-21-19
✗ 3. 30-28-26
✓ 4. 20-16-12

Question ID : **630680387175**
Option 1 ID : **6306801509395**
Option 2 ID : **6306801509396**
Option 3 ID : **6306801509397**
Option 4 ID : **6306801509394**
Status : **Answered**
Chosen Option : **4**

Q.24 CE 13 is related to GI 19 in a certain way. In the same way, KM 19 is related to OQ 25. To which of the following is SU 17 related, following the same logic?

Ans
✗ 1. YZ 23
✗ 2. LI 23
✓ 3. WY 23
✗ 4. MP 21

Question ID : **630680376956**
Option 1 ID : **6306801468887**
Option 2 ID : **6306801468890**
Option 3 ID : **6306801468888**
Option 4 ID : **6306801468889**
Status : **Answered**
Chosen Option : **3**

Q.25 In a certain code language,
A @ B means 'A is the mother of B'
A – B means 'A is the brother of B'
A % B means 'A is the son of B'
A ÷ B means 'A is the father of B'
Based on the above, how is E related to M if 'E % F ÷ G – H @ M'?

Ans
✗ 1. Mother's father
✓ 2. Mother's brother
✗ 3. Brother
✗ 4. Father

Question ID : **630680376958**
Option 1 ID : **6306801468896**
Option 2 ID : **6306801468897**
Option 3 ID : **6306801468898**
Option 4 ID : **6306801468895**
Status : **Answered**
Chosen Option : **2**

Adda247 GET IT ON Google Play

Q.26 What should come in place of the question mark (?) in the given series based on the English alphabetical order?
VUR, TSP, RQN, POL, ?

Ans
✗ 1. MLI
✗ 2. NMK
✓ 3. NMJ
✗ 4. MLK

Question ID : **630680379934**
Option 1 ID : **6306801480771**
Option 2 ID : **6306801480774**
Option 3 ID : **6306801480772**
Option 4 ID : **6306801480773**
Status : **Answered**
Chosen Option : **3**

Q.27 Select the correct option that indicates the arrangement of the following words in a logical and meaningful order.
1. State
2. Village
3. District
4. Nation
5. House

Ans
✗ 1. 4, 2, 1, 5, 3
✓ 2. 4, 1, 3, 2, 5
✗ 3. 4, 5, 2, 3, 1
✗ 4. 4, 3, 5, 1, 2

Question ID : **630680565837**
Option 1 ID : **6306802212300**
Option 2 ID : **6306802212301**
Option 3 ID : **6306802212303**
Option 4 ID : **6306802212302**
Status : **Answered**
Chosen Option : **2**

Q.28 'UV 4' is related to 'WX 16' in a certain way based on the English alphabetical and numerical order. In the same way, 'PQ 3' is related to 'RS 9'. To which of the following is 'AB 5' related following the same logic?

Ans
✗ 1. CD 10
✗ 2. AC 25
✗ 3. CE 25
✓ 4. CD 25

Question ID : **630680377765**
Option 1 ID : **6306801472119**
Option 2 ID : **6306801472122**
Option 3 ID : **6306801472121**
Option 4 ID : **6306801472120**
Status : **Answered**
Chosen Option : **4**

Adda247 GET IT ON Google Play

Q.29 **Read the given statements and conclusions carefully. Assuming that the information given in the statements is true, even if it appears to be at variance with commonly known facts, decide which of the given conclusions logically follow(s) from the statements.**
Statements: Some phones are tablets. Some tablets are laptops.
Conclusion 1: Some laptops are phones.
Conclusion 2: No phone is a laptop.

Ans
✗ 1. Both conclusion (1) and conclusion (2) follow
✗ 2. Only conclusion (2) follows
✗ 3. Only conclusion (1) follows
✓ 4. None of the conclusions follow

Question ID : **630680381549**
Option 1 ID : **6306801487129**
Option 2 ID : **6306801487128**
Option 3 ID : **6306801487127**
Option 4 ID : **6306801487130**
Status : **Answered**
Chosen Option : **4**

Q.30 **In a certain code language, 'DYO' is coded as '44' and 'PDX' is coded as '44'. What is the code for 'ZMB' in the given language?**

Ans
✗ 1. 48
✗ 2. 56
✗ 3. 52
✓ 4. 41

Question ID : **630680390912**
Option 1 ID : **6306801524065**
Option 2 ID : **6306801524064**
Option 3 ID : **6306801524063**
Option 4 ID : **6306801524062**
Status : **Answered**
Chosen Option : **4**

Q.31 **What should come in place of the question mark (?) in the given series?**
54, 43, 33, 24, 16, ?

Ans
✗ 1. 8
✗ 2. 6
✗ 3. 11
✓ 4. 9

Question ID : **630680380559**
Option 1 ID : **6306801483226**
Option 2 ID : **6306801483223**
Option 3 ID : **6306801483224**
Option 4 ID : **6306801483225**
Status : **Answered**
Chosen Option : **4**

Adda247 GET IT ON Google Play

Q.32 **In a certain code language,**
'A + B' means 'A is the husband of B',
'A − B' means 'A is the wife of B',
'A × B' means 'A is the father of B', and
'A ÷ B' means 'A is the sister of B'.
How is P related to T if 'P − Q × R ÷ S + T'?

Ans
✗ 1. Father's mother
✓ 2. Husband's mother
✗ 3. Brother's wife
✗ 4. Son's wife

Question ID : **630680377457**
Option 1 ID : **6306801470893**
Option 2 ID : **6306801470894**
Option 3 ID : **6306801470892**
Option 4 ID : **6306801470891**
Status : **Answered**
Chosen Option : **2**

Q.33 **What should come in place of the question mark (?) in the given series based on the English alphabetical order?**

CGPY, KOXG, SWFO, AENW, ?

Ans
✓ 1. IMVE
✗ 2. IVEB
✗ 3. IMNJ
✗ 4. IKJU

Question ID : **630680469533**
Option 1 ID : **6306801833899**
Option 2 ID : **6306801833900**
Option 3 ID : **6306801833901**
Option 4 ID : **6306801833902**
Status : **Answered**
Chosen Option : **1**

Q.34 **PUQT is related to RWSV in a certain way based on the English alphabetical order. In the same way, SXTW is related to UZVY. To which of the following is KPLO related, following the same logic?**

Ans
✗ 1. NRMQ
✓ 2. MRNQ
✗ 3. MRNP
✗ 4. NRQM

Question ID : **630680379504**
Option 1 ID : **6306801479060**
Option 2 ID : **6306801479062**
Option 3 ID : **6306801479061**
Option 4 ID : **6306801479059**
Status : **Answered**
Chosen Option : **3**

Adda247 GET IT ON Google Play

Q.35 **Select the triad in which the numbers are related to each other in the same way as are the numbers of the given triads.**
(NOTE: Operations should be performed on the whole numbers, without breaking down the numbers into its constituent digits. E.g. 13 – Operations on 13 such as adding /deleting /multiplying etc. to 13 can be performed. Breaking down 13 into 1 and 3 and then performing mathematical operations on 1 and 3 is not allowed.)
(218, 121, 97)
(254, 138, 116)

Ans
✗ 1. (267, 118, 129)
✗ 2. (312, 194, 128)
✗ 3. (296, 147, 156)
✓ 4. (325, 184, 141)

Question ID : **630680392059**
Option 1 ID : **6306801528612**
Option 2 ID : **6306801528613**
Option 3 ID : **6306801528611**
Option 4 ID : **6306801528610**
Status : **Answered**
Chosen Option : **4**

Q.36 **Read the given statements and conclusions carefully. You have to take the given statements to be true even if they seem to be at variance from commonly known facts. You have to decide which conclusion/s logically follow/s from the given statements.**

Statements: All plants are rocks. All rocks are lakes. No lake is a kite.

Conclusions:

(I) No rock is a kite.

(II) At least some lakes are plants.

Ans
✗ 1. Only conclusion (II) follows.
✓ 2. Both conclusions (I) and (II) follow.
✗ 3. Neither conclusion (I) nor (II) follows.
✗ 4. Only conclusion (I) follows.

Question ID : **630680376862**
Option 1 ID : **6306801468512**
Option 2 ID : **6306801468514**
Option 3 ID : **6306801468513**
Option 4 ID : **6306801468511**
Status : **Answered**
Chosen Option : **4**

Q.37 **What should come in place of the question mark (?) in the given series based on the English alphabetical order?**
NTZ, LRX, JPV, HNT, ?

Ans
✗ 1. FMR
✗ 2. GLR
✗ 3. GLN
✓ 4. FLR

Question ID : **630680376691**
Option 1 ID : **6306801467829**
Option 2 ID : **6306801467828**
Option 3 ID : **6306801467830**
Option 4 ID : **6306801467827**
Status : **Answered**
Chosen Option : **4**

Q.38 'TOUR' is related to 'VQWT' in a certain way based on the English alphabetical order. In the same way, 'QLRO' is related to 'SNTQ'. To which of the following is 'MHNK' related following the same logic?

Ans
1. OJMP
2. JOPM
3. JOMP
4. OJPM

Question ID : **630680387671**
Option 1 ID : **6306801511334**
Option 2 ID : **6306801511337**
Option 3 ID : **6306801511336**
Option 4 ID : **6306801511335**
Status : **Answered**
Chosen Option : **4**

Q.39

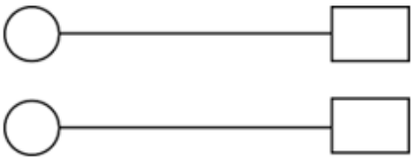

Select the option in which the given figure is embedded (rotation is NOT allowed).

Ans

✗ 1.

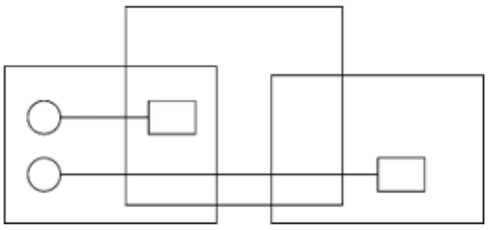

✗ 2.

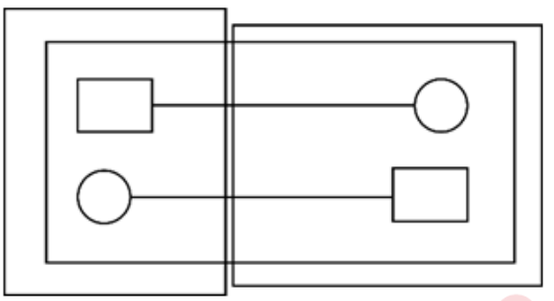

✗ 3.

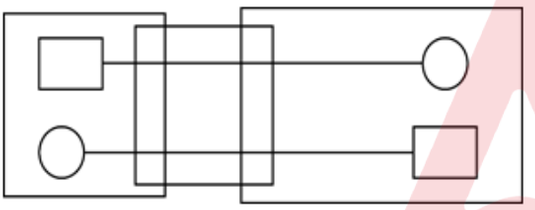

✓ 4.

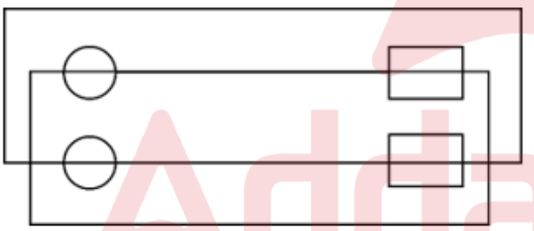

Question ID : **630680524583**
Option 1 ID : **6306802050434**
Option 2 ID : **6306802050431**
Option 3 ID : **6306802050433**
Option 4 ID : **6306802050432**
Status : **Answered**
Chosen Option : **4**

Adda247 GET IT ON Google Play

Q.40 What should come in place of the question mark (?) in the given series?
44, 48, 52, 56, 60, 64, ?

Ans
✔ 1. 68
✘ 2. 72
✘ 3. 70
✘ 4. 66

Question ID : **630680380563**
Option 1 ID : **6306801483240**
Option 2 ID : **6306801483241**
Option 3 ID : **6306801483242**
Option 4 ID : **6306801483239**
Status : **Answered**
Chosen Option : **1**

Q.41 A, B, C, D, P, Q, and R are sitting around a circular table, facing the centre (not necessarily in the same order). Only three people sit between D and R when counted from the right of R.B is an immediate neighbour of both R and Q.P sits second to the left of D.C is not an immediate neighbour of D.
Who is sitting third to the right of R?

Ans
✘ 1. C
✔ 2. A
✘ 3. P
✘ 4. Q

Question ID : **630680376654**
Option 1 ID : **6306801467682**
Option 2 ID : **6306801467679**
Option 3 ID : **6306801467681**
Option 4 ID : **6306801467680**
Status : **Answered**
Chosen Option : **2**

Q.42 123 is related to 223 following a certain logic. Following the same logic, 465 is related to 565. To which of the following is 786 related, following the same logic?

(NOTE: Operations should be performed on the whole numbers, without breaking down the numbers into its constituent digits. E.g. 13 – Operations on 13 such as adding/subtracting/multiplying etc. to 13 can be performed. Breaking down 13 into 1 and 3 and then performing mathematical operations on 1 and 3 is not allowed.)

Ans
✘ 1. 686
✘ 2. 786
✔ 3. 886
✘ 4. 986

Question ID : **630680397504**
Option 1 ID : **6306801549934**
Option 2 ID : **6306801549935**
Option 3 ID : **6306801549936**
Option 4 ID : **6306801549937**
Status : **Answered**
Chosen Option : **3**

Adda247 GET IT ON Google Play

Q.43 Pillar P is to the west of Pillar Q. Pillar R is to the east of Pillar Q. Pillar T is to the north of Pillar R. Pillar U is to the south of Pillar R. What is the position of Pillar Q with respect to Pillar U?

Ans

✗ 1. South-West

✗ 2. South

✗ 3. North

✓ 4. North-West

Question ID : **630680382479**
Option 1 ID : **6306801490834**
Option 2 ID : **6306801490833**
Option 3 ID : **6306801490831**
Option 4 ID : **6306801490832**
Status : **Answered**
Chosen Option : **4**

Adda247

Q.44

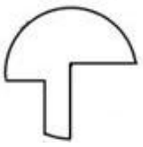

Select the option in which the given figure is embedded (rotation is NOT allowed).

Ans

✗ 1.

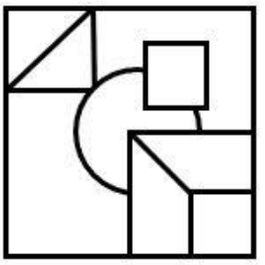

✗ 2.

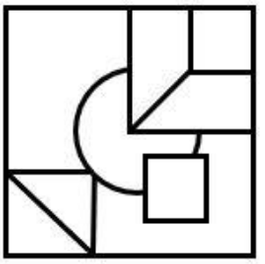

✓ 3.

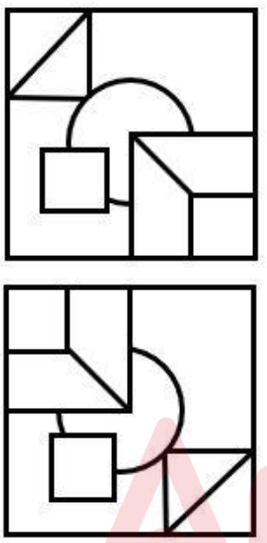

✗ 4.

Question ID : **630680524477**
Option 1 ID : **6306802050008**
Option 2 ID : **6306802050007**
Option 3 ID : **6306802050009**
Option 4 ID : **6306802050010**
Status : **Answered**
Chosen Option : **3**

Q.45

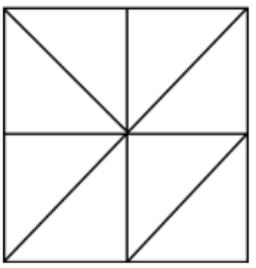

How many triangles are there in the given figure?

Ans
1. 11
2. 14
3. 12 ✔
4. 13

Question ID : **630680524412**
Option 1 ID : **6306802049747**
Option 2 ID : **6306802049750**
Option 3 ID : **6306802049748**
Option 4 ID : **6306802049749**
Status : **Answered**
Chosen Option : **3**

Q.46 152 is related to 19 following a certain logic. Following the same logic, 232 is related to 29. To which of the following is 392 related, following the same logic?
(NOTE: Operations should be performed on the whole numbers, without breaking down the numbers into its constituent digits. E.g. 13 – Operations on 13 such as adding/deleting/multiplying etc. to 13 can be performed. Breaking down 13 into 1 and 3 and then performing mathematical operations on 1 and 3 is not allowed.)

Ans
1. 49 ✔
2. 47
3. 46
4. 48

Question ID : **630680396907**
Option 1 ID : **6306801547699**
Option 2 ID : **6306801547697**
Option 3 ID : **6306801547696**
Option 4 ID : **6306801547698**
Status : **Answered**
Chosen Option : **1**

Q.47 What will come in place of the question mark (?) in the following equation if '+' and '−' are interchanged and '×' and '÷' are interchanged?
4 ÷ 5 + 21 × 3 − 2= ?

Ans
1. 15 ✔
2. 17
3. 14
4. 12

Question ID : **630680377835**
Option 1 ID : **6306801472401**
Option 2 ID : **6306801472402**
Option 3 ID : **6306801472400**
Option 4 ID : **6306801472399**
Status : **Answered**
Chosen Option : **1**

Adda247 GET IT ON Google Play

Q.48 **In a certain code language, 'BOIL' is coded as '6428' and 'LEAD' is coded as '9671'. What is the code for 'L' in that language?**

Ans
✗ 1. 8
✓ 2. 6
✗ 3. 9
✗ 4. 1

Question ID : **630680376704**
Option 1 ID : **6306801467880**
Option 2 ID : **6306801467879**
Option 3 ID : **6306801467881**
Option 4 ID : **6306801467882**
Status : **Answered**
Chosen Option : **3**

Q.49 **The position(s) of how many letters will remain unchanged if each of the letters in the word SMOTHER is arranged in the English alphabetical order?**

Ans
✗ 1. Three
✗ 2. Two
✓ 3. Zero
✗ 4. One

Question ID : **630680396638**
Option 1 ID : **6306801546648**
Option 2 ID : **6306801546649**
Option 3 ID : **6306801546650**
Option 4 ID : **6306801546651**
Status : **Answered**
Chosen Option : **3**

Q.50 **What should come in place of the question mark (?) in the following series?**

11, 17, 29, 47, 71, ?

Ans
✗ 1. 100
✗ 2. 99
✓ 3. 101
✗ 4. 102

Question ID : **630680386611**
Option 1 ID : **6306801507155**
Option 2 ID : **6306801507154**
Option 3 ID : **6306801507156**
Option 4 ID : **6306801507157**
Status : **Answered**
Chosen Option : **3**

Section : **General Awareness**

Adda247 GET IT ON Google Play

Q.1 Which of the following sentence/s is/are NOT correct?
i. The detailed estimates of revenue receipts are usually presented in the finance bill.
ii. Non-tax revenue of the central government mainly consists of taxes imposed on goods imported into and exported out of India.
iii. Revenue receipts are redeemable.

Ans
✗ 1. Only i
✗ 2. i and ii
✓ 3. ii and iii
✗ 4. i and iii

Question ID : **630680401267**
Option 1 ID : **6306801564873**
Option 2 ID : **6306801564874**
Option 3 ID : **6306801564875**
Option 4 ID : **6306801564876**
Status : **Answered**
Chosen Option : **2**

Q.2 Sahel is an area in Africa that has lost a huge area of productive land in the last century due to excessive human activities and climate change. This area is a blaring example of _____.

Ans
✗ 1. pollution
✗ 2. endangering species
✓ 3. desertification
✗ 4. failed Irrigation

Question ID : **630680539286**
Option 1 ID : **6306802108287**
Option 2 ID : **6306802108286**
Option 3 ID : **6306802108284**
Option 4 ID : **6306802108285**
Status : **Answered**
Chosen Option : **3**

Q.3 Sangeet Natak Akademi awardee, Prabhat Sarma from Assam was an eminent player of which of the following musical instruments?

Ans
✗ 1. Sarangi
✓ 2. Flute
✗ 3. Tabla
✗ 4. Sarod

Question ID : **630680415789**
Option 1 ID : **6306801621907**
Option 2 ID : **6306801621908**
Option 3 ID : **6306801621909**
Option 4 ID : **6306801621910**
Status : **Not Answered**
Chosen Option : **--**

Adda247 GET IT ON Google Play

Q.4 What is the frequency of an object if we know that it oscillates 100 times in 5 seconds?

Ans
✗ 1. 200 Hz
✗ 2. 100 Hz
✗ 3. 50 Hz
✓ 4. 20 Hz

Question ID : **630680539097**
Option 1 ID : **6306802107555**
Option 2 ID : **6306802107552**
Option 3 ID : **6306802107553**
Option 4 ID : **6306802107554**
Status : **Answered**
Chosen Option : **4**

Q.5 In the context of internet access, Wi-Fi stands for _____.

Ans
✗ 1. Wired Fidelity
✓ 2. Wireless Fidelity
✗ 3. Wideband Fibre
✗ 4. Web Interface

Question ID : **630680572059**
Option 1 ID : **6306802237100**
Option 2 ID : **6306802237101**
Option 3 ID : **6306802237102**
Option 4 ID : **6306802237103**
Status : **Answered**
Chosen Option : **2**

Q.6 As per newest notification of december 2023, the decennial Census of India to be delayed till at least _____ .

Ans
✗ 1. January 2024
✓ 2. October 2024
✗ 3. March 2024
✗ 4. July 2024

Question ID : **630680513813**
Option 1 ID : **6306802007878**
Option 2 ID : **6306802007880**
Option 3 ID : **6306802007877**
Option 4 ID : **6306802007879**
Status : **Answered**
Chosen Option : **2**

Q.7 Which of the following fundamental rights has been amended as a constitutional right in the form of Article 300A in the new Chapter IV Part XII of the Indian Constitution?

Ans
✗ 1. Cultural and Educational Rights
✗ 2. Right to Freedom of Religion
✗ 3. Right against Exploitation
✓ 4. Right to Property

Question ID : **630680493493**
Option 1 ID : **6306801927711**
Option 2 ID : **6306801927712**
Option 3 ID : **6306801927713**
Option 4 ID : **6306801927714**
Status : **Answered**
Chosen Option : **4**

Adda247 GET IT ON Google Play

Q.8 **Otto von Guericke was the most prominent person known for which invention in the 17th century?**

Ans
- ✗ 1. Diesel engine
- ✗ 2. Fluorescent electric lamp
- ✓ 3. Air pump
- ✗ 4. Barometer

Question ID : **630680402106**
Option 1 ID : **6306801568113**
Option 2 ID : **6306801568112**
Option 3 ID : **6306801568114**
Option 4 ID : **6306801568115**
Status : **Answered**
Chosen Option : **3**

Q.9 **Which of the following statements about the Rajasthan Minimum Guaranteed Income Bill 2023 is INCORRECT?**

Ans
- ✗ 1. The bill promises 125 days of work a year for all families in the state.
- ✗ 2. The bill guarantees a minimum pension of ₹1,000 per month to the elderly, specially abled, widows and single women.
- ✗ 3. The minimum pension under the bill will increase by 15% every year.
- ✓ 4. The bill offers free education to all residents of Rajasthan.

Question ID : **630680469603**
Option 1 ID : **6306801834175**
Option 2 ID : **6306801834176**
Option 3 ID : **6306801834177**
Option 4 ID : **6306801834178**
Status : **Answered**
Chosen Option : **3**

Q.10 **What is the name of the scheme announced by Arunachal Pradesh Chief Minister Pema Khandu in September 2023 for the welfare of the state's labour force?**

Ans
- ✗ 1. Mukhya Mantri Shramik Suraksha Yojana
- ✗ 2. Arunachal Shramik Vikas Yojana
- ✗ 3. Labor Welfare Samriddhi Yojana
- ✓ 4. Mukhya Mantri Shramik Kalyan Yojana

Question ID : **630680469539**
Option 1 ID : **6306801833923**
Option 2 ID : **6306801833924**
Option 3 ID : **6306801833925**
Option 4 ID : **6306801833926**
Status : **Not Answered**
Chosen Option : **--**

Adda247 GET IT ON Google Play

Q.11 What is a small, shallow freshwater body with calm water called?

Ans
✗ 1. Lagoon
✓ 2. Pond
✗ 3. Lake
✗ 4. River

Question ID : **630680546839**
Option 1 ID : **6306802137926**
Option 2 ID : **6306802137925**
Option 3 ID : **6306802137923**
Option 4 ID : **6306802137924**
Status : **Answered**
Chosen Option : **2**

Q.12 Who has been appointed as India's first Woman Aide-De-Camp by the governor of Mizoram?

Ans
✗ 1. Abhilipsa Mohanty
✗ 2. Poonam Veeram
✗ 3. Deepa Shah
✓ 4. Manisha Padhi

Question ID : **630680629440**
Option 1 ID : **6306802463830**
Option 2 ID : **6306802463831**
Option 3 ID : **6306802463832**
Option 4 ID : **6306802463833**
Status : **Not Answered**
Chosen Option : **--**

Q.13 What is the primary function of carbohydrates in the body?

Ans
✗ 1. To build muscle
✗ 2. To enhance vision
✗ 3. To regulate metabolism
✓ 4. To provide energy

Question ID : **630680701425**
Option 1 ID : **6306802747638**
Option 2 ID : **6306802747640**
Option 3 ID : **6306802747639**
Option 4 ID : **6306802747637**
Status : **Answered**
Chosen Option : **4**

Q.14 The enzyme that is essential for fat digestion is:

Ans
✓ 1. lipase
✗ 2. zymase
✗ 3. trypsin
✗ 4. invertase

Question ID : **630680544735**
Option 1 ID : **6306802129703**
Option 2 ID : **6306802129705**
Option 3 ID : **6306802129702**
Option 4 ID : **6306802129704**
Status : **Answered**
Chosen Option : **4**

Adda247 GET IT ON Google Play

Q.15 Mahatma Gandhi gave the slogan of 'Do or Die' during the _____.

Ans
1. Non-Cooperation Movement
2. Quit India Movement
3. Kheda Satyagraha
4. Champaran Satyagraha

Question ID : **630680572371**
Option 1 ID : **6306802238324**
Option 2 ID : **6306802238325**
Option 3 ID : **6306802238326**
Option 4 ID : **6306802238327**
Status : **Answered**
Chosen Option : **2**

Q.16 What is the process by which one organism captures and consumes another organism called?

Ans
1. Mutualism
2. Competition
3. Predation
4. Parasitism

Question ID : **630680412056**
Option 1 ID : **6306801607059**
Option 2 ID : **6306801607060**
Option 3 ID : **6306801607061**
Option 4 ID : **6306801607062**
Status : **Answered**
Chosen Option : **3**

Q.17 Which months are known for the season of retreating monsoon in India?

Ans
1. October and November
2. March and April
3. May and June
4. January and February

Question ID : **630680511027**
Option 1 ID : **6306801997240**
Option 2 ID : **6306801997241**
Option 3 ID : **6306801997238**
Option 4 ID : **6306801997239**
Status : **Answered**
Chosen Option : **3**

Q.18 Under the Regulating Act of 1773, the Supreme Court was established by British Emperor in which of the following cities in British India?

Ans
1. Bombay
2. Madras
3. Calcutta
4. Delhi

Question ID : **630680511585**
Option 1 ID : **6306801999464**
Option 2 ID : **6306801999465**
Option 3 ID : **6306801999463**
Option 4 ID : **6306801999462**
Status : **Answered**
Chosen Option : **3**

Adda247 GET IT ON Google Play

Q.19 Which system of India is based on the Westminster model?

Ans
✔ 1. Indian Parliamentary system
✘ 2. Welfare State system
✘ 3. Federal system
✘ 4. Strong Centre system

Question ID : **630680426502**
Option 1 ID : **6306801664094**
Option 2 ID : **6306801664095**
Option 3 ID : **6306801664096**
Option 4 ID : **6306801664097**
Status : **Not Answered**
Chosen Option : **--**

Q.20 By what name is Vitamin B1 known which is essential for glucose metabolism and healthy nerve, muscle and heart function?

Ans
✔ 1. Thiamin
✘ 2. Riboflavin
✘ 3. Niacin
✘ 4. Pantothenic acid

Question ID : **630680404157**
Option 1 ID : **6306801576114**
Option 2 ID : **6306801576115**
Option 3 ID : **6306801576116**
Option 4 ID : **6306801576117**
Status : **Answered**
Chosen Option : **1**

Q.21 When did the Indigo Revolt of Bengal take place?

Ans
✔ 1. 1859 C.E.
✘ 2. 1855 C.E.
✘ 3. 1852 C.E.
✘ 4. 1857 C.E.

Question ID : **630680511557**
Option 1 ID : **6306801999353**
Option 2 ID : **6306801999351**
Option 3 ID : **6306801999350**
Option 4 ID : **6306801999352**
Status : **Not Answered**
Chosen Option : **--**

Adda247 GET IT ON Google Play

Q.22 Which of the following steps can be taken to mitigate landslides?
A. Settlements to be avoided in identified landslide-prone areas
B. Cutting of unnecessary trees and vegetation
C. Building strong walls
D. Not constructing drainage systems to avoid constructions

Ans
✔ 1. A and C
✘ 2. A and B
✘ 3. Only B and D
✘ 4. B, C and D

Question ID : **630680546832**
Option 1 ID : **6306802137895**
Option 2 ID : **6306802137897**
Option 3 ID : **6306802137896**
Option 4 ID : **6306802137898**
Status : **Answered**
Chosen Option : **1**

Q.23 The 'Rajya Sangeeta Vidwan' award is conferred by which state?

Ans
✘ 1. Tamil Nadu
✘ 2. Kerala
✘ 3. Andhra Pradesh
✔ 4. Karnataka

Question ID : **630680451218**
Option 1 ID : **6306801761971**
Option 2 ID : **6306801761970**
Option 3 ID : **6306801761972**
Option 4 ID : **6306801761973**
Status : **Not Answered**
Chosen Option : **--**

Q.24 If an atom has atomic number = 6 and number of neutrons = 10, then what is the atomic mass of the atom?

Ans
✘ 1. 4
✔ 2. 16
✘ 3. 10
✘ 4. 6

Question ID : **630680401911**
Option 1 ID : **6306801567390**
Option 2 ID : **6306801567391**
Option 3 ID : **6306801567392**
Option 4 ID : **6306801567393**
Status : **Answered**
Chosen Option : **2**

Adda247 GET IT ON Google Play

Q.25 The basophilic nucleoprotein granules that are scattered within the cytoplasm of a nerve cell and helps in the protein synthesis are known as:

Ans
✔ 1. Nissl bodies
✘ 2. Subunit of Parson
✘ 3. Oxisome
✘ 4. Golgi bodies

Question ID : **630680399223**
Option 1 ID : **6306801556839**
Option 2 ID : **6306801556840**
Option 3 ID : **6306801556841**
Option 4 ID : **6306801556842**
Status : **Not Answered**
Chosen Option : **--**

Q.26 How many items did the Swaran Singh Committee recommend to be incorporated in the Constitution of India as duties of the Indian citizen?

Ans
✔ 1. 8
✘ 2. 12
✘ 3. 6
✘ 4. 10

Question ID : **630680804336**
Option 1 ID : **6306803151076**
Option 2 ID : **6306803151078**
Option 3 ID : **6306803151075**
Option 4 ID : **6306803151077**
Status : **Not Answered**
Chosen Option : **--**

Q.27 Which disease is characterised by the body's inability to regulate blood sugar levels?

Ans
✘ 1. Hypertension
✘ 2. Asthma
✘ 3. Arthritis
✔ 4. Diabetes

Question ID : **630680701422**
Option 1 ID : **6306802747627**
Option 2 ID : **6306802747626**
Option 3 ID : **6306802747625**
Option 4 ID : **6306802747628**
Status : **Answered**
Chosen Option : **4**

Q.28 Who was re-appointed as the Solicitor General of India for a term of three years starting from 1 July 2023?

Ans
✘ 1. Suryaprakash V Raju
✔ 2. Tushar Mehta
✘ 3. Chetan Sharma
✘ 4. Vikramjit Banerjee

Question ID : **630680412698**
Option 1 ID : **6306801609615**
Option 2 ID : **6306801609616**
Option 3 ID : **6306801609617**
Option 4 ID : **6306801609618**
Status : **Answered**
Chosen Option : **2**

Adda247 GET IT ON Google Play

Q.29 What is the name of project undertaken by the Indian Government to conserve tigers when their population dwindled to very low numbers?

Ans
✗ 1. Animal Protection
✓ 2. Project Tiger
✗ 3. Predator Project
✗ 4. Wildlife Conservation Project

Question ID : **630680539337**
Option 1 ID : **6306802108478**
Option 2 ID : **6306802108477**
Option 3 ID : **6306802108479**
Option 4 ID : **6306802108476**
Status : **Answered**
Chosen Option : **2**

Q.30 Which of the following pairs is NOT correctly matched?

Ans
✓ 1. FIFA World Cup Football 2022 – Japan
✗ 2. Olympics 2020 – Tokyo
✗ 3. FIH Men Hockey World Cup 2023 – India
✗ 4. Commonwealth Games 2022 – England

Question ID : **630680510860**
Option 1 ID : **6306801996572**
Option 2 ID : **6306801996571**
Option 3 ID : **6306801996573**
Option 4 ID : **6306801996570**
Status : **Answered**
Chosen Option : **3**

Q.31 PT Usha clocked a timing of 55.42 sec in 400-metre hurdles at which of the following Olympic Games?

Ans
✗ 1. 1980 Moscow
✓ 2. 1984 Los Angeles
✗ 3. 1948 London
✗ 4. 1956 Melbourne

Question ID : **630680436001**
Option 1 ID : **6306801701953**
Option 2 ID : **6306801701954**
Option 3 ID : **6306801701955**
Option 4 ID : **6306801701956**
Status : **Not Answered**
Chosen Option : **--**

Q.32 What is the freezing point of water on the Celsius scale?

Ans
✗ 1. 32°C
✗ 2. 100°C
✗ 3. 98°C
✓ 4. 0°C

Question ID : **630680407794**
Option 1 ID : **6306801590115**
Option 2 ID : **6306801590114**
Option 3 ID : **6306801590117**
Option 4 ID : **6306801590116**
Status : **Answered**
Chosen Option : **4**

Adda247 GET IT ON Google Play

Q.33 The supreme court has published new guidelines for which designation on 17 July 2023?

Ans
1. District Judge
2. Senior Advocate
3. Judicial Magistrate
4. Additional Senior Civil Judge

Question ID : **630680411234**
Option 1 ID : **6306801603688**
Option 2 ID : **6306801603689**
Option 3 ID : **6306801603690**
Option 4 ID : **6306801603691**
Status : **Answered**
Chosen Option : **3**

Q.34 **Which of the following options is used to check the spelling and grammar in a Microsoft Word document?**

Ans
1. Review tab
2. Home tab
3. Insert tab
4. Format tab

Question ID : **630680577721**
Option 1 ID : **6306802259728**
Option 2 ID : **6306802259729**
Option 3 ID : **6306802259730**
Option 4 ID : **6306802259731**
Status : **Answered**
Chosen Option : **1**

Q.35 According to Census of India 2011, what is the population growth rate in the Hindu community?

Ans
1. 8.3%
2. 24.9%
3. 16.8%
4. 30.2%

Question ID : **630680477719**
Option 1 ID : **6306801866024**
Option 2 ID : **6306801866025**
Option 3 ID : **6306801866026**
Option 4 ID : **6306801866027**
Status : **Answered**
Chosen Option : **1**

Adda247

Adda247 GET IT ON Google Play

Q.36 If the meat is cooked above 140°C, which of the following reactions occurs?

Ans
1. Emulsification ✗
2. Oxidation reaction ✗
3. Maillard reaction ✓
4. Caramelisation ✗

Question ID : **630680401856**
Option 1 ID : **6306801567196**
Option 2 ID : **6306801567197**
Option 3 ID : **6306801567194**
Option 4 ID : **6306801567195**
Status : **Answered**
Chosen Option : **3**

Q.37 Which of the following lakes is located in Buldhana district of Maharashtra?

Ans
1. Dal ✗
2. Bhimtal ✗
3. Lonar ✓
4. Pushkar ✗

Question ID : **630680510950**
Option 1 ID : **6306801996931**
Option 2 ID : **6306801996932**
Option 3 ID : **6306801996930**
Option 4 ID : **6306801996933**
Status : **Answered**
Chosen Option : **3**

Q.38 Who was the chairman of the task force on the production and promotion of biofertilizers constituted by NITI Aayog in 2021?

Ans
1. Prof. Ramesh Chand ✓
2. Prof. Suresh Pal ✗
3. Prof. Vijay P Sharma ✗
4. Prof. Gopal Naik ✗

Question ID : **630680488132**
Option 1 ID : **6306801906587**
Option 2 ID : **6306801906588**
Option 3 ID : **6306801906589**
Option 4 ID : **6306801906590**
Status : **Answered**
Chosen Option : **1**

Q.39 If a government wants to boost economic growth in a recession, which measure is it likely to take?

Ans
1. Increase public spending ✓
2. Reduce public spending ✗
3. Increase taxes significantly ✗
4. Implement strict trade barriers ✗

Question ID : **630680535873**
Option 1 ID : **6306802094838**
Option 2 ID : **6306802094837**
Option 3 ID : **6306802094836**
Option 4 ID : **6306802094839**
Status : **Answered**
Chosen Option : **1**

Adda247 GET IT ON Google Play

Q.40 In dravidian style of temples the main temple tower is known as _____ .

Ans
1. mandapa
2. gopuram
3. vimana
4. shikhara

Question ID : **630680511632**
Option 1 ID : **6306801999653**
Option 2 ID : **6306801999651**
Option 3 ID : **6306801999650**
Option 4 ID : **6306801999652**
Status : **Answered**
Chosen Option : **4**

Q.41 Match the following.

A	Propene	1	Unsaturated 3 carbon chains with double bond
B	Propyne	2	Unsaturated 3 carbon chains with triple bond
C	Propane	3	Saturated 3 carbon bonds

Ans
1. A-3, B-1, C-2
2. A-1, B-2, C-3
3. A-3, B-2, C-1
4. A-2, B-1, C-3

Question ID : **630680401768**
Option 1 ID : **6306801566838**
Option 2 ID : **6306801566839**
Option 3 ID : **6306801566840**
Option 4 ID : **6306801566841**
Status : **Answered**
Chosen Option : **4**

Q.42 The Indian Copper Complex (ICC) is located at Ghatsila in the state of _____.

Ans
1. Jharkhand
2. Rajasthan
3. Telangana
4. Maharashtra

Question ID : **630680510980**
Option 1 ID : **6306801997051**
Option 2 ID : **6306801997050**
Option 3 ID : **6306801997052**
Option 4 ID : **6306801997053**
Status : **Not Answered**
Chosen Option : **--**

Adda247 GET IT ON Google Play

Q.43 Mango shower is a term used for _____.

Ans
✔ 1. pre-monsoon showers
✘ 2. post-monsoon showers
✘ 3. winter showers
✘ 4. monsoon showers

Question ID : **630680564473**
Option 1 ID : **6306802206827**
Option 2 ID : **6306802206828**
Option 3 ID : **6306802206830**
Option 4 ID : **6306802206829**
Status : **Answered**
Chosen Option : **1**

Q.44 Boron is the only metalloid of which group of the periodic table?

Ans
✘ 1. Group 5
✘ 2. Group 16
✘ 3. Group 10
✔ 4. Group 13

Question ID : **630680403589**
Option 1 ID : **6306801573850**
Option 2 ID : **6306801573852**
Option 3 ID : **6306801573851**
Option 4 ID : **6306801573853**
Status : **Answered**
Chosen Option : **4**

Q.45 The world's largest population of which endangered species resides in Assam's Kaziranga National Park?

Ans
✘ 1. Shaggy horn wild ibex
✘ 2. Bluebull
✔ 3. One-horned rhinoceros
✘ 4. Red panda

Question ID : **630680404428**
Option 1 ID : **6306801577212**
Option 2 ID : **6306801577213**
Option 3 ID : **6306801577214**
Option 4 ID : **6306801577215**
Status : **Answered**
Chosen Option : **3**

Q.46 According to Census of India 2011, which state recorded the second highest literacy rate in India?

Ans
✘ 1. Nagaland
✘ 2. Goa
✘ 3. Tripura
✔ 4. Mizoram

Question ID : **630680477341**
Option 1 ID : **6306801864521**
Option 2 ID : **6306801864522**
Option 3 ID : **6306801864523**
Option 4 ID : **6306801864524**
Status : **Answered**
Chosen Option : **2**

Adda247 GET IT ON Google Play

Q.47 Which of the following sentences is/are true?
i. After independence, about two-thirds of India's population is now (2011 Census) literate.
ii. In India, between 2001 and 2011, male literacy rose faster than female literacy.
iii. Female literacy rose by about 10.4 per cent between 2001 and 2011 in India.

Ans
✗ 1. Only i and ii
✗ 2. Only ii and iii
✗ 3. Only ii
✓ 4. Only i and iii

Question ID : **630680488271**
Option 1 ID : **6306801907139**
Option 2 ID : **6306801907140**
Option 3 ID : **6306801907141**
Option 4 ID : **6306801907142**
Status : **Answered**
Chosen Option : **3**

Q.48 Which of the following are the functions of the National Commission for Scheduled Castes?
1) Providing Constitutional protection to Scheduled Castes
2) Investigating any case that violates the interests of Scheduled Castes
3) Submitting a report to the Prime Minister related to the protection of Scheduled Castes
4) Presenting to the President, annually and at such other times as the Commission may deem fit, reports upon the working of those safeguards

Ans
✗ 1. Only 1, 3 and 4
✗ 2. Only 1, 2 and 3
✓ 3. Only 1, 2 and 4
✗ 4. Only 2, 3 and 4

Question ID : **630680426482**
Option 1 ID : **6306801664014**
Option 2 ID : **6306801664015**
Option 3 ID : **6306801664016**
Option 4 ID : **6306801664017**
Status : **Answered**
Chosen Option : **3**

Q.49 The Gujarat Assembly, on 18 September 2023, approved a bill that reserves _____ of local body seats specifically for Other Backward Classes (OBCs).

Ans
✗ 1. 20%
✓ 2. 27%
✗ 3. 30%
✗ 4. 35%

Question ID : **630680469585**
Option 1 ID : **6306801834103**
Option 2 ID : **6306801834104**
Option 3 ID : **6306801834105**
Option 4 ID : **6306801834106**
Status : **Not Answered**
Chosen Option : **--**

Adda247 GET IT ON Google Play

Q.50 **Which of the following features was borrowed by the Constitution of India from Ireland?**

Ans
✗ 1. Separation of Powers
✓ 2. Directive Principles of State Policy
✗ 3. Fundamental Rights
✗ 4. Amendment Method

Question ID : **630680409038**
Option 1 ID : **6306801595077**
Option 2 ID : **6306801595078**
Option 3 ID : **6306801595079**
Option 4 ID : **6306801595080**
Status : **Answered**
Chosen Option : **2**

Section : **General Engineering Civil and Structural**

Q.1 **For a balanced beam section, the limit state is reached when:**

Ans
✗ 1. there is the simultaneous crushing of concrete and breaking of steel
✗ 2. there is the simultaneous yielding of both concrete and steel
✓ 3. there is the simultaneous crushing of concrete and yielding of steel
✗ 4. there is the simultaneous yielding of concrete and breaking of steel

Question ID : **630680509661**
Option 1 ID : **6306801991849**
Option 2 ID : **6306801991850**
Option 3 ID : **6306801991852**
Option 4 ID : **6306801991851**
Status : **Answered**
Chosen Option : **3**

Q.2 **Which of the following indicates a preliminary stage of dead knot, where the fibres of knot are not firmly held in the surrounding wood?**

Ans
✗ 1. Tight knot
✓ 2. Loose knot
✗ 3. Dead knot
✗ 4. Round knot

Question ID : **630680509694**
Option 1 ID : **6306801991984**
Option 2 ID : **6306801991982**
Option 3 ID : **6306801991981**
Option 4 ID : **6306801991983**
Status : **Not Answered**
Chosen Option : **--**

Adda247 GET IT ON Google Play

Q.3 **Which of the following is not a primary objective of design of trailway track geometric?**

Ans
✔ 1. Carrying only light axle load
✘ 2. Safety
✘ 3. Smooth running
✘ 4. Achieving maximum speed

Question ID : **630680198291**
Option 1 ID : **630680769337**
Option 2 ID : **630680769338**
Option 3 ID : **630680769336**
Option 4 ID : **630680769335**
Status : **Answered**
Chosen Option : **1**

Q.4 **A catchment area of 10 km^2 has recorded a rainfall of 25 mm/h. Assuming a runoff co-efficient of 0.3, the peak discharge from the catchment using the rational method is _____.**

Ans
✘ 1. 18.36 cumec
✘ 2. 26.56 cumec
✘ 3. 24.6 cumec
✔ 4. 20.83 cumec

Question ID : **630680504304**
Option 1 ID : **6306801970779**
Option 2 ID : **6306801970780**
Option 3 ID : **6306801970778**
Option 4 ID : **6306801970777**
Status : **Not Answered**
Chosen Option : **--**

Q.5 **If 90% of soil particles got retained over 2 mm sieve and 50% of soil particles got retained over 4.75 mm sieve, then the effective diameter of the soil will be:**

Ans
✔ 1. 2 mm
✘ 2. 4.75 mm
✘ 3. 1.25 mm
✘ 4. 6.75 mm

Question ID : **630680504535**
Option 1 ID : **6306801971701**
Option 2 ID : **6306801971702**
Option 3 ID : **6306801971704**
Option 4 ID : **6306801971703**
Status : **Answered**
Chosen Option : **4**

Adda247 GET IT ON Google Play

Q.6 **_____ are popularly known as white ants, though they are in no way related to ants.**

Ans
✗ 1. Flies
✗ 2. Viruses
✓ 3. Termites
✗ 4. Bacteria

Question ID : **630680198727**
Option 1 ID : **630680770870**
Option 2 ID : **630680770869**
Option 3 ID : **630680770867**
Option 4 ID : **630680770868**
Status : **Answered**
Chosen Option : **3**

Q.7 **Which of the following is the hazardous waste produced by petroleum refining industries?**

Ans
✗ 1. Lead ash
✗ 2. Cyanide-containing sludge
✗ 3. Tarry residues
✓ 4. Spent clay-containing oil

Question ID : **630680509485**
Option 1 ID : **6306801991211**
Option 2 ID : **6306801991212**
Option 3 ID : **6306801991210**
Option 4 ID : **6306801991209**
Status : **Answered**
Chosen Option : **1**

Q.8 **In the direct shear test conducted on soils, a proving ring is used to _____.**

Ans
✓ 1. measure the magnitude of shear load
✗ 2. measure vertical strain
✗ 3. measure horizontal strain
✗ 4. measure horizontal stress

Question ID : **630680181902**
Option 1 ID : **630680704845**
Option 2 ID : **630680704843**
Option 3 ID : **630680704842**
Option 4 ID : **630680704844**
Status : **Answered**
Chosen Option : **1**

Adda247 GET IT ON Google Play

Q.9 Which of the following properties should the subgrade soil have in order to be used as highway material?

Ans
✔ 1. Stability, incompressibility, good drainage
✘ 2. Large changes in volume under adverse conditions of weather, stability
✘ 3. Large changes in volume under adverse conditions of weather, compressibility, good drainage
✘ 4. Ease of compaction, compressibility, stability

Question ID : **630680509459**
Option 1 ID : **6306801991108**
Option 2 ID : **6306801991106**
Option 3 ID : **6306801991105**
Option 4 ID : **6306801991107**
Status : **Answered**
Chosen Option : **4**

Q.10 If the velocity of the fluid does NOT change with respect to time, the flow is said to be a/an:

Ans
✘ 1. unsteady flow
✔ 2. steady flow
✘ 3. uniform flow
✘ 4. non-uniform flow

Question ID : **630680506963**
Option 1 ID : **6306801981358**
Option 2 ID : **6306801981357**
Option 3 ID : **6306801981359**
Option 4 ID : **6306801981360**
Status : **Answered**
Chosen Option : **3**

Q.11 Which of the following is/are the objectives of road sign?
i. Promote road safety
ii. Promote efficient movement of vehicles
iii. Increase design speed
iv. Calculate traffic volume
v. Provide warning for safe movement

Ans
✘ 1. Only i
✘ 2. i, ii, iii and v
✘ 3. Both iii and v
✔ 4. Only i, ii and v

Question ID : **630680509078**
Option 1 ID : **6306801989607**
Option 2 ID : **6306801989610**
Option 3 ID : **6306801989608**
Option 4 ID : **6306801989609**
Status : **Answered**
Chosen Option : **4**

Adda247 GET IT ON Google Play

Q.12 **A soil has a liquid limit of 40% and its plasticity index is 10%. The percentage passing through a 4.75 mm sieve is 60% and the percentage passing through a 75 micron sieve is 45%. The soil can be classified as:**

Ans
- ✗ 1. GM
- ✓ 2. SM
- ✗ 3. GC
- ✗ 4. SM-SC

Question ID : **630680504507**
Option 1 ID : **6306801971589**
Option 2 ID : **6306801971591**
Option 3 ID : **6306801971590**
Option 4 ID : **6306801971592**
Status : **Answered**
Chosen Option : **4**

Q.13 **What will be the discharge of a single-acting pump if it has one cylinder of area 0.5 m^2 and stroke of length 20 cm and if the pump has 180 rpm of speed?**

Ans
- ✗ 1. 0.2 m^3/s
- ✓ 2. 0.3 m^3/s
- ✗ 3. 0.1m^3/s
- ✗ 4. 0.25m^3/s

Question ID : **630680506945**
Option 1 ID : **6306801981285**
Option 2 ID : **6306801981286**
Option 3 ID : **6306801981288**
Option 4 ID : **6306801981287**
Status : **Answered**
Chosen Option : **2**

Q.14 **The biological treatment techniques used can be classified into attached growth processes and suspended growth processes. Which of the following treatments is classified under attached growth processes?**

Ans
- ✗ 1. Aerated lagoon
- ✗ 2. Sludge digestion system
- ✗ 3. Activated sludge process
- ✓ 4. Rotating biological conductor

Question ID : **630680191266**
Option 1 ID : **630680741705**
Option 2 ID : **630680741706**
Option 3 ID : **630680741708**
Option 4 ID : **630680741707**
Status : **Answered**
Chosen Option : **1**

Adda247 GET IT ON Google Play

Q.15 In the laboratory determination of California Bearing Ratio (CBR) test on soils as per IS : 2720(Part 16) – 1987, the CBR values are usually reported for penetration values of :

Ans
1. 5.0 mm, 7.5 mm
2. 3.5 mm, 5.0 mm
3. 1.5 mm, 2.5 mm
4. 2.5 mm, 5.0 mm ✔

Question ID : **630680504579**
Option 1 ID : **6306801971880**
Option 2 ID : **6306801971879**
Option 3 ID : **6306801971877**
Option 4 ID : **6306801971878**
Status : **Answered**
Chosen Option : **4**

Q.16 Plinth area is calculated for the covered area by taking _____.

Ans
1. external dimensions of the building at the floor level ✔
2. internal dimensions of the building at floor level
3. both the external and internal dimension of the building at the floor level
4. centre to centre length at floor level

Question ID : **630680504122**
Option 1 ID : **6306801970050**
Option 2 ID : **6306801970051**
Option 3 ID : **6306801970052**
Option 4 ID : **6306801970049**
Status : **Answered**
Chosen Option : **3**

Q.17 The soil has a liquid limit of 50 %. Following the A-line, in the plasticity chart as per IS : 1498 – 1970, the corresponding plastic limit is :

Ans
1. 28.1% ✔
2. 25%
3. 21.9%
4. Insufficient data

Question ID : **630680504536**
Option 1 ID : **6306801971705**
Option 2 ID : **6306801971707**
Option 3 ID : **6306801971706**
Option 4 ID : **6306801971708**
Status : **Answered**
Chosen Option : **4**

Adda247 GET IT ON Google Play

Q.18 Which of the following statements about the secondary treatment of sewage is INCORRECT?

Ans
✗ 1. Oxidation of organic matter occurs in trickling filters under aerobic conditions.
✗ 2. Activated sludge is biologically active.
✓ 3. Primary treatment of sewage is not essential for efficient working of contact beds.
✗ 4. Secondary treatment methods are broadly divided into filtration and activated sludge process.

Question ID : **630680509501**
Option 1 ID : **6306801991275**
Option 2 ID : **6306801991276**
Option 3 ID : **6306801991274**
Option 4 ID : **6306801991273**
Status : **Answered**
Chosen Option : **3**

Q.19 Which of the following options serves all the three objectives mentioned below?
I: To promote human health
II: To provide a cleaner environment
III: To break the cycle of diseases

Ans
✗ 1. Scavenging system
✗ 2. Distribution system
✗ 3. Drainage system
✓ 4. Sanitary system

Question ID : **630680509469**
Option 1 ID : **6306801991148**
Option 2 ID : **6306801991146**
Option 3 ID : **6306801991147**
Option 4 ID : **6306801991145**
Status : **Answered**
Chosen Option : **4**

Q.20 The result of the soundness test of 53-grade Portland cement conducted by using Le Chatelier's apparatus shall NOT exceed _____ mm.

Ans
✓ 1. 10
✗ 2. 12
✗ 3. 15
✗ 4. 5

Question ID : **630680503288**
Option 1 ID : **6306801966737**
Option 2 ID : **6306801966738**
Option 3 ID : **6306801966740**
Option 4 ID : **6306801966739**
Status : **Answered**
Chosen Option : **1**

Q.21

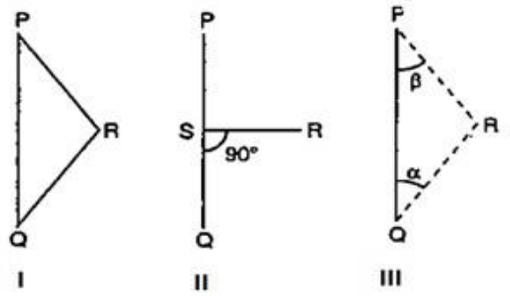

Let P and Q be the reference points on the ground. You have to establish a point R. Which of the following methods conforms to the fundamental principles of surveying?

Ans
1. Only I
2. Only III
3. I, II and III
4. Only I and II

Question ID : **630680192171**
Option 1 ID : **630680745285**
Option 2 ID : **630680745287**
Option 3 ID : **630680745288**
Option 4 ID : **630680745286**
Status : **Answered**
Chosen Option : **1**

Q.22 In which type of dressing of stone are about 1 cm vertical or horizontal grooves sunk with a chisel having its shape as a hollow semi-circle?

Ans
1. Punched dressing
2. Close picked and fine tooling
3. Boasted or droved finish
4. Reticulated finish

Question ID : **630680509690**
Option 1 ID : **6306801991968**
Option 2 ID : **6306801991967**
Option 3 ID : **6306801991966**
Option 4 ID : **6306801991965**
Status : **Answered**
Chosen Option : **1**

Q.23 The canal fall with a combination of a convex curve and a concave curve, which is provided for carrying the canal water from a higher level to a lower level, is known as _____.

Ans
1. ogee fall
2. sarda fall
3. stepped fall
4. rapid fall

Question ID : **630680504327**
Option 1 ID : **6306801970870**
Option 2 ID : **6306801970872**
Option 3 ID : **6306801970871**
Option 4 ID : **6306801970869**
Status : **Answered**
Chosen Option : **1**

Adda247 GET IT ON Google Play

Q.24 The curve that is generally used to avoid the obstructions like hard rocks, deep cuttings, soft gradients is called _____.

Ans
✗ 1. simple curve
✗ 2. transitional curve
✓ 3. compound curve
✗ 4. parabolic curve

Question ID : **630680509451**
Option 1 ID : **6306801991075**
Option 2 ID : **6306801991076**
Option 3 ID : **6306801991074**
Option 4 ID : **6306801991073**
Status : **Answered**
Chosen Option : **4**

Q.25 The distance travelled by a vehicle after the application of brakes to a dead stop position is known as:

Ans
✗ 1. distance to react
✗ 2. deacceleration distance
✓ 3. braking distance
✗ 4. stopping distance

Question ID : **630680377342**
Option 1 ID : **6306801470433**
Option 2 ID : **6306801470434**
Option 3 ID : **6306801470431**
Option 4 ID : **6306801470432**
Status : **Answered**
Chosen Option : **3**

Q.26

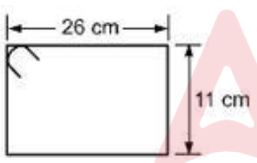

Following IS : 2502-1963, determine the approximate total length of bar of 6 mm diameter, measured along centre line, for the stirrup shown in Figure. (Note : Take the given stirrup dimensions in Figure as internal).

Ans
✗ 1. 0.448 m
✓ 2. 0.884 m
✗ 3. 0.848 m
✗ 4. 0.440 m

Question ID : **630680339574**
Option 1 ID : **6306801320817**
Option 2 ID : **6306801320819**
Option 3 ID : **6306801320818**
Option 4 ID : **6306801320820**
Status : **Answered**
Chosen Option : **1**

Adda247 GET IT ON Google Play

Q.27 **As per Euler's theory, buckling of the long column occurs when _____.**
(Given, P = Applied axial load and P_{cr} = Crippling load by Euler's theory)

Ans
✗ 1. $P = P_{cr}$
✓ 2. $P > P_{cr}$
✗ 3. $P < P_{cr}$
✗ 4. P is of any value

Question ID : **630680338704**
Option 1 ID : **6306801317470**
Option 2 ID : **6306801317471**
Option 3 ID : **6306801317469**
Option 4 ID : **6306801317472**
Status : **Answered**
Chosen Option : **2**

Q.28 **Why are air vessels fitted in reciprocating pumps?**

Ans
✗ 1. For increasing the velocity of discharge
✗ 2. For faster discharge
✓ 3. To reduce the head loss due to friction in suction and delivery pipe
✗ 4. For increasing the speed of rotation of the crank

Question ID : **630680328621**
Option 1 ID : **6306801278455**
Option 2 ID : **6306801278454**
Option 3 ID : **6306801278453**
Option 4 ID : **6306801278456**
Status : **Answered**
Chosen Option : **1**

Q.29 **Which of the following conditions followed in making concrete reduces the workability of concrete?**

Ans
✗ 1. Higher water-cement ratio in concrete
✗ 2. Use of superplasticisers
✗ 3. Use of round aggregates
✓ 4. Higher aggregate-cement ratio in concrete

Question ID : **630680340615**
Option 1 ID : **6306801324901**
Option 2 ID : **6306801324903**
Option 3 ID : **6306801324902**
Option 4 ID : **6306801324904**
Status : **Answered**
Chosen Option : **4**

Q.30 **The loss of life is maximum if the flood water suddenly enters the inhabited areas at night. The loss of life during the floods is considered as _____ loss.**

Ans
✓ 1. intangible
✗ 2. measurable
✗ 3. tangible
✗ 4. huge and tangible

Question ID : **630680504317**
Option 1 ID : **6306801970830**
Option 2 ID : **6306801970831**
Option 3 ID : **6306801970829**
Option 4 ID : **6306801970832**
Status : **Answered**
Chosen Option : **1**

Adda247 GET IT ON Google Play

Q.31 Which of the following statements is correct about measurement of the vertical angle while using a total station?

Ans
1. An electronic digital theodolite is not able to measure the vertical angle.
2. It is measured relative to the horizontal direction.
3. It is usually measured as a zenith angle.
4. It is measured from the instrument north in the horizontal plane.

Question ID : **630680382412**
Option 1 ID : **6306801490565**
Option 2 ID : **6306801490563**
Option 3 ID : **6306801490564**
Option 4 ID : **6306801490566**
Status : **Answered**
Chosen Option : **3**

Q.32 Which of the following methods used for finding the slope and deflection of beams is also called the 'method of singularity function'?

Ans
1. Moment area method
2. Conjugate beam method
3. Macaulay's method
4. Mohr's Theorem method

Question ID : **630680404132**
Option 1 ID : **6306801576014**
Option 2 ID : **6306801576015**
Option 3 ID : **6306801576016**
Option 4 ID : **6306801576017**
Status : **Answered**
Chosen Option : **1**

Q.33 In an irrigated field, the crop requires 60 cm of water in 15 days, while the effective rainfall during that period is recorded as 15 cm. Find the duty at the head of field.Assume no losses

Ans
1. 288 ha/cumec
2. 268 ha/cumec
3. 278 ha/cumec
4. 298 ha/cumec

Question ID : **630680504343**
Option 1 ID : **6306801970935**
Option 2 ID : **6306801970936**
Option 3 ID : **6306801970933**
Option 4 ID : **6306801970934**
Status : **Answered**
Chosen Option : **1**

Adda247 GET IT ON Google Play

Q.34 As per IS 1077:1992, the size of standard modular burn clay building bricks is___

Ans
✔ 1. 19 cm × 9 cm × 9 cm
✘ 2. 25 cm × 19 cm × 9 cm
✘ 3. 22 cm × 15 cm × 10 cm
✘ 4. 19 cm × 18 cm × 18 cm

Question ID : **630680198760**
Option 1 ID : **630680771000**
Option 2 ID : **630680771001**
Option 3 ID : **630680770999**
Option 4 ID : **630680771002**
Status : **Answered**
Chosen Option : **1**

Q.35 The right limb of height h_2 in the simple u tube manometer containing mercury is open to atmosphere, while the left limb of height h1 is connected to pipe in which a liquid of specific gravity 1 is flowing with uniform speed with $h_1 < h_2$. This condition gives _____ kind of pressure.

Ans
✘ 1. negative gauge pressure
✔ 2. positive gauge pressure
✘ 3. atmospheric pressure
✘ 4. absolute pressure

Question ID : **630680412948**
Option 1 ID : **6306801610615**
Option 2 ID : **6306801610616**
Option 3 ID : **6306801610618**
Option 4 ID : **6306801610617**
Status : **Answered**
Chosen Option : **3**

Q.36 As per IS 456:2000, the minimum cross sectional area of longitudinal reinforcement(irrespective of load requirement) in a RCC column of size 150x300 mm shall NOT be less than_____. Consider the limit state method of design.

Ans
✘ 1. 240 mm^2
✔ 2. 360 mm^2
✘ 3. 440 mm^2
✘ 4. 780 mm^2

Question ID : **630680326652**
Option 1 ID : **6306801270685**
Option 2 ID : **6306801270686**
Option 3 ID : **6306801270687**
Option 4 ID : **6306801270688**
Status : **Not Answered**
Chosen Option : **--**

Adda247 GET IT ON Google Play

Q.37 Which of the following factors is not accounted in the cost estimation of a reinforced concrete (RC) water tank?

Ans
✔ 1. Density of water
✘ 2. Length of water tank
✘ 3. height of water tank
✘ 4. Thickness of RC slab and wall

Question ID : **630680504078**
Option 1 ID : **6306801969873**
Option 2 ID : **6306801969874**
Option 3 ID : **6306801969875**
Option 4 ID : **6306801969876**
Status : **Answered**
Chosen Option : **1**

Q.38 The markings on the kerbs are painted with which colour to increase user visibility?

Ans
✘ 1. Alternate white and yellow
✘ 2. Yellow Only
✘ 3. Black Only
✔ 4. Alternate black and white

Question ID : **630680509068**
Option 1 ID : **6306801989568**
Option 2 ID : **6306801989570**
Option 3 ID : **6306801989567**
Option 4 ID : **6306801989569**
Status : **Answered**
Chosen Option : **1**

Q.39 In the case of preliminary estimate prepared per unit basis, the service units to be considered for a school and hospital are respectively _____.

Ans
✘ 1. bench and ward
✔ 2. classroom and bed
✘ 3. bench and bed
✘ 4. classroom and ward

Question ID : **630680504120**
Option 1 ID : **6306801970044**
Option 2 ID : **6306801970041**
Option 3 ID : **6306801970043**
Option 4 ID : **6306801970042**
Status : **Answered**
Chosen Option : **3**

Adda247 GET IT ON Google Play

Q.40 Identify the INCORRECT statement regarding ready-mix concrete (RMC). Consider that ordinary Portland cement is used for making RMC.

Ans
✗ 1. Ready-mix concrete in wet condition is transported by using a transit mixer from the batching plant to the construction site.
✗ 2. Ready-mix concrete increases the speed of construction.
✓ 3. Ready-mix concrete packed in bags should be added with a hydration activator while mixing with water.
✗ 4. The mix design of RMC is tailor made to suit the placing methods of the contractor.

Question ID : **630680340573**
Option 1 ID : **6306801324735**
Option 2 ID : **6306801324733**
Option 3 ID : **6306801324736**
Option 4 ID : **6306801324734**
Status : **Answered**
Chosen Option : **4**

Q.41 The number of days between sowing and harvesting of a crop is called the crop period. Base period is the number of days between the first watering at the time of sowing and the last water before harvesting of a crop. If the base period and the crop period are compared, _____.

Ans
✗ 1. the base period is much higher than the crop period
✗ 2. the base period is slightly more than the crop period
✓ 3. the base period is slightly less than the crop period
✗ 4. thebase period is equal to the crop period

Question ID : **630680504287**
Option 1 ID : **6306801970711**
Option 2 ID : **6306801970709**
Option 3 ID : **6306801970710**
Option 4 ID : **6306801970712**
Status : **Answered**
Chosen Option : **3**

Q.42 Which of the following methods make use of infra-red lamp In the determination of water content of soils ?

Ans
✗ 1. Calcium carbide method
✗ 2. Pycnometer method
✗ 3. Alcohol method
✓ 4. Torsional balance method

Question ID : **630680504520**
Option 1 ID : **6306801971642**
Option 2 ID : **6306801971644**
Option 3 ID : **6306801971641**
Option 4 ID : **6306801971643**
Status : **Answered**
Chosen Option : **1**

Adda247 GET IT ON Google Play

Q.43 A reinforced concrete slab must be designed as _____in order to develop complete the yield line pattern

Ans
1. over reinforced
2. shear reinforced
3. under reinforced
4. balanced reinforced

Question ID : **630680398043**
Option 1 ID : **6306801552189**
Option 2 ID : **6306801552186**
Option 3 ID : **6306801552188**
Option 4 ID : **6306801552187**
Status : **Answered**
Chosen Option : **3**

Q.44 Laminated wood offers several advantages over solid wood. Which of the following is NOT an advantage of laminated wood?

Ans
1. Structures can be designed with laminated wood based on the required strength and low-grade wood can be positioned accordingly.
2. It can be used to fabricate large members that are impossible to be made from solid wood.
3. Individual boards, which are used in laminated wood due to their relative thinness, can be properly dried without checking (cracking) and defects, such as knots, can be removed.
4. Since laminated wood is glued, wood of only large dimensions can be used, which increases the amount of waste.

Question ID : **630680509684**
Option 1 ID : **6306801991943**
Option 2 ID : **6306801991941**
Option 3 ID : **6306801991942**
Option 4 ID : **6306801991944**
Status : **Answered**
Chosen Option : **3**

Q.45 Which of the following is/are the main advantage of using a dumpy level in surveying?
i) Simple to use
ii) Provides accurate level of reading
iii) Can be used at night, without light

Ans
1. Only i
2. Only ii
3. Both i and ii
4. Only iii

Question ID : **630680382449**
Option 1 ID : **6306801490711**
Option 2 ID : **6306801490712**
Option 3 ID : **6306801490714**
Option 4 ID : **6306801490713**
Status : **Answered**
Chosen Option : **1**

Adda247 GET IT ON Google Play

Q.46 _____shall be used to strength the beam against the maximum nominal shear stress in a RC beam.

Ans
✔ 1. shear reinforcement
✘ 2. tension reinforcement
✘ 3. side reinforcement
✘ 4. compression reinforcement

Question ID : **630680398052**
Option 1 ID : **6306801552224**
Option 2 ID : **6306801552223**
Option 3 ID : **6306801552225**
Option 4 ID : **6306801552222**
Status : **Answered**
Chosen Option : **1**

Q.47

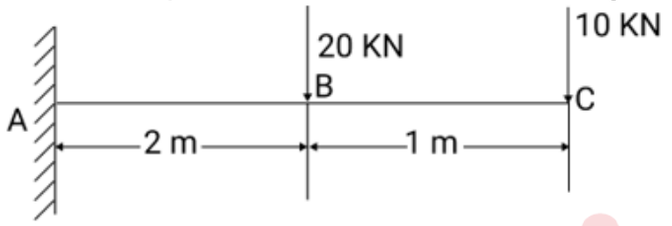

A cantilever beam subjected to two different point loads is shown in the figure. Calculate the slope at fixed end A. Take 'EI' as constant throughout its length.

Ans
✔ 1. Zero
✘ 2. $\frac{13.33}{EI}$
✘ 3. $\frac{85}{EI}$
✘ 4. $\frac{105}{EI}$

Question ID : **630680404130**
Option 1 ID : **6306801576009**
Option 2 ID : **6306801576006**
Option 3 ID : **6306801576007**
Option 4 ID : **6306801576008**
Status : **Answered**
Chosen Option : **2**

Q.48 As per IS: 1562-1962, the 'Diagonal Scale – A' has a graduated length of _____.

Ans
✘ 1. 0.15 cm
✔ 2. 150 cm
✘ 3. 15 cm
✘ 4. 1.5 cm

Question ID : **630680506235**
Option 1 ID : **6306801978460**
Option 2 ID : **6306801978457**
Option 3 ID : **6306801978458**
Option 4 ID : **6306801978459**
Status : **Not Answered**
Chosen Option : **--**

Adda247 GET IT ON Google Play

Q.49 **In case of absorption test on burnt clay building bricks as per IS 3495 (part 2);1992, bricks shall be soaked in cold water for a duration of_____ .**

Ans
✗ 1. 16 hours
✓ 2. 24 hours
✗ 3. 12 hours
✗ 4. 9 hours

Question ID : **630680198663**
Option 1 ID : **630680770614**
Option 2 ID : **630680770611**
Option 3 ID : **630680770612**
Option 4 ID : **630680770613**
Status : **Answered**
Chosen Option : **2**

Q.50 **What is the maximum limit of grade compensation for the gradient on the horizontal curve along highways, if 'R' is the radius of the circular curve in metres?**

Ans
✗ 1. $\frac{50}{R}$
✓ 2. $\frac{75}{R}$
✗ 3. $\frac{150}{R}$
✗ 4. $\frac{300}{R}$

Question ID : **630680191617**
Option 1 ID : **630680743091**
Option 2 ID : **630680743089**
Option 3 ID : **630680743090**
Option 4 ID : **630680743092**
Status : **Answered**
Chosen Option : **4**

Q.51 **The effective length ratio 'K' for a column in frame with no sideway is limited between:**

Ans
✗ 1. 0 and 1.0
✗ 2. 0 and 0.5
✓ 3. 0.5 and 1.0
✗ 4. 0.25 and 0.5

Question ID : **630680509668**
Option 1 ID : **6306801991880**
Option 2 ID : **6306801991877**
Option 3 ID : **6306801991879**
Option 4 ID : **6306801991878**
Status : **Not Answered**
Chosen Option : **--**

Adda247 GET IT ON Google Play

Q.52 What is the best side slope (n) for the most economic trapezoidal channel having depth d and base width b?

Ans
1. $\sqrt{3}$
2. $\frac{1}{\sqrt{2}}$
3. $\frac{1}{\sqrt{3}}$
4. $\sqrt{2}$

Question ID : **630680385057**
Option 1 ID : **6306801501114**
Option 2 ID : **6306801501116**
Option 3 ID : **6306801501115**
Option 4 ID : **6306801501117**
Status : **Answered**
Chosen Option : **3**

Q.53 A school building of 15 classrooms is to be constructed and the cost of construction of the school in terms of per classroom is ₹1,50,000. Calculate the approximate cost of the proposed school building.

Ans
1. ₹30,00,000
2. ₹22,50,000
3. ₹20,00,000
4. ₹42,50,000

Question ID : **630680504119**
Option 1 ID : **6306801970038**
Option 2 ID : **6306801970037**
Option 3 ID : **6306801970039**
Option 4 ID : **6306801970040**
Status : **Answered**
Chosen Option : **2**

Q.54 Identify the correct characterstic feature of scale choosen to draw profile of ground using profile leveling data

Ans
1. Vertical distances are exaggerated as compared to horizontal distances.
2. Both horizontal and vertical distances are always plotted to 1 : 1 scale.
3. Horizontal distances are exaggerated as compared to vertical distances.
4. Both horizontal and vertical distances are plotted to the same scale.

Question ID : **630680506227**
Option 1 ID : **6306801978427**
Option 2 ID : **6306801978428**
Option 3 ID : **6306801978426**
Option 4 ID : **6306801978425**
Status : **Answered**
Chosen Option : **2**

Adda247 GET IT ON Google Play

Q.55 A Moody diagram represents _____ as a function of Reynolds number, in a pipe flow.

Ans
✗ 1. Length of pipe
✓ 2. friction factor
✗ 3. Kinetic head
✗ 4. Flow velocity

Question ID : **630680506987**
Option 1 ID : **6306801981455**
Option 2 ID : **6306801981454**
Option 3 ID : **6306801981456**
Option 4 ID : **6306801981453**
Status : **Answered**
Chosen Option : **3**

Q.56 Based on Allen-Hazens experiments, the co-efficient of permeabilty k (cm/s) is related to the effective size of soil D_{10} (cm) as _____. (where C is a constant with a value between 100 and 150).

Ans
✗ 1. $k = C/D_{10}^2$
✗ 2. $k = D_{10}/C^2$
✓ 3. $k = CD_{10}^2$
✗ 4. $k = C^2D_{10}$

Question ID : **630680504562**
Option 1 ID : **6306801971810**
Option 2 ID : **6306801971812**
Option 3 ID : **6306801971809**
Option 4 ID : **6306801971811**
Status : **Answered**
Chosen Option : **3**

Q.57 Select the option that is appropriate regarding the following two statements pertaining to lining of canals, labelled as Assertion and Reason.
Assertion: The expenditure on lining depends on the availability of construction materials and transportation charges.
Reason: To reduce the expenditure on lining, materials which are available in the vicinity of the project should be utilised.

Ans
✓ 1. Both Assertion and Reason are true and Reason is the correct explanation of Assertion.
✗ 2. Both Assertion and Reason are false.
✗ 3. Both Assertion and Reason are true, but Reason is not the correct explanation of Assertion.
✗ 4. Assertion is true, but Reason is false.

Question ID : **630680504333**
Option 1 ID : **6306801970893**
Option 2 ID : **6306801970896**
Option 3 ID : **6306801970894**
Option 4 ID : **6306801970895**
Status : **Answered**
Chosen Option : **3**

Adda247 GET IT ON Google Play

Q.58 Which of the following estimates mostly resembles a detailed estimate ?

Ans
✗ 1. Annual maintenance estimate
✗ 2. Rough estimate
✓ 3. Item rate estimate
✗ 4. Quantity estimate

Question ID : **630680504088**
Option 1 ID : **6306801969913**
Option 2 ID : **6306801969916**
Option 3 ID : **6306801969915**
Option 4 ID : **6306801969914**
Status : **Answered**
Chosen Option : **4**

Q.59 The specific gravity of most of the stones lies between _____.

Ans
✓ 1. 2 and 3
✗ 2. 3.5 and 4
✗ 3. 3 and 3.5
✗ 4. 1 and 2

Question ID : **630680509697**
Option 1 ID : **6306801991994**
Option 2 ID : **6306801991996**
Option 3 ID : **6306801991995**
Option 4 ID : **6306801991993**
Status : **Answered**
Chosen Option : **1**

Q.60 When pipes of different diameters are connected in series from end to end to form a pipe line, the total head loss developed is equal to____

Ans
✗ 1. Zero
✗ 2. sum of major head losses in each pipe
✗ 3. Sum of local head losses only
✓ 4. Sum of local head losses and major head losses in each pipe

Question ID : **630680506978**
Option 1 ID : **6306801981420**
Option 2 ID : **6306801981418**
Option 3 ID : **6306801981417**
Option 4 ID : **6306801981419**
Status : **Answered**
Chosen Option : **4**

Q.61 Which of the following statements regarding the vertical circle of a theodolite is correct?

Ans
✗ 1. Both the graduation circle and the Vernier scale move with the telescope.
✗ 2. Both the graduation circle and the Vernier scale are fixed, while the telescope moves.
✗ 3. The graduation circle is fixed, but the Vernier scale moves with the telescope.
✓ 4. The Vernier scale is fixed, but the graduation circle moves with the telescope.

Question ID : **630680506218**
Option 1 ID : **6306801978391**
Option 2 ID : **6306801978392**
Option 3 ID : **6306801978390**
Option 4 ID : **6306801978389**
Status : **Answered**
Chosen Option : **4**

Adda247 GET IT ON Google Play

Q.62 For a project, which of the following estimate is accorded sanction in a Technical sanction ?

Ans
1. Preliminary estimate
2. Abstract estimate
3. Detailed estimate
4. Approximate estimate

Question ID : **630680504136**
Option 1 ID : **6306801970107**
Option 2 ID : **6306801970108**
Option 3 ID : **6306801970105**
Option 4 ID : **6306801970106**
Status : **Answered**
Chosen Option : **3**

Q.63 Which of the following is a type of detailed estimate?

Ans
1. Service unit method
2. Cubical content method
3. Plinth area rate method
4. Revised estimate

Question ID : **630680211778**
Option 1 ID : **630680821259**
Option 2 ID : **630680821260**
Option 3 ID : **630680821261**
Option 4 ID : **630680821262**
Status : **Answered**
Chosen Option : **1**

Adda247

Adda247 GET IT ON Google Play

Q.64 **Which of the following stress distribution diagrams represents the condition where the intensity of direct stress is less than the intensity of bending stress?**
Where σ_{min} is minimum resultant stress and σ_{max} is maximum resultant stress.

Ans

✗ 1.
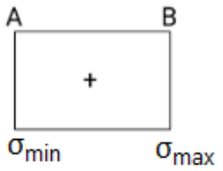

✓ 2.
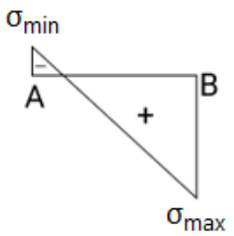

✗ 3.
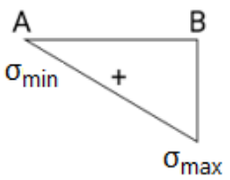

✗ 4.
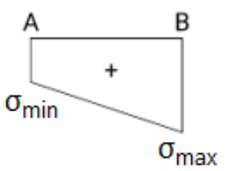

Question ID : **630680404087**
Option 1 ID : **6306801575834**
Option 2 ID : **6306801575837**
Option 3 ID : **6306801575836**
Option 4 ID : **6306801575835**
Status : **Answered**
Chosen Option : **3**

Q.65 **Among the following factors that can cause an error during distance measurement in chaining, the compensating error is caused by _____.**

Ans

✓ 1. careless holding and marking

✗ 2. sag in chain

✗ 3. bad ranging

✗ 4. variation in temperature

Question ID : **630680506214**
Option 1 ID : **6306801978376**
Option 2 ID : **6306801978374**
Option 3 ID : **6306801978373**
Option 4 ID : **6306801978375**
Status : **Answered**
Chosen Option : **4**

Adda247 GET IT ON Google Play

Q.66 Which of the following statements about soil pollution is INCORRECT?

Ans
✗ 1. Storing surplus rainwater by constructing bunds, ponds, etc. belongs to the category of area treatment method.
✗ 2. In temperate regions, DDT has a half-life of 10–15 years.
✗ 3. Irrigation water can cause salinisation of soil.
✓ 4. The area treatment method to prevent soil erosion involves treating the natural water courses.

Question ID : **630680509507**
Option 1 ID : **6306801991300**
Option 2 ID : **6306801991298**
Option 3 ID : **6306801991297**
Option 4 ID : **6306801991299**
Status : **Answered**
Chosen Option : **3**

Q.67 Which property of concrete makes it advantageous for construction of bridges?

Ans
✓ 1. High compressive strength
✗ 2. Low durability
✗ 3. Low thermal conductivity
✗ 4. Low tensile strength

Question ID : **630680357647**
Option 1 ID : **6306801392579**
Option 2 ID : **6306801392578**
Option 3 ID : **6306801392580**
Option 4 ID : **6306801392577**
Status : **Answered**
Chosen Option : **1**

Q.68 If the value of Poisson's ratio for a material is given as 0.35, then the elastic constants are related to each other as:

Ans
✗ 1. E = 1.3G
✗ 2. K = 0.9E
✓ 3. E = 2.7G
✗ 4. G = 2.7E

Question ID : **630680509119**
Option 1 ID : **6306801989771**
Option 2 ID : **6306801989773**
Option 3 ID : **6306801989774**
Option 4 ID : **6306801989772**
Status : **Not Answered**
Chosen Option : **--**

Adda247 GET IT ON Google Play

Q.69 Which of the following type of coarse aggregate is preferred in road construction, so that greatest density of road layer is achieved?

Ans
✗ 1. Any type of aggregates
✗ 2. Single-size aggregates
✗ 3. porous aggregates
✓ 4. All-in aggregates

Question ID : **630680357659**
Option 1 ID : **6306801392628**
Option 2 ID : **6306801392626**
Option 3 ID : **6306801392627**
Option 4 ID : **6306801392625**
Status : **Answered**
Chosen Option : **2**

Q.70 A direct runoff hydrograph of triangular shape, caused by a storm, has a time base of 100 hours and the peak flow of 50 cumec occurring at 30 hours from the start. If the catchment area is 150 km^2, the rainfall excess of the storm was _____.

Ans
✗ 1. 5.6 cm
✗ 2. 6.8 cm
✗ 3. 7.2 cm
✓ 4. 6 cm

Question ID : **630680504306**
Option 1 ID : **6306801970786**
Option 2 ID : **6306801970788**
Option 3 ID : **6306801970785**
Option 4 ID : **6306801970787**
Status : **Not Answered**
Chosen Option : **--**

Q.71 Find the correct statement regarding the assumption of limit state design under compression member as per IS 456:2000.

Ans
✗ 1. The minimum compressive strain in concrete in axial compression is 0.002.
✗ 2. The minimum compressive strain in concrete in axial compression is 0.0002.
✓ 3. The maximum compressive strain in concrete in axial compression is 0.002.
✗ 4. The maximum compressive strain in concrete in axial compression is 0.02.

Question ID : **630680509667**
Option 1 ID : **6306801991873**
Option 2 ID : **6306801991874**
Option 3 ID : **6306801991876**
Option 4 ID : **6306801991875**
Status : **Answered**
Chosen Option : **1**

Adda247 GET IT ON Google Play

Q.72 Bernoulli's equation is applicable for:

Ans
✔ 1. incompressible fluids
✘ 2. viscous fluids
✘ 3. compressible fluids
✘ 4. rotational fluids

Question ID : **630680506972**
Option 1 ID : **6306801981396**
Option 2 ID : **6306801981394**
Option 3 ID : **6306801981393**
Option 4 ID : **6306801981395**
Status : **Answered**
Chosen Option : **1**

Q.73 Identify the canal regulation structure, used for closing the supply to the downstream of the parent canal during repairs.

Ans
✔ 1. cross regulator
✘ 2. distributary regulator
✘ 3. head regulator
✘ 4. stream regulator

Question ID : **630680504292**
Option 1 ID : **6306801970730**
Option 2 ID : **6306801970732**
Option 3 ID : **6306801970729**
Option 4 ID : **6306801970731**
Status : **Answered**
Chosen Option : **1**

Q.74 Streams passing through peaty land possess _____ colour.

Ans
✘ 1. black
✘ 2. blue
✔ 3. brown
✘ 4. yellow

Question ID : **630680509500**
Option 1 ID : **6306801991270**
Option 2 ID : **6306801991272**
Option 3 ID : **6306801991271**
Option 4 ID : **6306801991269**
Status : **Answered**
Chosen Option : **3**

Q.75 Which of the following can be used as an alternative for the blast furnace in the steel manufacturing industry for energy saving?

Ans
✔ 1. Pulverised coal injection
✘ 2. Programmed coke heating
✘ 3. Heat recovery from hot sinter
✘ 4. Dry quenching

Question ID : **630680509513**
Option 1 ID : **6306801991321**
Option 2 ID : **6306801991322**
Option 3 ID : **6306801991324**
Option 4 ID : **6306801991323**
Status : **Answered**
Chosen Option : **4**

Adda247 GET IT ON Google Play

Q.76 Which of the following statements represent(s) advantages of the separate system of sewerage?
Statement I: The load on treatment units becomes less.
Statement II: Sewers are large in diameter.
Statement III: Maintenance costs are reasonable.

Ans
✗ 1. Only II
✗ 2. Only III
✓ 3. Only I
✗ 4. Only II and III

Question ID : **630680509473**
Option 1 ID : **6306801991164**
Option 2 ID : **6306801991163**
Option 3 ID : **6306801991161**
Option 4 ID : **6306801991162**
Status : **Answered**
Chosen Option : **3**

Q.77 The following are different factors that affect the diurnal variation in magnetic declination. The condition which may result in the maximum variation is _____.

Ans
✗ 1. at the Equator during summer
✓ 2. at the Magnetic Poles during summer
✗ 3. at the Equator during winter
✗ 4. at the Magnetic Poles during winter

Question ID : **630680506232**
Option 1 ID : **6306801978445**
Option 2 ID : **6306801978446**
Option 3 ID : **6306801978447**
Option 4 ID : **6306801978448**
Status : **Answered**
Chosen Option : **2**

Q.78 Which of the following statements about the Noise Pollution (Regulation and Control) Rules, 2000, under the Environment Protection Act, 1986, is INCORRECT?

Ans
✗ 1. The day time and night time limits of noise in commercial areas are 75 dB and 70 dB, respectively.
✗ 2. Day time shall mean the period from 6.00 a.m. to 10.00 p.m.
✓ 3. There are three categories of zones.
✗ 4. Silence zone is an area comprising not less than 100 m around hospitals, etc.

Question ID : **630680509508**
Option 1 ID : **6306801991302**
Option 2 ID : **6306801991304**
Option 3 ID : **6306801991301**
Option 4 ID : **6306801991303**
Status : **Answered**
Chosen Option : **4**

Adda247 GET IT ON Google Play

Q.79 Calculate the design stress for a steel grade Fe-415 after applying necessary factor of safety, in case of design of RCC members in accordance with limit state design.

Ans
✗ 1. 415 N/mm^2
✗ 2. 435 N/mm^2
✗ 3. 217.5 N/mm^2
✓ 4. 361.05 N/mm^2

Question ID : **630680377292**
Option 1 ID : **6306801470231**
Option 2 ID : **6306801470234**
Option 3 ID : **6306801470233**
Option 4 ID : **6306801470232**
Status : **Answered**
Chosen Option : **1**

Q.80 Which of the following term is used to express the process of water coming out from the concrete and accumulate at the surface of concrete during compaction?

Ans
✓ 1. Bleeding
✗ 2. Permeability
✗ 3. Seepage
✗ 4. Efflorescence

Question ID : **630680191311**
Option 1 ID : **630680741885**
Option 2 ID : **630680741886**
Option 3 ID : **630680741888**
Option 4 ID : **630680741887**
Status : **Answered**
Chosen Option : **1**

Q.81 Identify different stages in the treatment of sewage.

Ans
✗ 1. Primary treatment and disinfection
✗ 2. Primary treatment and secondary treatment
✗ 3. Disinfection and secondary treatment
✓ 4. Primary treatment, secondary treatment and disinfection

Question ID : **630680509503**
Option 1 ID : **6306801991284**
Option 2 ID : **6306801991282**
Option 3 ID : **6306801991283**
Option 4 ID : **6306801991281**
Status : **Answered**
Chosen Option : **4**

Adda247 GET IT ON Google Play

Q.82 As per IS 456 : 2000, the design strength of a short axially loaded compression member is expressed as _____. Where, f_y=characteristic strength of the compression reinforcement, A_{sc}=area of longitudinal reinforcement for columns, f_{ck}=characteristic compressive strensth of the concrete, A_c=Area of concrete.

Ans
1. $[0.87\ f_{ck}A_c + f_{sc}As_c]$
2. $[0.45\ f_{sc}As_c + f_{ck}A_c]$
3. $[0.87\ f_{sc}As_c + f_{ck}A_c]$
4. $[0.4f_{ck}A_c+0.67f_yA_{sc}]$

Question ID : **630680398037**
Option 1 ID : **6306801552165**
Option 2 ID : **6306801552162**
Option 3 ID : **6306801552163**
Option 4 ID : **6306801552164**
Status : **Answered**
Chosen Option : **3**

Q.83 Which of the following methods of transportation of concrete is useful for transporting the concrete to a relatively greater distance from batching plant?

Ans
1. Pump and pipe line
2. Crane and bucket method
3. Transit mixer
4. Wheel barrow

Question ID : **630680388965**
Option 1 ID : **6306801516324**
Option 2 ID : **6306801516325**
Option 3 ID : **6306801516322**
Option 4 ID : **6306801516323**
Status : **Answered**
Chosen Option : **3**

Q.84 The tangent drawn to the instantaneous velocity in a flow field is called:

Ans
1. timeline
2. streamline
3. pathline
4. streakline

Question ID : **630680506961**
Option 1 ID : **6306801981352**
Option 2 ID : **6306801981351**
Option 3 ID : **6306801981349**
Option 4 ID : **6306801981350**
Status : **Answered**
Chosen Option : **2**

Adda247 GET IT ON Google Play

Q.85 As per IS 2770(part I), the load at failure in a pull out test was found to be 180 kN. Calculate the bond strength if the bar diameter is 20 mm and its embedded length into concrete is 300 mm.

Ans
1. $\frac{50}{\pi}$ N/mm^2
2. $\frac{10}{\pi}$ N/mm^2
3. $\frac{30}{\pi}$ N/mm^2
4. $\frac{15}{\pi}$ N/mm^2

Question ID : **630680326657**
Option 1 ID : **6306801270708**
Option 2 ID : **6306801270706**
Option 3 ID : **6306801270705**
Option 4 ID : **6306801270707**
Status : **Answered**
Chosen Option : **3**

Q.86 Which of the piles is used for compacting loose granular soil?

Ans
1. Friction piles
2. Compaction piles
3. End bearing piles
4. Tension piles

Question ID : **630680504102**
Option 1 ID : **6306801969972**
Option 2 ID : **6306801969970**
Option 3 ID : **6306801969969**
Option 4 ID : **6306801969971**
Status : **Answered**
Chosen Option : **1**

Q.87 Which of the following property of water makes the raindrops to form roughly spherical structure?

Ans
1. air resistance
2. atmospheric pressure
3. surface tension
4. Acceleration due to gravity

Question ID : **630680506951**
Option 1 ID : **6306801981310**
Option 2 ID : **6306801981311**
Option 3 ID : **6306801981312**
Option 4 ID : **6306801981309**
Status : **Answered**
Chosen Option : **3**

Adda247 GET IT ON Google Play

Q.88 Which of the following pairs of parameters of drinking water and their desirable limits is correctly matched (as per IS 10500: 1991)?

Ans
✗ 1. Iron – 0.5 mg/l
✓ 2. Chlorides – 250 mg/l
✗ 3. Fluorides – 0.5 mg/l
✗ 4. pH – 7

Question ID : **630680509467**
Option 1 ID : **6306801991138**
Option 2 ID : **6306801991140**
Option 3 ID : **6306801991139**
Option 4 ID : **6306801991137**
Status : **Answered**
Chosen Option : **4**

Q.89 The suitability for a particular type of foundation does NOT depend upon the _____ .

Ans
✗ 1. magnitude of loads
✗ 2. type of soil
✓ 3. Optimum moisture content (OMC) of soil
✗ 4. depth of ground water table

Question ID : **630680181875**
Option 1 ID : **630680704735**
Option 2 ID : **630680704736**
Option 3 ID : **630680704737**
Option 4 ID : **630680704734**
Status : **Answered**
Chosen Option : **4**

Q.90 Which of the following is not a functional charecteristics of kerbs used in road construction?

Ans
✗ 1. Protects the pavement edge
✗ 2. Presents a more finished appearance
✓ 3. provides cross slope to the pavement so that immediate drainage of water takes place
✗ 4. acts as a boundary between the pavement and the footpath.

Question ID : **630680198264**
Option 1 ID : **630680769227**
Option 2 ID : **630680769230**
Option 3 ID : **630680769229**
Option 4 ID : **630680769228**
Status : **Answered**
Chosen Option : **3**

Adda247 GET IT ON Google Play

Q.91 **A rectangular RCC beam section having a width of 200 mm and depth of 300 mm is subjected to a factored shear force of 60 kN. Determine the nominal shear stress acting in the section if the effective cover is 50 mm and grade of concrete is M 20 and the grade of steel is Fe 415.**

Ans
✔ 1. 1.2 N/mm^2
✘ 2. 1.4 N/mm^2
✘ 3. 1 N/mm^2
✘ 4. 0.86 N/mm^2

Question ID : **630680509647**
Option 1 ID : **6306801991794**
Option 2 ID : **6306801991796**
Option 3 ID : **6306801991793**
Option 4 ID : **6306801991795**
Status : **Not Answered**
Chosen Option : **--**

Q.92 **Assuming the stress block diagram of the rectangular concrete beam section as per IS 456-2000, the depth of the centre of compressive force measured from the neutral axis is given by: (Assuming X_u as the depth of neutral axis from top compression fiber)**

Ans
✔ 1. 0.58 X_u
✘ 2. 0.36 X_u
✘ 3. 0.67 X_u
✘ 4. 0.42 X_u

Question ID : **630680509662**
Option 1 ID : **6306801991855**
Option 2 ID : **6306801991854**
Option 3 ID : **6306801991856**
Option 4 ID : **6306801991853**
Status : **Answered**
Chosen Option : **2**

Q.93 **Which of the given procedures should be followed before applying paint onto different components of a building?**
i) Chalking
ii) Flaking
iii) Removing blisters
iv) Surface wetting

Ans
✘ 1. Only (i)
✘ 2. (ii) and (iii)
✘ 3. (i), (ii) and (iii)
✔ 4. All of (i), (ii), (iii) and (iv)

Question ID : **630680509703**
Option 1 ID : **6306801992017**
Option 2 ID : **6306801992018**
Option 3 ID : **6306801992019**
Option 4 ID : **6306801992020**
Status : **Answered**
Chosen Option : **3**

Adda247 GET IT ON Google Play

Q.94 Modern electronic distance measurement (EDM) measures distance by _____

Ans
1. measurement of wave travel time
2. measurement of phase difference between transmitted and reflected signals
3. measurement of velocity of infra-red signals
4. measurement by invar tape

Question ID : **630680506246**
Option 1 ID : **6306801978502**
Option 2 ID : **6306801978501**
Option 3 ID : **6306801978504**
Option 4 ID : **6306801978503**
Status : **Answered**
Chosen Option : **2**

Q.95 For a given open channel, if the Chezy's coefficient (C) is decreased, then how will it affect the discharge (Q) of the flow?

Ans
1. Q will decrease
2. Q will become zero
3. Q will remain constant
4. Q will increase

Question ID : **630680385050**
Option 1 ID : **6306801501086**
Option 2 ID : **6306801501089**
Option 3 ID : **6306801501088**
Option 4 ID : **6306801501087**
Status : **Answered**
Chosen Option : **1**

Q.96 Timber which are slow and difficult to season free from defects, are classified as based upon their behaviour to cracking and splitting during normal air-seasoning practice.

Ans
1. Low refractory
2. High refractory
3. Moderate refractory
4. Null refractory

Question ID : **630680509688**
Option 1 ID : **6306801991959**
Option 2 ID : **6306801991957**
Option 3 ID : **6306801991958**
Option 4 ID : **6306801991960**
Status : **Answered**
Chosen Option : **2**

Adda247 GET IT ON Google Play

Q.97 Linear strains along X, Y and Z directions in an object with homogenous material are given as 0.05, 0.10 and 0.10, respectively. The size of the object before deformation was 20 cm × 10 cm × 10 cm. Determine the volumetric strain and change in volume of the material after deformation.

Ans
✗ 1. Volumetric strain = 0.25, change in volume = 500 mm^3
✗ 2. Volumetric strain = 0.3, change in volume = 60×10^4 mm^3
✓ 3. Volumetric strain = 0.25, change in volume = 5×10^5 mm^3
✗ 4. Volumetric strain = 0.7, change in volume = 1400 cm^3

Question ID : **630680509114**
Option 1 ID : **6306801989752**
Option 2 ID : **6306801989753**
Option 3 ID : **6306801989754**
Option 4 ID : **6306801989751**
Status : **Not Answered**
Chosen Option : **--**

Q.98 Match the following markings drawn on the carriage way with their significances.

S. No.	Type of Line	S. No.	Significance
A	Double longitudinal solid lines	1	Guiding and regulating line
B	Broken longitudinal lines	2	Edge line
C	Solid longitudinal lines	3	Indicate centre line or lane-marking for multi-lane roads
		4	Indicate maximum restriction and are only to be crossed in case of emergency

Ans
✗ 1. A-1, B-3, C-4
✓ 2. A-4, B-3, C-1
✗ 3. A-3, B- 4, C-1
✗ 4. A-2, B-2, C-4

Question ID : **630680509071**
Option 1 ID : **6306801989581**
Option 2 ID : **6306801989579**
Option 3 ID : **6306801989580**
Option 4 ID : **6306801989582**
Status : **Answered**
Chosen Option : **2**

Q.99 Which of the following type of cement is preferred for concrete making which is used in construction of sewage treatement plants located where, soil is infested with sulphates?

Ans
✗ 1. Rapid-hardening cement
✓ 2. Sulphate-resisting cement
✗ 3. Extra rapid-hardening cement
✗ 4. Portland slag cement

Question ID : **630680503291**
Option 1 ID : **6306801966750**
Option 2 ID : **6306801966751**
Option 3 ID : **6306801966749**
Option 4 ID : **6306801966752**
Status : **Answered**
Chosen Option : **2**

Adda247 GET IT ON Google Play

Q.100 Select the option that is appropriate regarding the following two statements labelled Assertion and Reason.
Assertion: Proper deep ploughing, which is done by tractors, requires overall less quality of water and hence, the duty is high.
Reason: Ploughing should be done properly and deeply so that the moisture-retaining capacity of the soil is increased.

Ans

✗ 1. Assertion is true, but Reason is false.

✗ 2. Both Assertion and Reason are true, but Reason is not the correct explanation of Assertion.

✗ 3. Both Assertion and Reason are false.

✓ 4. Both Assertion and Reason are true and Reason is the correct explanation of Assertion.

Question ID : **630680504342**
Option 1 ID : **6306801970931**
Option 2 ID : **6306801970930**
Option 3 ID : **6306801970932**
Option 4 ID : **6306801970929**
Status : **Answered**
Chosen Option : **4**

Adda247