Adda247 GET IT ON Google Play

Junior Engineer Civil Mechanical and Electrical Examination 2024 Paper I

Roll Number	
Candidate Name	
Venue Name	
Exam Date	06/06/2024
Exam Time	9:00 AM - 11:00 AM
Subject	Junior Engineer 2024 Civil Paper I

Section : **General Intelligence and Reasoning**

Q.1 In a certain code language, 'FISH' is coded as '3517' and 'SALT' is coded as '4258'. What is the code for 'S' in the given code language?

Ans
✔ 1. 5
✘ 2. 1
✘ 3. 4
✘ 4. 8

Question ID : **630680388411**
Option 1 ID : **6306801514162**
Option 2 ID : **6306801514163**
Option 3 ID : **6306801514164**
Option 4 ID : **6306801514165**
Status : **Answered**
Chosen Option : **1**

Q.2 What will come in place of the question mark (?) in the following equation if '÷' and '×' are interchanged?
132 × 12 ÷ 9 + 27 – 51 = ?

Ans
✘ 1. 70
✘ 2. 65
✘ 3. 78
✔ 4. 75

Question ID : **630680376478**
Option 1 ID : **6306801466982**
Option 2 ID : **6306801466980**
Option 3 ID : **6306801466981**
Option 4 ID : **6306801466979**
Status : **Answered**
Chosen Option : **4**

Q.3 LHKG is related to JFIE in a certain way based on the English alphabetical order. In the same way, RNQM is related to PLOK. To which of the following is UQTP related, following the same logic?

Ans
✘ 1. OSRN
✘ 2. SONR
✔ 3. SORN
✘ 4. OSNR

Question ID : **630680376567**
Option 1 ID : **6306801467336**
Option 2 ID : **6306801467337**
Option 3 ID : **6306801467338**
Option 4 ID : **6306801467335**
Status : **Answered**
Chosen Option : **3**

Test Prime

ALL EXAMS, ONE SUBSCRIPTION

70,000+ Mock Tests

Personalised Report Card

Unlimited Re-Attempt

600+ Exam Covered

Previous Year Papers

500% Refund

IBPS

NABARD

INDIAN RAILWAYS

ATTEMPT FREE MOCK NOW

Adda247 GET IT ON Google Play

Q.4 **BHJL and CJMP are related to each other in a certain way based on the English alphabetical order. In the same way, CIKM and DKNQ are related to each other. Which of the following is related to DJLN, following the same logic?**

Ans
✔ 1. ELOR
✘ 2. EOLR
✘ 3. OELR
✘ 4. OERL

Question ID : **630680379162**
Option 1 ID : **6306801477695**
Option 2 ID : **6306801477696**
Option 3 ID : **6306801477697**
Option 4 ID : **6306801477698**
Status : **Answered**
Chosen Option : **1**

Q.5 **OJNL is related to NIMK in a certain way based on the English alphabetical order. In the same way, LGKI is related to KFJH. To which of the following is IDHF related, following the same logic?**

Ans
✔ 1. HCGE
✘ 2. HCEG
✘ 3. HEGC
✘ 4. HECG

Question ID : **630680466954**
Option 1 ID : **6306801823786**
Option 2 ID : **6306801823787**
Option 3 ID : **6306801823788**
Option 4 ID : **6306801823789**
Status : **Answered**
Chosen Option : **1**

Q.6

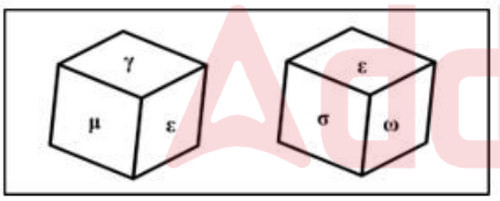

A dice has its faces marked by symbols σ, Δ, μ, ε, ω and γ. Two positions of the same dice are shown below. Which face is opposite to face Δ?

Ans
✘ 1. γ
✘ 2. σ
✔ 3. ε
✘ 4. μ

Question ID : **630680524640**
Option 1 ID : **6306802050661**
Option 2 ID : **6306802050660**
Option 3 ID : **6306802050659**
Option 4 ID : **6306802050662**
Status : **Answered**
Chosen Option : **3**

Adda247 GET IT ON Google Play

Q.7 BKOT is related to DMQV in a certain way based on the English alphabetical order. In the same way, JHAP is related to LJCR. To which of the following is NEIM related, following the same logic?

Ans
1. POLS
2. ADNG
3. PGKO
4. HJTF

Question ID : **630680377694**
Option 1 ID : **6306801471837**
Option 2 ID : **6306801471838**
Option 3 ID : **6306801471835**
Option 4 ID : **6306801471836**
Status : **Answered**
Chosen Option : **3**

Q.8 8 is related to 88 following a certain logic. Following the same logic, 12 is related to 132. To which of
the following is 51 related, following the same logic?

(NOTE: Operations should be performed on the whole numbers, without breaking down the numbers
into its constituent digits. E.g. 13 – Operations on 13 such as adding /subtracting /multiplying etc. to 13 can
be performed. Breaking down 13 into 1 and 3 and then performing mathematical operations on 1 and 3
is not allowed.)

Ans
1. 561
2. 562
3. 563
4. 564

Question ID : **630680397506**
Option 1 ID : **6306801549942**
Option 2 ID : **6306801549943**
Option 3 ID : **6306801549944**
Option 4 ID : **6306801549945**
Status : **Answered**
Chosen Option : **1**

Q.9 What will come in the place of the question mark (?) in the following equation, if '÷' and '−' are interchanged and '×' and '+' are interchanged?
15 × 11 ÷ 49 − 7 + 3 = ?

Ans
1. 15
2. −5
3. 5
4. −15

Question ID : **630680377617**
Option 1 ID : **6306801471530**
Option 2 ID : **6306801471528**
Option 3 ID : **6306801471529**
Option 4 ID : **6306801471527**
Status : **Answered**
Chosen Option : **3**

Adda247 GET IT ON Google Play

Q.10 What should come in place of the question mark (?) in the given series?
8, 24, 49, 85, 134, ?

Ans
✗ 1. 191
✗ 2. 180
✓ 3. 198
✗ 4. 181

Question ID : **630680382728**
Option 1 ID : **6306801491827**
Option 2 ID : **6306801491830**
Option 3 ID : **6306801491828**
Option 4 ID : **6306801491829**
Status : **Answered**
Chosen Option : **3**

Q.11 In a certain code language, 'GATE' is coded as '3579' and 'THIN' is coded as '4236'. What is the code for 'T' in that language?

Ans
✗ 1. 7
✓ 2. 3
✗ 3. 2
✗ 4. 4

Question ID : **630680376701**
Option 1 ID : **6306801467867**
Option 2 ID : **6306801467870**
Option 3 ID : **6306801467869**
Option 4 ID : **6306801467868**
Status : **Answered**
Chosen Option : **2**

Q.12 Select the option that indicates the arrangement of the following words in meaningful and logical order.

1. Adult
2. Infant
3. Adolescent
4. Old age
5. Toddler

Ans
✓ 1. 2, 5, 3, 1, 4
✗ 2. 2, 1, 5, 4, 3
✗ 3. 5, 1, 3, 2, 4
✗ 4. 4, 1, 3, 2, 5

Question ID : **630680404450**
Option 1 ID : **6306801577300**
Option 2 ID : **6306801577301**
Option 3 ID : **6306801577302**
Option 4 ID : **6306801577303**
Status : **Answered**
Chosen Option : **1**

Adda247 GET IT ON Google Play

Q.13 In a certain code language,
'A + B' means 'A is the father of B',
'A − B' means 'A is the mother of B',
'A × B' means 'A is the brother of B',
'A ÷ B' means 'A is the sister of B' and
'A * B' means 'A is the husband of B'.
How is T related to R if 'P ÷ R + Q × S − T * U'?

Ans
1. Son's daughter
2. Daughter's son
3. Daughter's daughter
4. Son's son

Question ID : **630680376886**
Option 1 ID : **6306801468608**
Option 2 ID : **6306801468610**
Option 3 ID : **6306801468609**
Option 4 ID : **6306801468607**
Status : **Answered**
Chosen Option : **2**

Q.14 Anil starts from point A and drives 6 km towards the east. He then takes a left turn, drives 2 km, turns right, and drives 3 km. He then takes a right turn and drives 5 km. He takes a final right turn, drives 9 km, and stops at point P.
How far (shortest distance) and towards which direction should he drive in order to reach point A again?
(All turns are 90° turns only, unless specified.)

Ans
1. 6 km towards the east
2. 3 km towards the north
3. 3 km towards the west
4. 6 km towards the south

Question ID : **630680377444**
Option 1 ID : **6306801470841**
Option 2 ID : **6306801470840**
Option 3 ID : **6306801470842**
Option 4 ID : **6306801470839**
Status : **Answered**
Chosen Option : **2**

Q.15 What will come in the place of the question mark (?) in the following equation, if '+' and '÷' are interchanged and '×' and '−' are interchanged?
19 × 6 ÷ 10 − 2 + 1 = ?

Ans
1. 36
2. 28
3. 48
4. 33

Question ID : **630680377711**
Option 1 ID : **6306801471905**
Option 2 ID : **6306801471904**
Option 3 ID : **6306801471906**
Option 4 ID : **6306801471903**
Status : **Answered**
Chosen Option : **4**

Adda247 GET IT ON Google Play

Q.16 **Six babies Ria, Sia, Tia, Urja, Vani and Winnie are born one after the other but not necessarily in the same order. All of them were born in different cities. Only two babies were born before the one who was born in Raipur. Only one baby was born between Sia, who was born in Delhi and the baby born in Raipur. Tia was born before Urja and just after the baby born in Haridwar. Tia was not born in Raipur. Ria was born in Bhopal and just before Vani. Tia was born immediately before the baby born in Ballia. Winnie was not born in Pune.**
Where was Winnie born?

Ans
✗ 1. Delhi
✗ 2. Pune
✓ 3. Haridwar
✗ 4. Ballia

Question ID : **630680521122**
Option 1 ID : **6306802036914**
Option 2 ID : **6306802036913**
Option 3 ID : **6306802036916**
Option 4 ID : **6306802036915**
Status : **Answered**
Chosen Option : **3**

Q.17 **Read the given statements and conclusions carefully. You have to take the given statements to be true even if they seem to be at variance from commonly known facts. You have to decide which conclusion(s) logically follow(s) from the given statements.**
Statements:
• Some curlers are serums.
• Some curlers are oils.
Conclusion (I): No oil is a serum.
Conclusion (II): All oils are serums.

Ans
✗ 1. Only Conclusion (I) follows
✓ 2. Neither Conclusion (I) nor (II) follows
✗ 3. Both Conclusions (I) and (II) follow
✗ 4. Only Conclusion (II) follows

Question ID : **630680378911**
Option 1 ID : **6306801476691**
Option 2 ID : **6306801476693**
Option 3 ID : **6306801476694**
Option 4 ID : **6306801476692**
Status : **Answered**
Chosen Option : **2**

Q.18 **M, O, N, S, T, E, and R are sitting around a circular table, facing the centre (not necessarily in the same order). O sits to the immediate right of M. M sits second to the right of S. E sits third to the left of S. T sits second to the right of R.**
Who are the immediate neighbours of N?

Ans
✗ 1. R and M
✓ 2. E and R
✗ 3. S and T
✗ 4. E and O

Question ID : **630680377627**
Option 1 ID : **6306801471569**
Option 2 ID : **6306801471568**
Option 3 ID : **6306801471570**
Option 4 ID : **6306801471567**
Status : **Answered**
Chosen Option : **2**

Adda247 GET IT ON Google Play

Q.19 **Read the given statements and conclusions carefully. Assuming that the information given in the statements is true, even if it appears to be at variance with commonly known facts, decide which of the given conclusions logically follow(s) from the statements.**
Statements: Some guitars are drums. Some drums are violins. No drum is a flute.
Conclusion (I): No flute is a violin.
Conclusion (II): Some flutes are guitars.

Ans
✔ 1. Neither conclusion (I) nor (II) follows
✘ 2. Only conclusion (I) follows
✘ 3. Only conclusion (II) follows
✘ 4. Both conclusions (I) and (II) follow

Question ID : **630680376526**
Option 1 ID : **6306801467173**
Option 2 ID : **6306801467171**
Option 3 ID : **6306801467172**
Option 4 ID : **6306801467174**
Status : **Answered**
Chosen Option : **1**

Q.20 **What should come in place of the question mark (?) in the given series based on the English alphabetical order?**
PEB, SIE, VMH, YQK, BUN, ?

Ans
✘ 1. DQM
✔ 2. EYQ
✘ 3. EXQ
✘ 4. CSL

Question ID : **630680379363**
Option 1 ID : **6306801478496**
Option 2 ID : **6306801478498**
Option 3 ID : **6306801478497**
Option 4 ID : **6306801478495**
Status : **Answered**
Chosen Option : **2**

Q.21 **What should come in place of the question mark (?) in the given series based on the English alphabetical order?**
SJF, ZQM, GXT, NEA, ?

Ans
✔ 1. ULH
✘ 2. ULG
✘ 3. YLG
✘ 4. YLH

Question ID : **630680376694**
Option 1 ID : **6306801467839**
Option 2 ID : **6306801467841**
Option 3 ID : **6306801467842**
Option 4 ID : **6306801467840**
Status : **Answered**
Chosen Option : **2**

Adda247 GET IT ON Google Play

Q.22 **What should come in place of the question mark (?) in the given series based on the English alphabetical order?**
ECG, IGK, MKO, QOS, ?

Ans
✗ 1. URV
✓ 2. USW
✗ 3. TSV
✗ 4. USV

Question ID : **630680394866**
Option 1 ID : **6306801539748**
Option 2 ID : **6306801539749**
Option 3 ID : **6306801539751**
Option 4 ID : **6306801539750**
Status : **Answered**
Chosen Option : **2**

Q.23 **In a certain code language, 'FRIAR' is coded as '20' and 'FREEDOM' is coded as '28'. What is the code for 'FARROW' in the given language?**

Ans
✗ 1. 17
✗ 2. 18
✓ 3. 24
✗ 4. 22

Question ID : **630680375915**
Option 1 ID : **6306801464731**
Option 2 ID : **6306801464732**
Option 3 ID : **6306801464734**
Option 4 ID : **6306801464733**
Status : **Answered**
Chosen Option : **3**

Q.24 **If 'A' stands for '÷', 'B' stands for '×', 'C' stands for '+' and 'D' stands for '−', what will come in place of the question mark '?' in the following equation?**

28 B 4 D 20 A 5 C 8 = ?

Ans
✗ 1. 117
✓ 2. 116
✗ 3. 122
✗ 4. 119

Question ID : **630680502800**
Option 1 ID : **6306801964781**
Option 2 ID : **6306801964782**
Option 3 ID : **6306801964783**
Option 4 ID : **6306801964784**
Status : **Answered**
Chosen Option : **2**

Adda247 GET IT ON Google Play

Q.25 **AE 56 is related to EI 60 in a certain way. In the same way, WA 91 is related to AE 95. To which of the following is XB 77 related, following the same logic?**

Ans
✔ 1. BF 81
✘ 2. HN 81
✘ 3. PT 18
✘ 4. IK 81

Question ID : **630680376957**
Option 1 ID : **6306801468893**
Option 2 ID : **6306801468891**
Option 3 ID : **6306801468894**
Option 4 ID : **6306801468892**
Status : **Answered**
Chosen Option : **1**

Q.26 **Select the word-pair that best represents a similar relationship to the one expressed in the pair of words given below.**
(The words must be considered as meaningful English words and must not be related to each other based on the number of letters/number of consonants/vowels in the word.)

Tranquil : Violent

Ans
✘ 1. Wicked : Vicious
✘ 2. Zeal : Eagerness
✘ 3. Vigilant : Alert
✔ 4. Timid : Bold

Question ID : **630680571451**
Option 1 ID : **6306802234842**
Option 2 ID : **6306802234844**
Option 3 ID : **6306802234841**
Option 4 ID : **6306802234843**
Status : **Answered**
Chosen Option : **4**

Adda247

Q.27

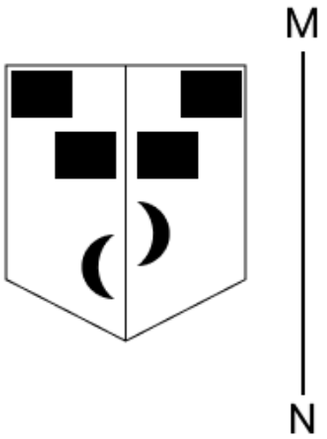

Select the correct mirror image of the given figure when the mirror is placed at MN as shown below.

Ans

✗ 1.

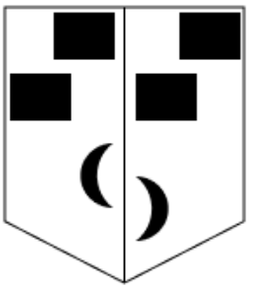

✗ 2.

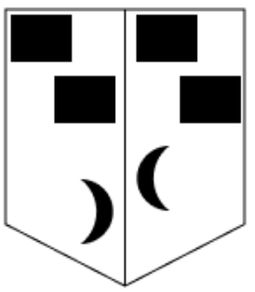

✗ 3.

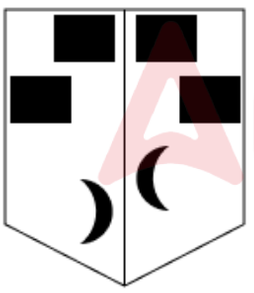

✓ 4.

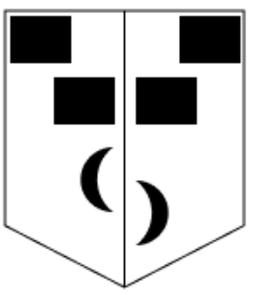

Question ID : **630680456660**
Option 1 ID : **6306801783603**
Option 2 ID : **6306801783604**
Option 3 ID : **6306801783605**
Option 4 ID : **6306801783606**
Status : **Answered**
Chosen Option : **4**

Q.28

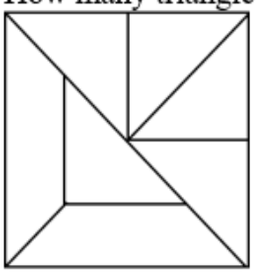

How many triangles are there in the given figure?

Ans
1. 7
2. 10
3. 8
4. 9 ✔

Question ID : **630680524410**
Option 1 ID : **6306802049739**
Option 2 ID : **6306802049742**
Option 3 ID : **6306802049740**
Option 4 ID : **6306802049741**
Status : **Answered**
Chosen Option : **4**

Q.29

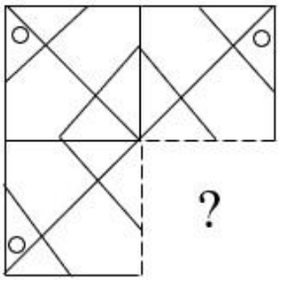

Select the option figure that can replace the question mark (?) in the figure given below to complete the pattern.

Ans
1. 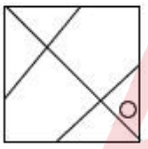
2. 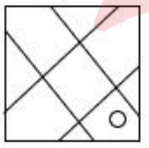
3. 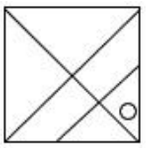
4. 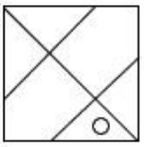

Question ID : **630680525484**
Option 1 ID : **6306802054021**
Option 2 ID : **6306802054020**
Option 3 ID : **6306802054022**
Option 4 ID : **6306802054023**
Status : **Answered**
Chosen Option : **1**

Adda247 GET IT ON Google Play

Q.30 **What should come in place of the question mark (?) in the given series based on the English alphabetical order?**
MBT, ODV, QFX, SHZ, UJB, ?

Ans
✔ 1. WLD
✘ 2. ULD
✘ 3. VLE
✘ 4. ULE

Question ID : **630680395302**
Option 1 ID : **6306801541412**
Option 2 ID : **6306801541414**
Option 3 ID : **6306801541413**
Option 4 ID : **6306801541415**
Status : **Answered**
Chosen Option : **1**

Q.31

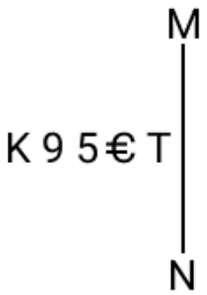

Select the correct mirror image of the given figure when the mirror is placed at MN as shown below.

Ans
✔ 1. 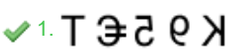
✘ 2. 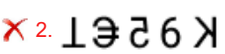
✘ 3. 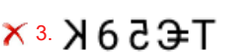
✘ 4. 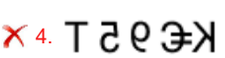

Question ID : **630680456095**
Option 1 ID : **6306801781319**
Option 2 ID : **6306801781320**
Option 3 ID : **6306801781321**
Option 4 ID : **6306801781322**
Status : **Answered**
Chosen Option : **1**

Q.32

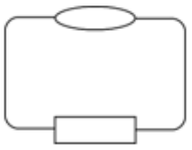

Select the option in which the given figure is embedded (rotation is NOT allowed).

Ans

✗ 1.

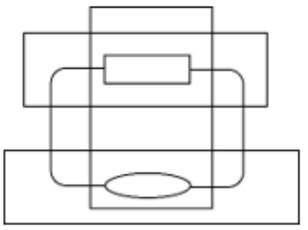

✓ 2.

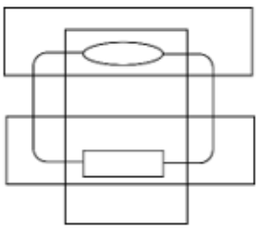

✗ 3.

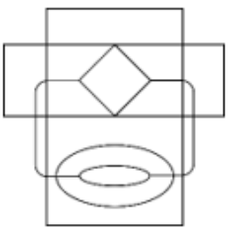

✗ 4.

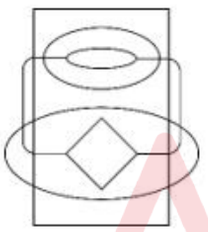

Question ID : **630680524582**
Option 1 ID : **6306802050427**
Option 2 ID : **6306802050430**
Option 3 ID : **6306802050429**
Option 4 ID : **6306802050428**
Status : **Answered**
Chosen Option : **2**

Adda247 GET IT ON Google Play

Q.33 **Select the triad in which the numbers are related to each other in the same way as are the numbers of the given triads.**
(NOTE: Operations should be performed on the whole numbers, without breaking down the numbers into its constituent digits. E.g. 13 – Operations on 13 such as adding /deleting /multiplying etc. to 13 can be performed. Breaking down 13 into 1 and 3 and then performing mathematical operations on 1 and 3 is not allowed.)
(279, 246, 213)
(184, 151, 118)

Ans
✗ 1. (169, 132, 103)
✓ 2. (194, 151, 108)
✗ 3. (225, 196, 123)
✗ 4. (176, 145, 119)

Question ID : **630680392058**
Option 1 ID : **6306801528609**
Option 2 ID : **6306801528606**
Option 3 ID : **6306801528608**
Option 4 ID : **6306801528607**
Status : **Answered**
Chosen Option : **2**

Q.34 **In a certain code language, 'why him though' is coded as 'kl gi ok' and 'though is he' is coded as 'ok bi yg'. How is 'though' coded in the given language?**

Ans
✓ 1. ok
✗ 2. bi
✗ 3. gi
✗ 4. kl

Question ID : **630680377684**
Option 1 ID : **6306801471797**
Option 2 ID : **6306801471798**
Option 3 ID : **6306801471796**
Option 4 ID : **6306801471795**
Status : **Answered**
Chosen Option : **1**

Q.35 **In a certain code language,**
'M × N' means 'M is the daughter of N',
'M + N' means 'M is the father of N',
'M % N' means 'M is the mother of N', and
'M − N' means 'M is the brother of N'.
How is P related to K if 'P % Q + R − T × K'?

Ans
✗ 1. Mother's sister
✗ 2. Brother's wife
✗ 3. Son's wife
✓ 4. Husband's mother

Question ID : **630680377454**
Option 1 ID : **6306801470881**
Option 2 ID : **6306801470880**
Option 3 ID : **6306801470879**
Option 4 ID : **6306801470882**
Status : **Answered**
Chosen Option : **4**

Adda247 GET IT ON Google Play

Q.36 What should come in place of the question mark (?) in the given series based on the English alphabetical order?
DAG, FCI, HEK, JGM, ?

Ans
1. KGN
2. NLQ
3. LIO
4. MJP

Question ID : **630680379936**
Option 1 ID : **6306801480781**
Option 2 ID : **6306801480779**
Option 3 ID : **6306801480782**
Option 4 ID : **6306801480780**
Status : **Answered**
Chosen Option : **3**

Q.37 Select the set in which the numbers are related in the same way as are the numbers of the following sets.
(NOTE : Operations should be performed on the whole numbers, without breaking down the numbers into its constituent digits. E.g. 13 – Operations on 13 suchas adding /subtracting /multiplying etc. to 13 can be performed. Breaking down 13 into 1 and 3 and then performing mathematical operations on 1 and 3 is not allowed)
(100, 15)
(118, 18)

Ans
1. (94, 14)
2. (80, 13)
3. (100, 16)
4. (120, 17)

Question ID : **630680375857**
Option 1 ID : **6306801464500**
Option 2 ID : **6306801464499**
Option 3 ID : **6306801464501**
Option 4 ID : **6306801464502**
Status : **Answered**
Chosen Option : **1**

Q.38 Select the option in which the numbers share the same relationship as that shared by the given pairs of numbers.
2 : 16
3 : 81
(NOTE: Operations should be performed on the whole number, without breaking down the numbers into its constituent digits. E.g. 13- Operations on 13 such as adding/subtracting/multiplying etc. to 13 can be performed. Breaking down 13 into 1 and 3 and then performing mathematical operations on 1 and 3 is NOT allowed.)

Ans
1. 4 : 64
2. 2 : 32
3. 4 : 256
4. 6 : 216

Question ID : **630680387168**
Option 1 ID : **6306801509367**
Option 2 ID : **6306801509368**
Option 3 ID : **6306801509366**
Option 4 ID : **6306801509369**
Status : **Answered**
Chosen Option : **3**

Adda247 GET IT ON Google Play

Q.39 **In the following number-pairs, the second number is obtained by applying certain mathematical operations to the first number. Select the set in which the numbers are related in the same way as are the numbers of the following sets.**
(NOTE: Operations should be performed on the whole numbers, without breaking down the numbers into its constituent digits. E.g., 13 – Operations on 13 such as adding/subtracting/multiplying etc. to 13 can be performed. Breaking down 13 into 1 and 3 and then performing mathematical operations on 1 and 3 is not allowed.)
(15, 55)
(12, 43)

Ans
✗ 1. (10, 40)
✗ 2. (9, 30)
✗ 3. (8, 42)
✓ 4. (7, 23)

Question ID : **630680377729**
Option 1 ID : **6306801471978**
Option 2 ID : **6306801471977**
Option 3 ID : **6306801471976**
Option 4 ID : **6306801471975**
Status : **Answered**
Chosen Option : **4**

Q.40 **What should come in place of the question mark (?) in the given series?**
6, 15, 34, 63, 102, ?

Ans
✓ 1. 151
✗ 2. 113
✗ 3. 105
✗ 4. 131

Question ID : **630680380558**
Option 1 ID : **6306801483219**
Option 2 ID : **6306801483221**
Option 3 ID : **6306801483220**
Option 4 ID : **6306801483222**
Status : **Answered**
Chosen Option : **1**

Q.41 **What should come in place of the question mark (?) in the given series?**
28, 29, 27, 30, 26, ?

Ans
✗ 1. 24
✗ 2. 25
✗ 3. 32
✓ 4. 31

Question ID : **630680378755**
Option 1 ID : **6306801476067**
Option 2 ID : **6306801476068**
Option 3 ID : **6306801476070**
Option 4 ID : **6306801476069**
Status : **Answered**
Chosen Option : **4**

Adda247 GET IT ON Google Play

Q.42 **Select the option that indicates the correct arrangement of the given words in a logical and meaningful order.**
1. Asia
2. Guwahati
3. North Eastern Indian State
4. South Asia
5. Assam

Ans
✗ 1. 5, 3, 2, 4, 1
✗ 2. 2, 5, 3, 1, 4
✓ 3. 2, 5, 3, 4, 1
✗ 4. 5, 2, 3, 4, 1

Question ID : **630680518918**
Option 1 ID : **6306802028135**
Option 2 ID : **6306802028132**
Option 3 ID : **6306802028134**
Option 4 ID : **6306802028133**
Status : **Answered**
Chosen Option : **3**

Q.43 **17 is related to 237 following a certain logic. Following the same logic, 9 is related to 125. To which of the following is 12 related following the same logic?**
(NOTE: Operations should be performed on the whole numbers, without breaking down the numbers into their constituent digits. E.g. 13 – Operations on 13 such as adding / subtracting /multiplying to 13 can be performed. Breaking down 13 into 1 and 3 and then performing mathematical operations on 1 and 3 is not allowed.)

Ans
✗ 1. 166
✗ 2. 132
✓ 3. 167
✗ 4. 179

Question ID : **630680451717**
Option 1 ID : **6306801763954**
Option 2 ID : **6306801763955**
Option 3 ID : **6306801763956**
Option 4 ID : **6306801763957**
Status : **Answered**
Chosen Option : **3**

Adda247

Q.44

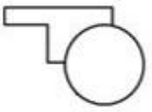

Select the option in which the given figure is embedded (rotation is NOT allowed).

Ans

✗ 1.

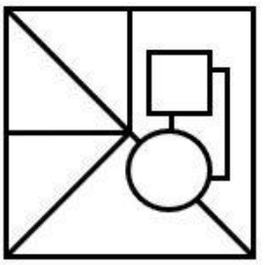

✓ 2.

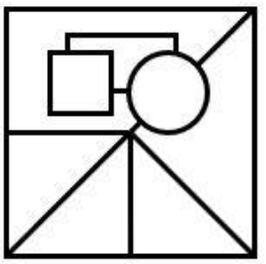

✗ 3.

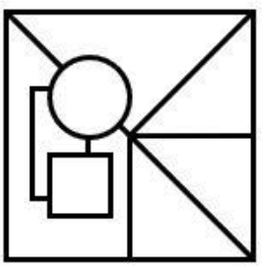

✗ 4.

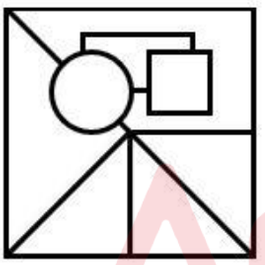

Question ID : **630680524476**
Option 1 ID : **6306802050005**
Option 2 ID : **6306802050006**
Option 3 ID : **6306802050003**
Option 4 ID : **6306802050004**
Status : **Answered**
Chosen Option : **2**

Adda247 GET IT ON Google Play

Q.45 Rajat drove for 4 km from point A, towards the west. He took a left turn and drove for 4 km. He took a left turn again and drove for 8 km and then he took a right turn and drove for 3 km. Again, he took a right turn and drove for 4 km. At last, he took a right turn and drove for 6 km and stopped at point B.
How far (shortest distance) and towards which direction should he drive in order to reach point A again?
(All turns are 90° turns only, unless specified.)

Ans
1. 2 km towards the south
2. 2 km towards the north
3. 3 km towards the north
4. 1 km towards the north

Question ID : **630680378981**
Option 1 ID : **6306801476972**
Option 2 ID : **6306801476971**
Option 3 ID : **6306801476974**
Option 4 ID : **6306801476973**
Status : **Answered**
Chosen Option : **4**

Q.46 The position(s) of how many letters will remain unchanged if each of the letters in the word CLANGED is arranged in the English alphabetical order?

Ans
1. Two
2. One
3. Three
4. Four

Question ID : **630680396643**
Option 1 ID : **6306801546664**
Option 2 ID : **6306801546665**
Option 3 ID : **6306801546666**
Option 4 ID : **6306801546667**
Status : **Answered**
Chosen Option : **2**

Q.47 SUWY is related to ZXVT in a certain way based on the English alphabetical order. In the same way, JLNP is related to QOMK. To which of the following is ACEG related, following the same logic?

Ans
1. FHBD
2. DHBF
3. BDFH
4. HFDB

Question ID : **630680375829**
Option 1 ID : **6306801464388**
Option 2 ID : **6306801464389**
Option 3 ID : **6306801464387**
Option 4 ID : **6306801464390**
Status : **Answered**
Chosen Option : **4**

Adda247 GET IT ON Google Play

Q.48 **What should come in place of ? in the given series based on the English alphabetical order?**
GMC, JPF, MSI, PVL, ?

Ans
✗ 1. RYP
✗ 2. QXO
✗ 3. QZP
✓ 4. SYO

Question ID : **630680375972**
Option 1 ID : **6306801464962**
Option 2 ID : **6306801464961**
Option 3 ID : **6306801464959**
Option 4 ID : **6306801464960**
Status : **Answered**
Chosen Option : **4**

Q.49 **A, B, C, D, E, F, and G are sitting around a circular table, facing the centre (not necessarily in the same order). Only 2 people sit between C and F when counted from the right of C. A and D are immediate neighbours of G. E sits to the immediate left of B. Only 1 person sits between E and D when counted from the right of D. Who is sitting to the immediate right of G?**

Ans
✗ 1. C
✗ 2. B
✗ 3. A
✓ 4. D

Question ID : **630680376589**
Option 1 ID : **6306801467425**
Option 2 ID : **6306801467424**
Option 3 ID : **6306801467423**
Option 4 ID : **6306801467426**
Status : **Answered**
Chosen Option : **4**

Q.50 **The position(s) of how many letters will remain unchanged if each of the letters in the word 'ALIMONY' is arranged in the English alphabetical order?**

Ans
✓ 1. Three
✗ 2. Two
✗ 3. None
✗ 4. Four

Question ID : **630680392222**
Option 1 ID : **6306801529235**
Option 2 ID : **6306801529234**
Option 3 ID : **6306801529236**
Option 4 ID : **6306801529237**
Status : **Answered**
Chosen Option : **2**

Section : **General Awareness**

Adda247 GET IT ON Google Play

Q.1 **Which cell organelle is the energy factory of cells and is an important hub for intracellular interactions with other organelles?**

Ans
- ✗ 1. Peroxisomes
- ✗ 2. Golgi apparatus
- ✗ 3. Lysosomes
- ✓ 4. Mitochondria

Question ID : **630680404309**
Option 1 ID : **6306801576737**
Option 2 ID : **6306801576735**
Option 3 ID : **6306801576736**
Option 4 ID : **6306801576734**
Status : **Answered**
Chosen Option : **2**

Q.2 **Which piece in a chess game can move in an 'L' shape – two squares vertically and one horizontally, and vice versa?**

Ans
- ✓ 1. Knight
- ✗ 2. Bishop
- ✗ 3. Queen
- ✗ 4. Rook

Question ID : **630680430547**
Option 1 ID : **6306801680209**
Option 2 ID : **6306801680210**
Option 3 ID : **6306801680211**
Option 4 ID : **6306801680212**
Status : **Answered**
Chosen Option : **2**

Q.3 **In may 2023, _____, the Comptroller and Auditor General of India (CAG), has been re-elected as the External Auditor of the World Health Organization (WHO) for a four-year term from 2024 to 2027.**

Ans
- ✗ 1. KK Venugopal
- ✓ 2. G C Murmu
- ✗ 3. Sushil Chandra
- ✗ 4. Kailasavadivoo Sivan

Question ID : **630680394948**
Option 1 ID : **6306801540062**
Option 2 ID : **6306801540060**
Option 3 ID : **6306801540063**
Option 4 ID : **6306801540061**
Status : **Answered**
Chosen Option : **4**

Adda247 GET IT ON Google Play

Q.4 Which of the following minerals is essential for maintaining healthy bones and teeth?

Ans
✗ 1. Sodium
✗ 2. Fluoride
✗ 3. Potassium
✓ 4. Phosphorus

Question ID : **630680540483**
Option 1 ID : **6306802113012**
Option 2 ID : **6306802113014**
Option 3 ID : **6306802113011**
Option 4 ID : **6306802113013**
Status : **Answered**
Chosen Option : **1**

Q.5 Which of the following is/are most essential for growth and development?

Ans
✓ 1. Protein
✗ 2. Salts
✗ 3. Spices
✗ 4. High sugar

Question ID : **630680544734**
Option 1 ID : **6306802129698**
Option 2 ID : **6306802129699**
Option 3 ID : **6306802129701**
Option 4 ID : **6306802129700**
Status : **Answered**
Chosen Option : **1**

Q.6 Calculate personal income from the following data.
I.National Income = ₹1,000
II.Corporate tax = ₹10
III.Subsidies = ₹5
IV.Undistributed profits = ₹15
V.Rent = ₹15

Ans
✓ 1. ₹980
✗ 2. ₹1,000
✗ 3. ₹950
✗ 4. ₹975

Question ID : **630680512399**
Option 1 ID : **6306802002568**
Option 2 ID : **6306802002569**
Option 3 ID : **6306802002566**
Option 4 ID : **6306802002567**
Status : **Answered**
Chosen Option : **4**

Adda247

Adda247 GET IT ON Google Play

Q.7 **If the atomic mass of carbon is 12.011, that of hydrogen is 1.008 and that of oxygen is 15.999, then calculate the molecular mass of C_2H_4O.**

Ans
✗ 1. 40.053
✗ 2. 34.053
✓ 3. 44.053
✗ 4. 16.053

Question ID : **630680401863**
Option 1 ID : **6306801567222**
Option 2 ID : **6306801567223**
Option 3 ID : **6306801567224**
Option 4 ID : **6306801567225**
Status : **Answered**
Chosen Option : **3**

Q.8 **In which plant tissue does photosynthesis primarily occur?**

Ans
✗ 1. Xylem
✗ 2. Phloem
✓ 3. Mesophyll
✗ 4. Epidermis

Question ID : **630680540423**
Option 1 ID : **6306802112780**
Option 2 ID : **6306802112781**
Option 3 ID : **6306802112782**
Option 4 ID : **6306802112779**
Status : **Answered**
Chosen Option : **1**

Q.9 **What is the full form of 'CC' in the context of email?**

Ans
✗ 1. Common Copy
✓ 2. Carbon Copy
✗ 3. Confidential Copy
✗ 4. Copy Communication

Question ID : **630680571940**
Option 1 ID : **6306802236656**
Option 2 ID : **6306802236657**
Option 3 ID : **6306802236658**
Option 4 ID : **6306802236659**
Status : **Answered**
Chosen Option : **2**

Adda247 GET IT ON Google Play

Q.10 _____ was announced as part of the Atma Nirbhar Bharat Package in 2020 with the objective to help businesses including MSMEs to meet their operational liabilities and resume businesses in view of the distress caused by the COVID-19 crisis, by providing Member Lending Institutions (MLIs), 100 percent guarantee against any losses suffered by them due to non-repayment of the ECLGS funding by borrowers.'

Ans
✔ 1. Emergency Credit Line Guarantee Scheme
✘ 2. Mission Karmayogi
✘ 3. Sahakar Pragya Yojana
✘ 4. Stand-up India

Question ID : **630680481139**
Option 1 ID : **6306801879124**
Option 2 ID : **6306801879125**
Option 3 ID : **6306801879126**
Option 4 ID : **6306801879127**
Status : **Answered**
Chosen Option : **1**

Q.11 The Parliamentary government is also known by which other names?
1: Cabinet government
2: Responsible government
3: Westminster model of government
4: Fixed executive system of government

Ans
✘ 1. Only 1, 3 and 4
✔ 2. Only 1, 2 and 3
✘ 3. Only 1, 2 and 4
✘ 4. Only 2, 3 and 4

Question ID : **630680426506**
Option 1 ID : **6306801664110**
Option 2 ID : **6306801664111**
Option 3 ID : **6306801664112**
Option 4 ID : **6306801664113**
Status : **Answered**
Chosen Option : **1**

Q.12 Which of the following is not a rock?

Ans
✘ 1. Limestone
✔ 2. Quartz
✘ 3. Marble
✘ 4. Granite

Question ID : **630680546829**
Option 1 ID : **6306802137884**
Option 2 ID : **6306802137886**
Option 3 ID : **6306802137883**
Option 4 ID : **6306802137885**
Status : **Answered**
Chosen Option : **1**

Adda247 GET IT ON Google Play

Q.13 Soy milk is produced from:

Ans
1. cow
2. goat
3. buffalo
4. soyabeans

Question ID : **630680396869**
Option 1 ID : **6306801547544**
Option 2 ID : **6306801547545**
Option 3 ID : **6306801547546**
Option 4 ID : **6306801547547**
Status : **Answered**
Chosen Option : **4**

Q.14 Which Article of the Constitution of India guarantees the Right to Constitutional Remedies?

Ans
1. Article 28
2. Article 29
3. Article 30
4. Article 32

Question ID : **630680426439**
Option 1 ID : **6306801663842**
Option 2 ID : **6306801663843**
Option 3 ID : **6306801663844**
Option 4 ID : **6306801663845**
Status : **Not Answered**
Chosen Option : **--**

Q.15 Sachindra Nath Sanyal established a branch of Anushilan Samiti at Patna in which of the following years?

Ans
1. 1920
2. 1925
3. 1929
4. 1913

Question ID : **630680511597**
Option 1 ID : **6306801999511**
Option 2 ID : **6306801999512**
Option 3 ID : **6306801999513**
Option 4 ID : **6306801999510**
Status : **Answered**
Chosen Option : **1**

Adda247 GET IT ON Google Play

Q.16 **A man started working in a factory where he needed to deal with steam and boiling water regularly. On the first day, his doctor warned him to be more careful of the steam because burns caused by steam can be more severe than that of hot water. What is the reason behind this?**

Ans
- ✗ 1. Steam cannot be seen
- ✗ 2. Steam is odourless
- ✓ 3. Steam has more latent heat of vaporisation
- ✗ 4. Steam can remain stuck to the body

Question ID : **630680402654**
Option 1 ID : **6306801570215**
Option 2 ID : **6306801570216**
Option 3 ID : **6306801570217**
Option 4 ID : **6306801570218**
Status : **Answered**
Chosen Option : **3**

Q.17 **All India Padma Shri Mohd. Shahid Invitational Prize Money Men's Hockey Tournament 2023 was organised in _____, Uttar Pradesh.**

Ans
- ✗ 1. Kanpur
- ✗ 2. Lucknow
- ✓ 3. Varanasi
- ✗ 4. Gorakhpur

Question ID : **630680460158**
Option 1 ID : **6306801797078**
Option 2 ID : **6306801797079**
Option 3 ID : **6306801797080**
Option 4 ID : **6306801797081**
Status : **Answered**
Chosen Option : **2**

Q.18 **According to 'Basic Animal Husbandry Statistics 2023', which state has the highest production of Milk during the year 2022-2023?**

Ans
- ✓ 1. Uttar Pradesh
- ✗ 2. Gujarat
- ✗ 3. Maharashtra
- ✗ 4. Rajasthan

Question ID : **630680510947**
Option 1 ID : **6306801996920**
Option 2 ID : **6306801996919**
Option 3 ID : **6306801996918**
Option 4 ID : **6306801996921**
Status : **Answered**
Chosen Option : **2**

Adda247 GET IT ON Google Play

Q.19 Which of the following princely states was annexed by the East India Company in the year 1852 AD under the Doctrine of Lapse?

Ans
✔ 1. Udaipur
✘ 2. Satara
✘ 3. Sambalpur
✘ 4. Nagpur

Question ID : **630680511563**
Option 1 ID : **6306801999377**
Option 2 ID : **6306801999375**
Option 3 ID : **6306801999374**
Option 4 ID : **6306801999376**
Status : **Not Answered**
Chosen Option : **--**

Q.20 What was the child sex-ratio as per Census 2011 of India?

Ans
✘ 1. 1000
✘ 2. 890
✔ 3. 919
✘ 4. 1024

Question ID : **630680477218**
Option 1 ID : **6306801864033**
Option 2 ID : **6306801864034**
Option 3 ID : **6306801864035**
Option 4 ID : **6306801864036**
Status : **Not Answered**
Chosen Option : **--**

Q.21 Who discovered the staining technique called 'Black Reaction', which was capable of revealing neurons in their entirety?

Ans
✘ 1. Robert Remak
✘ 2. Albert Kolliker
✔ 3. Camillo Golgi
✘ 4. Jacques Loeb

Question ID : **630680404310**
Option 1 ID : **6306801576742**
Option 2 ID : **6306801576743**
Option 3 ID : **6306801576744**
Option 4 ID : **6306801576745**
Status : **Not Answered**
Chosen Option : **--**

Q.22 The Malwa Plateau is located in which of the following states?

Ans
✘ 1. Jharkhand
✘ 2. Karnataka
✘ 3. Tamil Nadu
✔ 4. Madhya Pradesh

Question ID : **630680510930**
Option 1 ID : **6306801996851**
Option 2 ID : **6306801996853**
Option 3 ID : **6306801996852**
Option 4 ID : **6306801996850**
Status : **Not Answered**
Chosen Option : **--**

Adda247 GET IT ON Google Play

Q.23 **In 1946, BN Rao was formally appointed as _____ to the core drafting Committee of the Indian Constitution.**

Ans
✔ 1. Constitutional Advisor
✘ 2. Chief Draftsman
✘ 3. Vice-Chairman
✘ 4. Anglo-Indian Representative

Question ID : **630680493461**
Option 1 ID : **6306801927583**
Option 2 ID : **6306801927584**
Option 3 ID : **6306801927585**
Option 4 ID : **6306801927586**
Status : **Answered**
Chosen Option : **2**

Q.24 **Who among the following was the first and the longest serving attorney general of India?**

Ans
✘ 1. Milon Kumar Banerji
✘ 2. Niren De
✔ 3. Motilal Chimanlal Setalvad
✘ 4. Lal Narayan Sinha

Question ID : **630680407970**
Option 1 ID : **6306801590754**
Option 2 ID : **6306801590755**
Option 3 ID : **6306801590756**
Option 4 ID : **6306801590757**
Status : **Not Answered**
Chosen Option : **--**

Q.25 **Ajit Pawar, who took oath as the Deputy Chief Minister of Maharashtra on 2 July 2023, belongs to which political party?**

Ans
✔ 1. Nationalist Congress Party (NCP)
✘ 2. Jan Adhikar Party (JAP)
✘ 3. Rashtriya Samaj Paksha (RSP)
✘ 4. Maharashtra Navnirman Sena (MNS)

Question ID : **630680412661**
Option 1 ID : **6306801609467**
Option 2 ID : **6306801609468**
Option 3 ID : **6306801609469**
Option 4 ID : **6306801609470**
Status : **Not Answered**
Chosen Option : **--**

Q.26 **Who among the following was the governor of Telangana as the end of 2023?**

Ans
✔ 1. Tamilisai Soundararajan
✘ 2. Ganesh Lal
✘ 3. Baby Rani Maurya
✘ 4. Kalraj Mishra

Question ID : **630680513793**
Option 1 ID : **6306802007797**
Option 2 ID : **6306802007798**
Option 3 ID : **6306802007799**
Option 4 ID : **6306802007800**
Status : **Answered**
Chosen Option : **2**

Adda247 GET IT ON Google Play

Q.27 What is the impact of ocean acidification on coral reefs and shell-forming organisms?

Ans
✗ 1. Ocean acidification has no impact on coral reefs.
✗ 2. Ocean acidification enhances coral growth.
✓ 3. Ocean acidification weakens coral skeletons and affects shell formation.
✗ 4. Ocean acidification increases coral biodiversity.

Question ID : **630680615263**
Option 1 ID : **6306802407726**
Option 2 ID : **6306802407727**
Option 3 ID : **6306802407728**
Option 4 ID : **6306802407729**
Status : **Not Answered**
Chosen Option : **--**

Q.28 Which food item has pH value between 2 and 3? This value makes it acidic.

Ans
✗ 1. Blackberry juice
✓ 2. Lemon juice
✗ 3. Apple juice
✗ 4. Tomato juice

Question ID : **630680404437**
Option 1 ID : **6306801577250**
Option 2 ID : **6306801577248**
Option 3 ID : **6306801577249**
Option 4 ID : **6306801577251**
Status : **Answered**
Chosen Option : **2**

Q.29 Which of the following is NOT a vector quantity?

Ans
✗ 1. Acceleration
✗ 2. Velocity
✗ 3. Force
✓ 4. Mass

Question ID : **630680407782**
Option 1 ID : **6306801590069**
Option 2 ID : **6306801590066**
Option 3 ID : **6306801590067**
Option 4 ID : **6306801590068**
Status : **Answered**
Chosen Option : **4**

Q.30 According to Census of India 2011, which state recorded the highest literacy rate in India?

Ans
✓ 1. Kerala
✗ 2. Goa
✗ 3. Punjab
✗ 4. Mizoram

Question ID : **630680477338**
Option 1 ID : **6306801864509**
Option 2 ID : **6306801864510**
Option 3 ID : **6306801864511**
Option 4 ID : **6306801864512**
Status : **Answered**
Chosen Option : **1**

Adda247 GET IT ON Google Play

Q.31 Which of the following is INCORRECT about cooking of food?

Ans
✗ 1. Makes it easier to digest
✗ 2. Results in the loss of certain nutrients
✗ 3. Destroys vitamin C easily
✓ 4. Destroys vitamin D easily

Question ID : **630680595217**
Option 1 ID : **6306802329069**
Option 2 ID : **6306802329070**
Option 3 ID : **6306802329071**
Option 4 ID : **6306802329072**
Status : **Answered**
Chosen Option : **2**

Q.32 Basanti Bisht, a Padma Shri awardee, is an Indian folk singer from which of the following states?

Ans
✓ 1. Uttarakhand
✗ 2. Rajasthan
✗ 3. Maharashtra
✗ 4. Punjab

Question ID : **630680415788**
Option 1 ID : **6306801621902**
Option 2 ID : **6306801621900**
Option 3 ID : **6306801621901**
Option 4 ID : **6306801621899**
Status : **Answered**
Chosen Option : **3**

Q.33 In electricity overloading cannot be caused by:

Ans
✗ 1. connecting too many appliances to a single socket
✗ 2. accidental hike in the supply voltage
✗ 3. the live wire coming in direct contact with the neutral wire
✓ 4. the live wire and the neutral wire coming into contact through a heavy resistance

Question ID : **630680419682**
Option 1 ID : **6306801637221**
Option 2 ID : **6306801637222**
Option 3 ID : **6306801637223**
Option 4 ID : **6306801637224**
Status : **Answered**
Chosen Option : **1**

Q.34 Which of the following parts of an email is used to indicate the sender and recipient details, as well as the date and time?

Ans
✗ 1. Subject line
✗ 2. Body
✓ 3. Email header
✗ 4. Attachment

Question ID : **630680571950**
Option 1 ID : **6306802236696**
Option 2 ID : **6306802236697**
Option 3 ID : **6306802236698**
Option 4 ID : **6306802236699**
Status : **Answered**
Chosen Option : **3**

Adda247 GET IT ON Google Play

Q.35 What specialised nerve cells does the phylum Cnidaria have to capture and stun prey such as water fleas and plankton?

Ans
✗ 1. collar cell
✓ 2. stinging cell
✗ 3. flame cell
✗ 4. chief cell

Question ID : **630680404149**
Option 1 ID : **6306801576082**
Option 2 ID : **6306801576083**
Option 3 ID : **6306801576084**
Option 4 ID : **6306801576085**
Status : **Not Answered**
Chosen Option : **--**

Q.36 As of March 2023, who among the following is the Union Minister of Jal Shakti?

Ans
✗ 1. Dharmendra Pradhan
✗ 2. Ramesh Pokhriyal
✓ 3. Gajendra Singh Shekhawat
✗ 4. Giriraj Singh

Question ID : **630680513887**
Option 1 ID : **6306802008176**
Option 2 ID : **6306802008173**
Option 3 ID : **6306802008175**
Option 4 ID : **6306802008174**
Status : **Not Answered**
Chosen Option : **--**

Q.37 Who among the following Sultans of the Khilji dynasty started giving cash salary to his soldiers and controlled the market during his reign?

Ans
✗ 1. Jalal-ud-din Khilji
✗ 2. Qutb-ud-din Mubarak
✗ 3. Shihab-ud-din Omar
✓ 4. Alauddin Khilji

Question ID : **630680511628**
Option 1 ID : **6306801999635**
Option 2 ID : **6306801999636**
Option 3 ID : **6306801999637**
Option 4 ID : **6306801999634**
Status : **Not Answered**
Chosen Option : **--**

Q.38 Which level of ecological organisation includes all the different species living in a particular area?

Ans
✓ 1. Community
✗ 2. Population
✗ 3. Ecosystem
✗ 4. Habitat

Question ID : **630680412052**
Option 1 ID : **6306801607043**
Option 2 ID : **6306801607044**
Option 3 ID : **6306801607045**
Option 4 ID : **6306801607046**
Status : **Answered**
Chosen Option : **3**

Adda247 GET IT ON Google Play

Q.39 Which of the following bills was introduced in the Rajya Sabha by the Ministry of Law and Justice on 10 August 2023?

Ans
✔ 1. The Chief Election Commissioner and other Election Commissioners (Appointment Conditions of Service and Term of Office) Bill, 2023
✘ 2. The Bharatiya Nyaya Sanhita Bill, 2023
✘ 3. The Digital Personal Data Protection Bill, 2023
✘ 4. The Repealing and Amending Bill, 2023

Question ID : **630680411230**
Option 1 ID : **6306801603672**
Option 2 ID : **6306801603673**
Option 3 ID : **6306801603674**
Option 4 ID : **6306801603675**
Status : **Not Answered**
Chosen Option : **--**

Q.40 Anupama Bhagwat is associated with which of the following musical instruments?

Ans
✘ 1. Mridangam
✔ 2. Sitar
✘ 3. Sarangi
✘ 4. Surbahar

Question ID : **630680412047**
Option 1 ID : **6306801607023**
Option 2 ID : **6306801607025**
Option 3 ID : **6306801607026**
Option 4 ID : **6306801607024**
Status : **Not Answered**
Chosen Option : **--**

Q.41 Identify whether the following statements are true (T) or false (F) with respect to the weather conditions of a place and select the correct option.
A. It refers to change in temperature over a few years.
B. It depends on the elevation of the area.
C. It refers to temperature fluctuation within a day.

Ans
✘ 1. FFF
✘ 2. TTT
✘ 3. TTF
✔ 4. FTT

Question ID : **630680546822**
Option 1 ID : **6306802137856**
Option 2 ID : **6306802137855**
Option 3 ID : **6306802137857**
Option 4 ID : **6306802137854**
Status : **Answered**
Chosen Option : **2**

Adda247 GET IT ON Google Play

Q.42 In business, what is a 'supply chain'?

Ans
1. A series of businesses that supply products to one another
2. The chain of command in a corporation
3. A network of all entities involved in producing and delivering a product
4. The total stock of a product in a market

Question ID : **630680460238**
Option 1 ID : **6306801797398**
Option 2 ID : **6306801797399**
Option 3 ID : **6306801797400**
Option 4 ID : **6306801797401**
Status : **Answered**
Chosen Option : **3**

Q.43 Which of the following institutions is referred to as 'lender of last resort'?

Ans
1. NABARD
2. SBI
3. RBI
4. SEBI

Question ID : **630680402075**
Option 1 ID : **6306801567992**
Option 2 ID : **6306801567993**
Option 3 ID : **6306801567994**
Option 4 ID : **6306801567995**
Status : **Answered**
Chosen Option : **3**

Q.44 The National Awards to Teachers were first instituted in _____.

Ans
1. 1958
2. 1972
3. 1947
4. 1964

Question ID : **630680394645**
Option 1 ID : **6306801538867**
Option 2 ID : **6306801538869**
Option 3 ID : **6306801538866**
Option 4 ID : **6306801538868**
Status : **Not Answered**
Chosen Option : **--**

Q.45 The '_____ Devi Narmade' scheme has been undertaken by the government of Madhya Pradesh for the conservation of River Narmada.

Ans
1. Namami
2. Pavitra
3. Jal
4. Mata

Question ID : **630680510966**
Option 1 ID : **6306801996996**
Option 2 ID : **6306801996997**
Option 3 ID : **6306801996995**
Option 4 ID : **6306801996994**
Status : **Not Answered**
Chosen Option : **--**

Adda247 GET IT ON Google Play

Q.46 The Amrit Bharat Station Scheme launched in 2023 envisages to take-up _____ stations for upgradation/modernisation over the Indian Railway.

Ans
1. 1108 ✗
2. 1234 ✗
3. 1309 ✓
4. 1405 ✗

Question ID : **630680455410**
Option 1 ID : **6306801778554**
Option 2 ID : **6306801778555**
Option 3 ID : **6306801778556**
Option 4 ID : **6306801778557**
Status : **Not Answered**
Chosen Option : **--**

Q.47 In December 1885, _____delegates from various parts of India established the Indian National Congress.

Ans
1. 43 ✗
2. 57 ✗
3. 61 ✗
4. 72 ✓

Question ID : **630680572364**
Option 1 ID : **6306802238296**
Option 2 ID : **6306802238297**
Option 3 ID : **6306802238298**
Option 4 ID : **6306802238299**
Status : **Not Answered**
Chosen Option : **--**

Q.48 The SI unit of which fundamental physical quantity is named in the honour of Charles Augustin Coulomb?

Ans
1. Electric field ✗
2. Electric current density ✗
3. Electric power ✗
4. Electric charge ✓

Question ID : **630680402060**
Option 1 ID : **6306801567940**
Option 2 ID : **6306801567941**
Option 3 ID : **6306801567939**
Option 4 ID : **6306801567938**
Status : **Answered**
Chosen Option : **4**

Adda247 GET IT ON Google Play

Q.49 Which of the following is NOT a part of the Directive Principles of State Policy of the Constitution of India?

Ans
✗ 1. Protection and improvement of environment and safeguarding of forests and wildlife
✗ 2. Protection of monuments and places and objects of national importance
✗ 3. Provision for early childhood care and education to children below the age of six years
✓ 4. Provision for protection of minority regions in Rajasthan

Question ID : **630680568380**
Option 1 ID : **6306802222329**
Option 2 ID : **6306802222330**
Option 3 ID : **6306802222331**
Option 4 ID : **6306802222332**
Status : **Not Answered**
Chosen Option : **--**

Q.50 The Greek letter 'Omega' is used to represent which physical quantity in the International System of Units (SI)?

Ans
✗ 1. Electrical conductance
✗ 2. Electric displacement field
✗ 3. Electric potential difference
✓ 4. Electric resistance

Question ID : **630680402071**
Option 1 ID : **6306801567977**
Option 2 ID : **6306801567979**
Option 3 ID : **6306801567978**
Option 4 ID : **6306801567976**
Status : **Answered**
Chosen Option : **4**

Section : **General Engineering Civil and Structural**

Q.1 A downward pointing equilateral triangle, having a red border and a white background is a:

Ans
✓ 1. give way sign
✗ 2. warning sign
✗ 3. danger sign
✗ 4. stop sign

Question ID : **630680509076**
Option 1 ID : **6306801989601**
Option 2 ID : **6306801989599**
Option 3 ID : **6306801989602**
Option 4 ID : **6306801989600**
Status : **Answered**
Chosen Option : **1**

Adda247 GET IT ON Google Play

Q.2 **A T-section is designated by ISNT 150 @ 223.7 N/m. What are the meanings of 150 and 223.7?**

Ans
✗ 1. It is 150 mm thick and the self-weight is 223.7 kg per metre length.
✗ 2. It is 150 mm deep and the self-weight is 223.7 kg per metre length.
✓ 3. It is 150 mm deep and the self-weight is 223.7 N per metre length.
✗ 4. It is 150 mm thick and the self-weight is 223.7 N per metre length.

Question ID : **630680509643**
Option 1 ID : **6306801991780**
Option 2 ID : **6306801991777**
Option 3 ID : **6306801991778**
Option 4 ID : **6306801991779**
Status : **Answered**
Chosen Option : **4**

Q.3 **The following observation was made for a construction project where RL of the bench mark (BM) at Point A (bottom of a lintel) was 101.50 m.**
The staff reading (inverted) on BM was 2.25 m and the reading at Point B on ground before the instrument was shifted was 1.05 m. After the change point, the staff reading to Point B measured 1.35 m. If the last reading was taken at the bottom of a canopy (Point C) with staff inverted was 4.100 m, RL of Point C was _____.

Ans
✗ 1. 102.65 m
✗ 2. 102.30 m
✓ 3. 103.65 m
✗ 4. 103.30 m

Question ID : **630680506210**
Option 1 ID : **6306801978358**
Option 2 ID : **6306801978359**
Option 3 ID : **6306801978360**
Option 4 ID : **6306801978357**
Status : **Not Answered**
Chosen Option : **--**

Q.4 **Which characteristic of fine aggregates indicates their ability to retain water and affects the workability of concrete or mortar mix?**

Ans
✗ 1. Particle size distribution
✓ 2. Water absorption
✗ 3. Fineness modulus
✗ 4. Specific gravity

Question ID : **630680357663**
Option 1 ID : **6306801392643**
Option 2 ID : **6306801392644**
Option 3 ID : **6306801392642**
Option 4 ID : **6306801392641**
Status : **Answered**
Chosen Option : **2**

Adda247 GET IT ON Google Play

Q.5 **Which of the following statements are correct with respect to grain size distribution curve?**
I: The grain size distribution curve, having a horizontal line (parallel to x-axis) for some distance, shows poorly graded soil.
II: The grain size distribution curve, having a horizontal line (parallel to x-axis) for some distance, shows gap graded soil.
III: If the value of Cu (coefficient of uniformity) is large, it shows the presence of wide range of size of particles.
IV: If the value of Cu (coefficient of uniformity) is large, it shows the presence of narrow range of size of particles.

Ans
✗ 1. II and IV
✗ 2. I and III
✗ 3. I and IV
✓ 4. II and III

Question ID : **630680504532**
Option 1 ID : **6306801971692**
Option 2 ID : **6306801971689**
Option 3 ID : **6306801971690**
Option 4 ID : **6306801971691**
Status : **Not Answered**
Chosen Option : **--**

Q.6 **Which of the following sewer sections has the least perimeter for a given cross-sectional area?**

Ans
✗ 1. Rectangular sewer
✗ 2. Egg-shaped sewer
✗ 3. Parabolic sewer
✓ 4. Circular sewer

Question ID : **630680509479**
Option 1 ID : **6306801991186**
Option 2 ID : **6306801991188**
Option 3 ID : **6306801991187**
Option 4 ID : **6306801991185**
Status : **Not Answered**
Chosen Option : **--**

Q.7 **What is the meaning of a signal 'Left arm extended' given by a surveyor?**

Ans
✓ 1. Continue to move towards your left
✗ 2. Move considerably towards your left
✗ 3. Plumb the rod towards your left
✗ 4. Move slowly towards your left

Question ID : **630680163142**
Option 1 ID : **630680631793**
Option 2 ID : **630680631794**
Option 3 ID : **630680631795**
Option 4 ID : **630680631792**
Status : **Answered**
Chosen Option : **4**

Q.8 Which of the following defects in timber occurs due to the faulty method of seasoning of timber?

Ans
1. Burl
2. Wet rot
3. Shakes
4. Honeycombing

Question ID : **630680509685**
Option 1 ID : **6306801991946**
Option 2 ID : **6306801991947**
Option 3 ID : **6306801991948**
Option 4 ID : **6306801991945**
Status : **Answered**
Chosen Option : **4**

Q.9

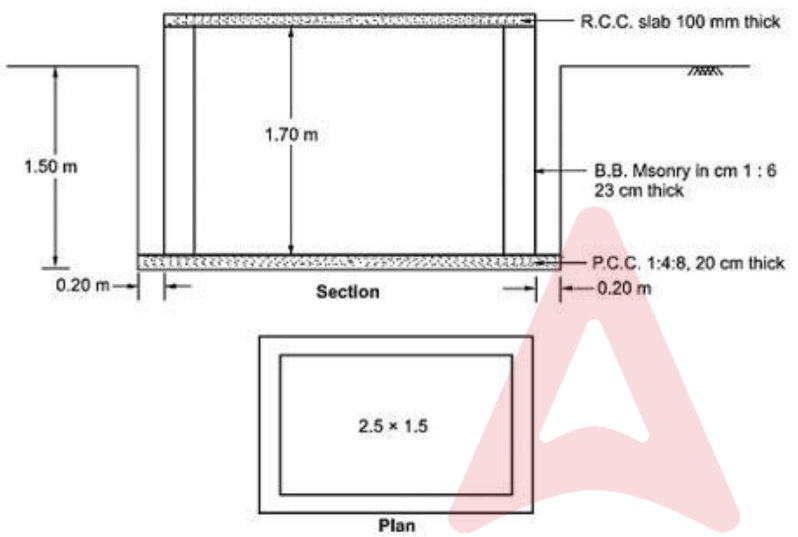

Calculate the quantity of excavation of foundation for the given water tank.

Ans
1. $1.36 \times 4.36 \times 1.5\ m^3$
2. $3.36 \times 2.36 \times 1.5\ m^3$
3. $2.36 \times 5.36 \times 1.5\ m^3$
4. $4.36 \times 2.36 \times 1.5\ m^3$

Question ID : **630680339570**
Option 1 ID : **6306801320803**
Option 2 ID : **6306801320801**
Option 3 ID : **6306801320804**
Option 4 ID : **6306801320802**
Status : **Not Answered**
Chosen Option : **--**

Adda247 GET IT ON Google Play

Q.10 Which of the following operation is meant for manual or automatic process by which air present in a centrifugal pump and its suction line is removed by filling liquid.

Ans
✗ 1. starting of the electric motor
✗ 2. closure of the delivery valve
✗ 3. the lubrication
✓ 4. closure of the suction valve

Question ID : **630680206154**
Option 1 ID : **630680799417**
Option 2 ID : **630680799416**
Option 3 ID : **630680799418**
Option 4 ID : **630680799415**
Status : **Answered**
Chosen Option : **1**

Q.11 What is potential head?

Ans
✗ 1. Kinetic energy per unit weight of fluid particle
✓ 2. Potential energy per unit weight of fluid particle
✗ 3. Potential energy per unit mass of fluid particle
✗ 4. Pressure energy per unit weight of fluid particle

Question ID : **630680506971**
Option 1 ID : **6306801981390**
Option 2 ID : **6306801981391**
Option 3 ID : **6306801981392**
Option 4 ID : **6306801981389**
Status : **Not Answered**
Chosen Option : **--**

Q.12 Which of the following is a requirement for thermal insulation in materials?

Ans
✗ 1. High temperature resistance
✓ 2. Low thermal conductivity
✗ 3. High permeability
✗ 4. Low density

Question ID : **630680198726**
Option 1 ID : **630680770864**
Option 2 ID : **630680770865**
Option 3 ID : **630680770866**
Option 4 ID : **630680770863**
Status : **Answered**
Chosen Option : **1**

Q.13 Which of the following precaution is generally followed in cold weather concreting and not in hot weather concreting?

Ans
✗ 1. Covering the finished concrete surface by impermeable sheet
✗ 2. Sprinkling of formwork with cooled water
✓ 3. Use of an air-entraining agent
✗ 4. Cooling of aggregates

Question ID : **630680503283**
Option 1 ID : **6306801966719**
Option 2 ID : **6306801966718**
Option 3 ID : **6306801966720**
Option 4 ID : **6306801966717**
Status : **Answered**
Chosen Option : **1**

Adda247 GET IT ON Google Play

Q.14 In a barometer, air is trapped in the space labelled 'A above the mercury level in the tube of the barometer, which measures 730 mmHg. If the atmospheric pressure is 750 mmHg, then the pressure of the trapped air is:

Ans
✔ 1. 20 mmHg
✘ 2. 730 mmHg
✘ 3. 750 mmHg
✘ 4. 745 mmHg

Question ID : **630680506948**
Option 1 ID : **6306801981298**
Option 2 ID : **6306801981297**
Option 3 ID : **6306801981300**
Option 4 ID : **6306801981299**
Status : **Answered**
Chosen Option : **4**

Q.15 Which of the following is NOT a bio-pesticide that helps in reducing soil pollution?

Ans
✘ 1. Azadirachta indica
✘ 2. Bacillus thuringiensis
✘ 3. Trichogramma
✔ 4. Endosulphan

Question ID : **630680509504**
Option 1 ID : **6306801991286**
Option 2 ID : **6306801991285**
Option 3 ID : **6306801991287**
Option 4 ID : **6306801991288**
Status : **Not Answered**
Chosen Option : **--**

Q.16 The modulus of elasticity of a material is:

Ans
✘ 1. not referred to as Young's modulus
✔ 2. only defined in the linearly elastic region
✘ 3. having the same unit as that of strain
✘ 4. equal to the slope of the strain–stress curve

Question ID : **630680509117**
Option 1 ID : **6306801989766**
Option 2 ID : **6306801989763**
Option 3 ID : **6306801989765**
Option 4 ID : **6306801989764**
Status : **Answered**
Chosen Option : **4**

Adda247 GET IT ON Google Play

Q.17 **Estimate the earthwork quantity by traphezoidal formula method, for the construction of an approach road, whose length is 500m, base width of embankment =10m, height of embankment=70 cm and side slope = 1H:2V.**

Ans
✗ 1. 5000 cu. m
✗ 2. 4500 cu. m
✗ 3. 2500 cu. m
✓ 4. 3377.5 cu. m

Question ID : **630680504084**
Option 1 ID : **6306801969899**
Option 2 ID : **6306801969900**
Option 3 ID : **6306801969897**
Option 4 ID : **6306801969898**
Status : **Not Answered**
Chosen Option : **--**

Q.18 **A road embankment with cross-sectional area of 100 m^2 is constructed with an average gradient of 1 in 50 from contour 200 m to 250 m. Find the volume of the earth work.**

Ans
✗ 1. 5000 m^3
✓ 2. 250000 m^3
✗ 3. 22500 m^3
✗ 4. 1250000 m^3

Question ID : **630680506242**
Option 1 ID : **6306801978485**
Option 2 ID : **6306801978486**
Option 3 ID : **6306801978488**
Option 4 ID : **6306801978487**
Status : **Not Answered**
Chosen Option : **--**

Q.19

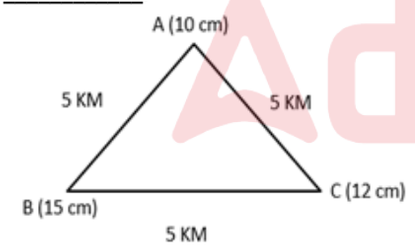

The figure below represents a catchment area with the precipitations observed in a year. The mean precipitation calculated by using the Thiessen polygon method is _____.

Ans
✗ 1. 14.46 cm
✗ 2. 13.45 cm
✓ 3. 12.33 cm
✗ 4. 11.28 cm

Question ID : **630680504301**
Option 1 ID : **6306801970767**
Option 2 ID : **6306801970765**
Option 3 ID : **6306801970766**
Option 4 ID : **6306801970768**
Status : **Not Answered**
Chosen Option : **--**

Adda247 GET IT ON Google Play

Q.20 Hazard markers should reflect _____ light, visible at least from a distance of about _____.

Ans
1. yellow; 500 m
2. red; 150 m
3. red; 500 m
4. yellow; 150 m ✔

Question ID : **630680509069**
Option 1 ID : **6306801989574**
Option 2 ID : **6306801989571**
Option 3 ID : **6306801989573**
Option 4 ID : **6306801989572**
Status : **Not Answered**
Chosen Option : **--**

Q.21 Select the correct statement while designing a singly reinforced beam in the limit state method.

Ans
1. Only over reinforced beams are designed.
2. Under reinforced beams have brittle failure.
3. A designer may have multiple solutions. ✔
4. Under reinforced beams have minimum cross section area.

Question ID : **630680509664**
Option 1 ID : **6306801991862**
Option 2 ID : **6306801991864**
Option 3 ID : **6306801991861**
Option 4 ID : **6306801991863**
Status : **Not Answered**
Chosen Option : **--**

Q.22 During construction of roads, a feature that facilitates drainage of the pavement laterally is called _____.

Ans
1. camber ✔
2. shoulder
3. median
4. kerbs

Question ID : **630680198262**
Option 1 ID : **630680769222**
Option 2 ID : **630680769220**
Option 3 ID : **630680769221**
Option 4 ID : **630680769219**
Status : **Answered**
Chosen Option : **1**

Adda247 GET IT ON Google Play

Q.23 Which of the following methods is/are used for disposal of the municipal solid waste?
I: Sanitary landfilling
II: Shredding or pulverisation
III: Barging out into the sea

Ans
✗ 1. Only II
✓ 2. All of I, II and III
✗ 3. Only I
✗ 4. Only I and II

Question ID : **630680509492**
Option 1 ID : **6306801991239**
Option 2 ID : **6306801991240**
Option 3 ID : **6306801991237**
Option 4 ID : **6306801991238**
Status : **Answered**
Chosen Option : **3**

Q.24 The upper limit on percentage longitudinal reinforcement in an RCC column has been kept in mind to serve which of the given option?

Ans
✗ 1. To stop buckling of the column
✗ 2. To limit the size of the column
✗ 3. To limit the ductility of the column
✓ 4. To cater easy placement and compaction of concrete in the column

Question ID : **630680509655**
Option 1 ID : **6306801991828**
Option 2 ID : **6306801991825**
Option 3 ID : **6306801991826**
Option 4 ID : **6306801991827**
Status : **Answered**
Chosen Option : **3**

Q.25 Match the following.

Type of Water Pollution	Agent
I. Physical pollution	A. Sewage
II. Chemical pollution	B. Chromium
III. Bacteriological pollution	C. Fungi

Ans
✗ 1. I-B, II-C, III-A
✗ 2. I-A, II-C, III-B
✓ 3. I-A, II-B, III-C
✗ 4. I-B, II-A, III-C

Question ID : **630680509498**
Option 1 ID : **6306801991264**
Option 2 ID : **6306801991262**
Option 3 ID : **6306801991261**
Option 4 ID : **6306801991263**
Status : **Answered**
Chosen Option : **3**

Adda247 GET IT ON Google Play

Q.26 Which of the following municipal solid wastes CANNOT be recycled?

Ans
✗ 1. Plastics
✓ 2. Fruit peelings
✗ 3. Glasses
✗ 4. Papers

Question ID : **630680509515**
Option 1 ID : **6306801991331**
Option 2 ID : **6306801991329**
Option 3 ID : **6306801991332**
Option 4 ID : **6306801991330**
Status : **Answered**
Chosen Option : **1**

Q.27 Which of the following factors is NOT considered while preparing a detailed estimate?

Ans
✗ 1. Specifications for different items of work
✓ 2. Departmental charges
✗ 3. Transportation of materials
✗ 4. Quantity of the materials

Question ID : **630680504073**
Option 1 ID : **6306801969855**
Option 2 ID : **6306801969853**
Option 3 ID : **6306801969856**
Option 4 ID : **6306801969854**
Status : **Answered**
Chosen Option : **2**

Q.28 Select the option that is appropriate regarding the following two statements labelled Assertion and Reason.
Assertion: Rivers that flow through catchment areas having steep slopes carry a lot of sediment.
Reason: Steep slopes lead to high velocity of the flow, which causes more erosion of the surface soil.

Ans
✗ 1. Both Assertion and Reason are false.
✗ 2. Assertion is true, but Reason is false.
✗ 3. Both Assertion and Reason are true, but Reason is not the correct explanation of Assertion.
✓ 4. Both Assertion and Reason are true and Reason is the correct explanation of Assertion.

Question ID : **630680504335**
Option 1 ID : **6306801970904**
Option 2 ID : **6306801970903**
Option 3 ID : **6306801970902**
Option 4 ID : **6306801970901**
Status : **Answered**
Chosen Option : **4**

Adda247 GET IT ON Google Play

Q.29 In the context of vehicular characteristics and efficiency of brakes, braking distance is:

Ans
✔ 1. inversely proportional to design coefficient of friction
✘ 2. directly proportional to design coefficient of friction
✘ 3. inversely proportional to speed of vehicle
✘ 4. directly proportional to speed of vehicle

Question ID : **630680377343**
Option 1 ID : **6306801470436**
Option 2 ID : **6306801470435**
Option 3 ID : **6306801470437**
Option 4 ID : **6306801470438**
Status : **Answered**
Chosen Option : **4**

Q.30 Identify whether the following statements about sanitary landfill are true or false.
Statement I: There is continuous evolution of foul gases near the fill side.
Statement II: During rainy season, leachate may come out of the dump.
Statement III: The method requires further treatments for completion.

Ans
✘ 1. Statement I is true, but Statements II and III are false
✔ 2. Statements I and II are true, but Statement III is false
✘ 3. Statements I and II are false and Statement III is true
✘ 4. Statements I and III are true, but Statement II is false

Question ID : **630680509488**
Option 1 ID : **6306801991222**
Option 2 ID : **6306801991221**
Option 3 ID : **6306801991223**
Option 4 ID : **6306801991224**
Status : **Not Answered**
Chosen Option : **--**

Q.31 The prestressed concrete pavements for highways can be built without joints in continuous length up to how many metres?

Ans
✘ 1. 45 metres
✘ 2. 60 metres
✘ 3. 90 metres
✔ 4. 120 metres

Question ID : **630680509456**
Option 1 ID : **6306801991096**
Option 2 ID : **6306801991093**
Option 3 ID : **6306801991095**
Option 4 ID : **6306801991094**
Status : **Not Answered**
Chosen Option : **--**

Adda247 GET IT ON Google Play

Q.32 The velocity components of a two-dimensional plane motion of a fluid with constant density are $u = 2x - x^2y$ and $v = xy^2 - 2y$. Which of the following is the correct statement?

Ans
1. The fluid is compressible and flow is steady.
2. The fluid is incompressible and flow is unsteady.
3. The fluid is compressible and flow is unsteady.
4. The fluid is incompressible and flow is steady. ✔

Question ID : **630680506969**
Option 1 ID : **6306801981383**
Option 2 ID : **6306801981382**
Option 3 ID : **6306801981384**
Option 4 ID : **6306801981381**
Status : **Not Answered**
Chosen Option : **--**

Q.33 As per IS 456:2000, the maximum compressive strain at highly compressed fiber in RCC column subjected to bending and axial compression is given by: (Consider no tension in the section).

Ans
1. 0.0035 − 0.75 × (strain at the least compressed extreme fiber) ✔
2. 0.0035 + 0.75 × (strain at the least compressed extreme fiber)
3. 0.002 + 0.75 × (strain at the least compressed extreme fiber)
4. 0.002 − 0.75 × (strain at the least compressed extreme fiber)

Question ID : **630680509666**
Option 1 ID : **6306801991870**
Option 2 ID : **6306801991869**
Option 3 ID : **6306801991871**
Option 4 ID : **6306801991872**
Status : **Not Answered**
Chosen Option : **--**

Q.34 Continuity equation used for fluid flowing through pipes is based on principle of _____

Ans
1. Conservation of energy
2. Conservation of momentum
3. Conservation of energy and momentum
4. Conservation of mass ✔

Question ID : **630680506970**
Option 1 ID : **6306801981385**
Option 2 ID : **6306801981386**
Option 3 ID : **6306801981388**
Option 4 ID : **6306801981387**
Status : **Answered**
Chosen Option : **3**

Adda247 GET IT ON Google Play

Q.35 Net positive suction head(NPSH), which plays an important role in the proper selection of pumps is given by _____

Ans
✗ 1. the ratio of Suction head and the liquids vapor head
✗ 2. the sum of Suction head and the liquids vapor head
✗ 3. the product of Suction head and the liquids vapor head
✓ 4. the difference between Suction head and the liquids vapor head

Question ID : **630680506957**
Option 1 ID : **6306801981335**
Option 2 ID : **6306801981334**
Option 3 ID : **6306801981336**
Option 4 ID : **6306801981333**
Status : **Not Answered**
Chosen Option : **--**

Q.36 Which of the following is a limitation of lightweight concrete when compared to conventional type concrete?

Ans
✗ 1. Reduced density
✓ 2. Increased permeability
✗ 3. Enhanced thermal property
✗ 4. Higher fire resistance

Question ID : **630680340572**
Option 1 ID : **6306801324729**
Option 2 ID : **6306801324731**
Option 3 ID : **6306801324732**
Option 4 ID : **6306801324730**
Status : **Not Answered**
Chosen Option : **--**

Q.37 The waste from printers, scanners, refrigerators, etc. is called _____.

Ans
✗ 1. electrical waste
✗ 2. industrial waste
✓ 3. e-waste
✗ 4. municipal waste

Question ID : **630680509487**
Option 1 ID : **6306801991219**
Option 2 ID : **6306801991218**
Option 3 ID : **6306801991217**
Option 4 ID : **6306801991220**
Status : **Answered**
Chosen Option : **3**

Q.38 What amount of principle reinforcement materials is used in pultrusion process?

Ans
✓ 1. 40% – 70%
✗ 2. 22% – 38%
✗ 3. 85% – 92%
✗ 4. 5% – 22%

Question ID : **630680198721**
Option 1 ID : **630680770845**
Option 2 ID : **630680770844**
Option 3 ID : **630680770846**
Option 4 ID : **630680770843**
Status : **Not Answered**
Chosen Option : **--**

Adda247 GET IT ON Google Play

Q.39 A cantilever beam AB of length 'l' is subjected to a downward load 'P' at its free end and an upward load 'P' at a distance of 'x' from the free end. The shear force will be _____.

Ans
✗ 1. equal to 2P, only at the free end
✗ 2. equal to 2P, between the two point loads
✗ 3. equal to P/2, only at the free end
✓ 4. equal to P, between the two point loads

Question ID : **630680338732**
Option 1 ID : **6306801317582**
Option 2 ID : **6306801317584**
Option 3 ID : **6306801317581**
Option 4 ID : **6306801317583**
Status : **Answered**
Chosen Option : **3**

Q.40 As per IS 456 :2000, the permissible limit for inorganic solids present in water that is used for construction activities is ____

Ans
✓ 1. 3000 mg/l
✗ 2. 1100 mg/l
✗ 3. 2400 mg/l
✗ 4. 150 mg/l

Question ID : **630680199420**
Option 1 ID : **630680773322**
Option 2 ID : **630680773320**
Option 3 ID : **630680773321**
Option 4 ID : **630680773319**
Status : **Answered**
Chosen Option : **3**

Q.41 In which type of the finish is the booster or chisel used to make non-continuous parallel marks on the stone surface? These marks may be horizontal, inclined, or vertical.

Ans
✓ 1. Dragged or combed finish
✗ 2. Rubbed finish
✗ 3. Hammer dressed finish
✗ 4. Furrowed finish dressing of stones

Question ID : **630680509689**
Option 1 ID : **6306801991963**
Option 2 ID : **6306801991961**
Option 3 ID : **6306801991964**
Option 4 ID : **6306801991962**
Status : **Answered**
Chosen Option : **1**

Adda247 GET IT ON Google Play

Q.42 Automatic rain gauges are in the form of a pen mounted on a clock-driven chart and can give a permanent, automatic rainfall record. Which of the following is an example of automatic rain gauge?

Ans
✗ 1. Hydrometer
✓ 2. Float type rain gauge
✗ 3. Hygrometer
✗ 4. Symon's rain gauge

Question ID : **630680504285**
Option 1 ID : **6306801970703**
Option 2 ID : **6306801970702**
Option 3 ID : **6306801970704**
Option 4 ID : **6306801970701**
Status : **Answered**
Chosen Option : **4**

Q.43 Absolute pressure is equal to:

Ans
✗ 1. Gauge pressure – Atmospheric pressure
✓ 2. Gauge pressure + Atmospheric pressure
✗ 3. Atmospheric pressure – Gauge pressure
✗ 4. Atmospheric pressure × Gauge pressure

Question ID : **630680506949**
Option 1 ID : **6306801981301**
Option 2 ID : **6306801981303**
Option 3 ID : **6306801981302**
Option 4 ID : **6306801981304**
Status : **Answered**
Chosen Option : **3**

Q.44 Which of the following factors contribute(s) to reducing soil pollution?
I: Treating the water courses (drainage line treatment)
II: Gabion structure
III: Use of microbial pesticides

Ans
✓ 1. All of I, II and III
✗ 2. Only I and III
✗ 3. Only I
✗ 4. Only I and II

Question ID : **630680509505**
Option 1 ID : **6306801991292**
Option 2 ID : **6306801991291**
Option 3 ID : **6306801991289**
Option 4 ID : **6306801991290**
Status : **Not Answered**
Chosen Option : **--**

Adda247 GET IT ON Google Play

Q.45 What is the application of geotechnical engineering in highway pavement design ?

Ans
✗ 1. Determination of traffic load
✓ 2. Designing the thickness of flexible pavements
✗ 3. Designing of the footing for rigid pavements
✗ 4. Analysis of stability of the camber slope

Question ID : **630680181873**
Option 1 ID : **630680704727**
Option 2 ID : **630680704726**
Option 3 ID : **630680704728**
Option 4 ID : **630680704729**
Status : **Not Answered**
Chosen Option : **--**

Q.46 The elements included in the road margins are:

Ans
✗ 1. footpath, shoulder, median, frontage road
✗ 2. frontage road, shoulder, median, kerbs
✗ 3. embankment slope, driveway, carriageway, median
✓ 4. frontage road, parking lane, footpath, drive way

Question ID : **630680509452**
Option 1 ID : **6306801991079**
Option 2 ID : **6306801991077**
Option 3 ID : **6306801991078**
Option 4 ID : **6306801991080**
Status : **Answered**
Chosen Option : **3**

Q.47 _____is that branch of science which deals with behaviour of the fluids(liquids or gases) at rest as well as in motion.

Ans
✗ 1. Hydrokinematics
✓ 2. Fluid mechanics
✗ 3. Hydrostatics
✗ 4. Hydrokinetics

Question ID : **630680206165**
Option 1 ID : **630680799461**
Option 2 ID : **630680799459**
Option 3 ID : **630680799460**
Option 4 ID : **630680799462**
Status : **Answered**
Chosen Option : **2**

Q.48 What is the primary factor that governs the shear strength of sands?

Ans
✗ 1. Pore pressure
✗ 2. Cohesion
✗ 3. Void ratio
✓ 4. Friction angle

Question ID : **630680375892**
Option 1 ID : **6306801464641**
Option 2 ID : **6306801464639**
Option 3 ID : **6306801464642**
Option 4 ID : **6306801464640**
Status : **Answered**
Chosen Option : **3**

Adda247 GET IT ON Google Play

Q.49 Which types of trees grow inwards and fibrous mass is seen in their longitudinal sections?

Ans
✔ 1. Endogenous trees
✘ 2. Deciduous
✘ 3. Exogenous trees
✘ 4. Conifers

Question ID : **630680509696**
Option 1 ID : **6306801991989**
Option 2 ID : **6306801991992**
Option 3 ID : **6306801991990**
Option 4 ID : **6306801991991**
Status : **Answered**
Chosen Option : **2**

Q.50 The passive earth pressure for a soil is ----------

Ans
✘ 1. equal to earth pressure at rest
✘ 2. equal to active earth pressure
✔ 3. always greater than active earth pressure
✘ 4. always less than the earth pressure at rest

Question ID : **630680504546**
Option 1 ID : **6306801971747**
Option 2 ID : **6306801971746**
Option 3 ID : **6306801971745**
Option 4 ID : **6306801971748**
Status : **Not Answered**
Chosen Option : **--**

Q.51 Calculate the effective length of a steel column of length 3 m that is effectively held in position at both ends and restrained in rotation at one end?

Ans
✘ 1. 1 m
✔ 2. 2.4 m
✘ 3. 3.4 m
✘ 4. 1.4 m

Question ID : **630680377316**
Option 1 ID : **6306801470330**
Option 2 ID : **6306801470327**
Option 3 ID : **6306801470329**
Option 4 ID : **6306801470328**
Status : **Not Answered**
Chosen Option : **--**

Q.52 The temperature at which vitrification of low melting clay bricks occurs at a temperature of_____.

Ans
✘ 1. 300°C-500°C
✘ 2. 600°C-800°C
✔ 3. 900°C-1100°C
✘ 4. 1200°C-1400°C

Question ID : **630680357636**
Option 1 ID : **6306801392533**
Option 2 ID : **6306801392534**
Option 3 ID : **6306801392535**
Option 4 ID : **6306801392536**
Status : **Not Answered**
Chosen Option : **--**

Adda247 GET IT ON Google Play

Q.53 Which of the following is NOT a reason for minor head loss in pipe flow?

Ans
✗ 1. loss due to a bend in the pipe
✗ 2. loss due to an exit of the pipe
✗ 3. loss due to an entrance of the pipe
✓ 4. loss due to friction

Question ID : **630680506976**
Option 1 ID : **6306801981410**
Option 2 ID : **6306801981409**
Option 3 ID : **6306801981412**
Option 4 ID : **6306801981411**
Status : **Answered**
Chosen Option : **2**

Q.54 The material supported by a retaining wall kept above the horizontal plane at the elevation of the top of the retaining wall is known as:

Ans
✗ 1. debris
✓ 2. surcharge
✗ 3. infill
✗ 4. backfill

Question ID : **630680509654**
Option 1 ID : **6306801991823**
Option 2 ID : **6306801991824**
Option 3 ID : **6306801991821**
Option 4 ID : **6306801991822**
Status : **Answered**
Chosen Option : **2**

Q.55 As per IS 456 : 2000, the limiting value for neutral axis depth measured from extreme fibre of a singly reinforced RCC beam with rectangular cross section is___. Consider the grade of steel as Fe-500 and 'd' is effective depth of beam section.

Ans
✗ 1. 0.53 d
✗ 2. 0.46 d
✗ 3. 0.44 d
✓ 4. 0.48 d

Question ID : **630680377295**
Option 1 ID : **6306801470245**
Option 2 ID : **6306801470243**
Option 3 ID : **6306801470246**
Option 4 ID : **6306801470244**
Status : **Not Answered**
Chosen Option : **--**

Adda247 GET IT ON Google Play

Q.56 When the staff reading increases between two consecutive points, the difference between the readings shall be recorded in ____column in case of levelling by rise and fall method.

Ans
✔ 1. Fall
✘ 2. Rise
✘ 3. R.L.
✘ 4. H.I.

Question ID : **630680506240**
Option 1 ID : **6306801978478**
Option 2 ID : **6306801978477**
Option 3 ID : **6306801978479**
Option 4 ID : **6306801978480**
Status : **Answered**
Chosen Option : **3**

Q.57 The value of dynamic gauge (G) used to calculate the super elevation is ____ for broad gauge railway tracks.

Ans
✘ 1. 1550 mm
✘ 2. 1900 mm
✘ 3. 1650 mm
✔ 4. 1750 mm

Question ID : **630680191634**
Option 1 ID : **630680743157**
Option 2 ID : **630680743160**
Option 3 ID : **630680743159**
Option 4 ID : **630680743158**
Status : **Not Answered**
Chosen Option : **--**

Q.58 Select the option that is appropriate regarding the following two statements labelled Assertion and Reason.
Assertion: In urban areas, roofing on built-up areas, concrete and asphalts surfaces are major factors that inhibit infiltration and surface retention.
Reason: The presence of pervious surface areas decreases infiltration and initial losses and leads to consequent increase in the effective rainfall.

Ans
✘ 1. Both Assertion and Reason are false.
✔ 2. Assertion is true, but Reason is false.
✘ 3. Both Assertion and Reason are true, but Reason is not the correct explanation of Assertion.
✘ 4. Both Assertion and Reason are true and Reason is the correct explanation of Assertion.

Question ID : **630680504298**
Option 1 ID : **6306801970756**
Option 2 ID : **6306801970755**
Option 3 ID : **6306801970754**
Option 4 ID : **6306801970753**
Status : **Not Answered**
Chosen Option : **--**

Adda247 GET IT ON Google Play

Q.59 Match the following.

Bin Colour	Type of Biomedical Waste
I. Yellow	A. To be incinerated
II. Red	B. To be autoclaved
III. Black	C. For burial

Ans
1. I-B, II-A, III-C
2. I-B, II-C, III-A
3. I-A, II-B, III-C
4. I-A, II-C, III-B

Question ID : **630680509463**
Option 1 ID : **6306801991123**
Option 2 ID : **6306801991124**
Option 3 ID : **6306801991121**
Option 4 ID : **6306801991122**
Status : **Not Answered**
Chosen Option : **--**

Q.60 As per Kennedy's theory, the ratio of the mean velocity 'V' to the critical velocity 'VO' is known as the critical velocity ratio. It is denoted by 'm'. If m > 1, _____ will occur.

Ans
1. scouring
2. silting
3. neither scouring nor silting
4. both scouring and silting

Question ID : **630680504323**
Option 1 ID : **6306801970854**
Option 2 ID : **6306801970853**
Option 3 ID : **6306801970856**
Option 4 ID : **6306801970855**
Status : **Not Answered**
Chosen Option : **--**

Q.61 Which of the fallowing types of construction offers comparatively better earthquake resistance based on its structural action? Consider that the thickness and length of member to be constructed is constant for any of the following cases.

Ans
1. Brickwork with English bond
2. Reinforced brickwork
3. Size stone masonry
4. Random rubble stone masonry

Question ID : **630680326664**
Option 1 ID : **6306801270736**
Option 2 ID : **6306801270733**
Option 3 ID : **6306801270735**
Option 4 ID : **6306801270734**
Status : **Answered**
Chosen Option : **3**

Adda247 GET IT ON Google Play

Q.62 Under which of the following condition an element subjected to stresses is said to be in a state of triaxial stress?

Ans
✗ 1. When the shear stresses acting along three mutually perpendicular directions of the element
✗ 2. When the stress acting along only one axis of the element
✗ 3. When the normal stress along two mutually perpendicular direction and shear stress along third direction
✓ 4. When the principal stresses acting along three mutually perpendicular directions

Question ID : **630680509113**
Option 1 ID : **6306801989748**
Option 2 ID : **6306801989747**
Option 3 ID : **6306801989750**
Option 4 ID : **6306801989749**
Status : **Not Answered**
Chosen Option : **--**

Q.63 Which of the following is/are the correct reason(s) for closing errors in compass surveying at the time of traversing?
I. The end station of a traverse generally coincides exactly with its starting station.
II. There is no error in the magnetic bearing observation.
III. There is an error in the linear distance measurement.

Ans
✗ 1. Only I and II
✓ 2. OnlyIII
✗ 3. Only I and III
✗ 4. I, II and III

Question ID : **630680382429**
Option 1 ID : **6306801490631**
Option 2 ID : **6306801490634**
Option 3 ID : **6306801490632**
Option 4 ID : **6306801490633**
Status : **Not Answered**
Chosen Option : **--**

Q.64 Which of the following types of foundation is suitable for cohesive soil with high load bearing capacity and load can be distributed over a wide area compared to other foundation types?

Ans
✗ 1. Pier foundation
✗ 2. Strip foundation
✗ 3. Pile foundation
✓ 4. Raft foundation

Question ID : **630680357667**
Option 1 ID : **6306801392660**
Option 2 ID : **6306801392657**
Option 3 ID : **6306801392658**
Option 4 ID : **6306801392659**
Status : **Not Answered**
Chosen Option : **--**

Adda247 GET IT ON Google Play

Q.65 Which irrigation method has the highest irrigation efficiency?

Ans
✗ 1. Sprinkler irrigation
✓ 2. Drip irrigation
✗ 3. Furrow
✗ 4. Border strip irrigation

Question ID : **630680504356**
Option 1 ID : **6306801970985**
Option 2 ID : **6306801970986**
Option 3 ID : **6306801970988**
Option 4 ID : **6306801970987**
Status : **Answered**
Chosen Option : **2**

Q.66 A revised estimate should be accompanied by _____.

Ans
✗ 1. an administrative sanction
✓ 2. a comparative statement
✗ 3. an abstract of bill
✗ 4. a technical sanction

Question ID : **630680504125**
Option 1 ID : **6306801970063**
Option 2 ID : **6306801970061**
Option 3 ID : **6306801970064**
Option 4 ID : **6306801970062**
Status : **Answered**
Chosen Option : **1**

Q.67 Which property of timber makes it resistant to corrosion and rust?

Ans
✓ 1. Non-metallic composition
✗ 2. Low density
✗ 3. High moisture absorption
✗ 4. High strength

Question ID : **630680357671**
Option 1 ID : **6306801392675**
Option 2 ID : **6306801392673**
Option 3 ID : **6306801392676**
Option 4 ID : **6306801392674**
Status : **Answered**
Chosen Option : **1**

Q.68 An economical cross-section of an irrgation canal is formed partly in cutting and partly in filling, with the depth of cutting in canal cross-section equal to balancing depth. What does this indicate ?

Ans
✗ 1. Quantity of earthwork in filling = Two times the quantity of earthwork in cutting
✗ 2. Wetted perimeter of cutting portion of canal = Wetter perimeter of the filling portion of canal
✗ 3. Depth of earthwork cutting = Depth of earthwork in filling
✓ 4. Quanty of earthwork in cutting = Quantity of earthwork in filling

Question ID : **630680504111**
Option 1 ID : **6306801970008**
Option 2 ID : **6306801970007**
Option 3 ID : **6306801970005**
Option 4 ID : **6306801970006**
Status : **Not Answered**
Chosen Option : **--**

Adda247 GET IT ON Google Play

Q.69 **The soil has a liquid limit of 50% and plastic limit of 25%, respectively. If the volumetric shrinkages at the liquid limit and plastic limit are 50% and 30%, respectively, determine the dry volume of soil, if the volume at liquid limit is 1 ml.**

Ans
✗ 1. 0.234 ml
✗ 2. 0.895 ml
✓ 3. 0.667 ml
✗ 4. 0.485 ml

Question ID : **630680504528**
Option 1 ID : **6306801971676**
Option 2 ID : **6306801971675**
Option 3 ID : **6306801971673**
Option 4 ID : **6306801971674**
Status : **Not Answered**
Chosen Option : **--**

Q.70 **As per IS standards on method of measurement of building and civil engineering works, the dimensions have to be measured to the nearest _____.**

Ans
✗ 1. 0.1 m
✗ 2. 1.0 m
✗ 3. 0.001 m
✓ 4. 0.01 m

Question ID : **630680504134**
Option 1 ID : **6306801970097**
Option 2 ID : **6306801970098**
Option 3 ID : **6306801970100**
Option 4 ID : **6306801970099**
Status : **Not Answered**
Chosen Option : **--**

Q.71 **Select the option that is appropriate regarding the following two statements labelled Assertion and Reason.**
Assertion: Piping below the weir can be prevented by providing an impervious floor of sufficient length so that the path of percolation is increased and the exit gradient is decreased.
Reason: If the exit gradient is less than a certain critical value, the soil starts boiling and is washed away by percolating water.

Ans
✗ 1. Both Assertion and Reason are false.
✗ 2. Both Assertion and Reason are true and Reason is the correct explanation of Assertion.
✓ 3. Assertion is true, but Reason is false.
✗ 4. Both Assertion and Reason are true, but Reason is not the correct explanation of Assertion.

Question ID : **630680504320**
Option 1 ID : **6306801970844**
Option 2 ID : **6306801970841**
Option 3 ID : **6306801970843**
Option 4 ID : **6306801970842**
Status : **Not Answered**
Chosen Option : **--**

Adda247 GET IT ON Google Play

Q.72 If lining is provided to the canals, seepage loss of water can be controlled and ultimately it _____ the irrigated command area of the project.

Ans
✗ 1. decreases
✗ 2. neither increases nor reduces
✓ 3. increases
✗ 4. doesn't affect

Question ID : **630680504332**
Option 1 ID : **6306801970889**
Option 2 ID : **6306801970892**
Option 3 ID : **6306801970890**
Option 4 ID : **6306801970891**
Status : **Answered**
Chosen Option : **4**

Q.73 The part of the runoff that enters the stream immediately after the rainfall is called direct runoff. The total direct runoff is the sum of _____.

Ans
✗ 1. surface runoff, infiltration and evapotranspiration
✗ 2. rainfalls
✓ 3. surface runoff, prompt interflow and channel precipitation
✗ 4. overland flow and infiltration

Question ID : **630680504297**
Option 1 ID : **6306801970750**
Option 2 ID : **6306801970752**
Option 3 ID : **6306801970749**
Option 4 ID : **6306801970751**
Status : **Answered**
Chosen Option : **2**

Q.74 For a retaining wall, the Mohr circle radius for active earth pressure is _____ the Mohr circle radius for passive earth pressure.

Ans
✗ 1. equal to
✗ 2. More or less depending on the angle of internal friction of soil
✓ 3. less than
✗ 4. more than

Question ID : **630680504552**
Option 1 ID : **6306801971771**
Option 2 ID : **6306801971772**
Option 3 ID : **6306801971770**
Option 4 ID : **6306801971769**
Status : **Answered**
Chosen Option : **2**

Adda247 GET IT ON Google Play

Q.75 Following the cubical content method of estimate for buildings, the estimated cost of building is determined by multiplying the total cubical contents of the building and ..... (Assume specifications and construction similar to buildings in the locality)

Ans
✗ 1. area of the building
✗ 2. height of the building
✓ 3. local cubic rate
✗ 4. volume of the building

Question ID : **630680504107**
Option 1 ID : **6306801969989**
Option 2 ID : **6306801969992**
Option 3 ID : **6306801969990**
Option 4 ID : **6306801969991**
Status : **Answered**
Chosen Option : **1**

Q.76 As per IS 13311 (part 1), the natural frequency of transducers for a path length of more than 1500 mm is _____.

Ans
✗ 1. greater than or equal to 50 kHz
✓ 2. greater than or equal to 20 kHz
✗ 3. greater than or equal to 10 kHz
✗ 4. less than 5 kHz

Question ID : **630680381564**
Option 1 ID : **6306801487190**
Option 2 ID : **6306801487188**
Option 3 ID : **6306801487189**
Option 4 ID : **6306801487187**
Status : **Not Answered**
Chosen Option : **--**

Q.77 Which of the following is NOT a secondary treatment unit in wastewater treatment ?

Ans
✓ 1. Imhoff tank
✗ 2. aerated lagoon
✗ 3. trickling filter
✗ 4. aeration tank

Question ID : **630680370946**
Option 1 ID : **6306801445107**
Option 2 ID : **6306801445108**
Option 3 ID : **6306801445110**
Option 4 ID : **6306801445109**
Status : **Not Answered**
Chosen Option : **--**

Adda247 GET IT ON Google Play

Q.78 Which of the following is correct expression to compute design bending strength of a laterally unsupported beam?
Where f_{bd} =design bending compressive stress,
$\beta_b = Z_e/Z_p$, Z_e= Elastic section modulus and Z_p=Plastic section modulus

Ans
✗ 1. $M_d = Z_p f_{bd}$
✓ 2. $M_d = \beta_b Z_p f_{bd}$
✗ 3. $M_d = \beta_b f_{bd}/Z_p$
✗ 4. $M_d = \beta_b Z_p/f_{bd}$

Question ID : **630680326687**
Option 1 ID : **6306801270828**
Option 2 ID : **6306801270825**
Option 3 ID : **6306801270827**
Option 4 ID : **6306801270826**
Status : **Not Answered**
Chosen Option : **--**

Q.79 The design shear strength of concrete in the RCC beam does NOT depend on the:

Ans
✗ 1. area of steel
✓ 2. grade of steel
✗ 3. grade of concrete
✗ 4. cross-sectional dimension of the beam

Question ID : **630680509649**
Option 1 ID : **6306801991803**
Option 2 ID : **6306801991802**
Option 3 ID : **6306801991801**
Option 4 ID : **6306801991804**
Status : **Answered**
Chosen Option : **1**

Q.80 The table below shows the data sheet from a levelling book. If the RL at station P is 550.50 m, then which of the following options is INCORRECT?

Station	BS	IS	FS	Remark
P	1.265			BM
Q		1.415		
R		1.715		
S	2.330		2.165	CP
T			2.930	

(BS = Back Sight, IS = Intermediate Sight, FS = Fore Sight, RL = Reduced Level, BM = Bench Mark and CP = Change Point)
(All figures are in metre.)

Ans
✗ 1. Station S is at a lower elevation than Station Q.
✗ 2. Station S is at a lower elevation than Station P.
✗ 3. Station R is at a higher elevation than Station T.
✓ 4. Station R is at a higher elevation than Station P.

Question ID : **630680506226**
Option 1 ID : **6306801978424**
Option 2 ID : **6306801978423**
Option 3 ID : **6306801978422**
Option 4 ID : **6306801978421**
Status : **Not Answered**
Chosen Option : **--**

Adda247 GET IT ON Google Play

Q.81 In a fly levelling work, if the back sight staff reading is greater than fore sight staff reading, it indicates a _____in ground level.

Ans
✗ 1. horizontal surface
✓ 2. rise
✗ 3. level surface
✗ 4. fall

Question ID : **630680192190**
Option 1 ID : **630680745364**
Option 2 ID : **630680745361**
Option 3 ID : **630680745363**
Option 4 ID : **630680745362**
Status : **Answered**
Chosen Option : **4**

Q.82 Which of the following is an INCORRECT feature of the auto level instrument, used for levelling?

Ans
✓ 1. Readings on the staff are taken automatically.
✗ 2. Initially, the instrument should be levelled roughly by using foot screws.
✗ 3. Readings on the staff are taken manually.
✗ 4. The auto level works on the compensator mechanism.

Question ID : **630680506212**
Option 1 ID : **6306801978367**
Option 2 ID : **6306801978366**
Option 3 ID : **6306801978365**
Option 4 ID : **6306801978368**
Status : **Not Answered**
Chosen Option : **--**

Q.83 The stadia method used in tacheometric surveys generally refers to measurements taken with a _____.

Ans
✗ 1. fixed staff reading
✗ 2. fixed elvation of point
✓ 3. tacheometer with fixed stadia hair
✗ 4. tacheometer with variable stadia hair

Question ID : **630680506222**
Option 1 ID : **6306801978407**
Option 2 ID : **6306801978408**
Option 3 ID : **6306801978405**
Option 4 ID : **6306801978406**
Status : **Not Answered**
Chosen Option : **--**

Adda247 GET IT ON Google Play

Q.84 Which of the following steel reinforcement does not act as a shear reinforcement in RCC beams?

Ans
✗ 1. Bent up portion of longitudinal steel
✗ 2. Stirrups perpendicular to beam axis
✗ 3. Stirrups inclined (at 45") to beam axis
✓ 4. Tension steel parallel to the beam axis

Question ID : **630680377311**
Option 1 ID : **6306801470310**
Option 2 ID : **6306801470307**
Option 3 ID : **6306801470308**
Option 4 ID : **6306801470309**
Status : **Not Answered**
Chosen Option : **--**

Q.85 What would be the average flow per hour (litre/hour) water consumption if 5000 litres is used per day?

Ans
✗ 1. 100
✗ 2. 400
✓ 3. 208.33
✗ 4. 500

Question ID : **630680504101**
Option 1 ID : **6306801969965**
Option 2 ID : **6306801969968**
Option 3 ID : **6306801969967**
Option 4 ID : **6306801969966**
Status : **Answered**
Chosen Option : **3**

Q.86 As per IS 383:2016, the maximum crushing value of coarse aggregates used for runways and other wearing surfaces shall be_____ percentage.

Ans
✗ 1. 50
✗ 2. 10
✓ 3. 30
✗ 4. 12

Question ID : **630680191301**
Option 1 ID : **630680741847**
Option 2 ID : **630680741846**
Option 3 ID : **630680741845**
Option 4 ID : **630680741848**
Status : **Not Answered**
Chosen Option : **--**

Q.87 Which of the following is a sub-surface source of water supply?

Ans
✓ 1. Tube well
✗ 2. Streams
✗ 3. Dam
✗ 4. Reservoir

Question ID : **630680509466**
Option 1 ID : **6306801991133**
Option 2 ID : **6306801991136**
Option 3 ID : **6306801991134**
Option 4 ID : **6306801991135**
Status : **Answered**
Chosen Option : **1**

Adda247 GET IT ON Google Play

Q.88 **In 'No Parking' signs, the oblique red bar is placed at an angle of _____.**

Ans
1. 60 degrees
2. 30 degrees
3. 45 degrees ✔
4. 15 degrees

Question ID : **630680509065**
Option 1 ID : **6306801989558**
Option 2 ID : **6306801989556**
Option 3 ID : **6306801989557**
Option 4 ID : **6306801989555**
Status : **Answered**
Chosen Option : **3**

Q.89 **Estimate the flow cross sectional area in a triangular channel with 5 m depth, and side slope 2H:1V.**

Ans
1. 40 m^2
2. 80 m^2
3. 50 m^2 ✔
4. 60 m^2

Question ID : **630680506982**
Option 1 ID : **6306801981434**
Option 2 ID : **6306801981436**
Option 3 ID : **6306801981435**
Option 4 ID : **6306801981433**
Status : **Not Answered**
Chosen Option : **--**

Q.90 **A sample of soil failed a triaxial test under a deviator stress of 200 kN/m^2 when the confining pressure was 100 kN/m^2. If, for the sample, the confining pressure had been 200 kN/m^2, what would have been the deviator stress at failure? (Assume Φ = 0.)**

Ans
1. 100 kN/m^2
2. 200 kN/m^2 ✔
3. 500 kN/m^2
4. 400 kN/m^2

Question ID : **630680504504**
Option 1 ID : **6306801971579**
Option 2 ID : **6306801971577**
Option 3 ID : **6306801971580**
Option 4 ID : **6306801971578**
Status : **Not Answered**
Chosen Option : **--**

Adda247 GET IT ON Google Play

Q.91 **The value of adopted ruling gradient on a highway road is 1 in 200. Calculate the percentage of ruling gradient provided on the road.**

Ans
✗ 1. 5%
✓ 2. 0.5%
✗ 3. 2.5%
✗ 4. 1%

Question ID : **630680198293**
Option 1 ID : **630680769343**
Option 2 ID : **630680769345**
Option 3 ID : **630680769344**
Option 4 ID : **630680769346**
Status : **Not Answered**
Chosen Option : **--**

Q.92 **If the specific weight of a certain liquid is 5000N/m^3, then calculate the specific volume (in m^3/N).**

Ans
✗ 1. 0.02
✓ 2. 0.0002
✗ 3. 0.002
✗ 4. 0.2

Question ID : **630680385101**
Option 1 ID : **6306801501292**
Option 2 ID : **6306801501290**
Option 3 ID : **6306801501291**
Option 4 ID : **6306801501293**
Status : **Answered**
Chosen Option : **2**

Q.93 **Which estimate is prepared for administrative approval and technical sanction?**

Ans
✗ 1. Revised estimate
✓ 2. Detailed estimate
✗ 3. Supplementary estimate
✗ 4. Complete estimate

Question ID : **630680504089**
Option 1 ID : **6306801969920**
Option 2 ID : **6306801969917**
Option 3 ID : **6306801969918**
Option 4 ID : **6306801969919**
Status : **Answered**
Chosen Option : **1**

Adda247 GET IT ON Google Play

Q.94 **Consider the following statements about the stability criterion of a gravity dam.**
Statement I : If the force of friction is more than the force due to water pressure, the dam is safe against sliding.
Statement II : If the resultant of the weight of the dam and the horizontal force due to water pressure lies outside the base of the dam, but within h (h = height of the dam) from the face of the dam, the dam is safe against overturning.
Statement III : To avoid tension at the base of the dam, the maximum value of eccentricity is b/6 on either side of geometrical axis of base section. Where, b is base width of dam.Which of the given statements is/are correct?

Ans
✗ 1. Statements I and II
✗ 2. Statement II only
✓ 3. Statements I and III
✗ 4. Statements II and III

Question ID : **630680397909**
Option 1 ID : **6306801551650**
Option 2 ID : **6306801551653**
Option 3 ID : **6306801551651**
Option 4 ID : **6306801551652**
Status : **Not Answered**
Chosen Option : **--**

Q.95 **Due to segregation of well-mixed concrete, _____.**

Ans
✓ 1. the workability of concrete decreases
✗ 2. the strength of concrete increases
✗ 3. the durability of concrete increases
✗ 4. the permeability of concrete decreases

Question ID : **630680340614**
Option 1 ID : **6306801324897**
Option 2 ID : **6306801324898**
Option 3 ID : **6306801324900**
Option 4 ID : **6306801324899**
Status : **Answered**
Chosen Option : **4**

Adda247

Adda247 GET IT ON Google Play

Q.96

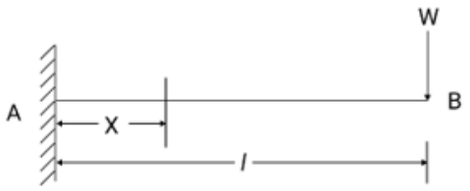

Which of the following is the correct expression for slope $(\frac{dy}{dx})$ at any distance' X' in a cantilever beam shown in the figure according to the double integration method?

Where, EI is the flexural rigidity of beam section.

Ans

✔ 1. $\frac{dy}{dx} = -\frac{W}{2EI}(2lx-x^2)$

✘ 2. $\frac{dy}{dx} = -\frac{W}{4EI}(2l-x)$

✘ 3. $\frac{dy}{dx} = -\frac{W}{2EI}(2l-x)$

✘ 4. $\frac{dy}{dx} = -\frac{W}{4EI}(2lx-x^2)$

Question ID : **630680404125**
Option 1 ID : **6306801575986**
Option 2 ID : **6306801575989**
Option 3 ID : **6306801575988**
Option 4 ID : **6306801575987**
Status : **Not Answered**
Chosen Option : **--**

Q.97 All the voids of soil layer get filled with water after a heavy storm, upto a depth of 1 m from the surface. If the soil is dry below the depth of 1 m, the condition of soil upto the depth of 1 m below the surface is :

Ans

✘ 1. submerged

✔ 2. saturated

✘ 3. capillary saturated

✘ 4. dry

Question ID : **630680504522**
Option 1 ID : **6306801971650**
Option 2 ID : **6306801971649**
Option 3 ID : **6306801971652**
Option 4 ID : **6306801971651**
Status : **Answered**
Chosen Option : **2**

Q.98 Which of the following materials is used for waterproofing during the construction of foundation and for protection of the structure from seepage problems?

Ans

✘ 1. Portland cement

✘ 2. Furnace slag

✘ 3. Plaster of Paris

✔ 4. Pitch

Question ID : **630680509702**
Option 1 ID : **6306801992016**
Option 2 ID : **6306801992015**
Option 3 ID : **6306801992013**
Option 4 ID : **6306801992014**
Status : **Answered**
Chosen Option : **3**

Adda247 GET IT ON Google Play

Q.99 For a cantilever beam AB (A is fixed) of length L carrying a point load P at the free end, the slope equation obtained using double integration method is given below. Find the maximum deflection.

$$EI\frac{dy}{dx} = -P(Lx - \frac{x^2}{2})$$

E = Young's modulus

I = Moment of inertia

x is measured from the fixed end.

Ans

✗ 1. $-\frac{PL^2}{3EI}$

✗ 2. $-\frac{PL^3}{6EI}$

✗ 3. $-\frac{PL^2}{6EI}$

✓ 4. $-\frac{PL^3}{3EI}$

Question ID : **630680397936**
Option 1 ID : **6306801551760**
Option 2 ID : **6306801551759**
Option 3 ID : **6306801551761**
Option 4 ID : **6306801551758**
Status : **Not Answered**
Chosen Option : **--**

Q.100 Where is lead glass commonly used in building construction?

Ans

✗ 1. False ceiling

✗ 2. Flooring works

✓ 3. Facades and windows

✗ 4. Plumbing and piping

Question ID : **630680383109**
Option 1 ID : **6306801493345**
Option 2 ID : **6306801493344**
Option 3 ID : **6306801493343**
Option 4 ID : **6306801493346**
Status : **Not Answered**
Chosen Option : **--**